Modeling Halves and Thirds (A)

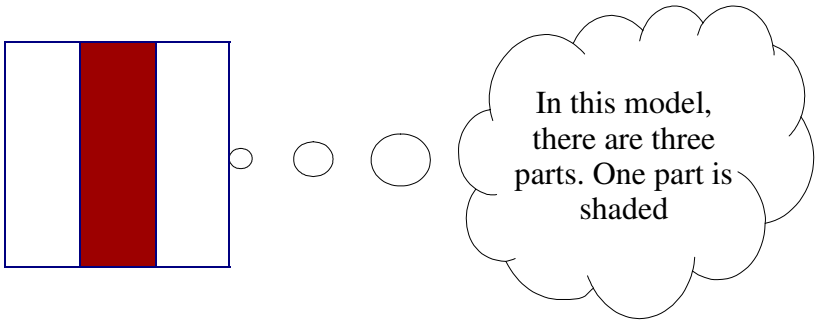

$\frac{1}{3}$ part shaded
parts

For each model, write a fraction that describes it.

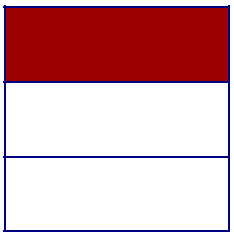

___

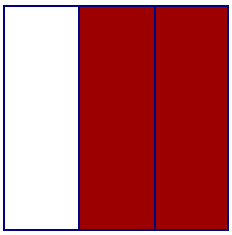

___

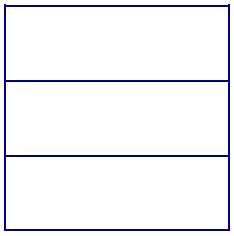

___

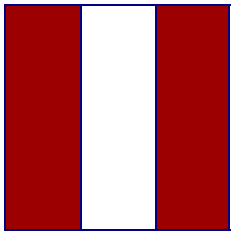

___

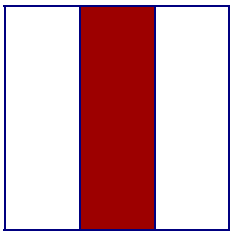

___

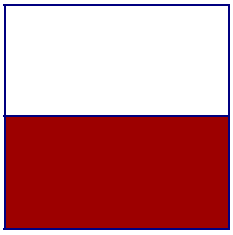

___

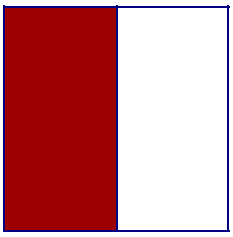

___

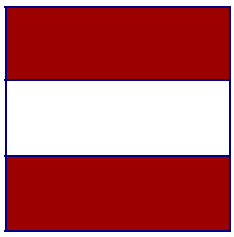

___

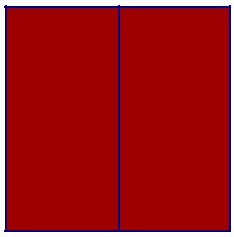

___

Modeling Halves and Thirds (A) Answers

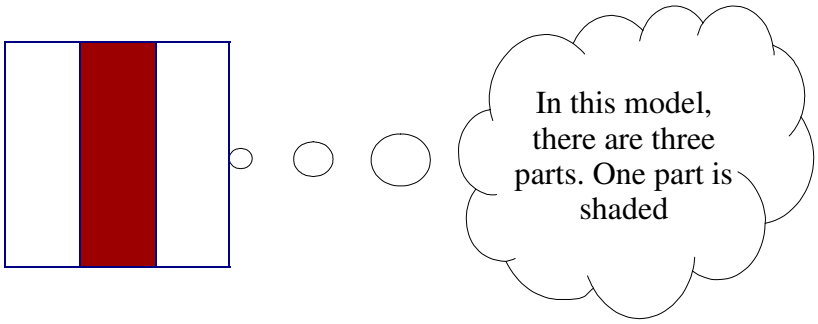

$\frac{1}{3}$ part shaded
parts

For each model, write a fraction that describes it.

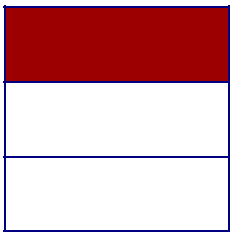

$\frac{1}{3}$

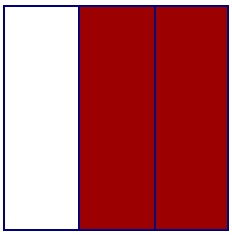

$\frac{2}{3}$

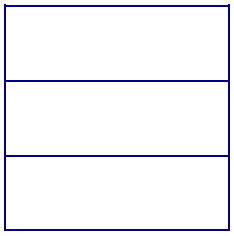

$\frac{0}{3}$

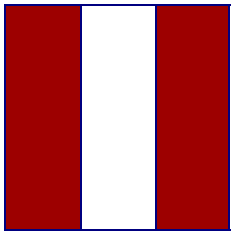

$\frac{2}{3}$

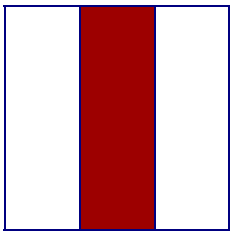

$\frac{1}{3}$

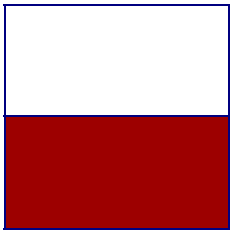

$\frac{1}{2}$

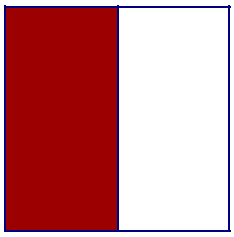

$\frac{1}{2}$

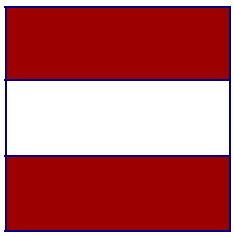

$\frac{2}{3}$

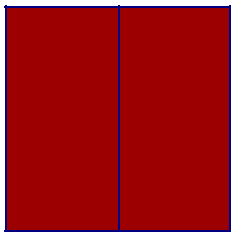

$\frac{2}{2}$