Equivalent Fractions (F)

Name: _____ Date: _____

Shade the second model exactly the same and determine the equivalent fractions.

1. 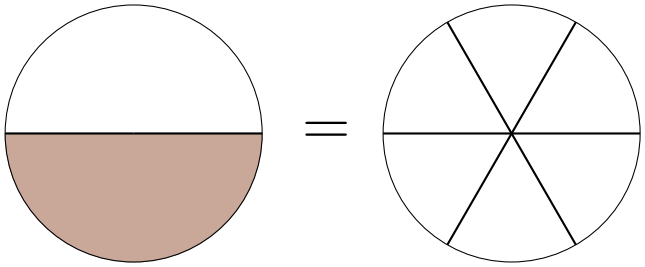 ___ = ___

2. 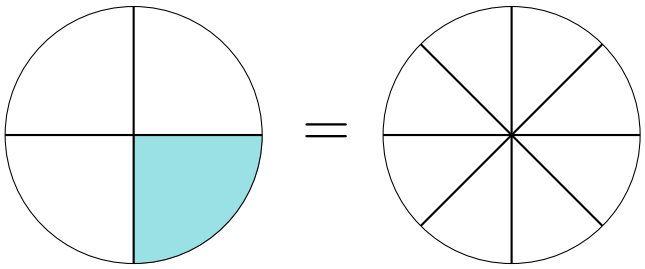 ___ = ___

3. 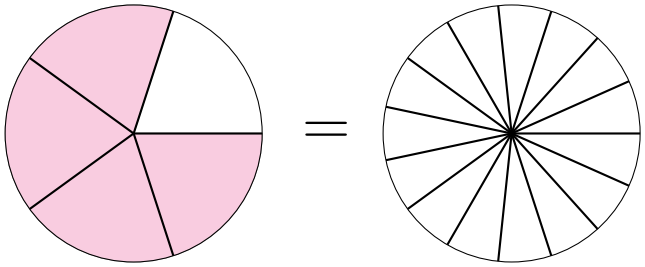 ___ = ___

4. 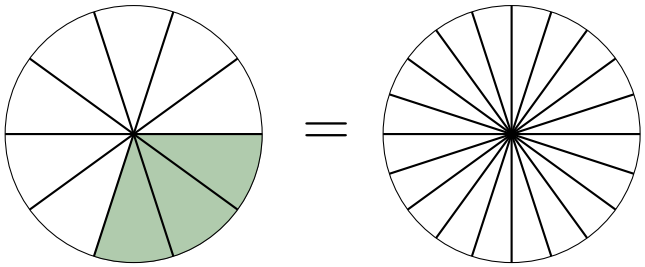 ___ = ___

5. 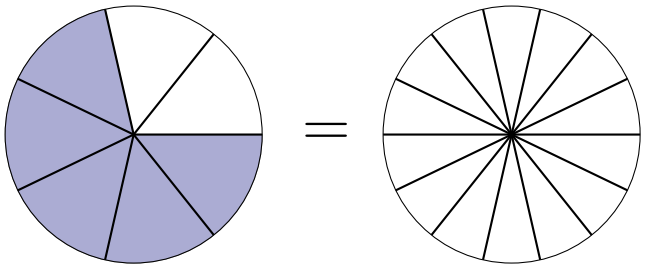 ___ = ___