Equivalent Fractions (A)

Name: _____ Date: _____

Shade the second model exactly the same and determine the equivalent fractions.

1. 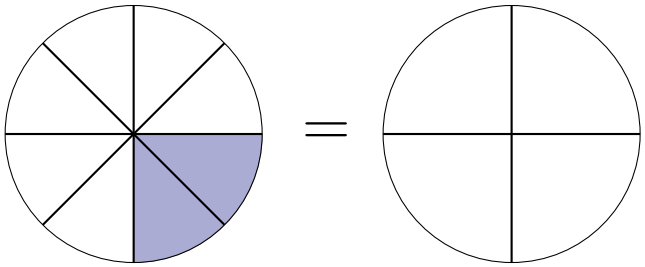

$\frac{\quad}{\quad} = \frac{\quad}{\quad}$

2. 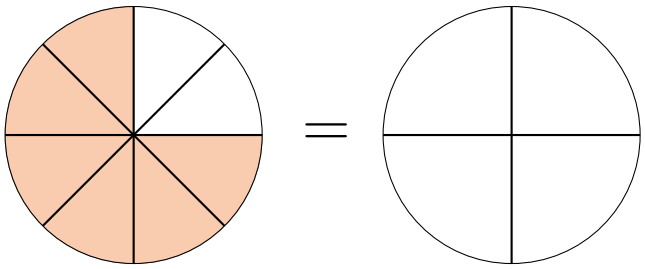

$\frac{\quad}{\quad} = \frac{\quad}{\quad}$

3. 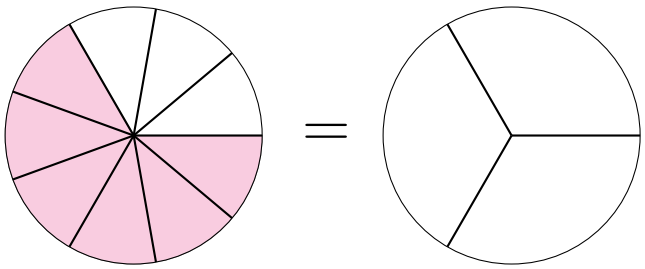

$\frac{\quad}{\quad} = \frac{\quad}{\quad}$

4. 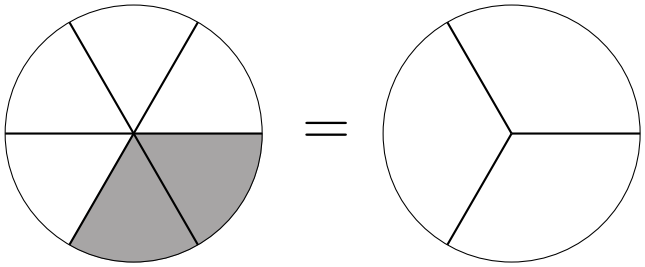

$\frac{\quad}{\quad} = \frac{\quad}{\quad}$

5. 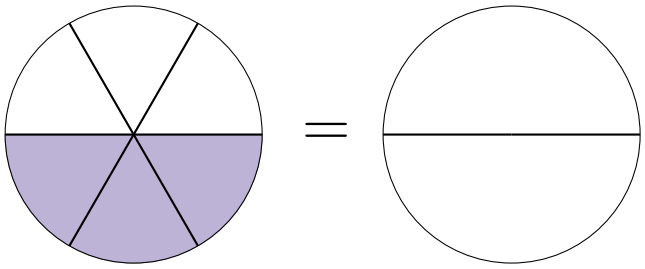

$\frac{\quad}{\quad} = \frac{\quad}{\quad}$