Coloring Fractions (F)

Color each group of shapes to represent each fraction.

1.

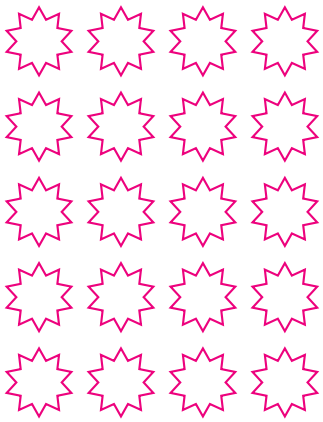

$\frac{1}{4}$

2.

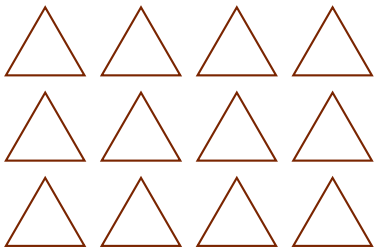

$\frac{1}{3}$

3.

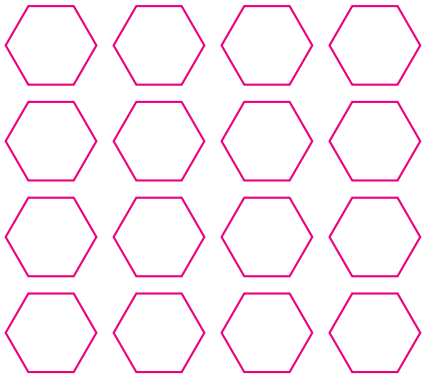

$\frac{3}{4}$

4.

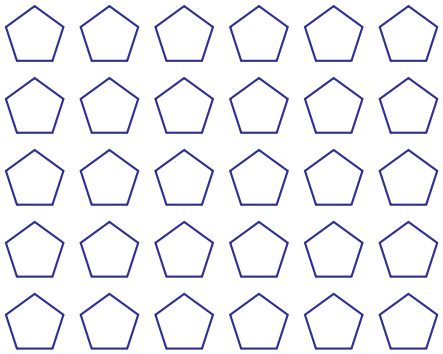

$\frac{1}{2}$

5.

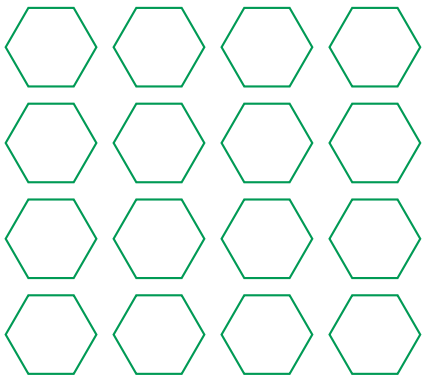

$\frac{3}{4}$

6.

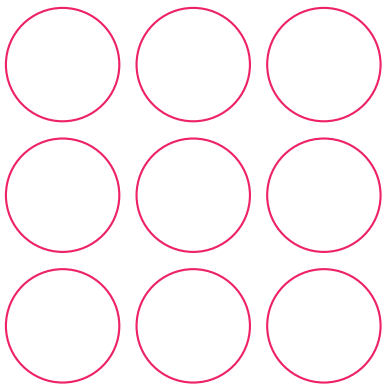

$\frac{2}{3}$

Coloring Fractions (F) Answers

Color each group of shapes to represent each fraction.

1.

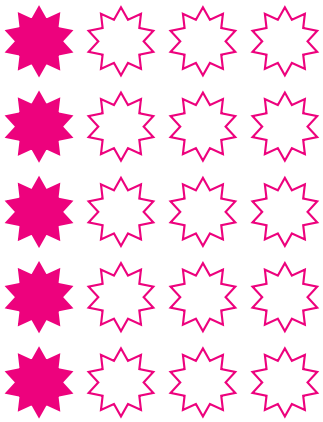

$\frac{1}{4}$

2.

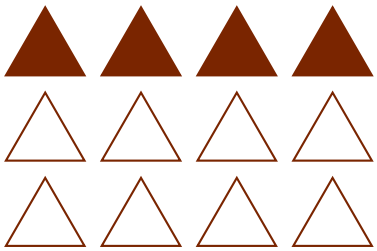

$\frac{1}{3}$

3.

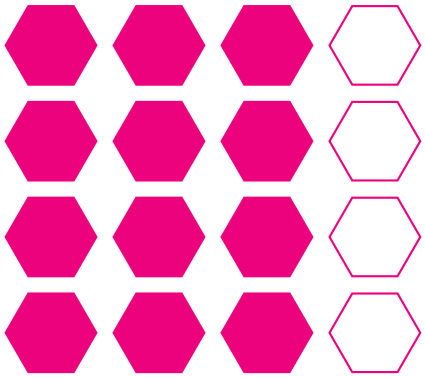

$\frac{3}{4}$

4.

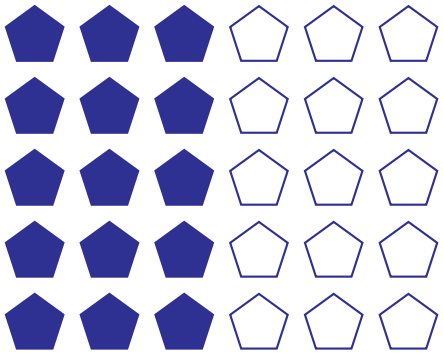

$\frac{1}{2}$

5.

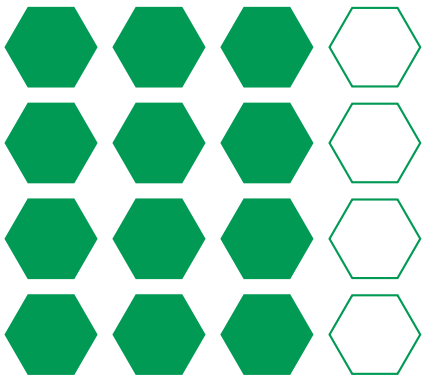

$\frac{3}{4}$

6.

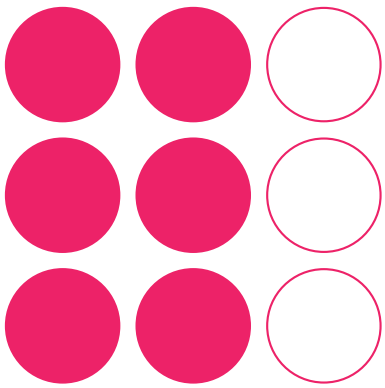

$\frac{2}{3}$