Coloring Fractions (A)

Color each group of shapes to represent each fraction.

1.

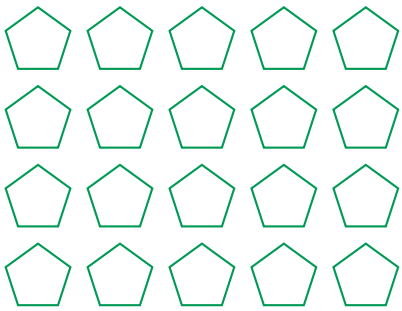

$\frac{1}{4}$

2.

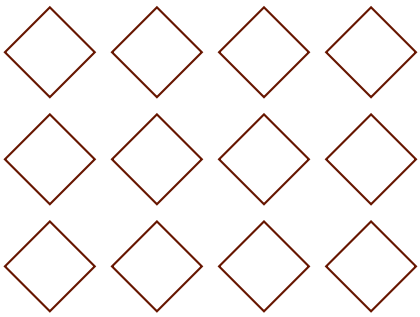

$\frac{1}{2}$

3.

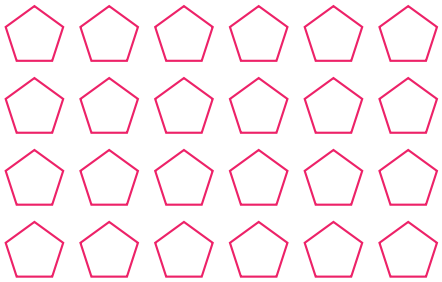

$\frac{2}{3}$

4.

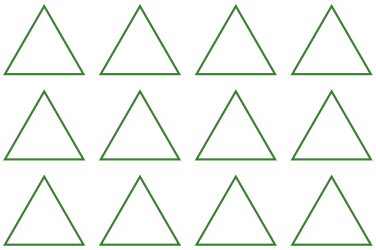

$\frac{3}{4}$

5.

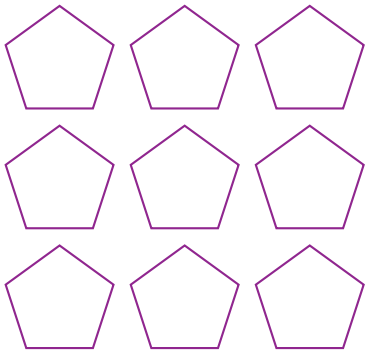

$\frac{1}{3}$

6.

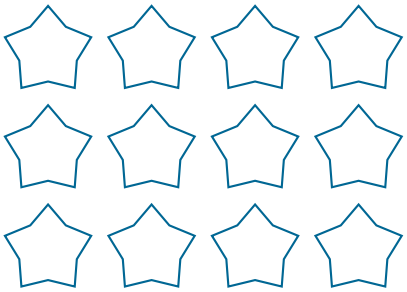

$\frac{1}{3}$

Coloring Fractions (A) Answers

Color each group of shapes to represent each fraction.

1.

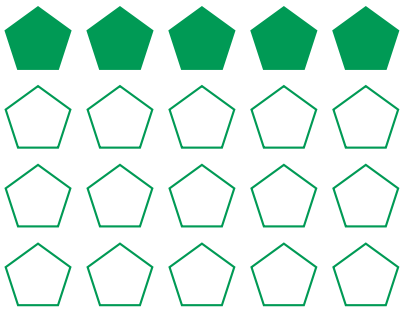

$\frac{1}{4}$

2.

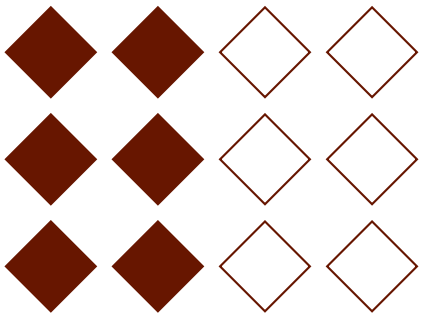

$\frac{1}{2}$

3.

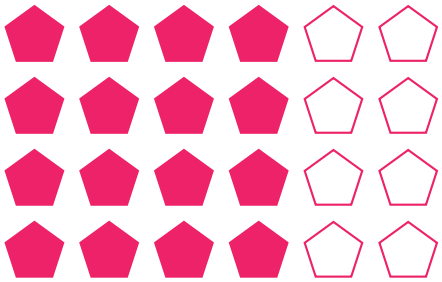

$\frac{2}{3}$

4.

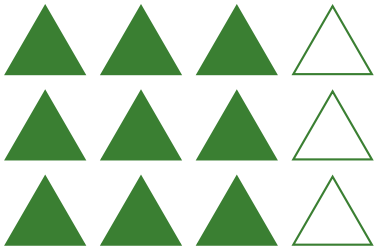

$\frac{3}{4}$

5.

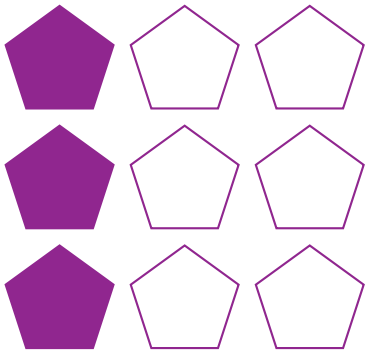

$\frac{1}{3}$

6.

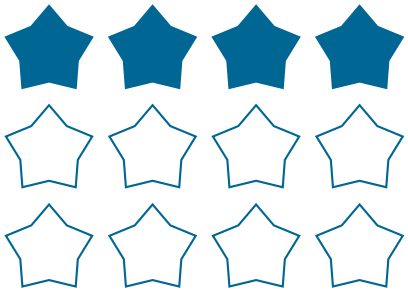

$\frac{1}{3}$

Coloring Fractions (B)

Color each group of shapes to represent each fraction.

1.

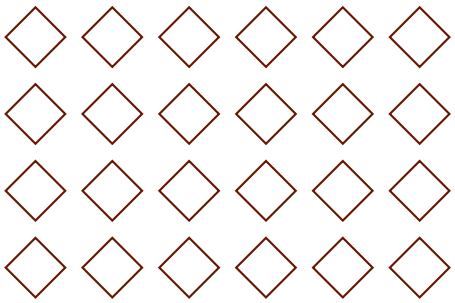

$\frac{1}{2}$

2.

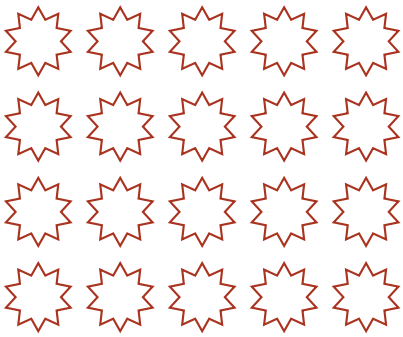

$\frac{1}{2}$

3.

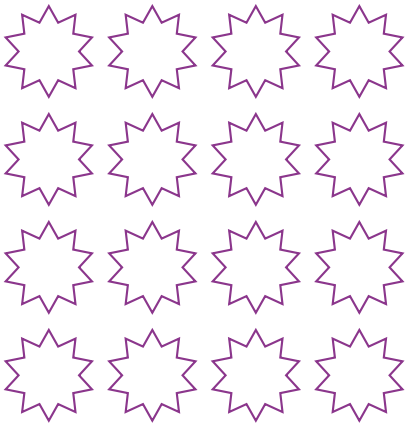

$\frac{1}{4}$

4.

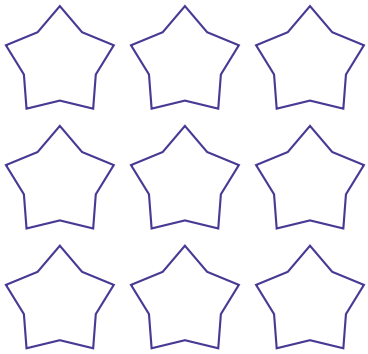

$\frac{1}{3}$

5.

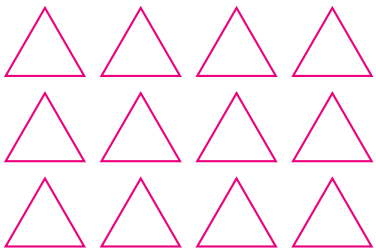

$\frac{2}{3}$

6.

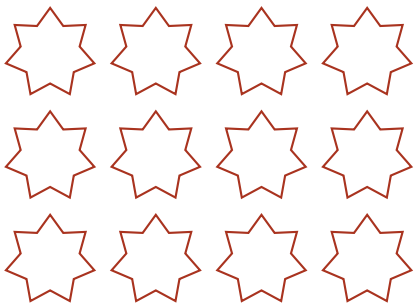

$\frac{3}{4}$

Coloring Fractions (B) Answers

Color each group of shapes to represent each fraction.

1.

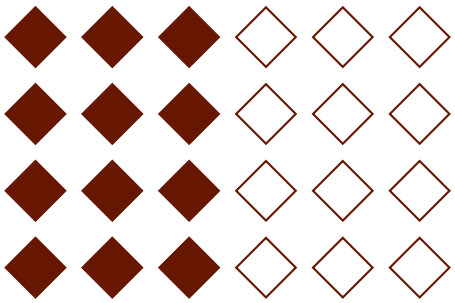

$\frac{1}{2}$

2.

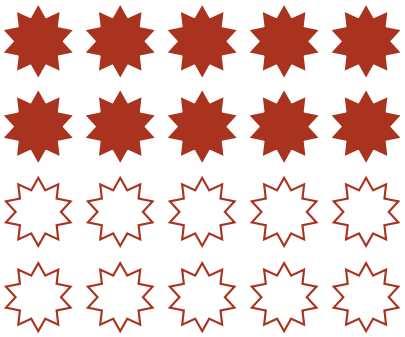

$\frac{1}{2}$

3.

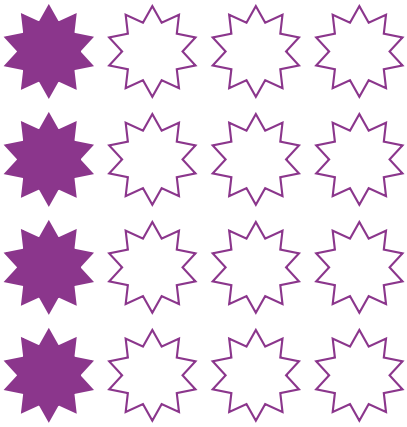

$\frac{1}{4}$

4.

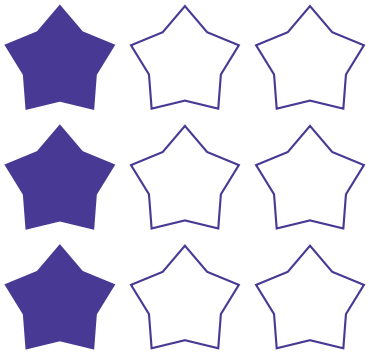

$\frac{1}{3}$

5.

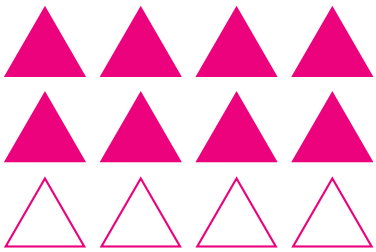

$\frac{2}{3}$

6.

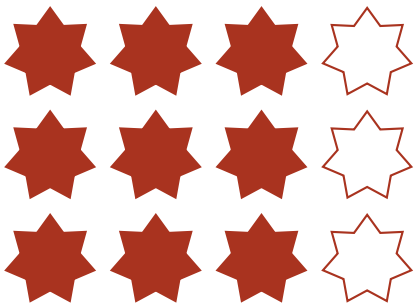

$\frac{3}{4}$

Coloring Fractions (C)

Color each group of shapes to represent each fraction.

1.

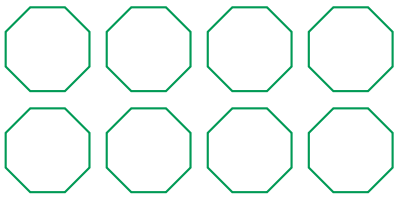

$\frac{3}{4}$

2.

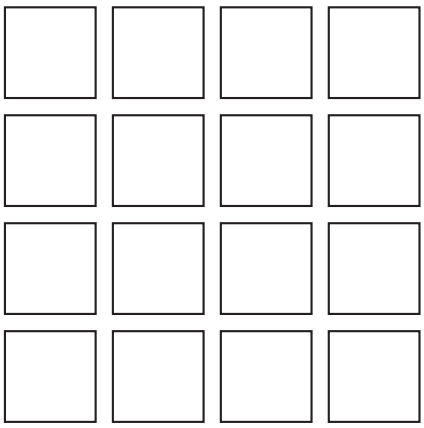

$\frac{1}{4}$

3.

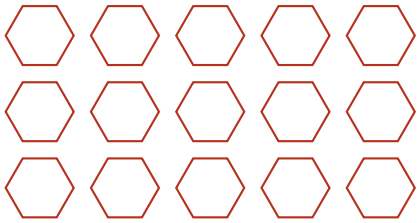

$\frac{2}{3}$

4.

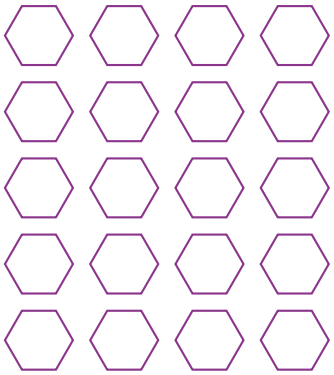

$\frac{1}{4}$

5.

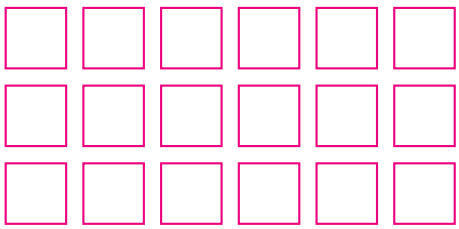

$\frac{1}{3}$

6.

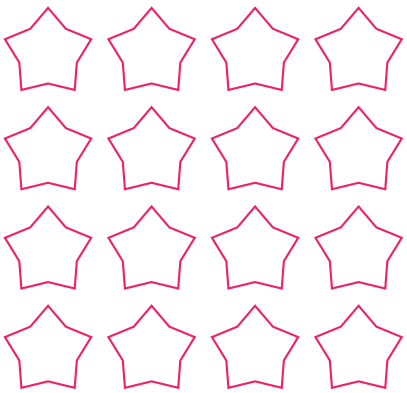

$\frac{1}{2}$

Coloring Fractions (C) Answers

Color each group of shapes to represent each fraction.

1.

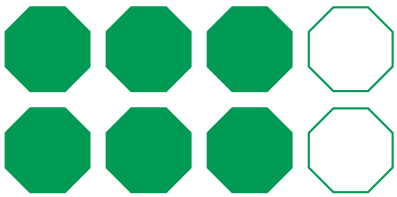

$\frac{3}{4}$

2.

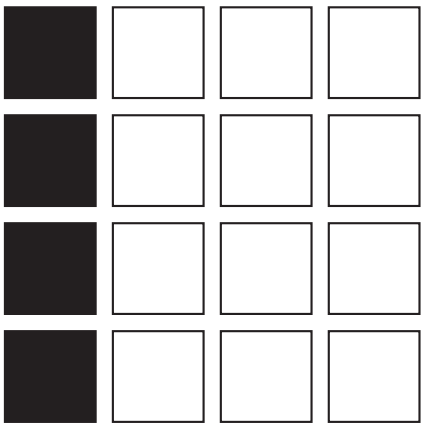

$\frac{1}{4}$

3.

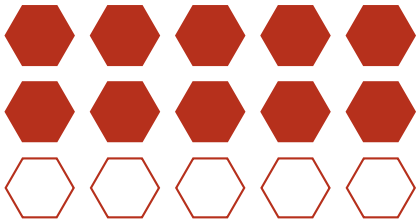

$\frac{2}{3}$

4.

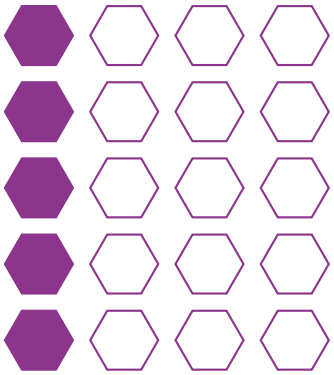

$\frac{1}{4}$

5.

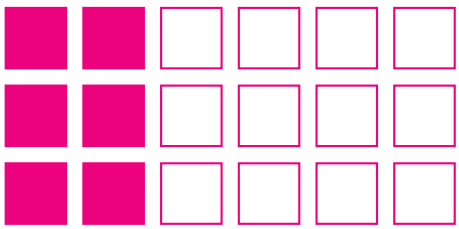

$\frac{1}{3}$

6.

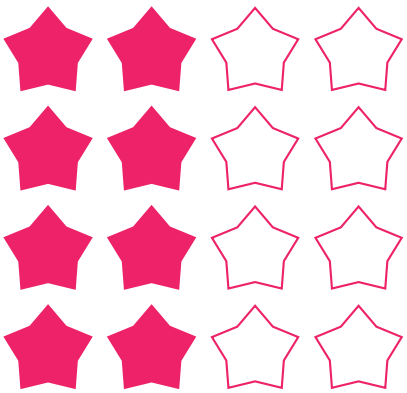

$\frac{1}{2}$

Coloring Fractions (D)

Color each group of shapes to represent each fraction.

1.

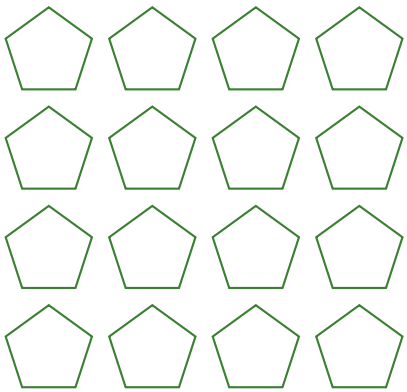

$\frac{1}{4}$

2.

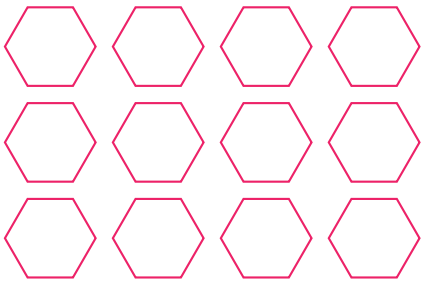

$\frac{1}{2}$

3.

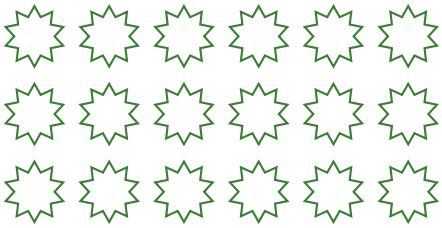

$\frac{1}{3}$

4.

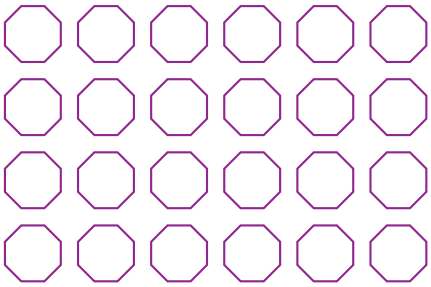

$\frac{2}{3}$

5.

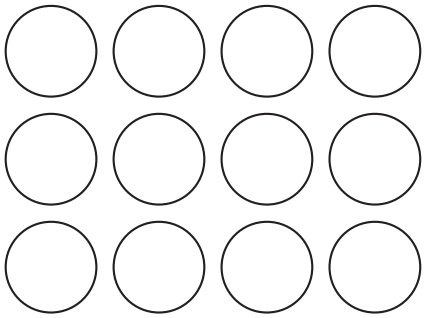

$\frac{1}{3}$

6.

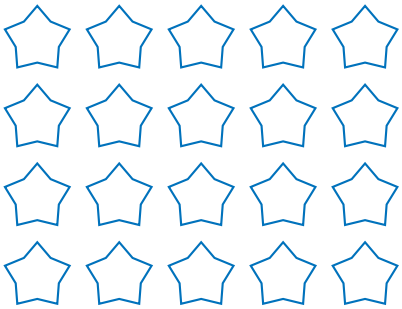

$\frac{3}{4}$

Coloring Fractions (D) Answers

Color each group of shapes to represent each fraction.

1.

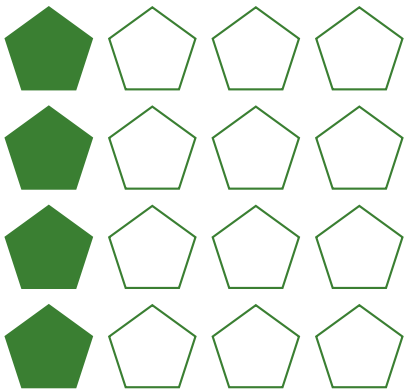

$\frac{1}{4}$

2.

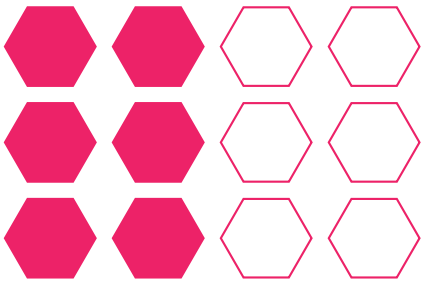

$\frac{1}{2}$

3.

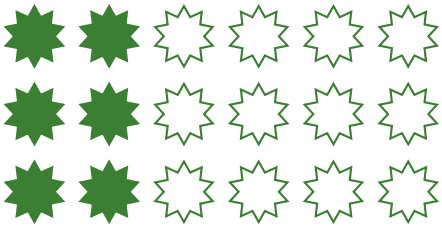

$\frac{1}{3}$

4.

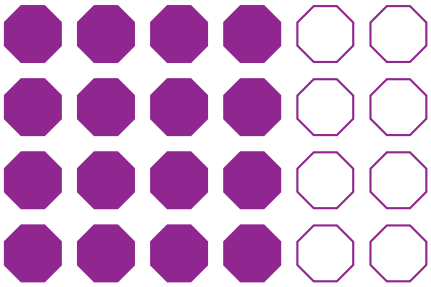

$\frac{2}{3}$

5.

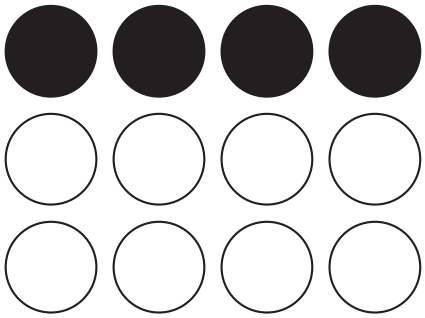

$\frac{1}{3}$

6.

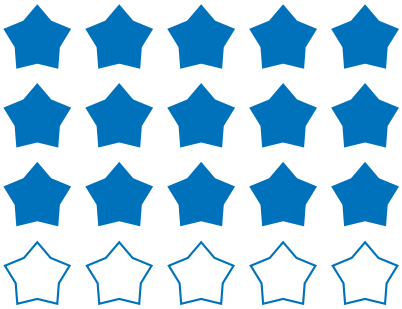

$\frac{3}{4}$

Coloring Fractions (E)

Color each group of shapes to represent each fraction.

1.

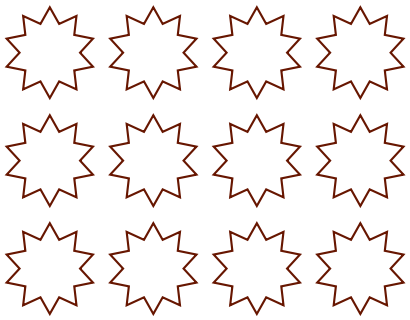

$\frac{2}{3}$

2.

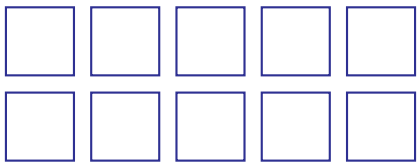

$\frac{1}{2}$

3.

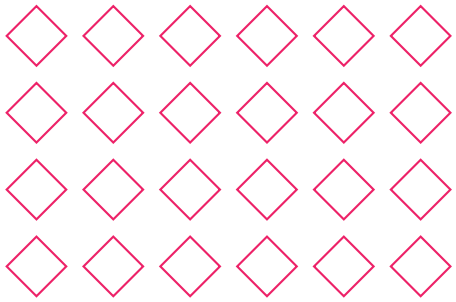

$\frac{3}{4}$

4.

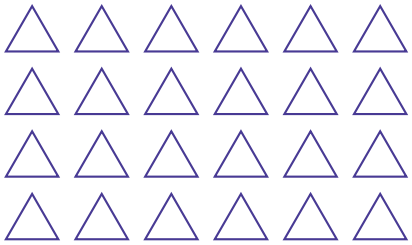

$\frac{1}{3}$

5.

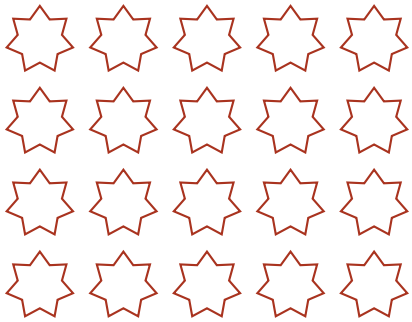

$\frac{1}{4}$

6.

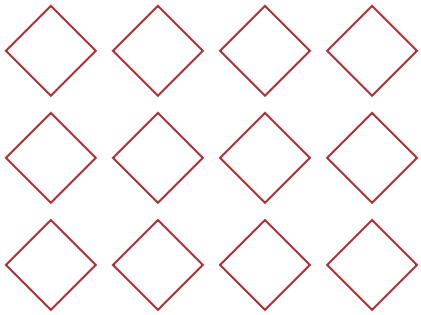

$\frac{1}{4}$

Coloring Fractions (E) Answers

Color each group of shapes to represent each fraction.

1.

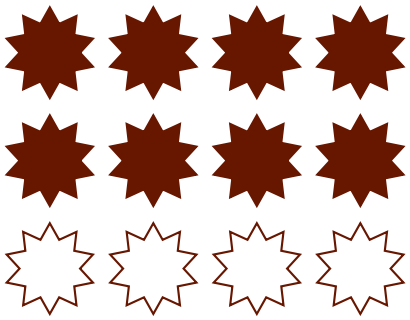

$\frac{2}{3}$

2.

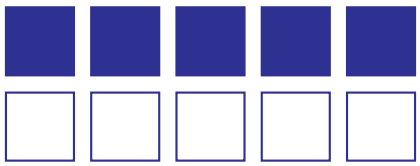

$\frac{1}{2}$

3.

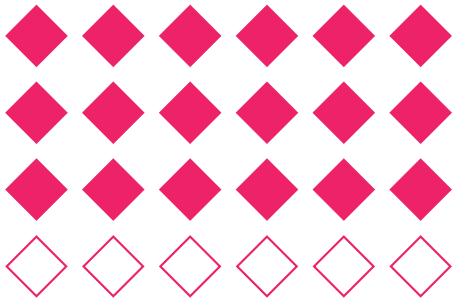

$\frac{3}{4}$

4.

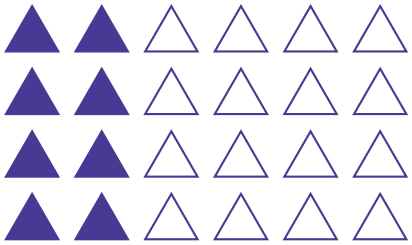

$\frac{1}{3}$

5.

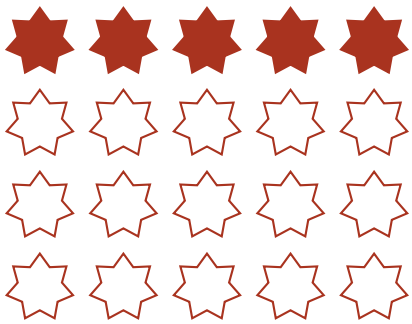

$\frac{1}{4}$

6.

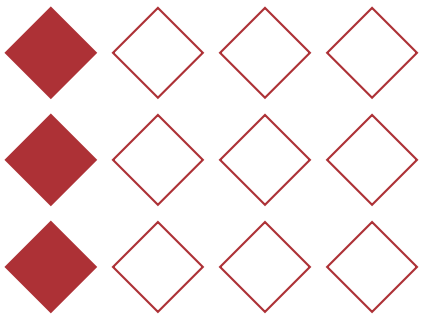

$\frac{1}{4}$

Coloring Fractions (F)

Color each group of shapes to represent each fraction.

1.

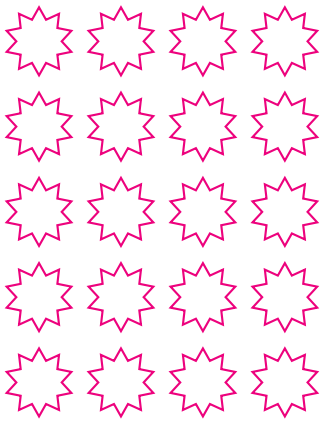

$\frac{1}{4}$

2.

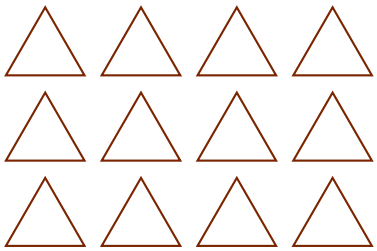

$\frac{1}{3}$

3.

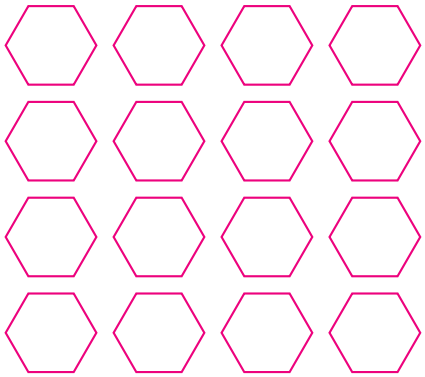

$\frac{3}{4}$

4.

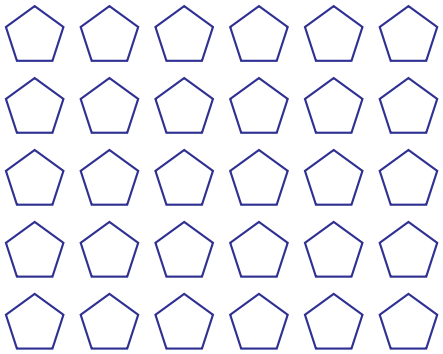

$\frac{1}{2}$

5.

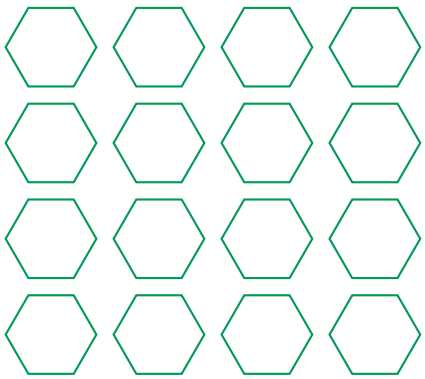

$\frac{3}{4}$

6.

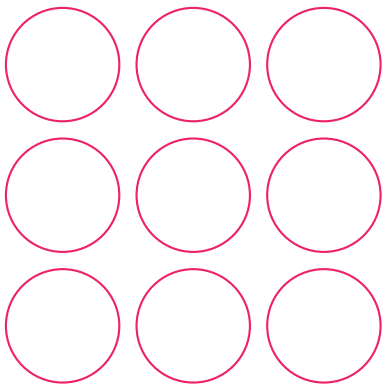

$\frac{2}{3}$

Coloring Fractions (F) Answers

Color each group of shapes to represent each fraction.

1.

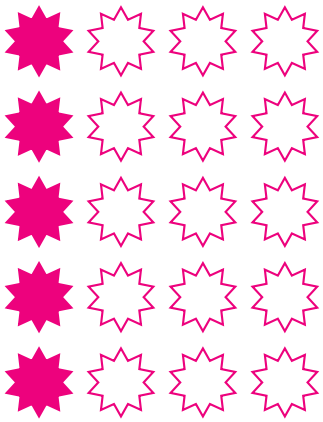

$\frac{1}{4}$

2.

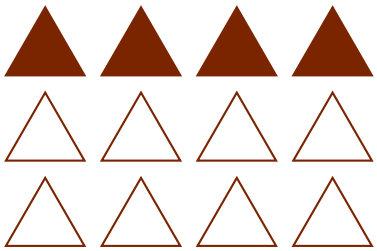

$\frac{1}{3}$

3.

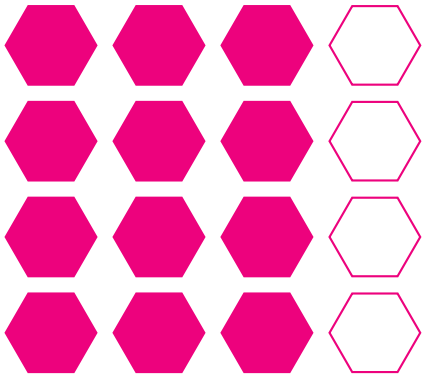

$\frac{3}{4}$

4.

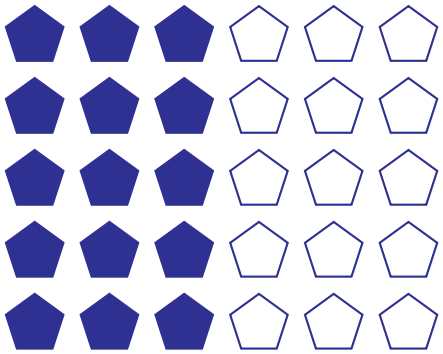

$\frac{1}{2}$

5.

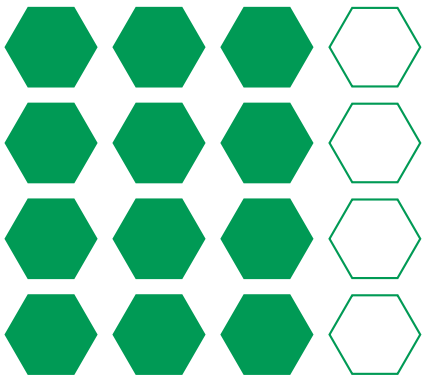

$\frac{3}{4}$

6.

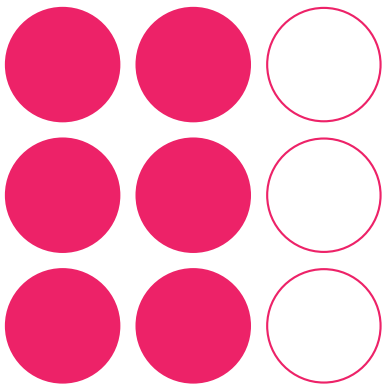

$\frac{2}{3}$

Coloring Fractions (G)

Color each group of shapes to represent each fraction.

1.

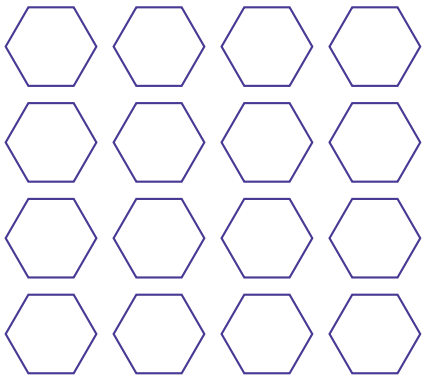

$\frac{3}{4}$

2.

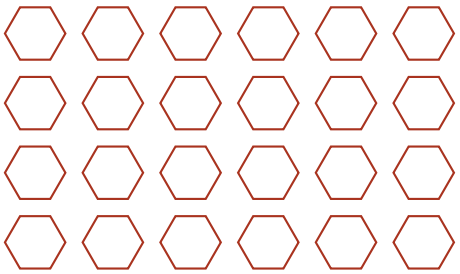

$\frac{1}{4}$

3.

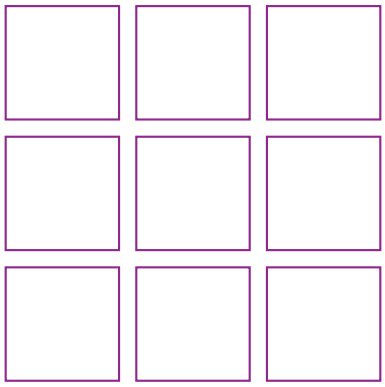

$\frac{2}{3}$

4.

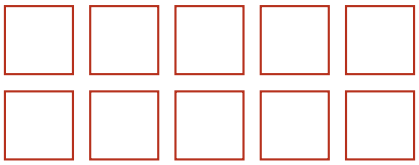

$\frac{1}{2}$

5.

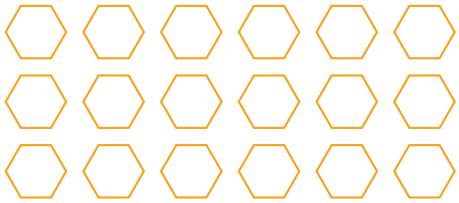

$\frac{1}{3}$

6.

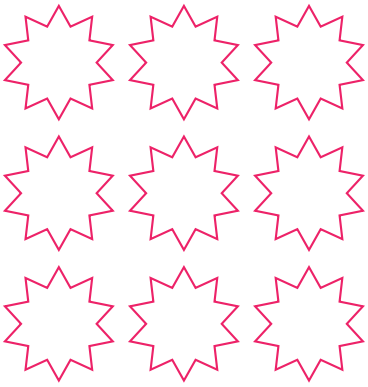

$\frac{2}{3}$

Coloring Fractions (G) Answers

Color each group of shapes to represent each fraction.

1.

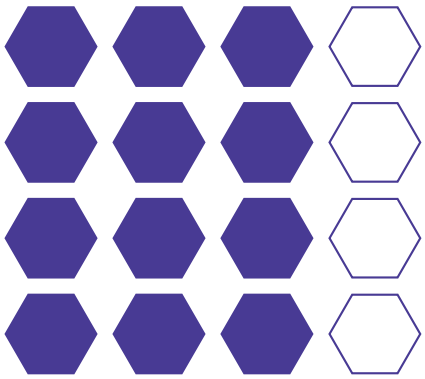

$\frac{3}{4}$

2.

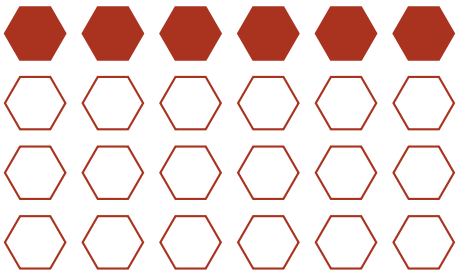

$\frac{1}{4}$

3.

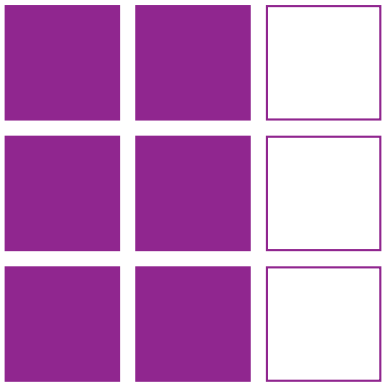

$\frac{2}{3}$

4.

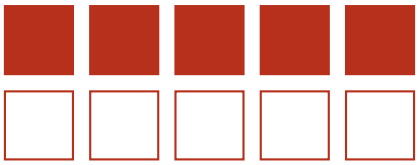

$\frac{1}{2}$

5.

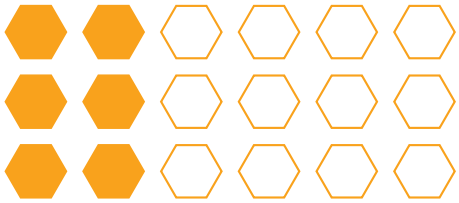

$\frac{1}{3}$

6.

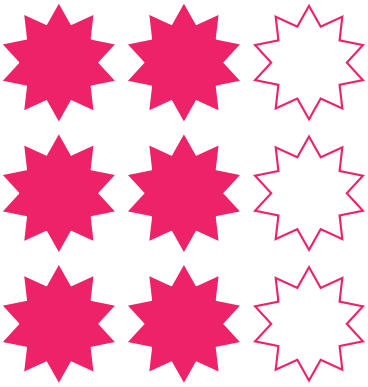

$\frac{2}{3}$

Coloring Fractions (H)

Color each group of shapes to represent each fraction.

1.

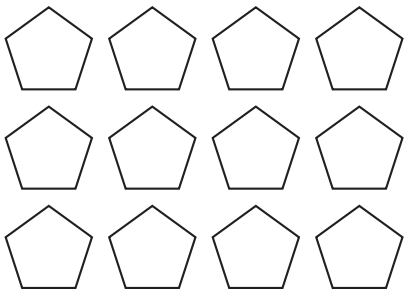

$\frac{2}{3}$

2.

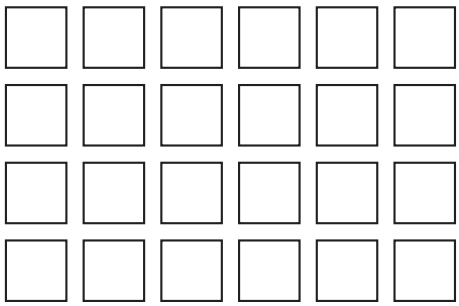

$\frac{3}{4}$

3.

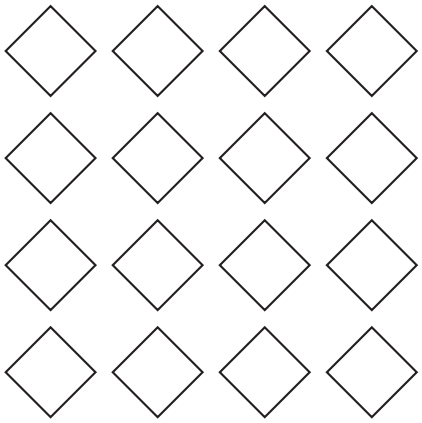

$\frac{1}{2}$

4.

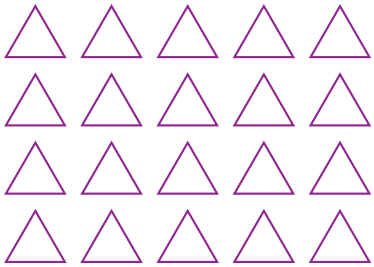

$\frac{1}{4}$

5.

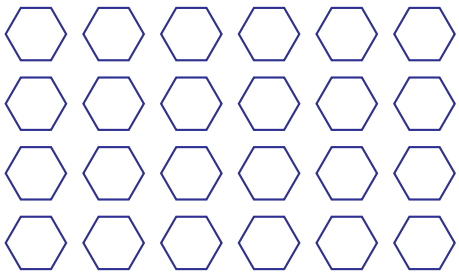

$\frac{1}{3}$

6.

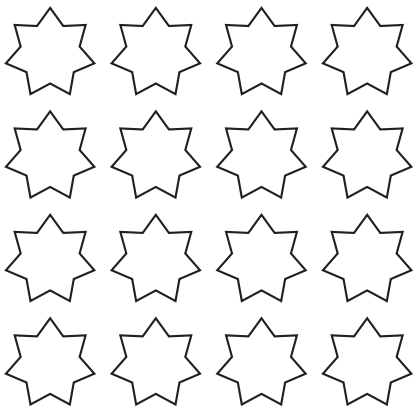

$\frac{3}{4}$

Coloring Fractions (H) Answers

Color each group of shapes to represent each fraction.

1.

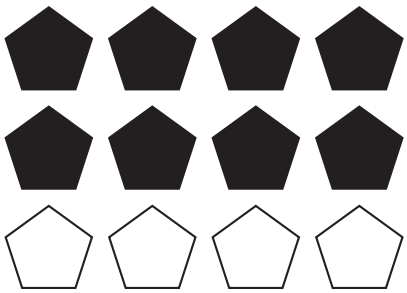

$\frac{2}{3}$

2.

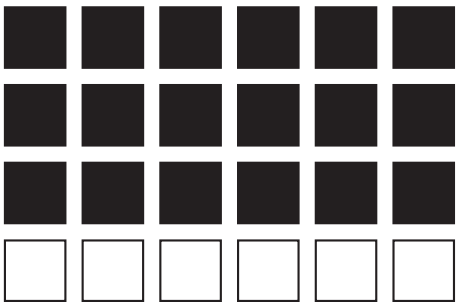

$\frac{3}{4}$

3.

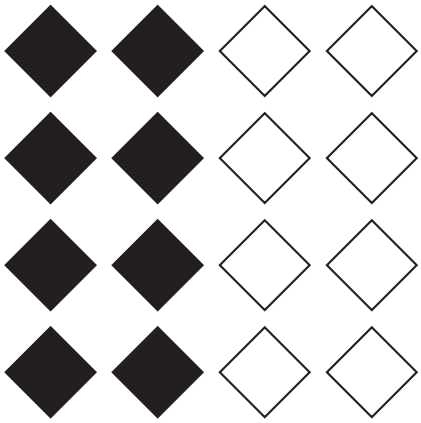

$\frac{1}{2}$

4.

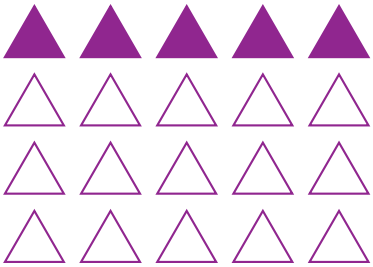

$\frac{1}{4}$

5.

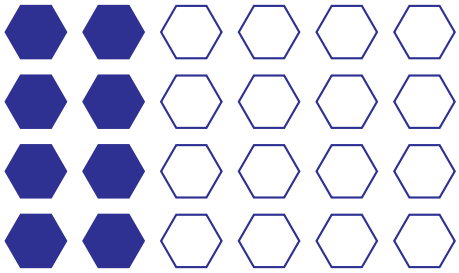

$\frac{1}{3}$

6.

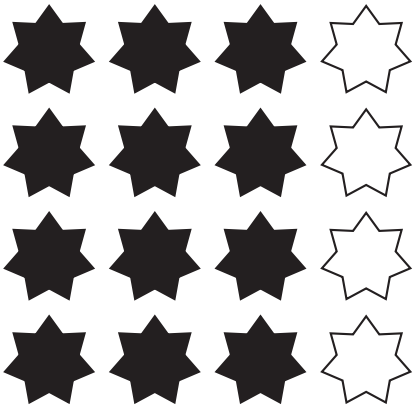

$\frac{3}{4}$

Coloring Fractions (I)

Color each group of shapes to represent each fraction.

1.

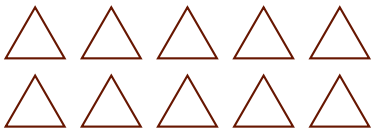

$\frac{1}{2}$

2.

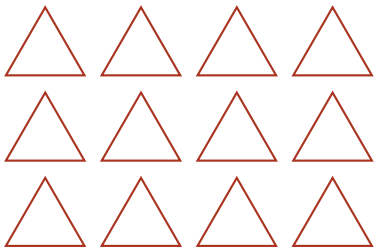

$\frac{1}{4}$

3.

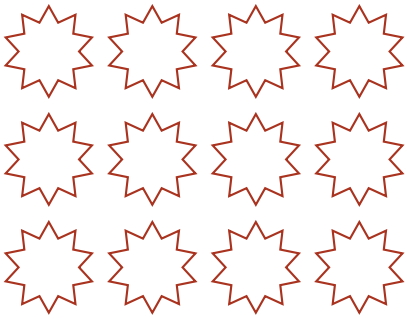

$\frac{1}{3}$

4.

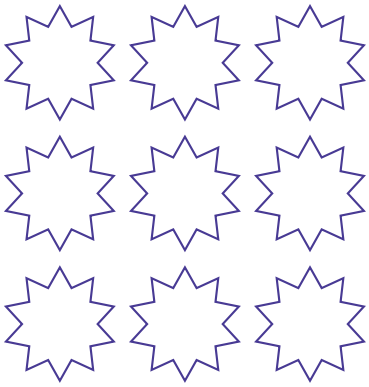

$\frac{2}{3}$

5.

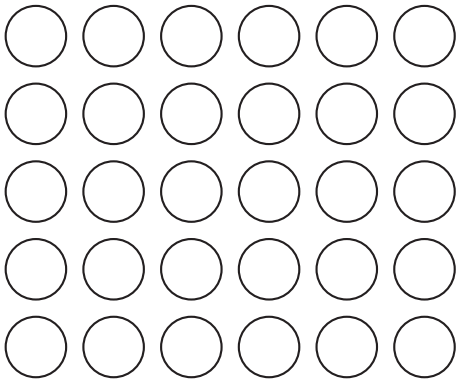

$\frac{1}{3}$

6.

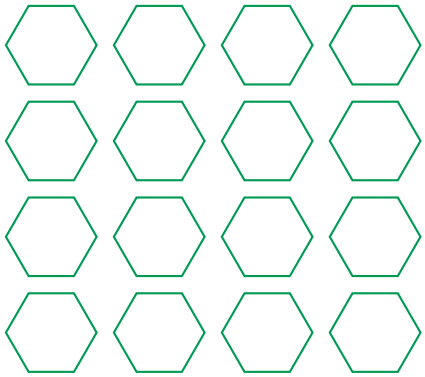

$\frac{3}{4}$

Coloring Fractions (I) Answers

Color each group of shapes to represent each fraction.

1.

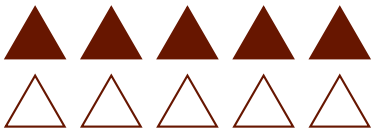

$\frac{1}{2}$

2.

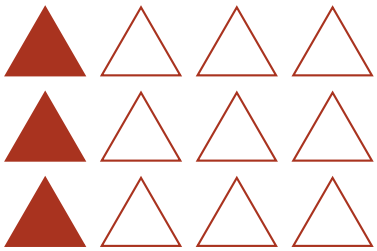

$\frac{1}{4}$

3.

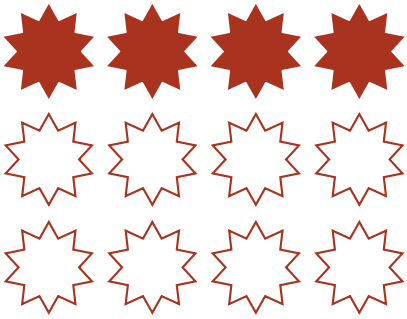

$\frac{1}{3}$

4.

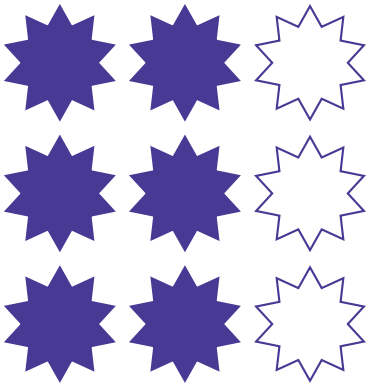

$\frac{2}{3}$

5.

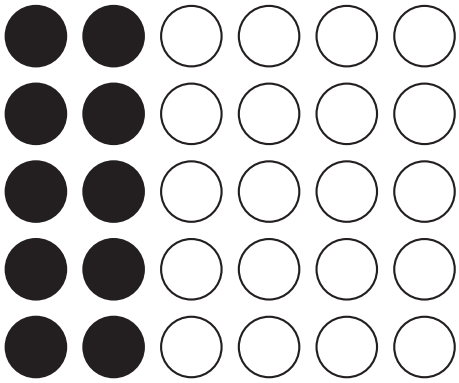

$\frac{1}{3}$

6.

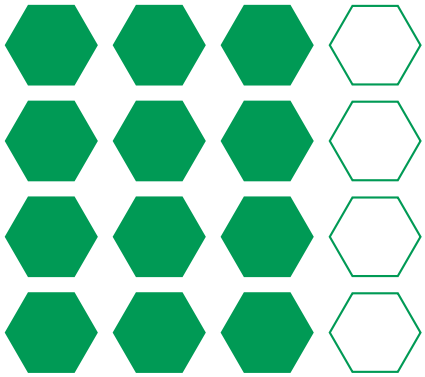

$\frac{3}{4}$

Coloring Fractions (J)

Color each group of shapes to represent each fraction.

1.

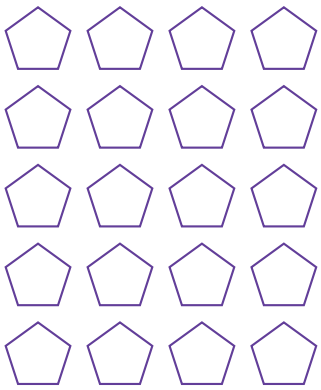

$\frac{1}{4}$

2.

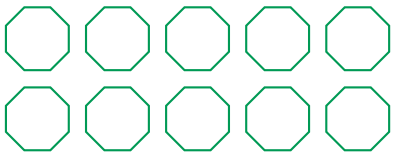

$\frac{1}{2}$

3.

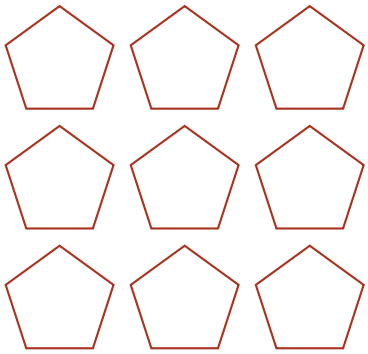

$\frac{2}{3}$

4.

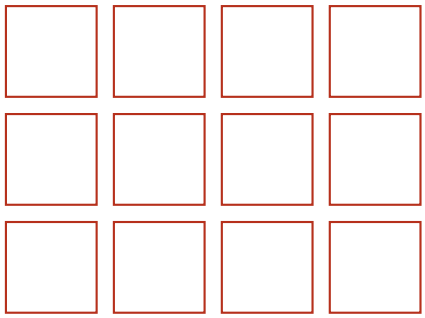

$\frac{1}{3}$

5.

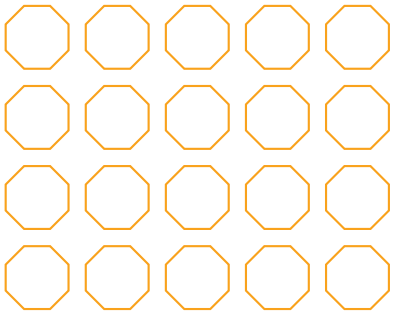

$\frac{1}{2}$

6.

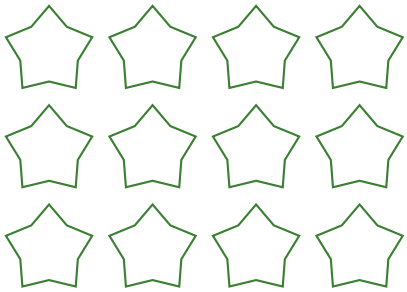

$\frac{3}{4}$

Coloring Fractions (J) Answers

Color each group of shapes to represent each fraction.

1.

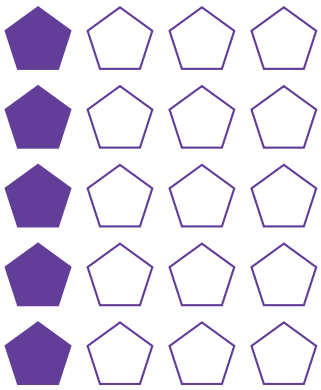

$\frac{1}{4}$

2.

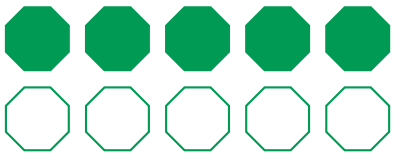

$\frac{1}{2}$

3.

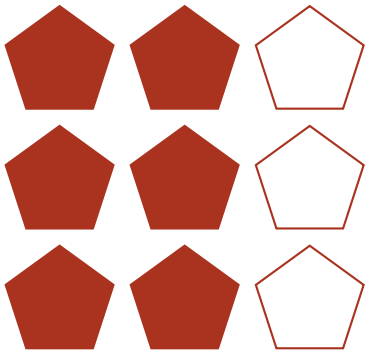

$\frac{2}{3}$

4.

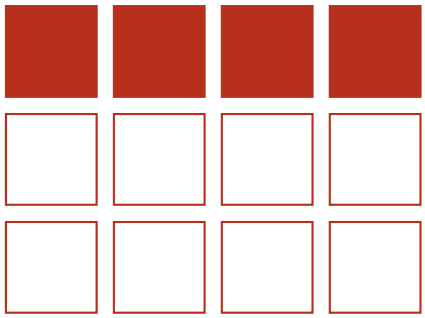

$\frac{1}{3}$

5.

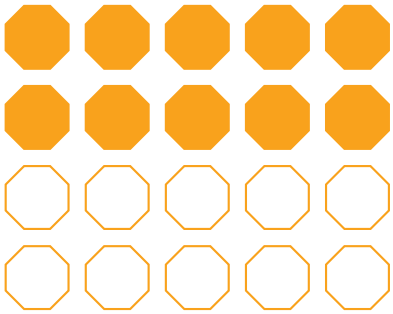

$\frac{1}{2}$

6.

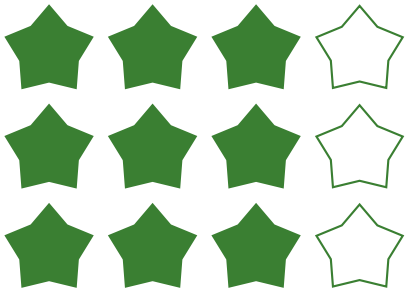

$\frac{3}{4}$