Modeling Fourths (A)

Write the correct fraction for each model.

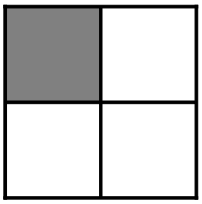

$\frac{1}{4}$

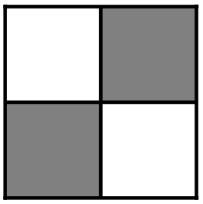

$\frac{\quad}{4}$

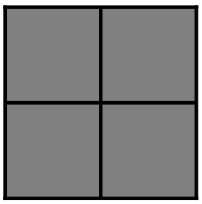

$\frac{\quad}{\quad}$

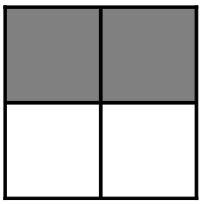

$\frac{\quad}{\quad}$

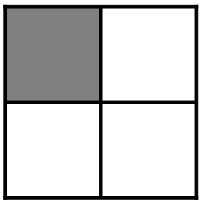

$\frac{\quad}{\quad}$

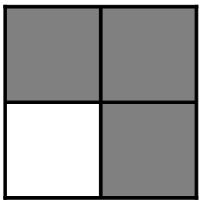

$\frac{\quad}{\quad}$

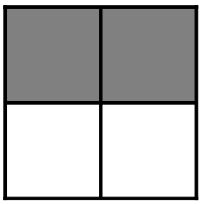

$\frac{\quad}{\quad}$

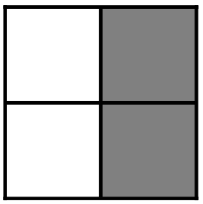

$\frac{\quad}{\quad}$

Modeling Fourths (A) Answers

Write the correct fraction for each model.

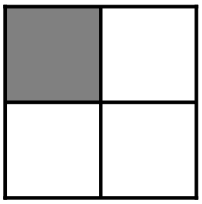

$\frac{1}{4}$

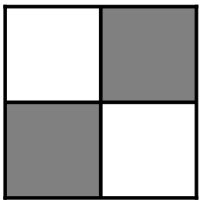

$\frac{2}{4}$

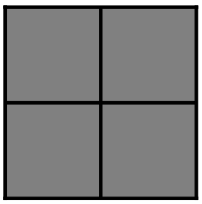

$\frac{4}{4}$

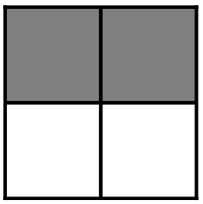

$\frac{2}{4}$

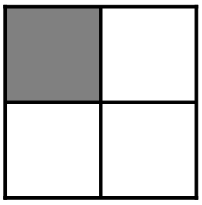

$\frac{1}{4}$

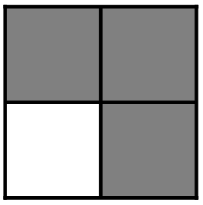

$\frac{3}{4}$

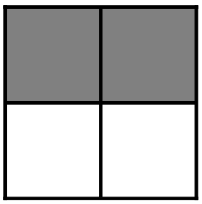

$\frac{2}{4}$

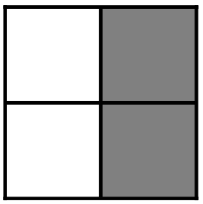

$\frac{2}{4}$

Modeling Fourths (B)

Write the correct fraction for each model.

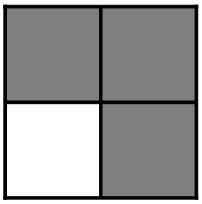

$\frac{3}{4}$

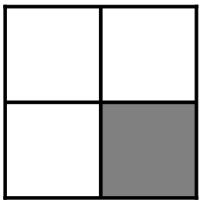

$\frac{\_\_\_}{4}$

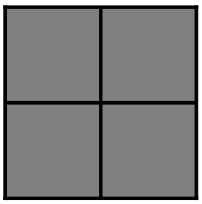

$\frac{\_\_\_}{\_\_\_}$

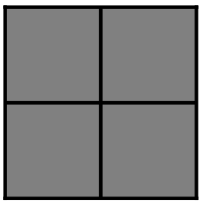

$\frac{\_\_\_}{\_\_\_}$

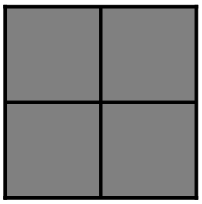

$\frac{\_\_\_}{\_\_\_}$

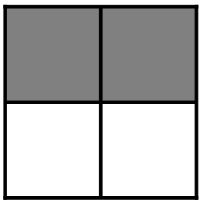

$\frac{\_\_\_}{\_\_\_}$

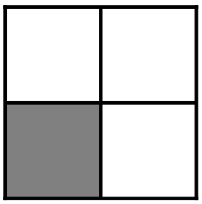

$\frac{\_\_\_}{\_\_\_}$

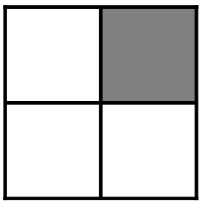

$\frac{\_\_\_}{\_\_\_}$

Modeling Fourths (B) Answers

Write the correct fraction for each model.

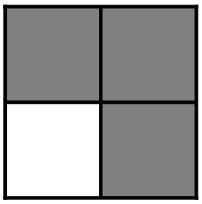

$\frac{3}{4}$

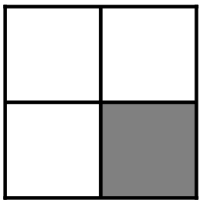

$\frac{1}{4}$

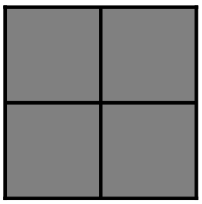

$\frac{4}{4}$

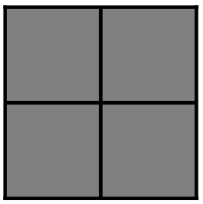

$\frac{4}{4}$

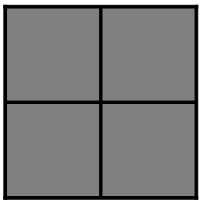

$\frac{4}{4}$

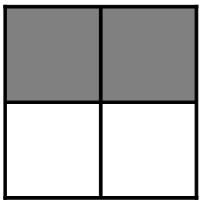

$\frac{2}{4}$

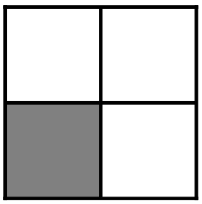

$\frac{1}{4}$

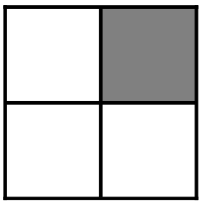

$\frac{1}{4}$

Modeling Fourths (C)

Write the correct fraction for each model.

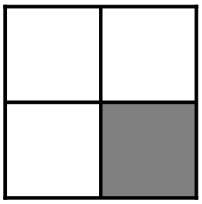

$\frac{1}{4}$

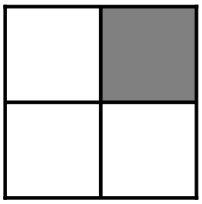

$\frac{\_\_\_}{4}$

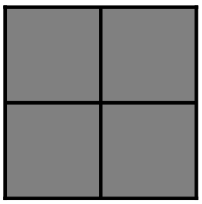

$\frac{\_\_\_}{\_\_\_}$

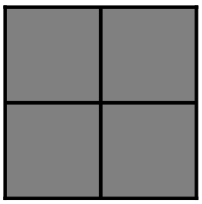

$\frac{\_\_\_}{\_\_\_}$

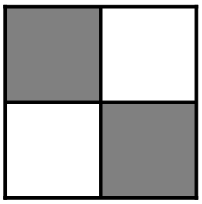

$\frac{\_\_\_}{\_\_\_}$

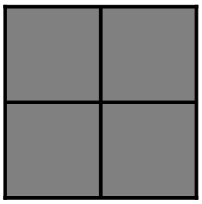

$\frac{\_\_\_}{\_\_\_}$

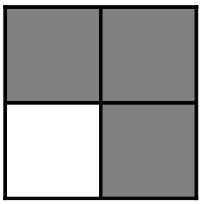

$\frac{\_\_\_}{\_\_\_}$

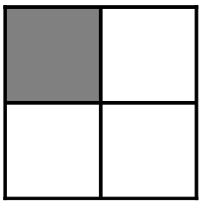

$\frac{\_\_\_}{\_\_\_}$

Modeling Fourths (C) Answers

Write the correct fraction for each model.

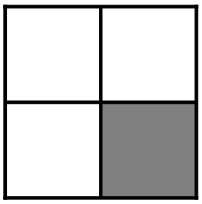

$\frac{1}{4}$

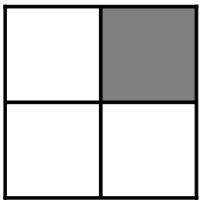

$\frac{1}{4}$

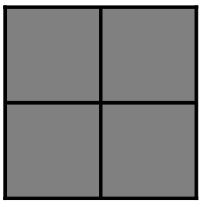

$\frac{4}{4}$

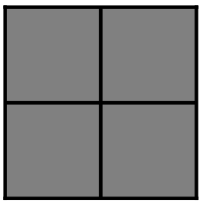

$\frac{4}{4}$

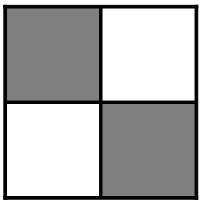

$\frac{2}{4}$

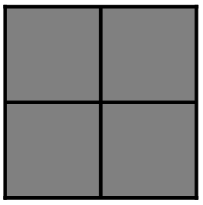

$\frac{4}{4}$

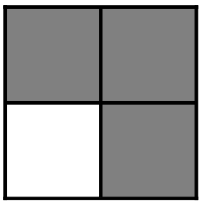

$\frac{3}{4}$

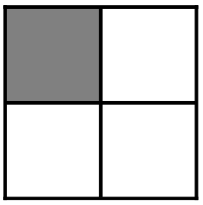

$\frac{1}{4}$

Modeling Fourths (D)

Write the correct fraction for each model.

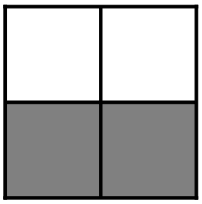

$\frac{2}{4}$

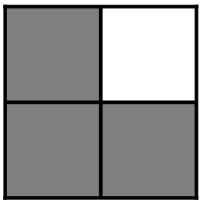

$\frac{\_\_\_}{4}$

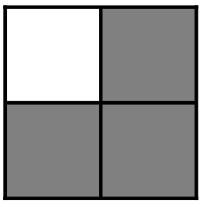

$\frac{\_\_\_}{\_\_\_}$

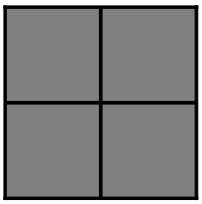

$\frac{\_\_\_}{\_\_\_}$

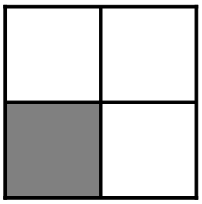

$\frac{\_\_\_}{\_\_\_}$

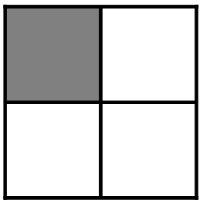

$\frac{\_\_\_}{\_\_\_}$

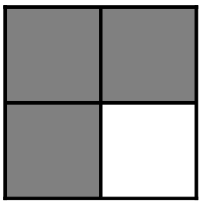

$\frac{\_\_\_}{\_\_\_}$

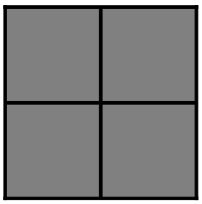

$\frac{\_\_\_}{\_\_\_}$

Modeling Fourths (D) Answers

Write the correct fraction for each model.

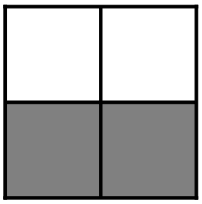

$\frac{2}{4}$

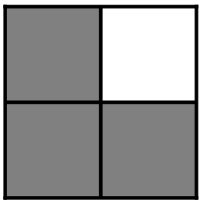

$\frac{3}{4}$

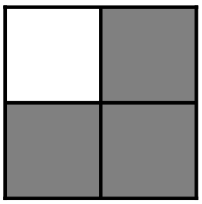

$\frac{3}{4}$

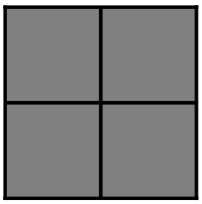

$\frac{4}{4}$

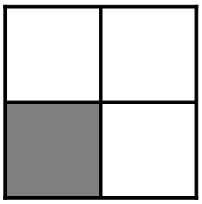

$\frac{1}{4}$

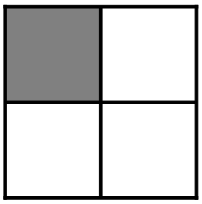

$\frac{1}{4}$

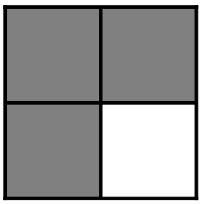

$\frac{3}{4}$

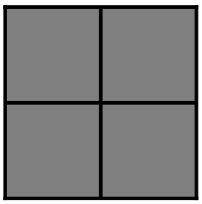

$\frac{4}{4}$

Modeling Fourths (E)

Write the correct fraction for each model.

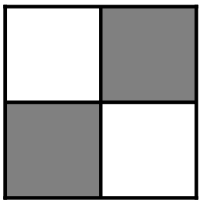

$\frac{2}{4}$

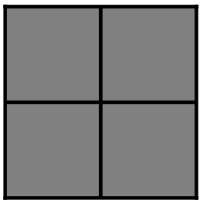

$\frac{\_\_\_}{4}$

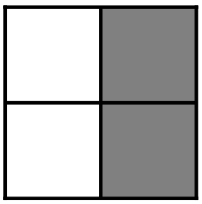

$\frac{\_\_\_}{\_\_\_}$

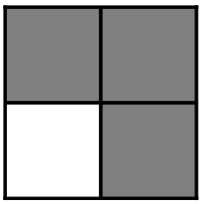

$\frac{\_\_\_}{\_\_\_}$

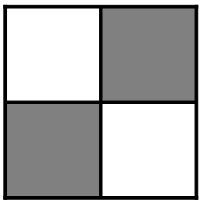

$\frac{\_\_\_}{\_\_\_}$

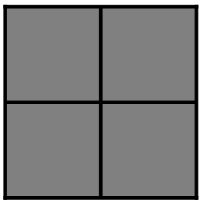

$\frac{\_\_\_}{\_\_\_}$

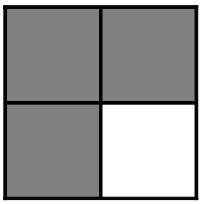

$\frac{\_\_\_}{\_\_\_}$

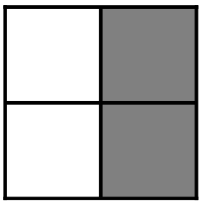

$\frac{\_\_\_}{\_\_\_}$

Modeling Fourths (E) Answers

Write the correct fraction for each model.

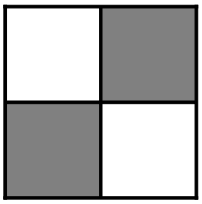

$\frac{2}{4}$

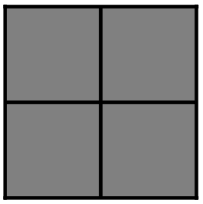

$\frac{4}{4}$

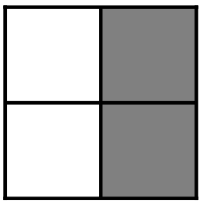

$\frac{2}{4}$

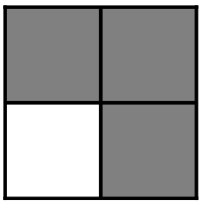

$\frac{3}{4}$

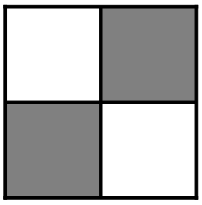

$\frac{2}{4}$

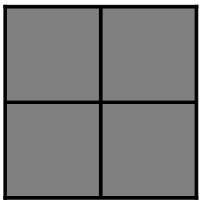

$\frac{4}{4}$

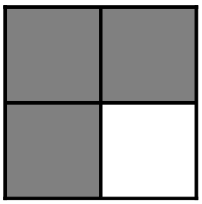

$\frac{3}{4}$

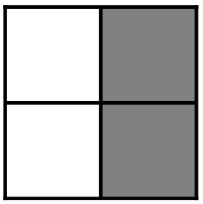

$\frac{2}{4}$

Modeling Fourths (F)

Write the correct fraction for each model.

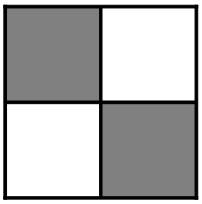

$\frac{2}{4}$

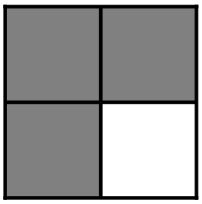

$\frac{\_\_\_}{4}$

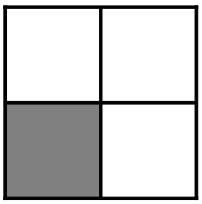

$\frac{\_\_\_}{\_\_\_}$

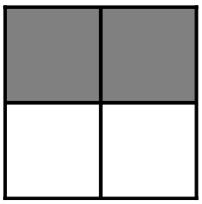

$\frac{\_\_\_}{\_\_\_}$

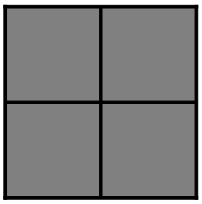

$\frac{\_\_\_}{\_\_\_}$

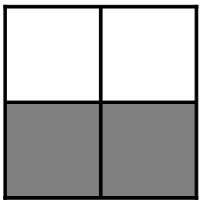

$\frac{\_\_\_}{\_\_\_}$

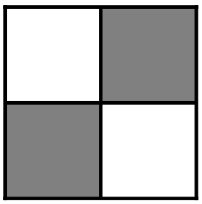

$\frac{\_\_\_}{\_\_\_}$

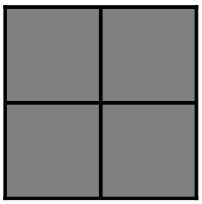

$\frac{\_\_\_}{\_\_\_}$

Modeling Fourths (F) Answers

Write the correct fraction for each model.

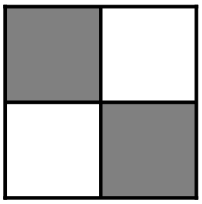

$\frac{2}{4}$

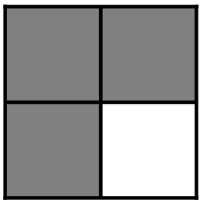

$\frac{3}{4}$

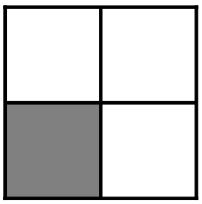

$\frac{1}{4}$

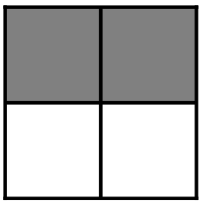

$\frac{2}{4}$

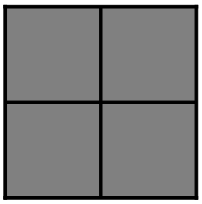

$\frac{4}{4}$

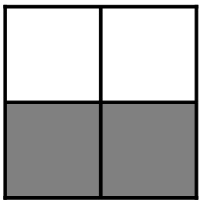

$\frac{2}{4}$

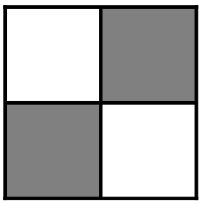

$\frac{2}{4}$

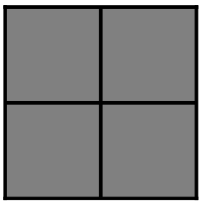

$\frac{4}{4}$

Modeling Fourths (G)

Write the correct fraction for each model.

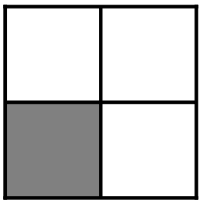

$\frac{1}{4}$

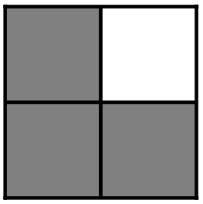

$\frac{\_\_\_}{4}$

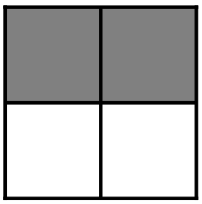

$\frac{\_\_\_}{\_\_\_}$

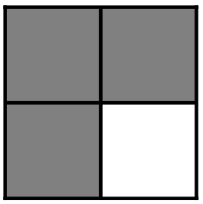

$\frac{\_\_\_}{\_\_\_}$

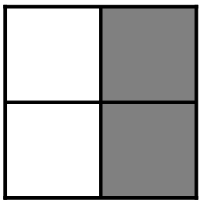

$\frac{\_\_\_}{\_\_\_}$

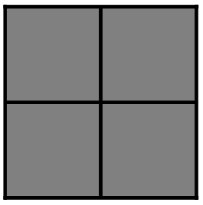

$\frac{\_\_\_}{\_\_\_}$

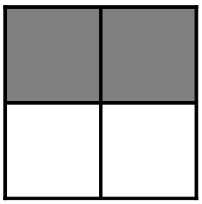

$\frac{\_\_\_}{\_\_\_}$

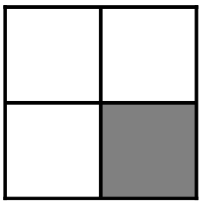

$\frac{\_\_\_}{\_\_\_}$

Modeling Fourths (G) Answers

Write the correct fraction for each model.

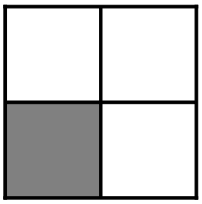

$\frac{1}{4}$

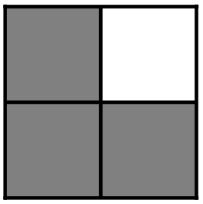

$\frac{3}{4}$

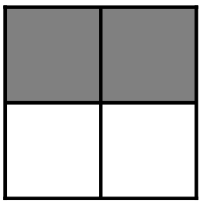

$\frac{2}{4}$

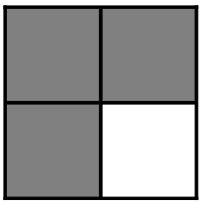

$\frac{3}{4}$

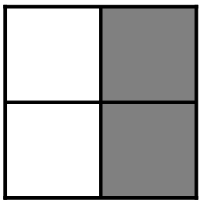

$\frac{2}{4}$

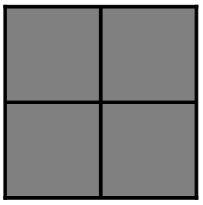

$\frac{4}{4}$

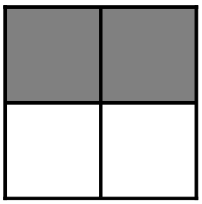

$\frac{2}{4}$

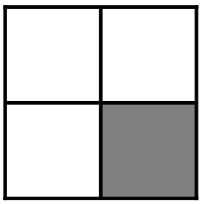

$\frac{1}{4}$

Modeling Fourths (H)

Write the correct fraction for each model.

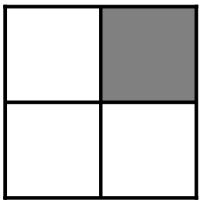

$\frac{1}{4}$

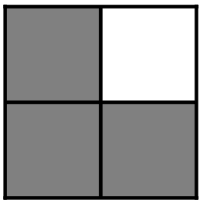

$\frac{\_\_\_}{4}$

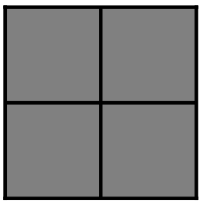

$\frac{\_\_\_}{\_\_\_}$

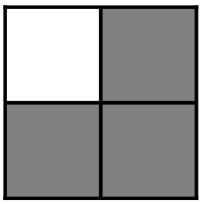

$\frac{\_\_\_}{\_\_\_}$

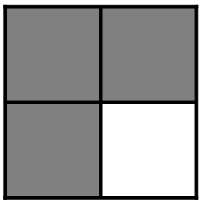

$\frac{\_\_\_}{\_\_\_}$

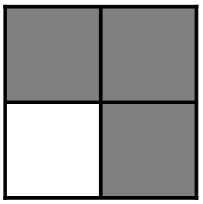

$\frac{\_\_\_}{\_\_\_}$

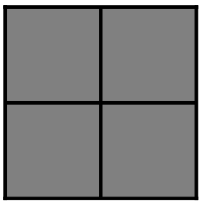

$\frac{\_\_\_}{\_\_\_}$

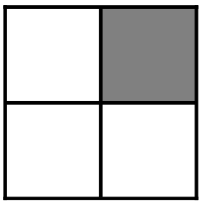

$\frac{\_\_\_}{\_\_\_}$

Modeling Fourths (H) Answers

Write the correct fraction for each model.

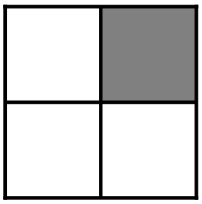

$\frac{1}{4}$

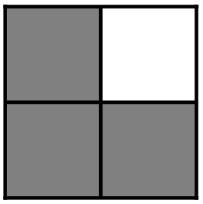

$\frac{3}{4}$

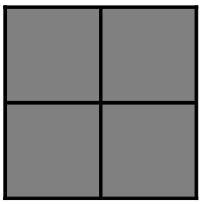

$\frac{4}{4}$

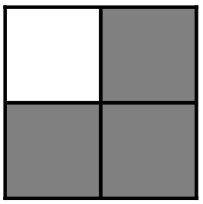

$\frac{3}{4}$

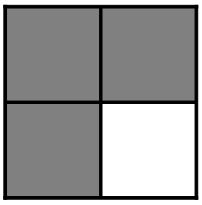

$\frac{3}{4}$

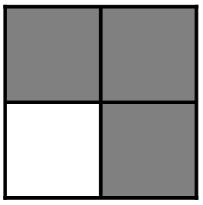

$\frac{3}{4}$

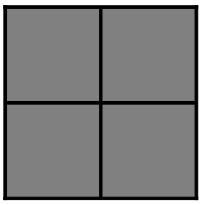

$\frac{4}{4}$

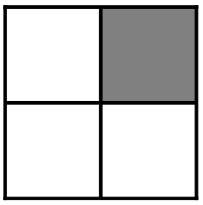

$\frac{1}{4}$

Modeling Fourths (I)

Write the correct fraction for each model.

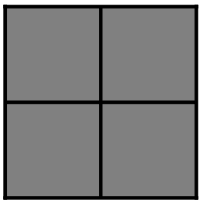

$\frac{4}{4}$

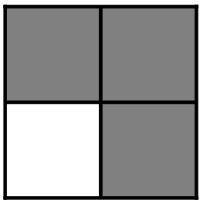

$\frac{\_\_\_}{4}$

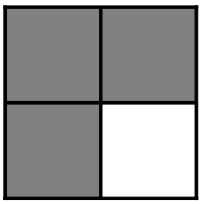

$\frac{\_\_\_}{\_\_\_}$

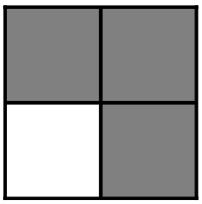

$\frac{\_\_\_}{\_\_\_}$

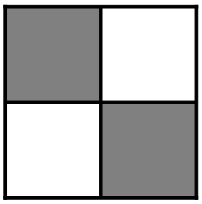

$\frac{\_\_\_}{\_\_\_}$

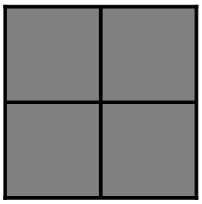

$\frac{\_\_\_}{\_\_\_}$

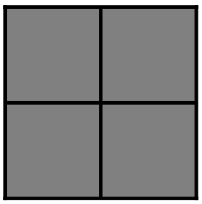

$\frac{\_\_\_}{\_\_\_}$

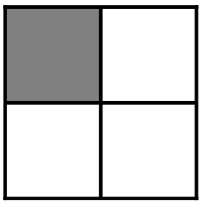

$\frac{\_\_\_}{\_\_\_}$

Modeling Fourths (I) Answers

Write the correct fraction for each model.

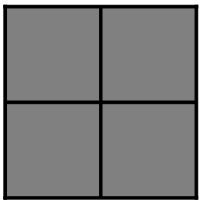

$\frac{4}{4}$

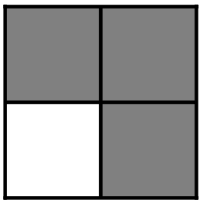

$\frac{3}{4}$

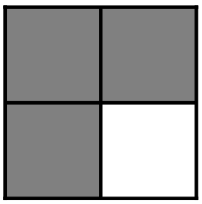

$\frac{3}{4}$

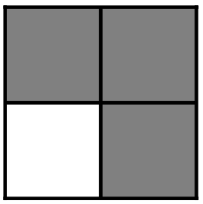

$\frac{3}{4}$

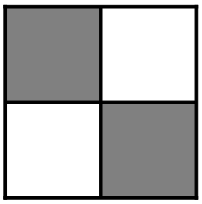

$\frac{2}{4}$

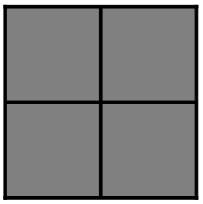

$\frac{4}{4}$

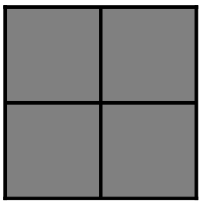

$\frac{4}{4}$

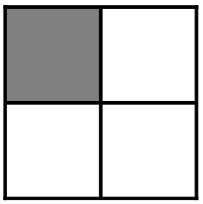

$\frac{1}{4}$

Modeling Fourths (J)

Write the correct fraction for each model.

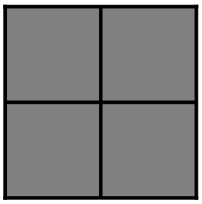

$\frac{4}{4}$

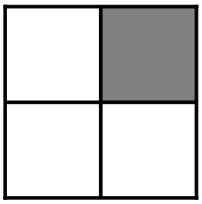

$\frac{\quad}{4}$

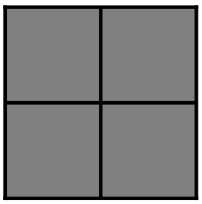

$\frac{\quad}{\quad}$

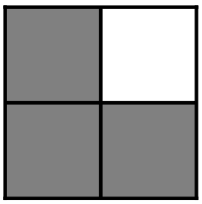

$\frac{\quad}{\quad}$

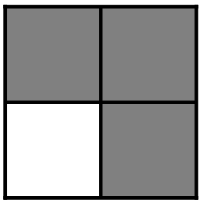

$\frac{\quad}{\quad}$

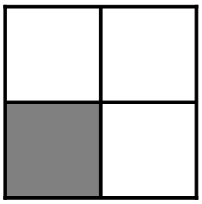

$\frac{\quad}{\quad}$

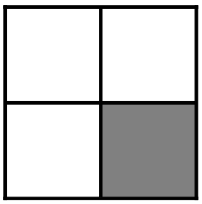

$\frac{\quad}{\quad}$

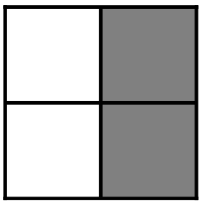

$\frac{\quad}{\quad}$

Modeling Fourths (J) Answers

Write the correct fraction for each model.

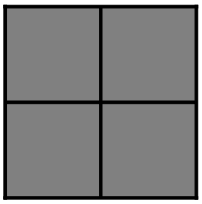

$\frac{4}{4}$

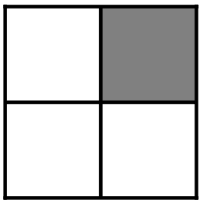

$\frac{1}{4}$

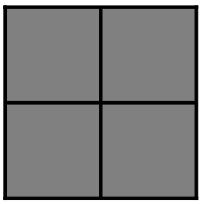

$\frac{4}{4}$

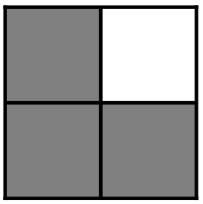

$\frac{3}{4}$

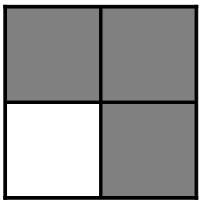

$\frac{3}{4}$

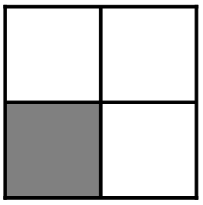

$\frac{1}{4}$

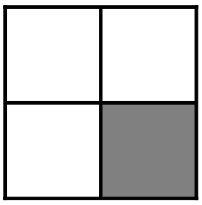

$\frac{1}{4}$

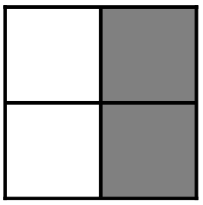

$\frac{2}{4}$