Parts of a Group (A)

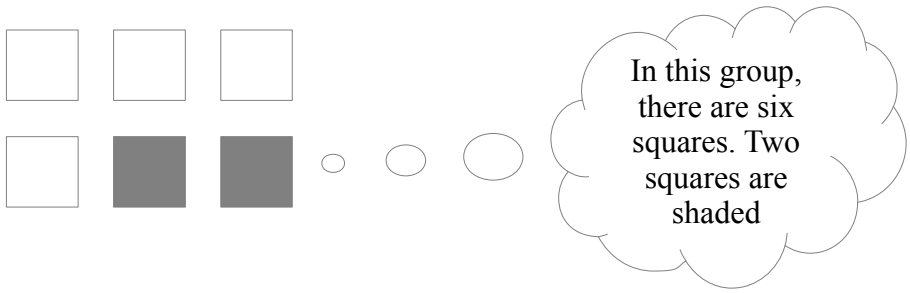

$\frac{2}{6}$ squares shaded
squares in group

For each group, tell how many shapes are shaded.

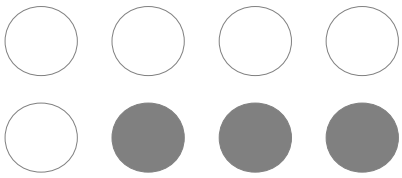

___

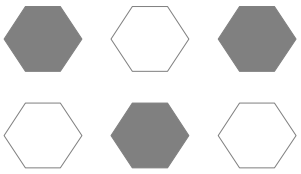

___

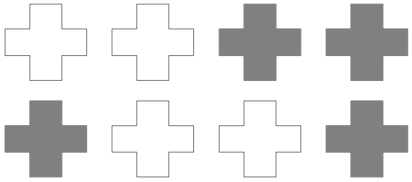

___

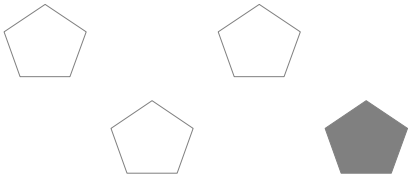

___

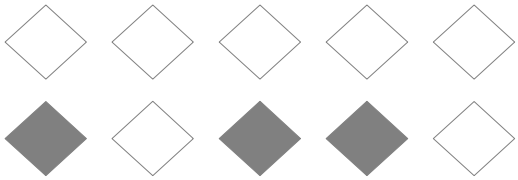

___

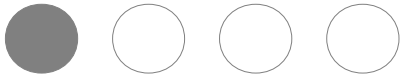

___

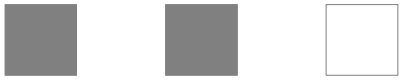

___

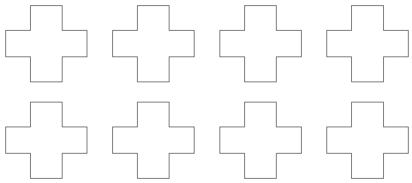

___

Jenny colored five of the triangles in a group of seven triangles.
What fraction could she write? ___