Parts of a Group (D)

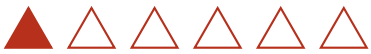

In this group
there are 6 shapes
and 1 is filled in.

$$\frac{\text{1 shape filled in}}{\text{6 shapes in group}} = \frac{1}{6}$$

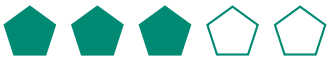

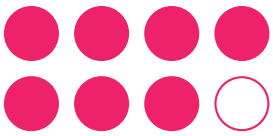

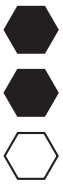

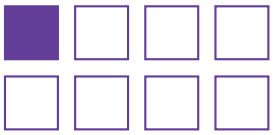

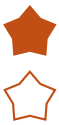

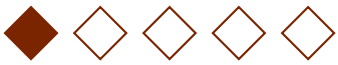

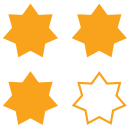

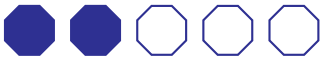

Write a fraction for each of the following models.

Parts of a Group (D) Answers

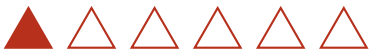

In this group
there are 6 shapes
and 1 is filled in.

$$\frac{\text{1 shape filled in}}{\text{6 shapes in group}} = \frac{1}{6}$$

Write a fraction for each of the following models.

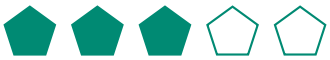

$\frac{3}{5}$

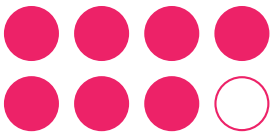

$\frac{7}{8}$

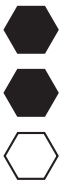

$\frac{2}{3}$

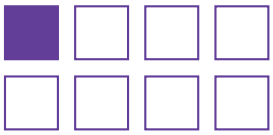

$\frac{1}{8}$

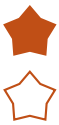

$\frac{1}{2}$

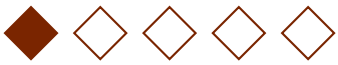

$\frac{1}{5}$

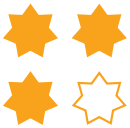

$\frac{3}{4}$

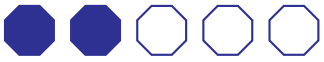

$\frac{2}{5}$