Parts of a Group (D)

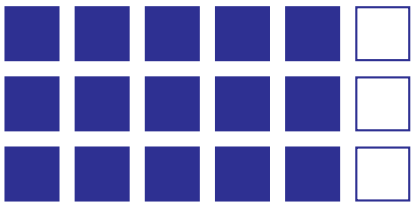

In this group there are 18 shapes and 15 are filled in.

$$\frac{\text{15 shapes filled in}}{\text{18 shapes in group}} = \frac{15}{18} = \frac{5}{6}$$

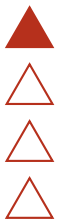

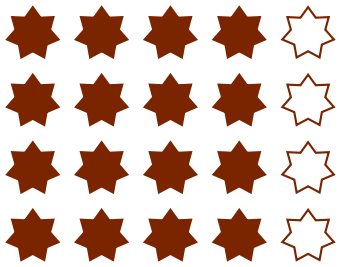

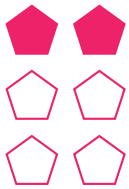

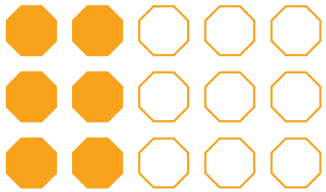

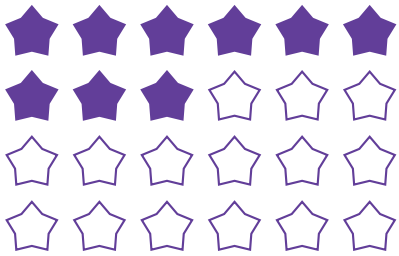

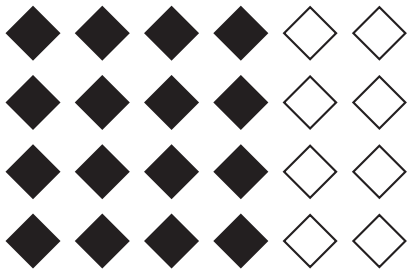

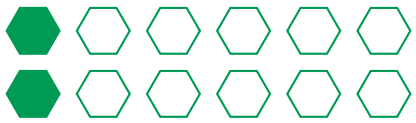

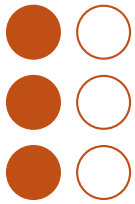

Write a fraction for each of the following models.

Parts of a Group (D) Answers

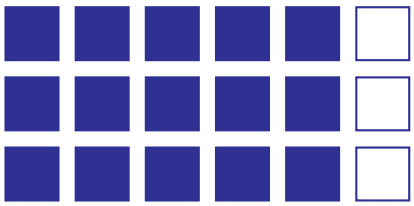

In this group there are 18 shapes and 15 are filled in.

$$\frac{\text{15 shapes filled in}}{\text{18 shapes in group}} = \frac{15}{18} = \frac{5}{6}$$

Write a fraction for each of the following models.

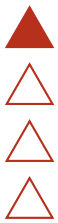

$$\frac{1}{4}$$

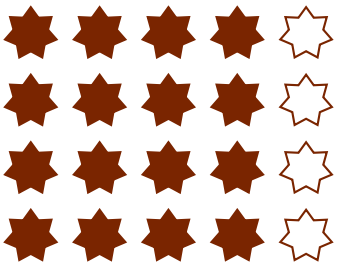

$$\frac{16}{20} = \frac{4}{5}$$

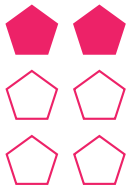

$$\frac{2}{6} = \frac{1}{3}$$

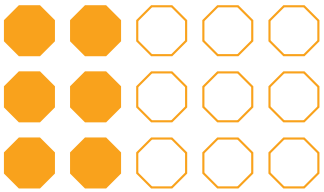

$$\frac{6}{15} = \frac{2}{5}$$

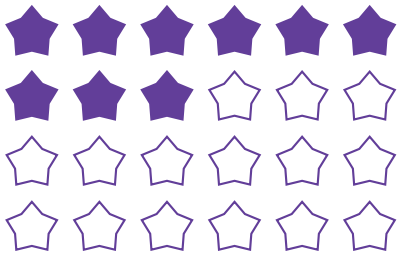

$$\frac{9}{24} = \frac{3}{8}$$

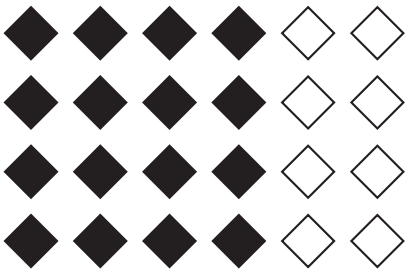

$$\frac{16}{24} = \frac{2}{3}$$

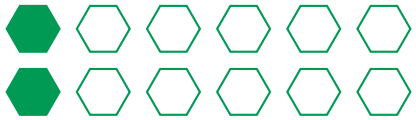

$$\frac{2}{12} = \frac{1}{6}$$

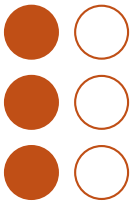

$$\frac{3}{6} = \frac{1}{2}$$