Parts of a Group (A)

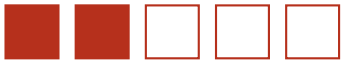

In this group there are 5 shapes and 2 are filled in.

$$\frac{\text{2 shapes filled in}}{\text{5 shapes in group}} = \frac{2}{5}$$

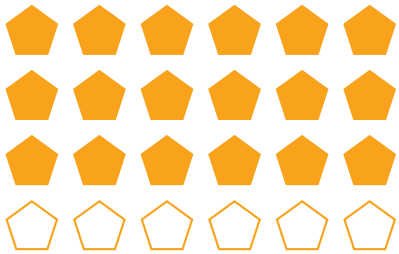

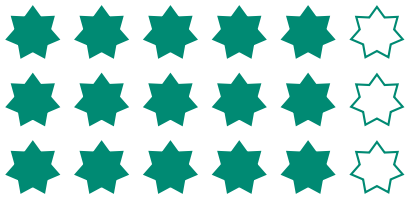

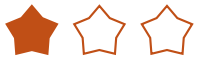

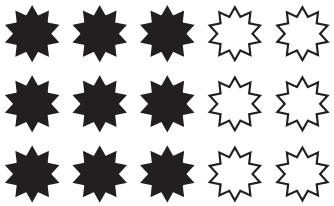

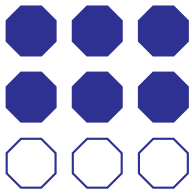

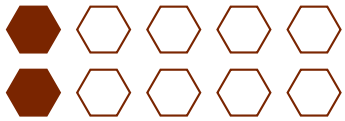

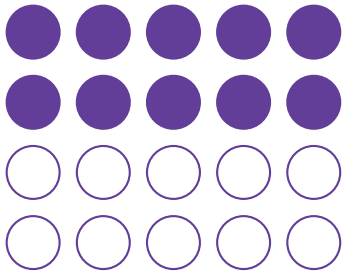

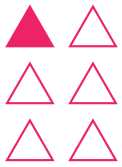

Write a fraction for each of the following models.

Parts of a Group (A) Answers

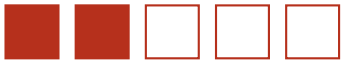

In this group there are 5 shapes and 2 are filled in.

$$\frac{\text{2 shapes filled in}}{\text{5 shapes in group}} = \frac{2}{5}$$

Write a fraction for each of the following models.

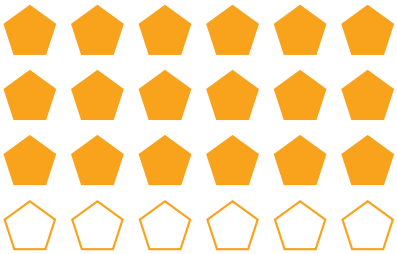

$$\frac{18}{24} = \frac{3}{4}$$

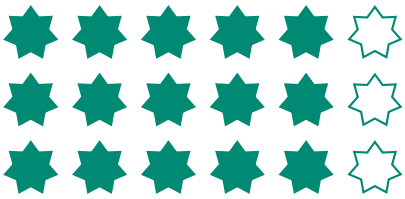

$$\frac{15}{18} = \frac{5}{6}$$

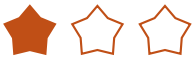

$$\frac{1}{3}$$

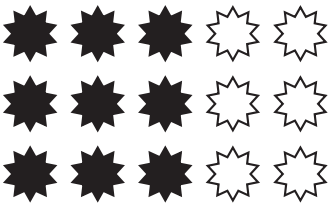

$$\frac{9}{15} = \frac{3}{5}$$

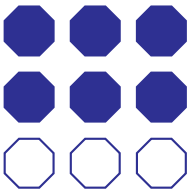

$$\frac{6}{9} = \frac{2}{3}$$

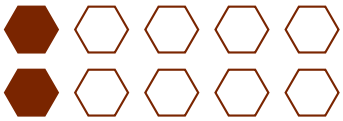

$$\frac{2}{10} = \frac{1}{5}$$

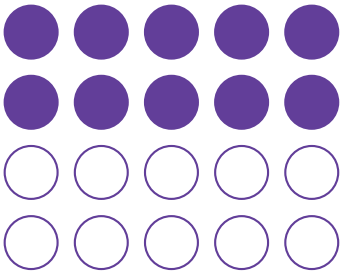

$$\frac{10}{20} = \frac{1}{2}$$

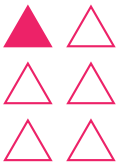

$$\frac{1}{6}$$