Perpendicular Bisectors (A)

Construct the perpendicular bisector for each line segment.

1.

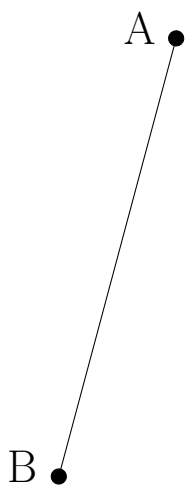

2.

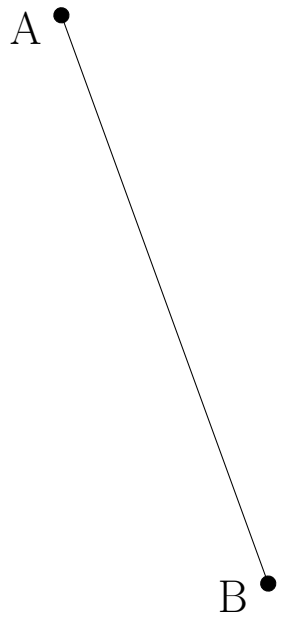

3.

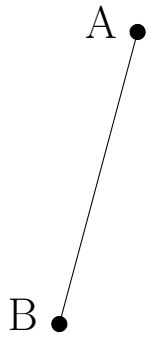

4.

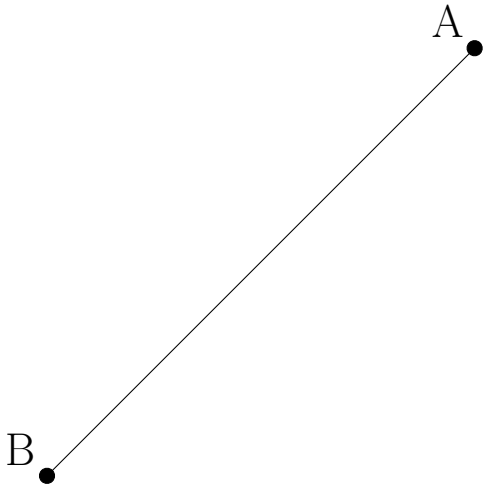