Classifying Pyramids (B)

Name each pyramid based on the shape of its base.

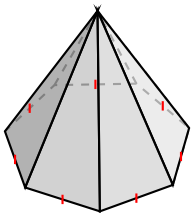

_____

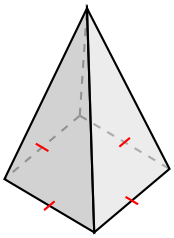

_____

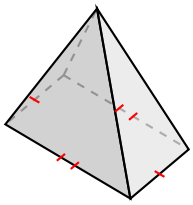

_____

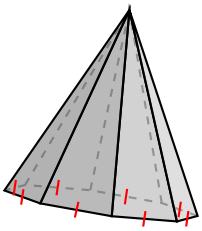

_____

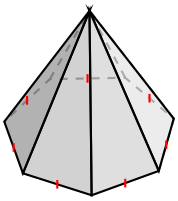

_____

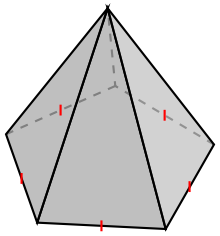

_____

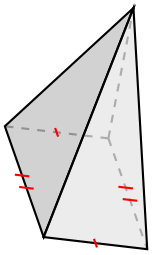

_____

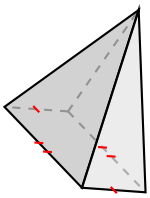

_____

Classifying Pyramids (B) Answers

Name each pyramid based on the shape of its base.

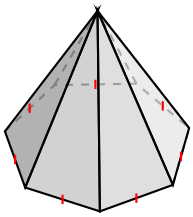

heptagonal pyramid

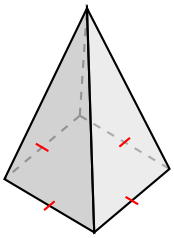

square pyramid

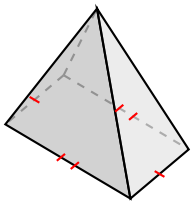

rectangular pyramid

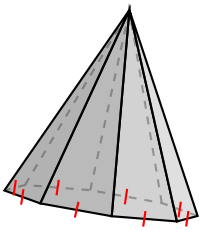

octagonal pyramid

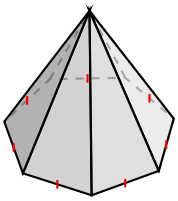

heptagonal pyramid

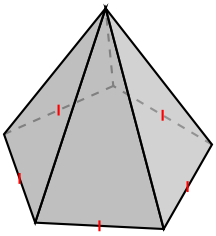

pentagonal pyramid

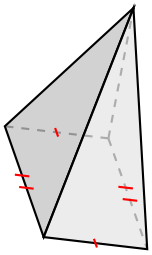

rectangular pyramid

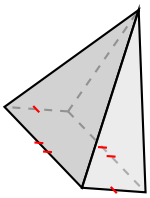

rectangular pyramid