Identifying Angle Types (D)

Name: _____ Date: _____ Score: _____

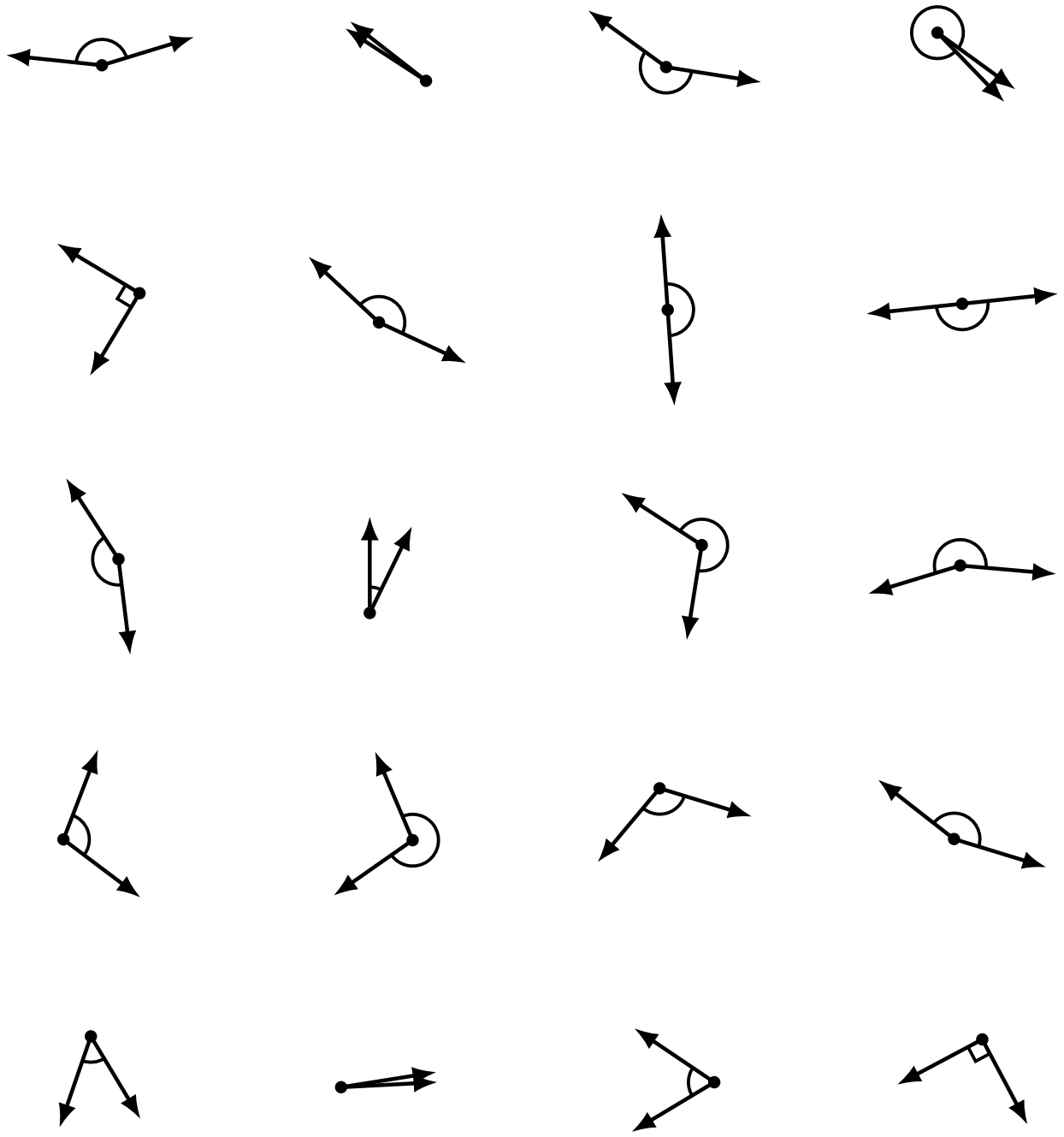

Identify each angle as acute, obtuse, right, straight or reflex.

Identifying Angle Types (D) Answers

Name: _____ Date: _____ Score: _____

Identify each angle as acute, obtuse, right, straight or reflex.

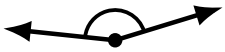

obtuse

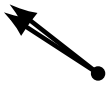

acute

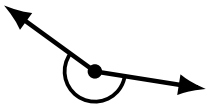

reflex

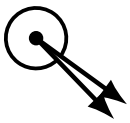

reflex

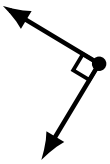

right

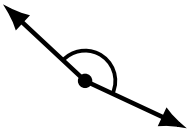

obtuse

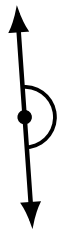

straight

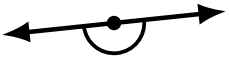

straight

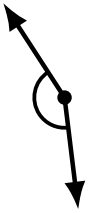

obtuse

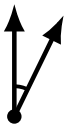

acute

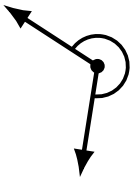

reflex

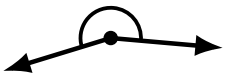

reflex

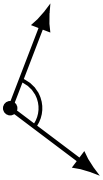

obtuse

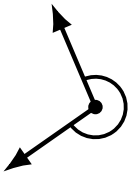

reflex

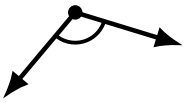

obtuse

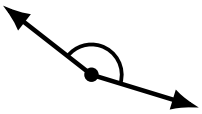

obtuse

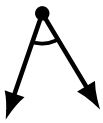

acute

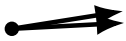

acute

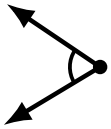

acute

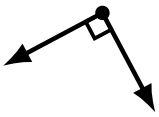

right