# Identifying Angle Types (F)

Name: _____ Date: _____ Score: _____

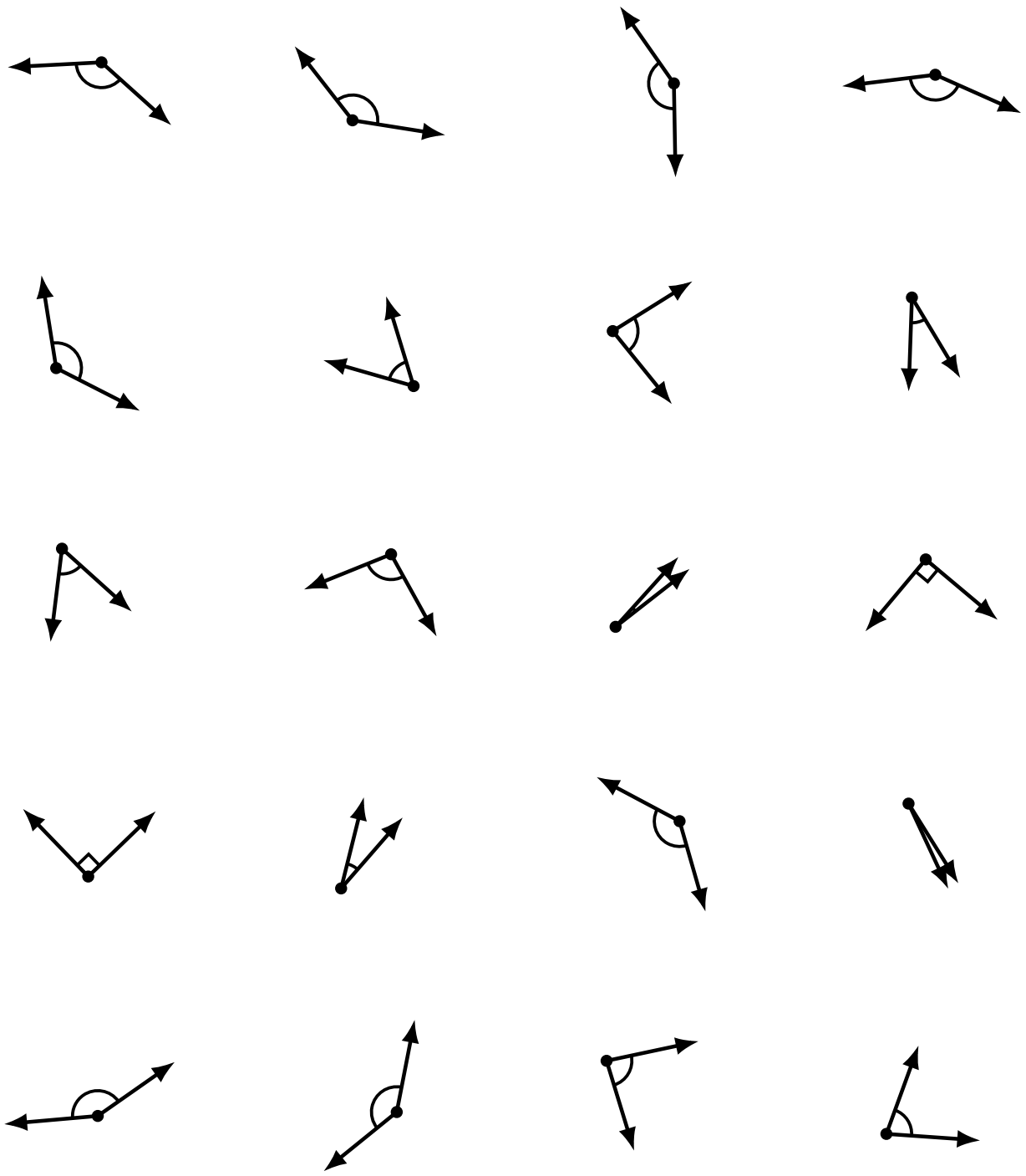

Identify each angle as acute, obtuse or right.

# Identifying Angle Types (F) Answers

Name: _____ Date: _____ Score: _____

Identify each angle as acute, obtuse or right.

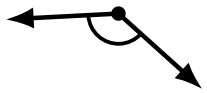

obtuse

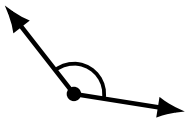

obtuse

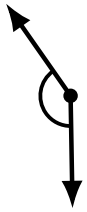

obtuse

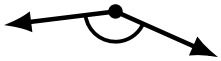

obtuse

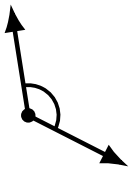

obtuse

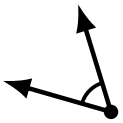

acute

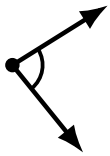

acute

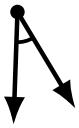

acute

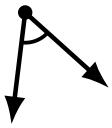

acute

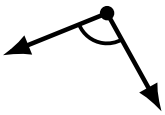

obtuse

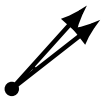

acute

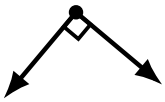

right

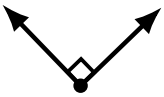

right

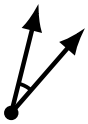

acute

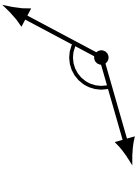

obtuse

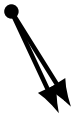

acute

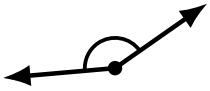

obtuse

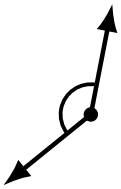

obtuse

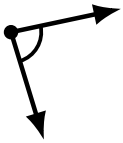

acute

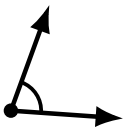

acute