Scale Factor (H)

Name: _____ Date: _____

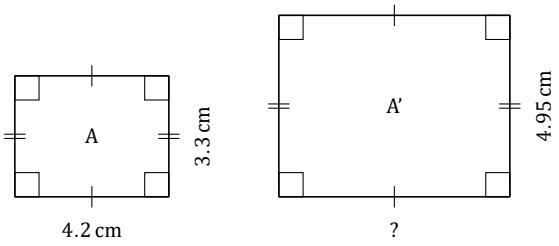

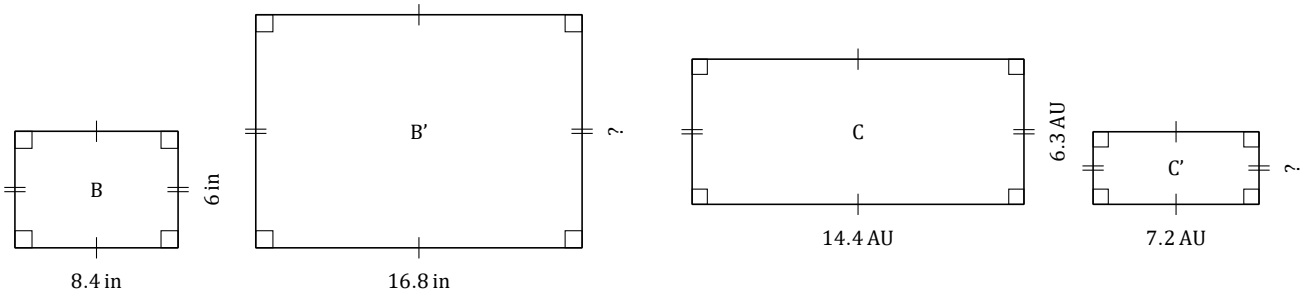

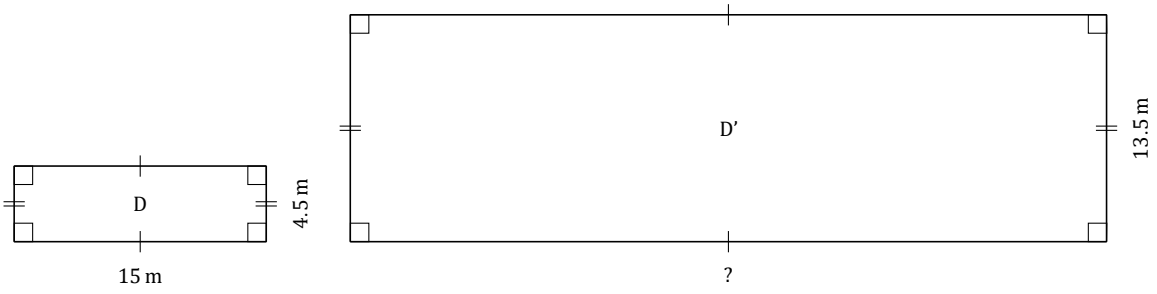

Determine the scale factor for each pair of rectangles and label the missing lengths.

Scale Factor (H) Answers

Name: _____ Date: _____

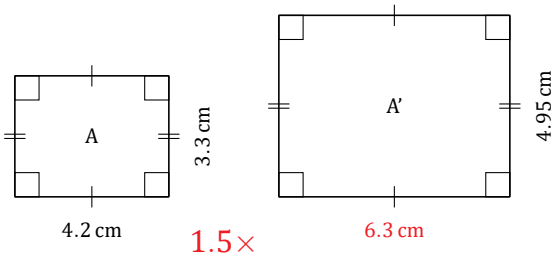

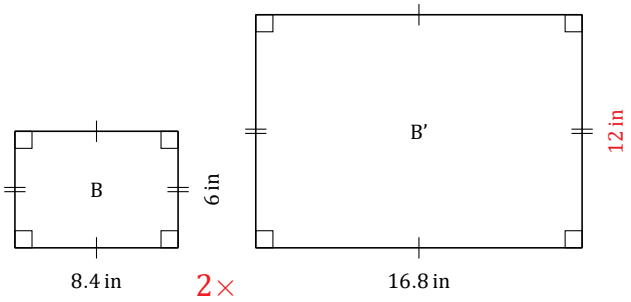

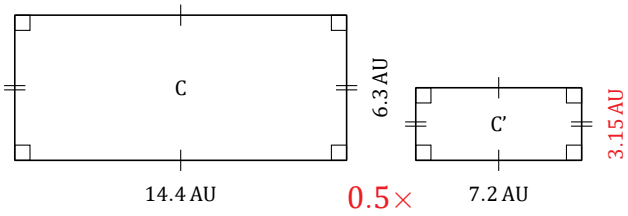

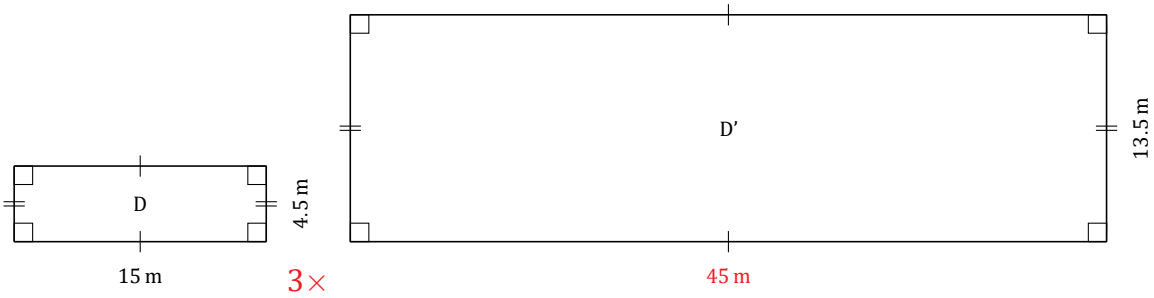

Determine the scale factor for each pair of rectangles and label the missing lengths.