Identifying Shapes (G)

Identify each shape.

1.

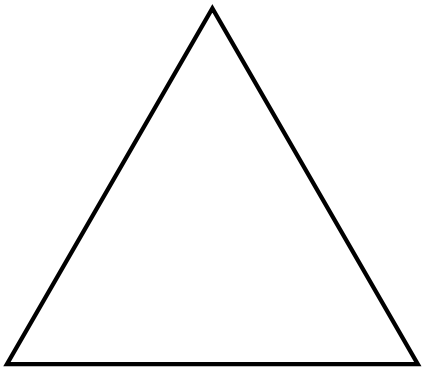

2.

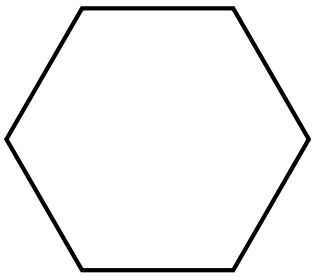

3.

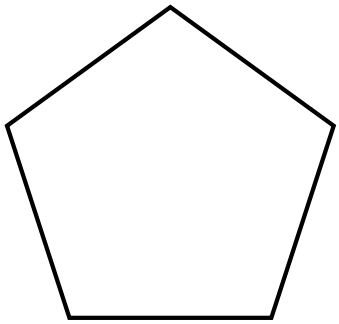

4.

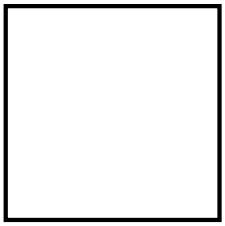

5.

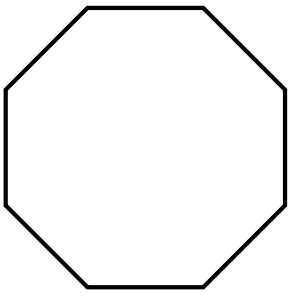

6.

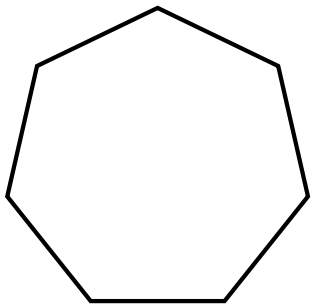

Identifying Shapes (G) Answers

Identify each shape.

1.

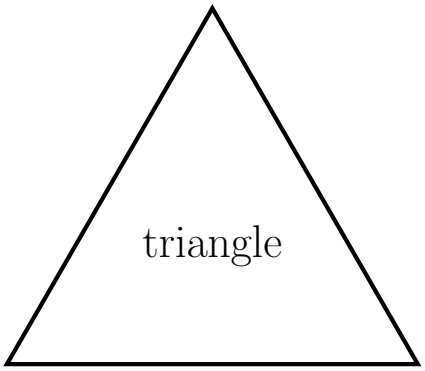

2.

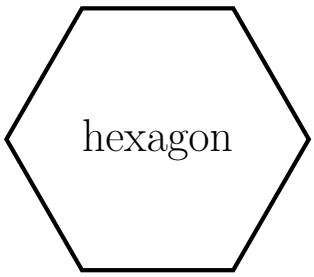

3.

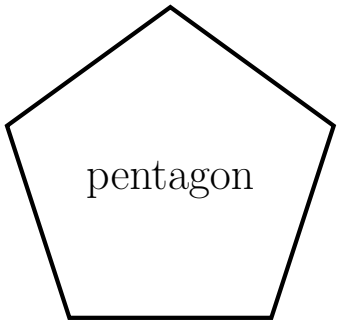

4.

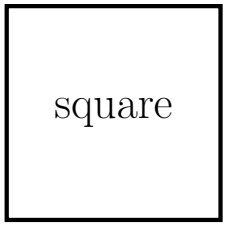

5.

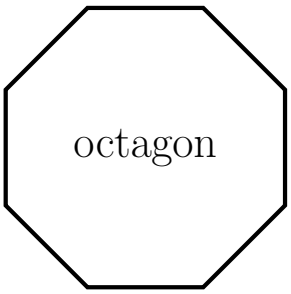

6.

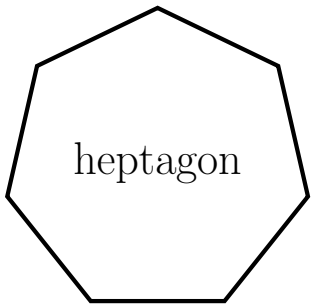