Identifying Shapes (A)

Identify each shape.

1.

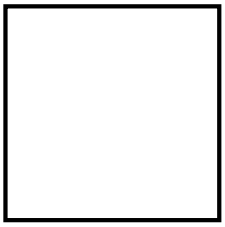

2.

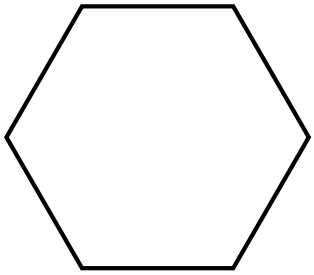

3.

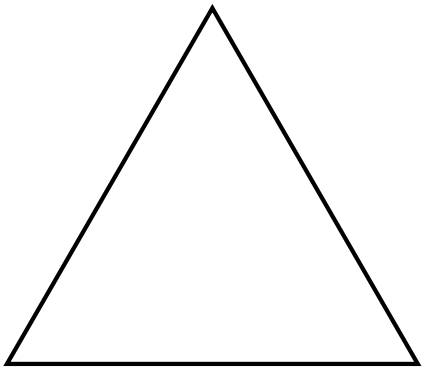

4.

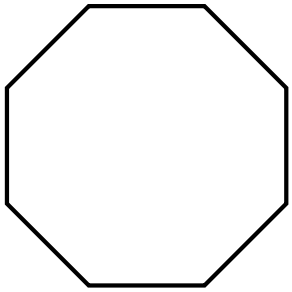

5.

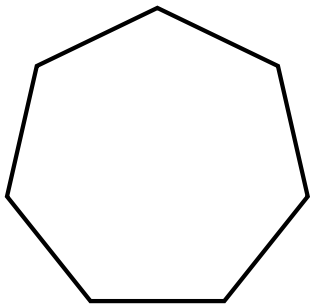

6.

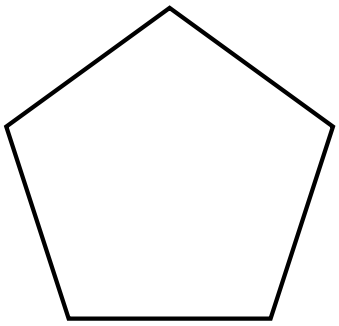

Identifying Shapes (A) Answers

Identify each shape.

1.

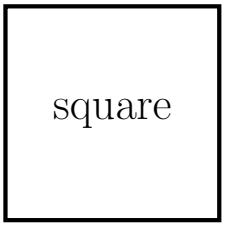

2.

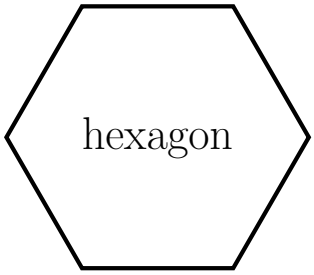

3.

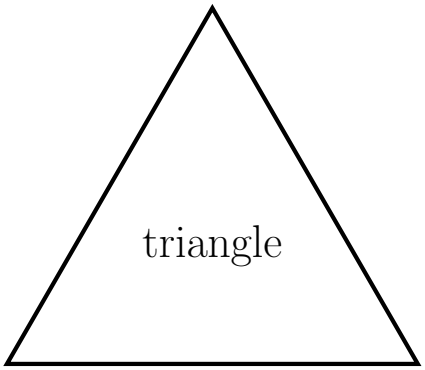

4.

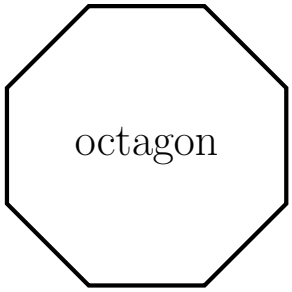

5.

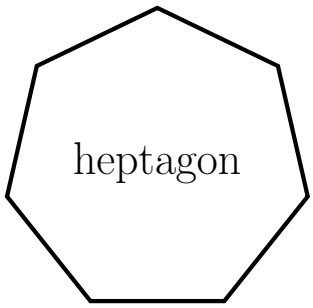

6.

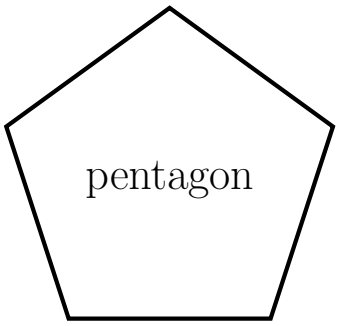

Identifying Shapes (B)

Identify each shape.

1.

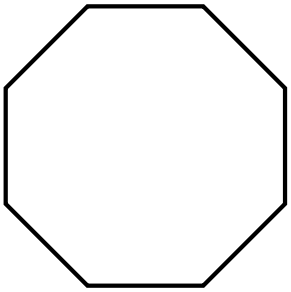

2.

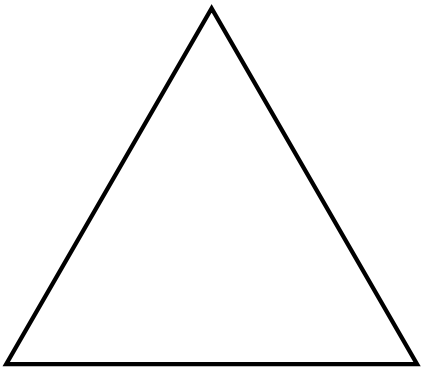

3.

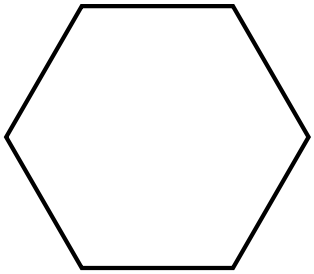

4.

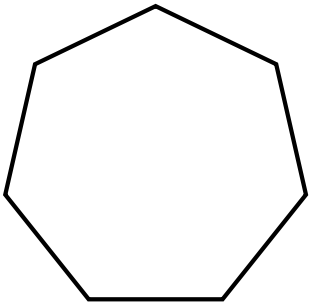

5.

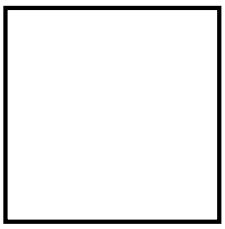

6.

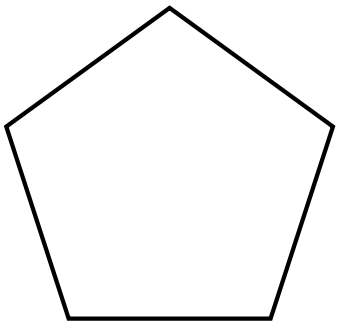

Identifying Shapes (B) Answers

Identify each shape.

1.

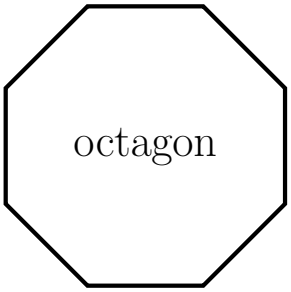

2.

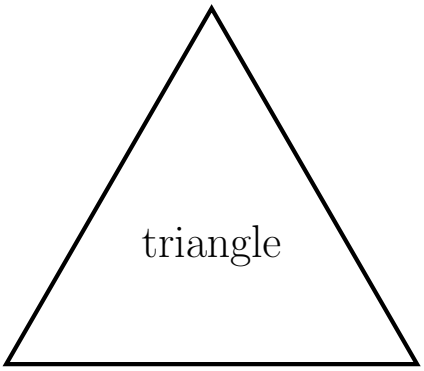

3.

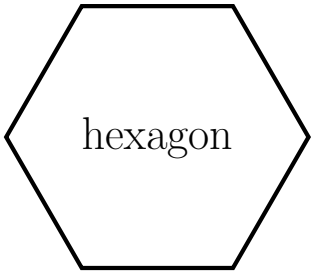

4.

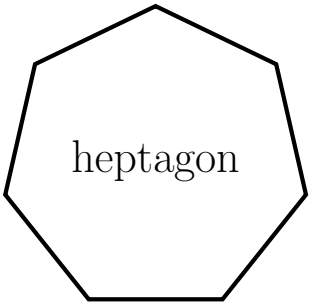

5.

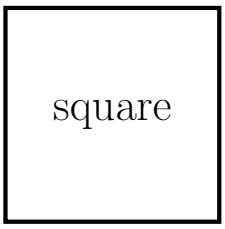

6.

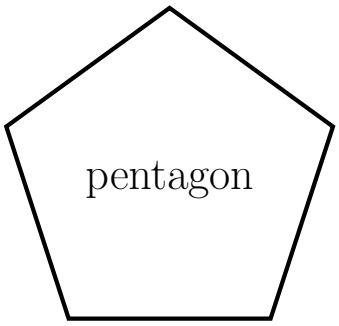

Identifying Shapes (C)

Identify each shape.

1.

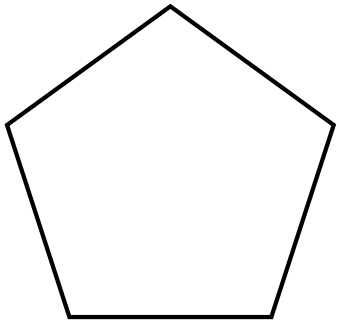

2.

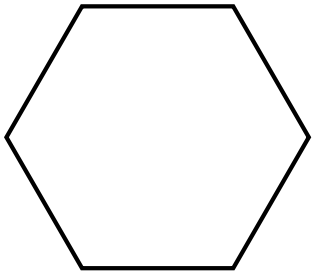

3.

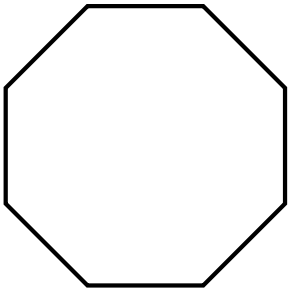

4.

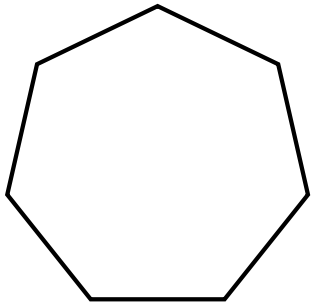

5.

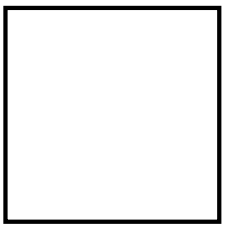

6.

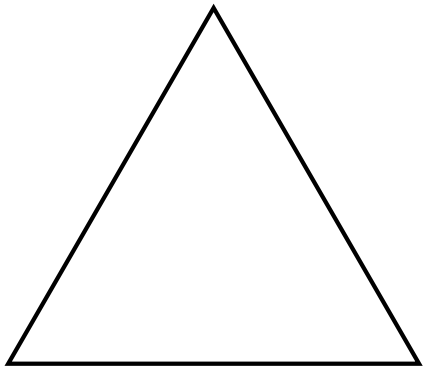

Identifying Shapes (C) Answers

Identify each shape.

1.

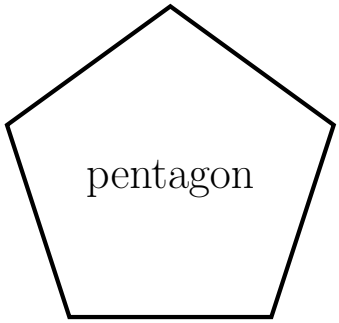

2.

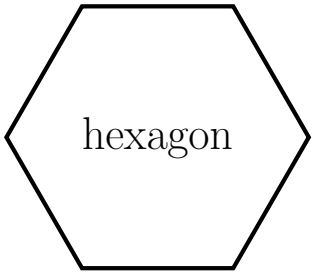

3.

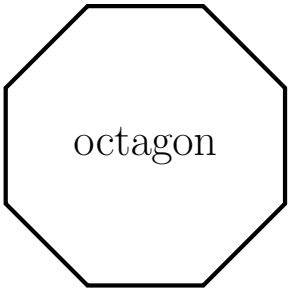

4.

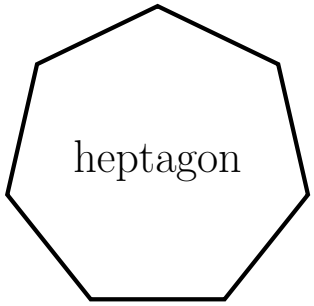

5.

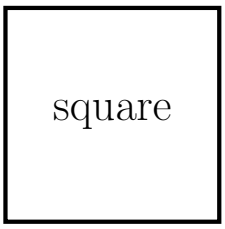

6.

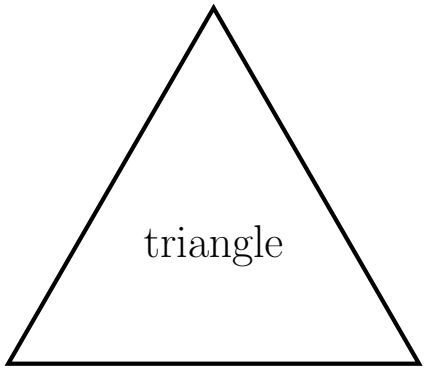

Identifying Shapes (D)

Identify each shape.

1.

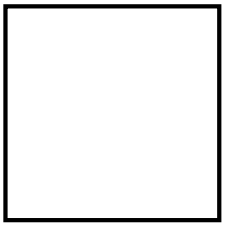

2.

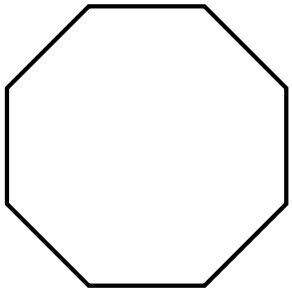

3.

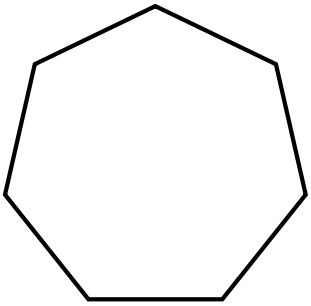

4.

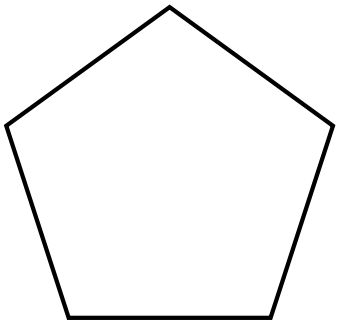

5.

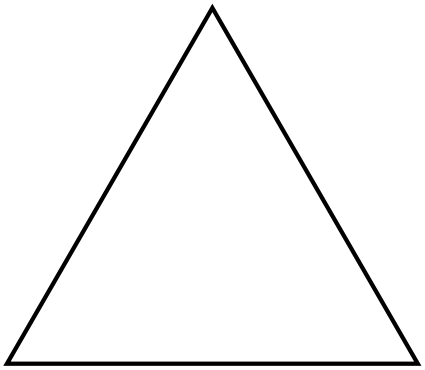

6.

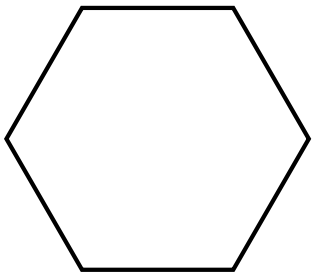

Identifying Shapes (D) Answers

Identify each shape.

1.

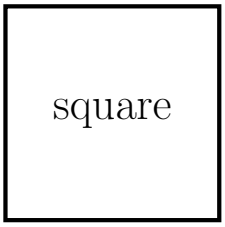

2.

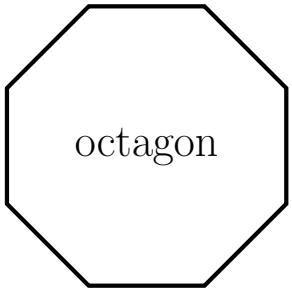

3.

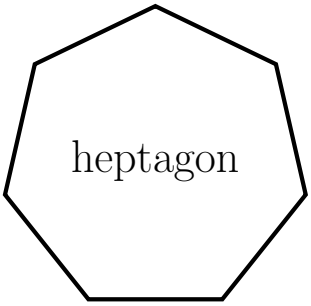

4.

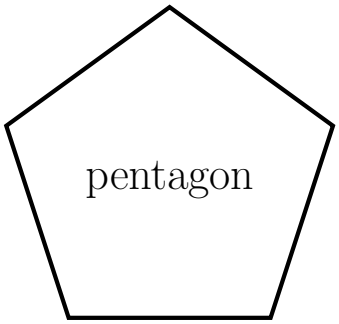

5.

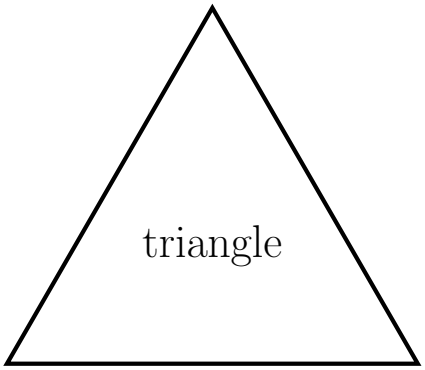

6.

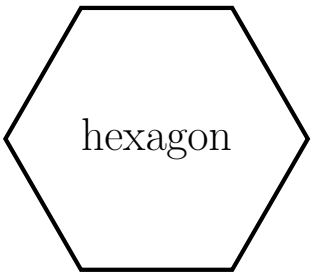

Identifying Shapes (E)

Identify each shape.

1.

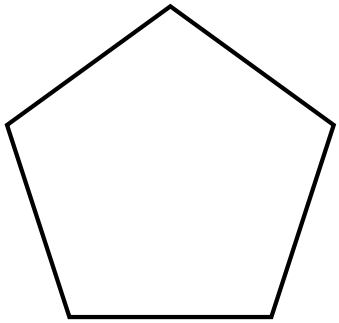

2.

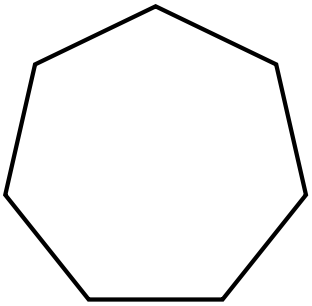

3.

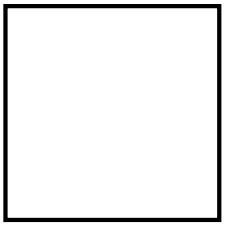

4.

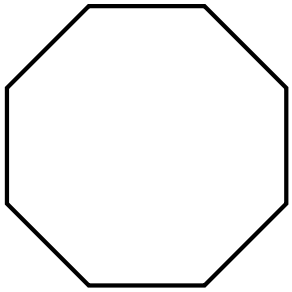

5.

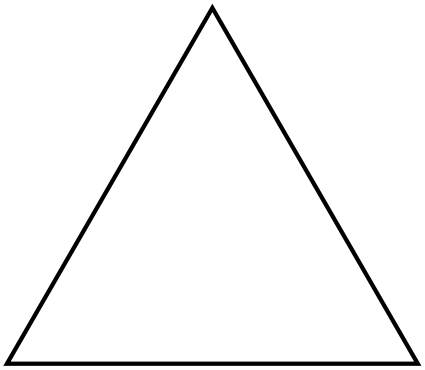

6.

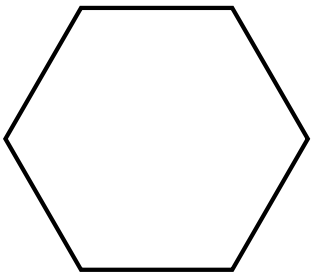

Identifying Shapes (E) Answers

Identify each shape.

1.

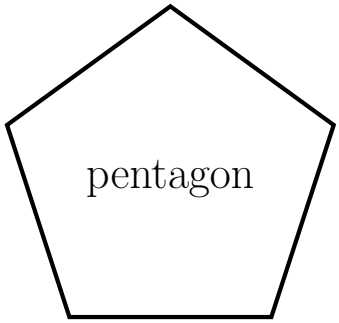

2.

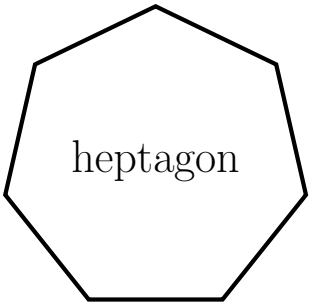

3.

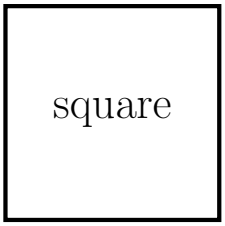

4.

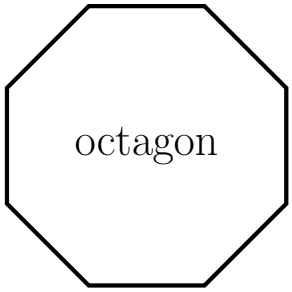

5.

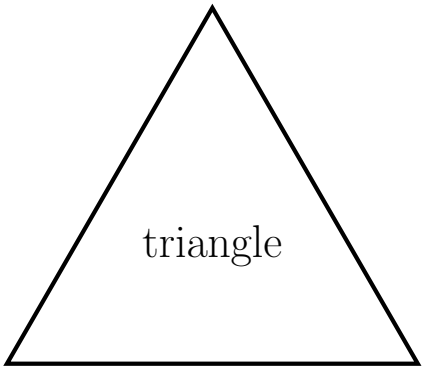

6.

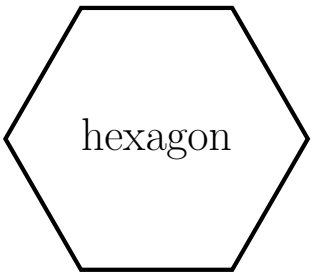

Identifying Shapes (F)

Identify each shape.

1.

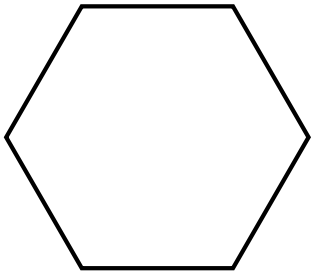

2.

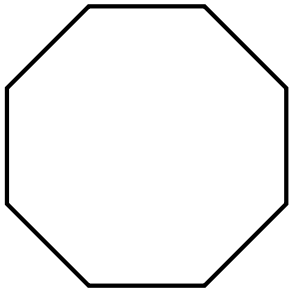

3.

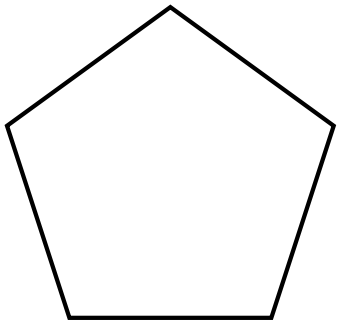

4.

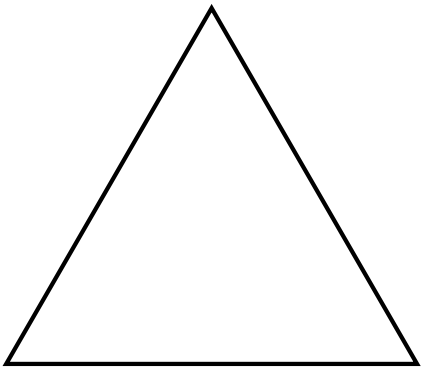

5.

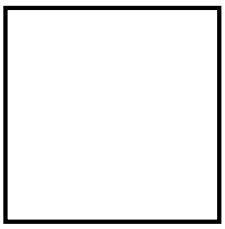

6.

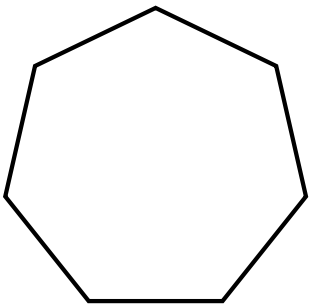

Identifying Shapes (F) Answers

Identify each shape.

1.

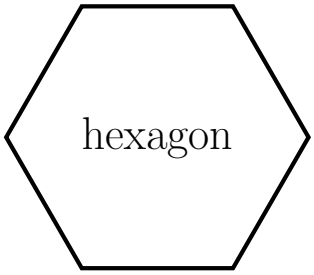

2.

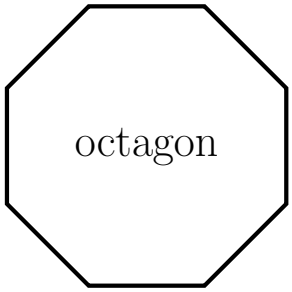

3.

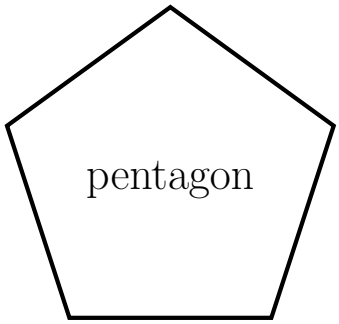

4.

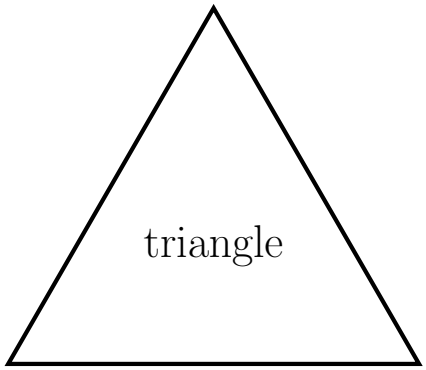

5.

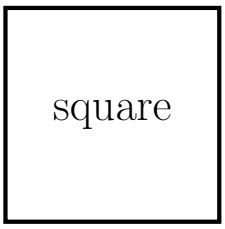

6.

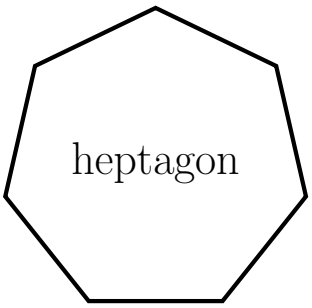

Identifying Shapes (G)

Identify each shape.

1.

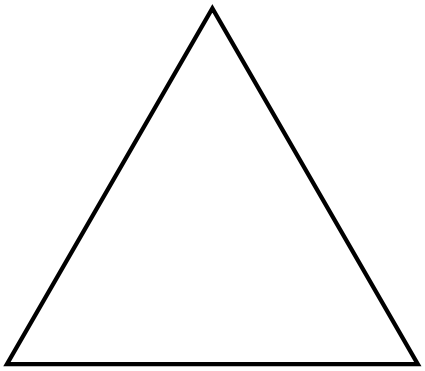

2.

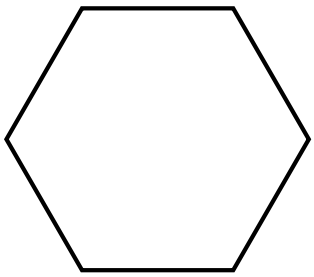

3.

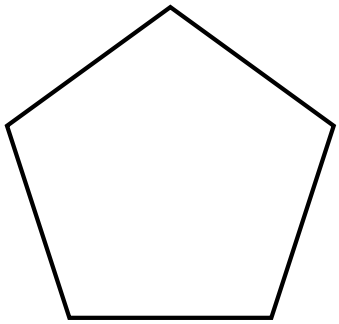

4.

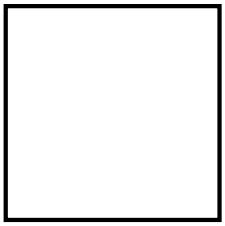

5.

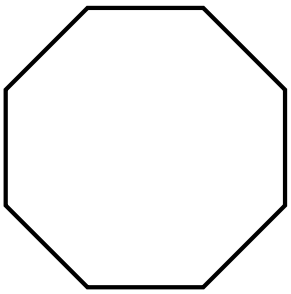

6.

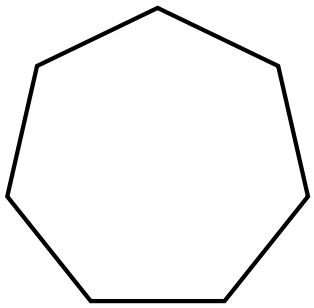

Identifying Shapes (G) Answers

Identify each shape.

1.

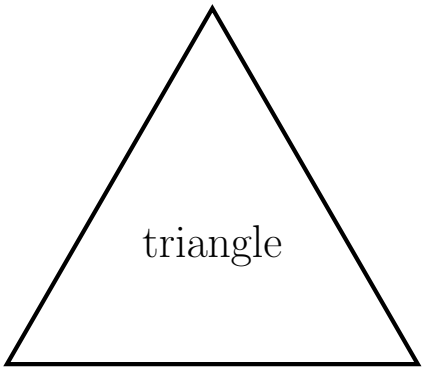

2.

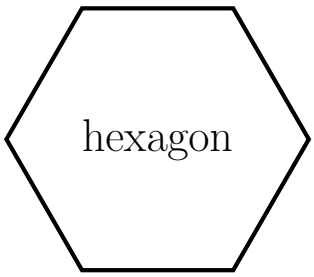

3.

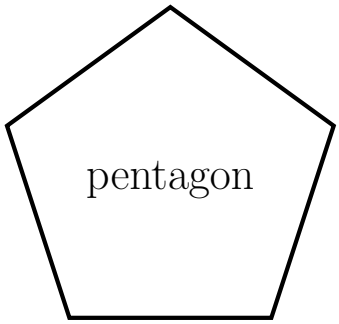

4.

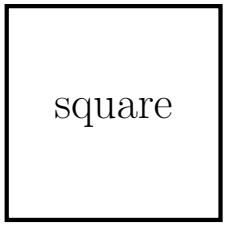

5.

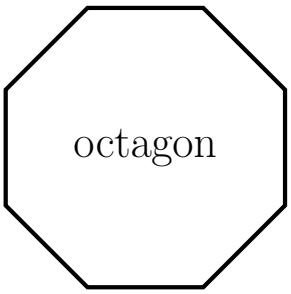

6.

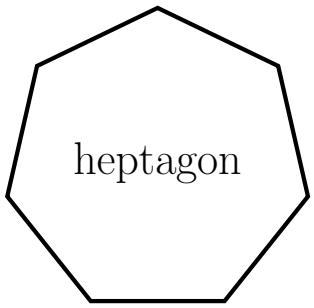

Identifying Shapes (H)

Identify each shape.

1.

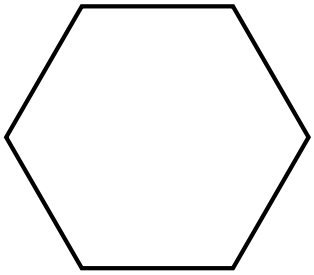

2.

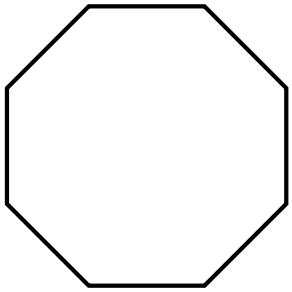

3.

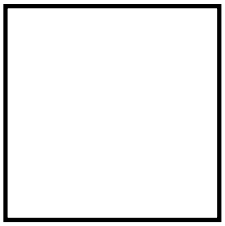

4.

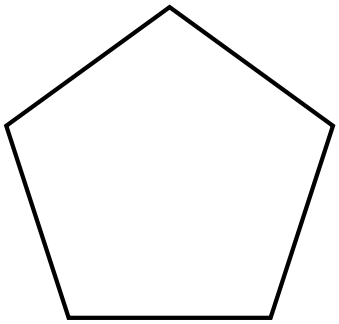

5.

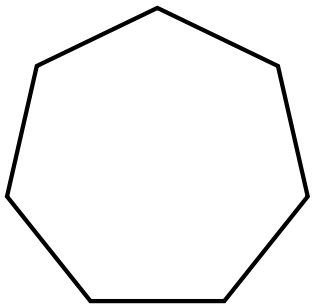

6.

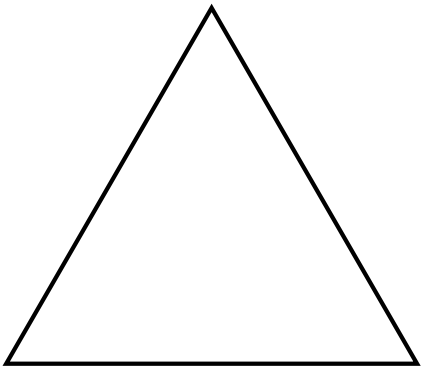

Identifying Shapes (H) Answers

Identify each shape.

1.

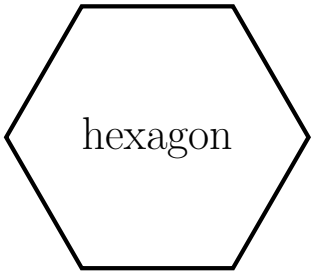

2.

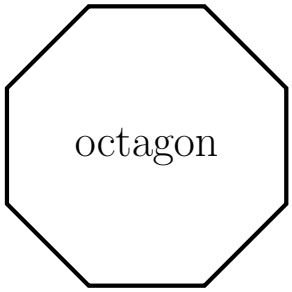

3.

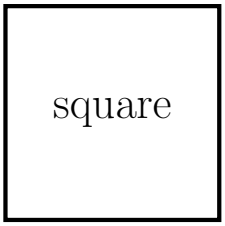

4.

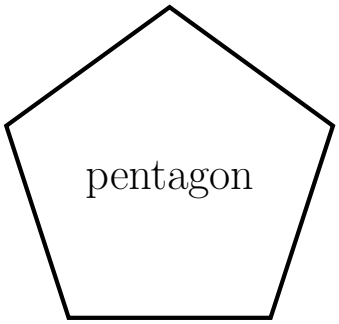

5.

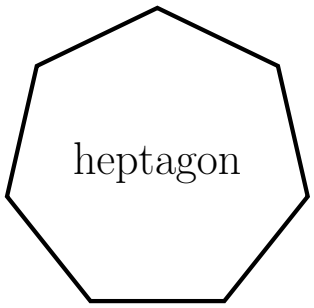

6.

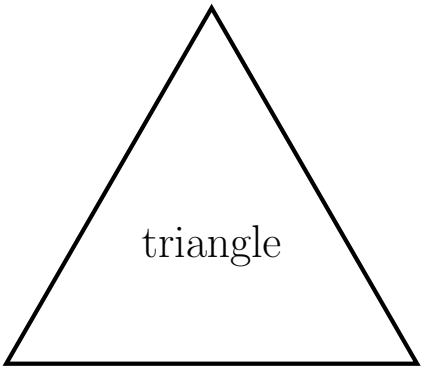

Identifying Shapes (I)

Identify each shape.

1.

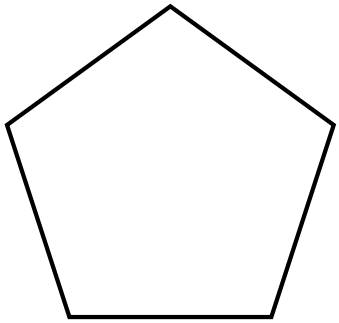

2.

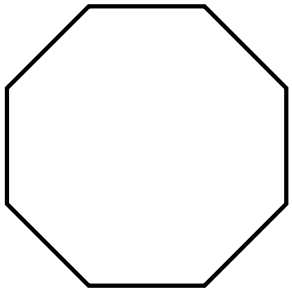

3.

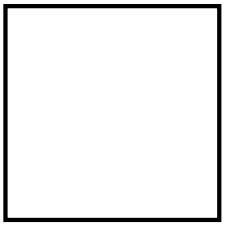

4.

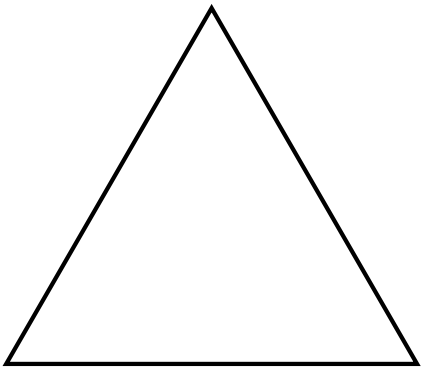

5.

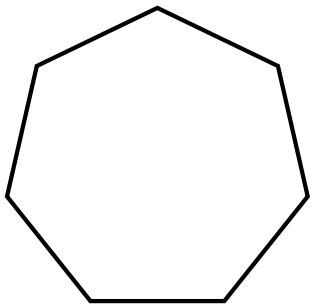

6.

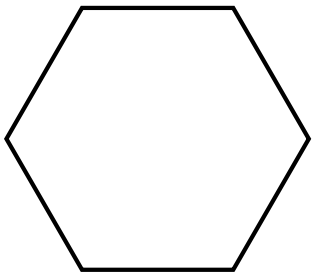

Identifying Shapes (I) Answers

Identify each shape.

1.

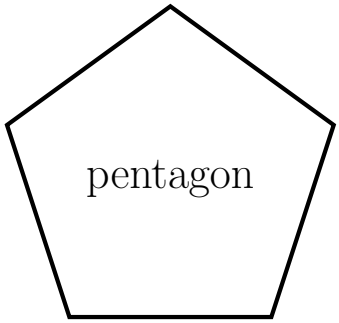

2.

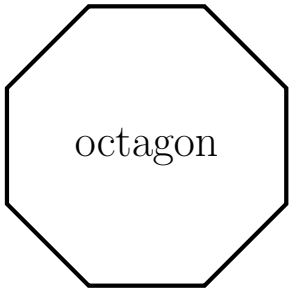

3.

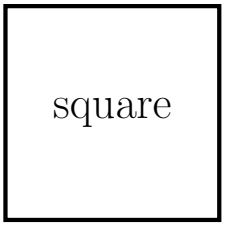

4.

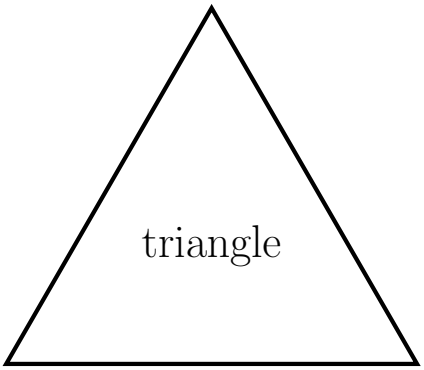

5.

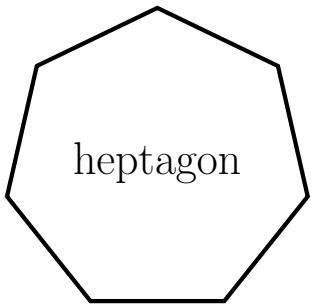

6.

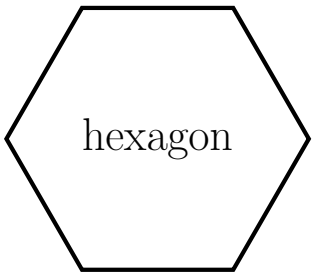

Identifying Shapes (J)

Identify each shape.

1.

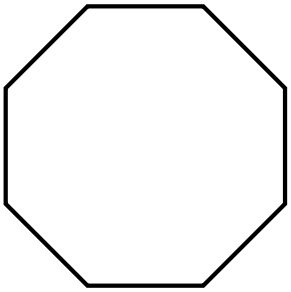

2.

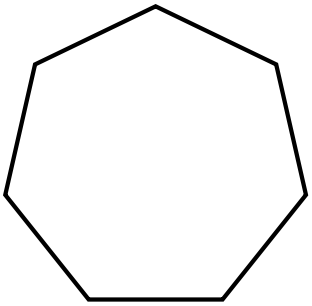

3.

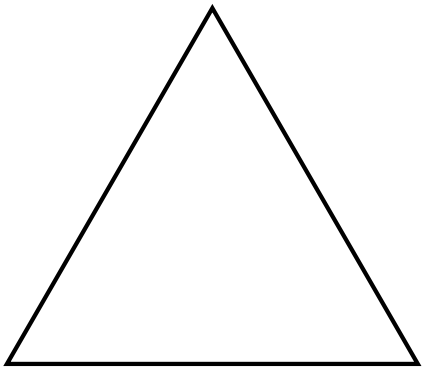

4.

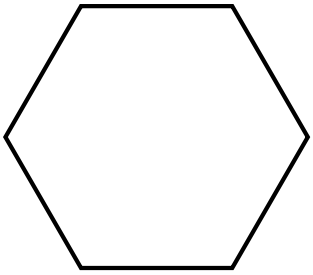

5.

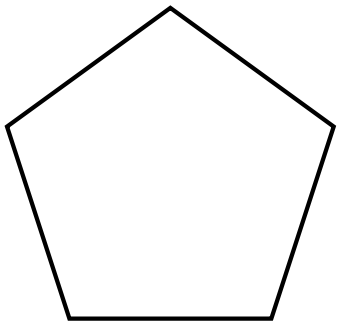

6.

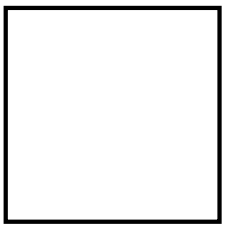

Identifying Shapes (J) Answers

Identify each shape.

1.

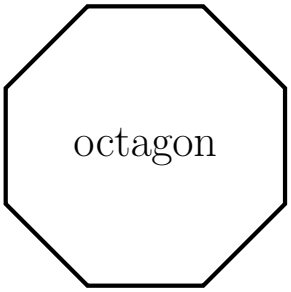

2.

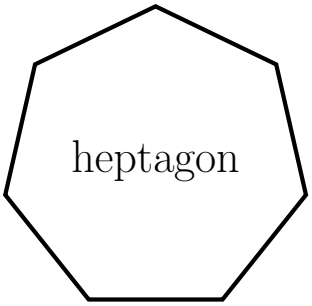

3.

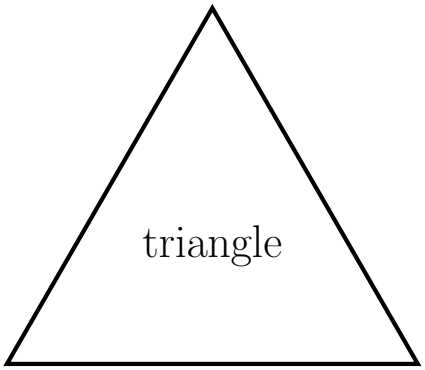

4.

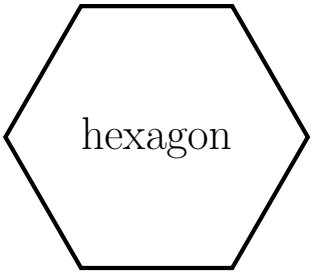

5.

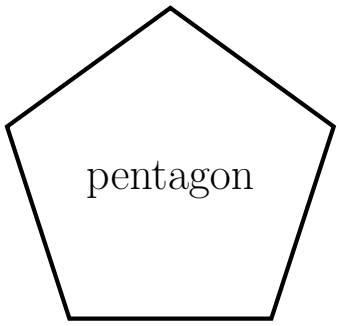

6.

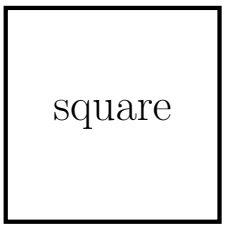