Classifying Triangles by Angle Properties (D)

Name: _____ Date: _____

Classify each triangle using its angle properties.

1.

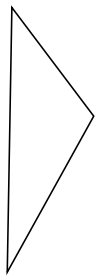

_____

2.

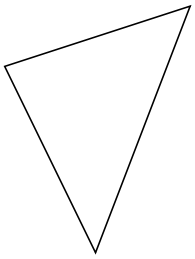

_____

3.

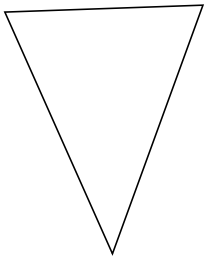

_____

4.

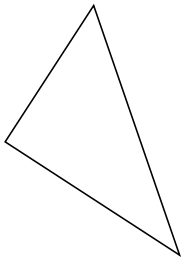

_____

5.

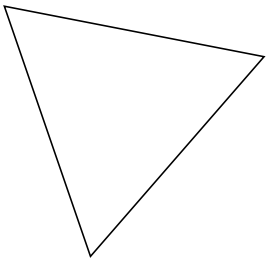

_____

6.

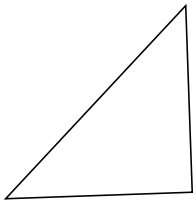

_____

7.

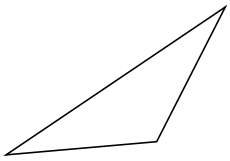

_____

8.

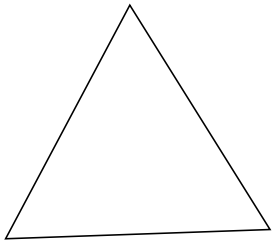

_____

9.

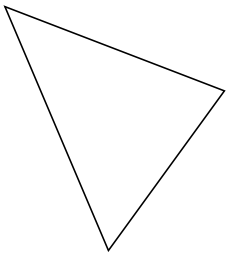

_____

10.

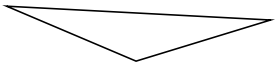

_____