# Counting Halloween Super Scatters (A)

Name: _____ Date: _____

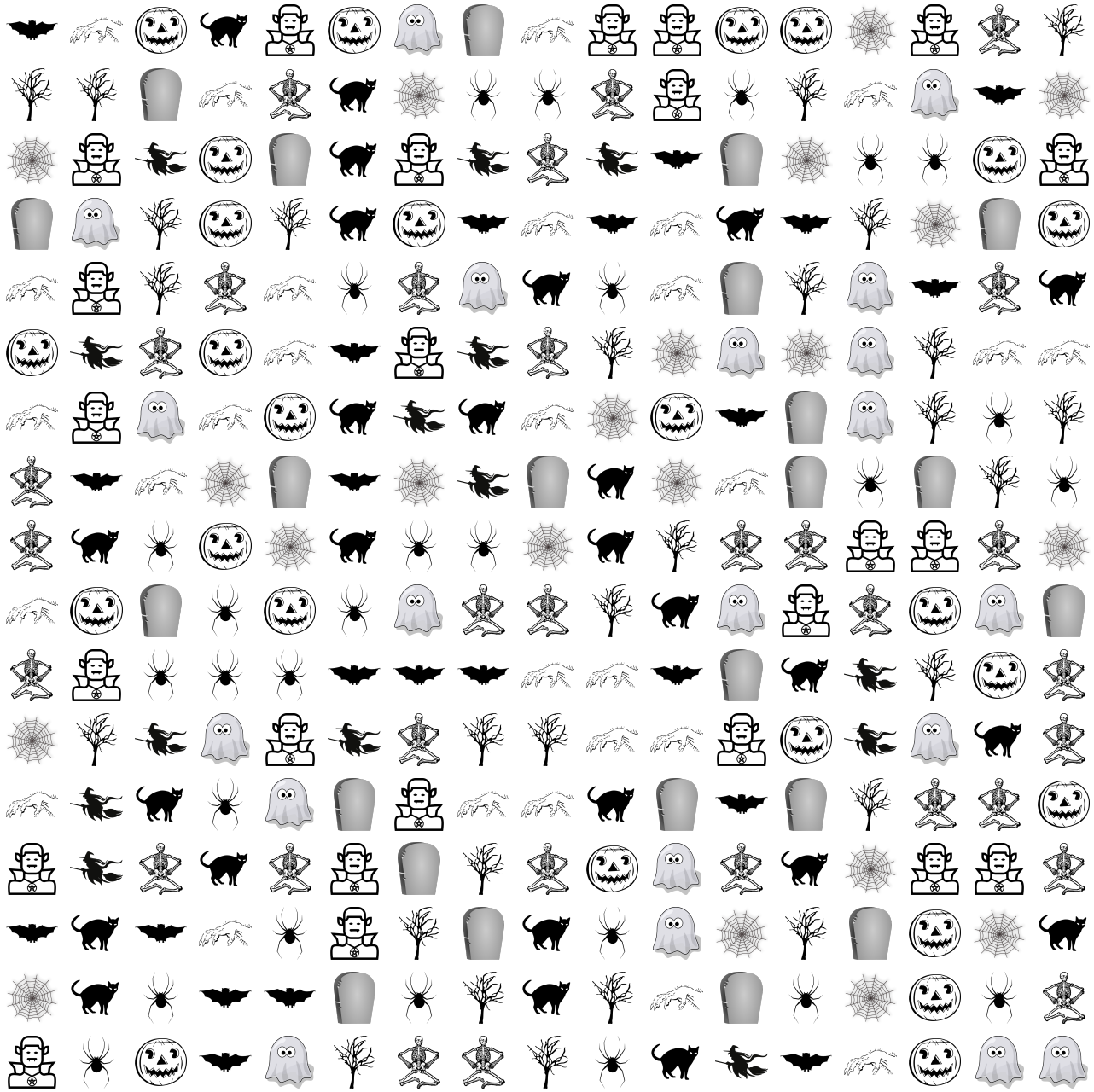

Count each type of Halloween picture.

| | | | | | |
|---|---|---|---|---|---|
| | bats | | pumpkins | | trees |
| | cats | | skeletons | | vampires |
| | ghosts | | spiders | | spider webs |
| | monster hands | | tombstones | | witches |

# Counting Halloween Super Scatters (A) Answers

Name: _____ Date: _____

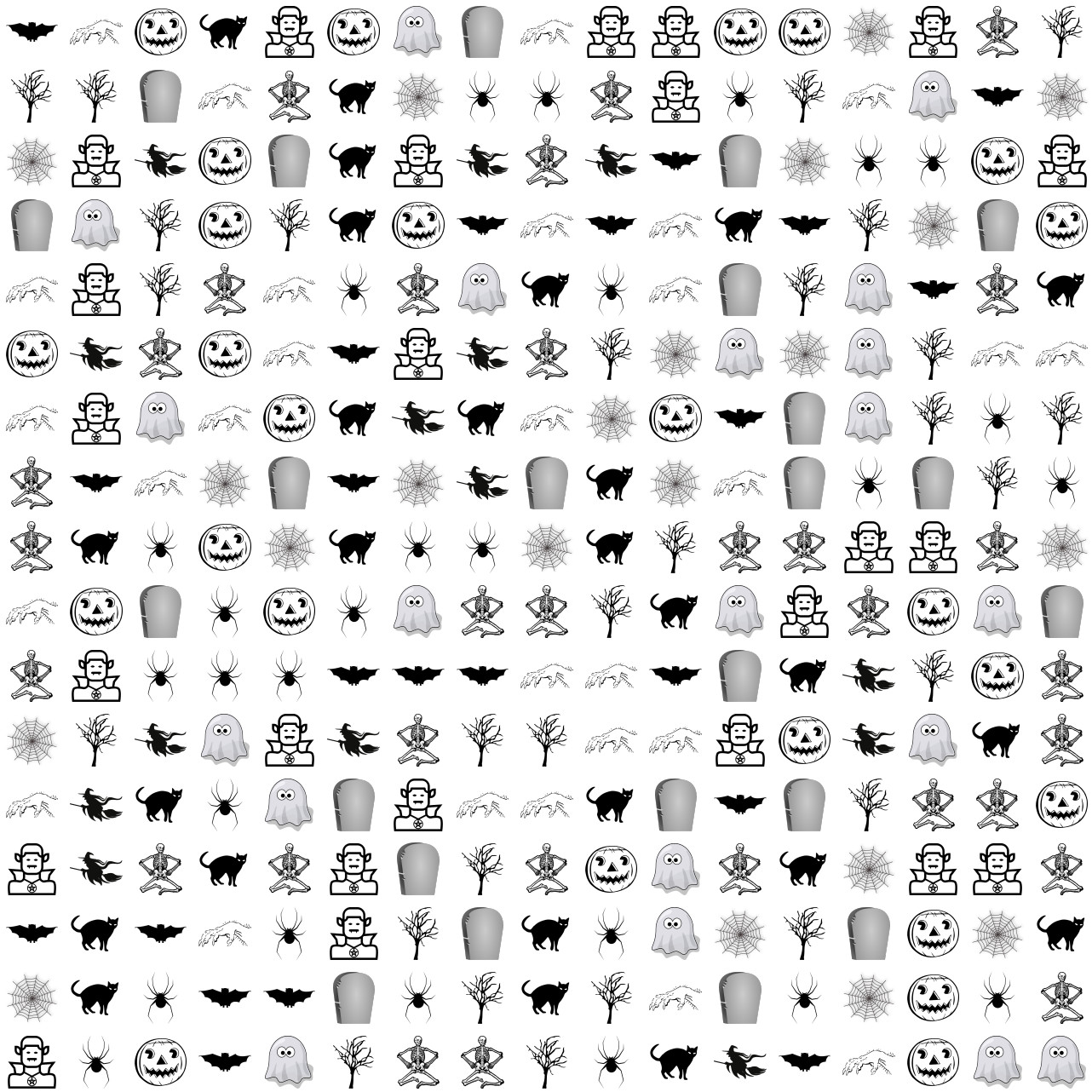

Count each type of Halloween picture.

| | | | | | |
|---|---|---|---|---|---|
| 22 | bats | 25 | pumpkins | 28 | trees |
| 26 | cats | 31 | skeletons | 24 | vampires |
| 20 | ghosts | 27 | spiders | 21 | spider webs |
| 28 | monster hands | 23 | tombstones | 14 | witches |

# Counting Halloween Super Scatters (B)

Name: _____ Date: _____

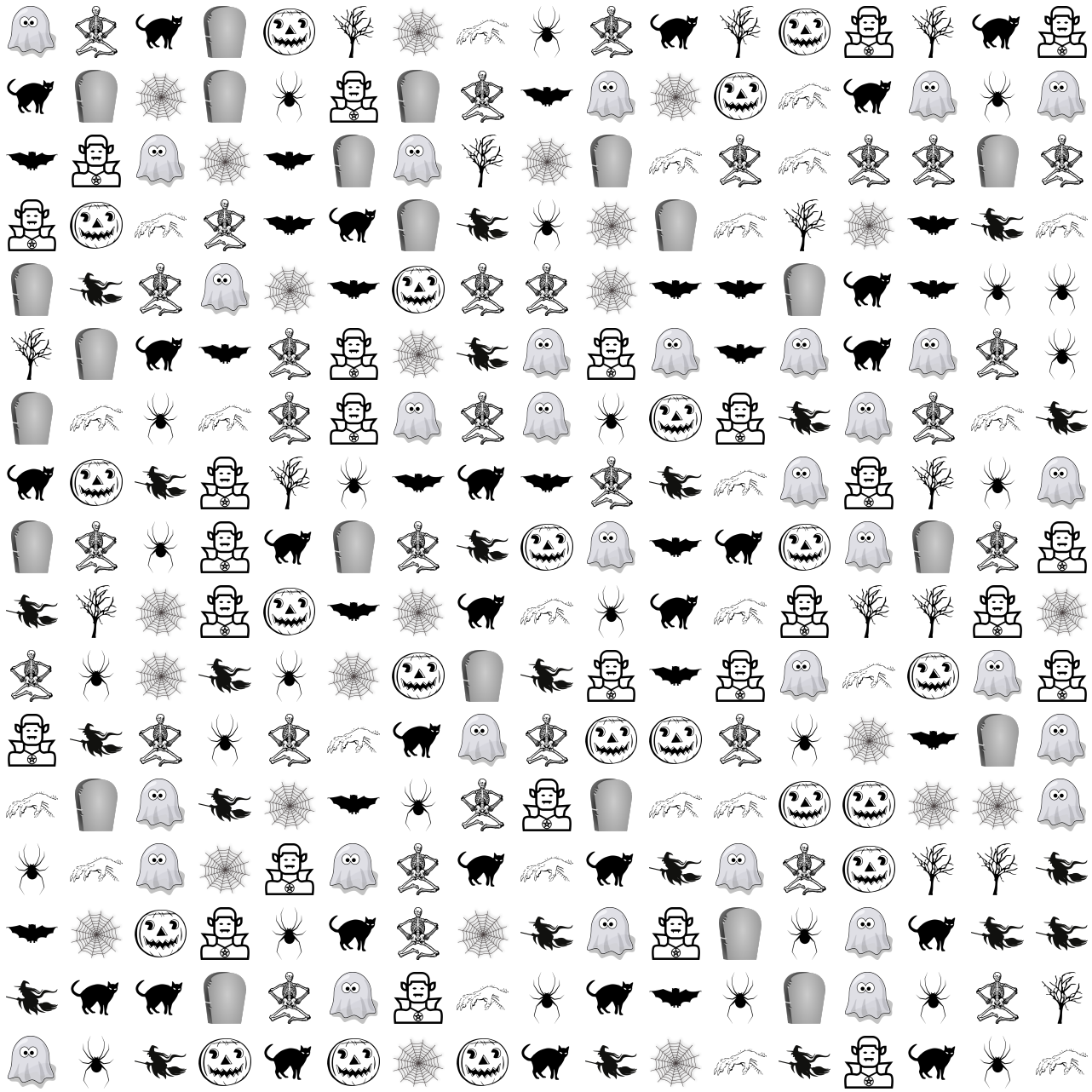

Count each type of Halloween picture.

| | | | | | |
|---|---|---|---|---|---|
| | bats | | pumpkins | | trees |
| | cats | | skeletons | | vampires |
| | ghosts | | spiders | | spider webs |
| | monster hands | | tombstones | | witches |

# Counting Halloween Super Scatters (B) Answers

Name: _____ Date: _____

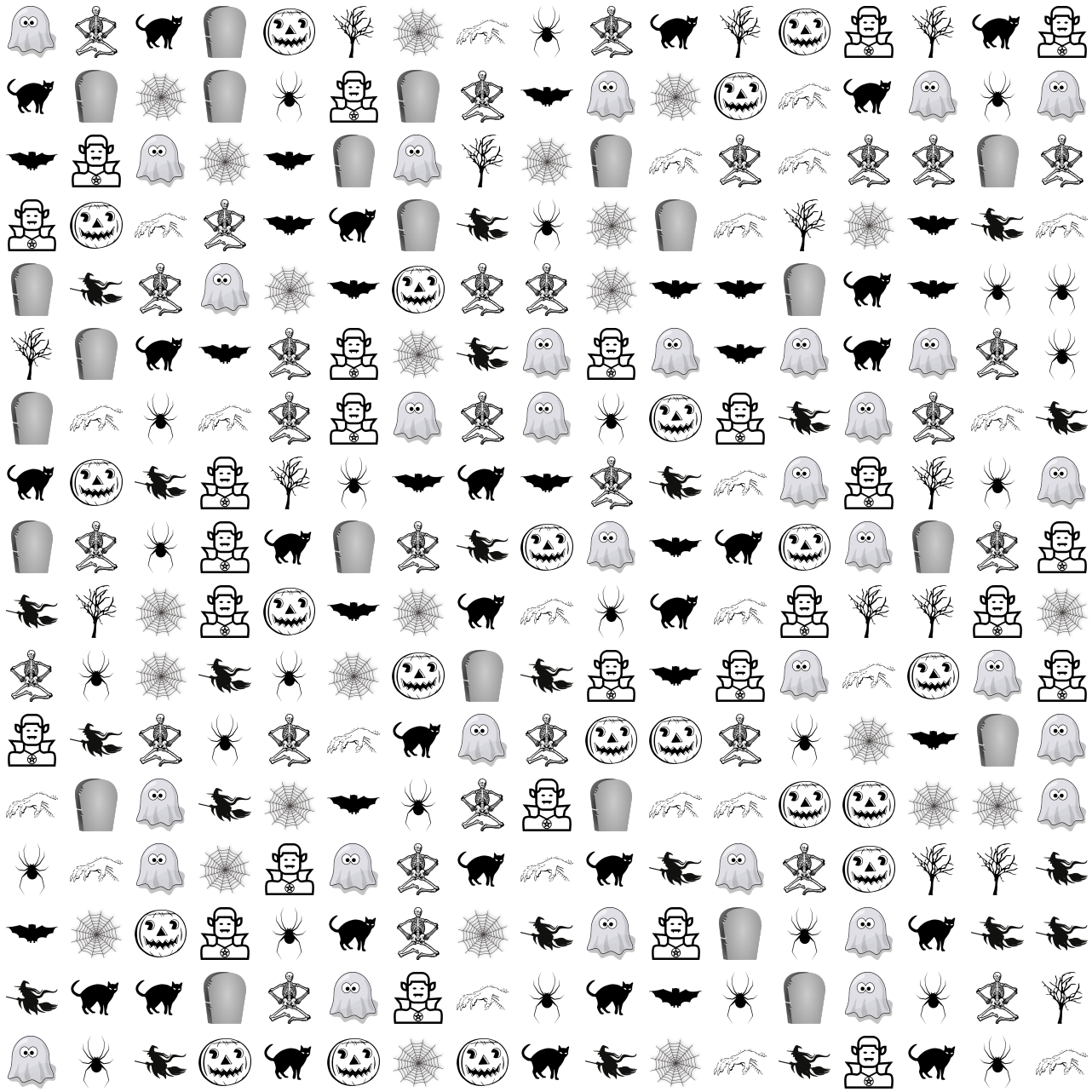

Count each type of Halloween picture.

| | | | | | |
|---|---|---|---|---|---|
| 20 | bats | 21 | pumpkins | 14 | trees |
| 26 | cats | 31 | skeletons | 26 | vampires |
| 32 | ghosts | 26 | spiders | 24 | spider webs |
| 23 | monster hands | 23 | tombstones | 23 | witches |

# Counting Halloween Super Scatters (C)

Name: _____ Date: _____

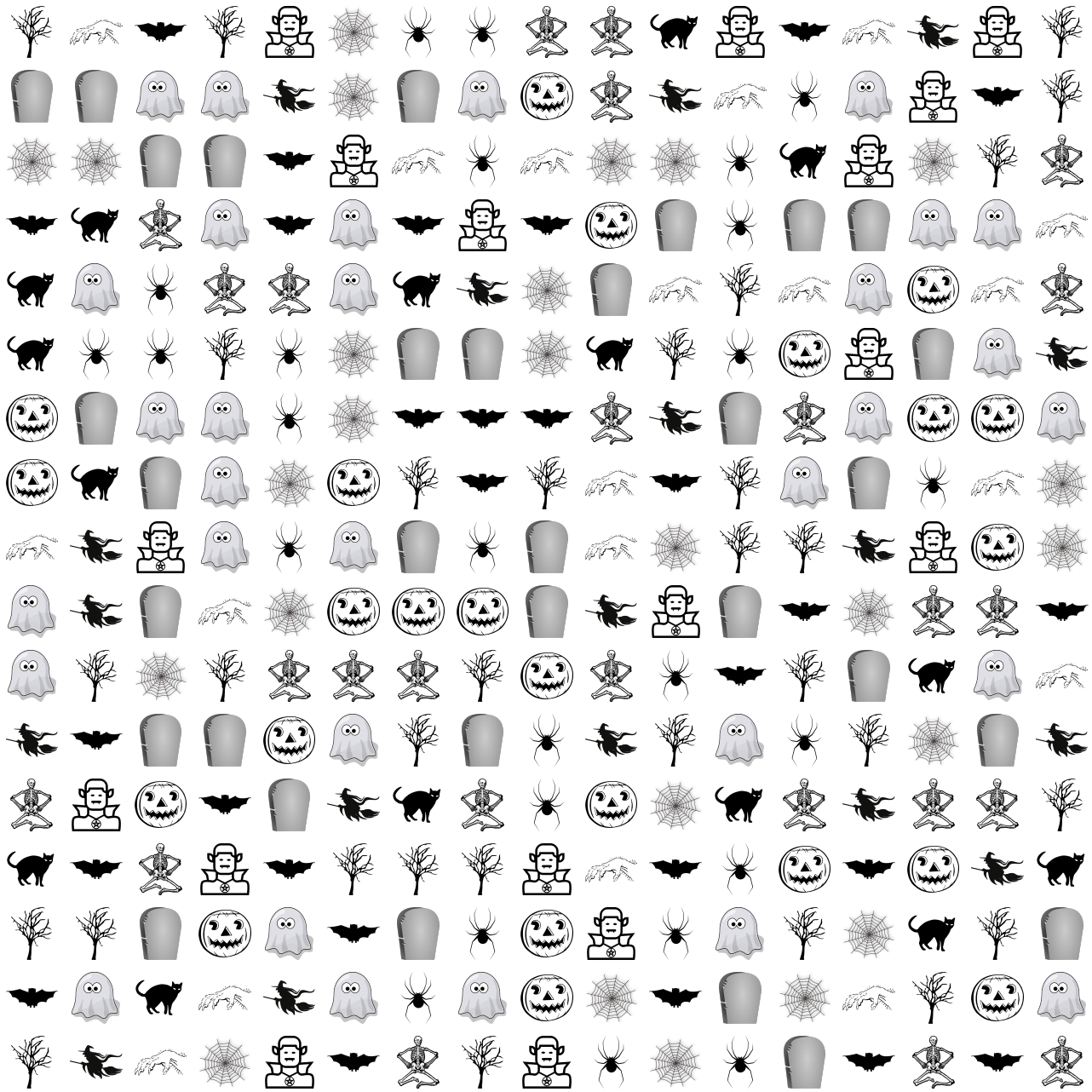

Count each type of Halloween picture.

| | | | | | |
|---|---|---|---|---|---|
| | bats | | pumpkins | | trees |
| | cats | | skeletons | | vampires |
| | ghosts | | spiders | | spider webs |
| | monster hands | | tombstones | | witches |

# Counting Halloween Super Scatters (C) Answers

Name: _____ Date: _____

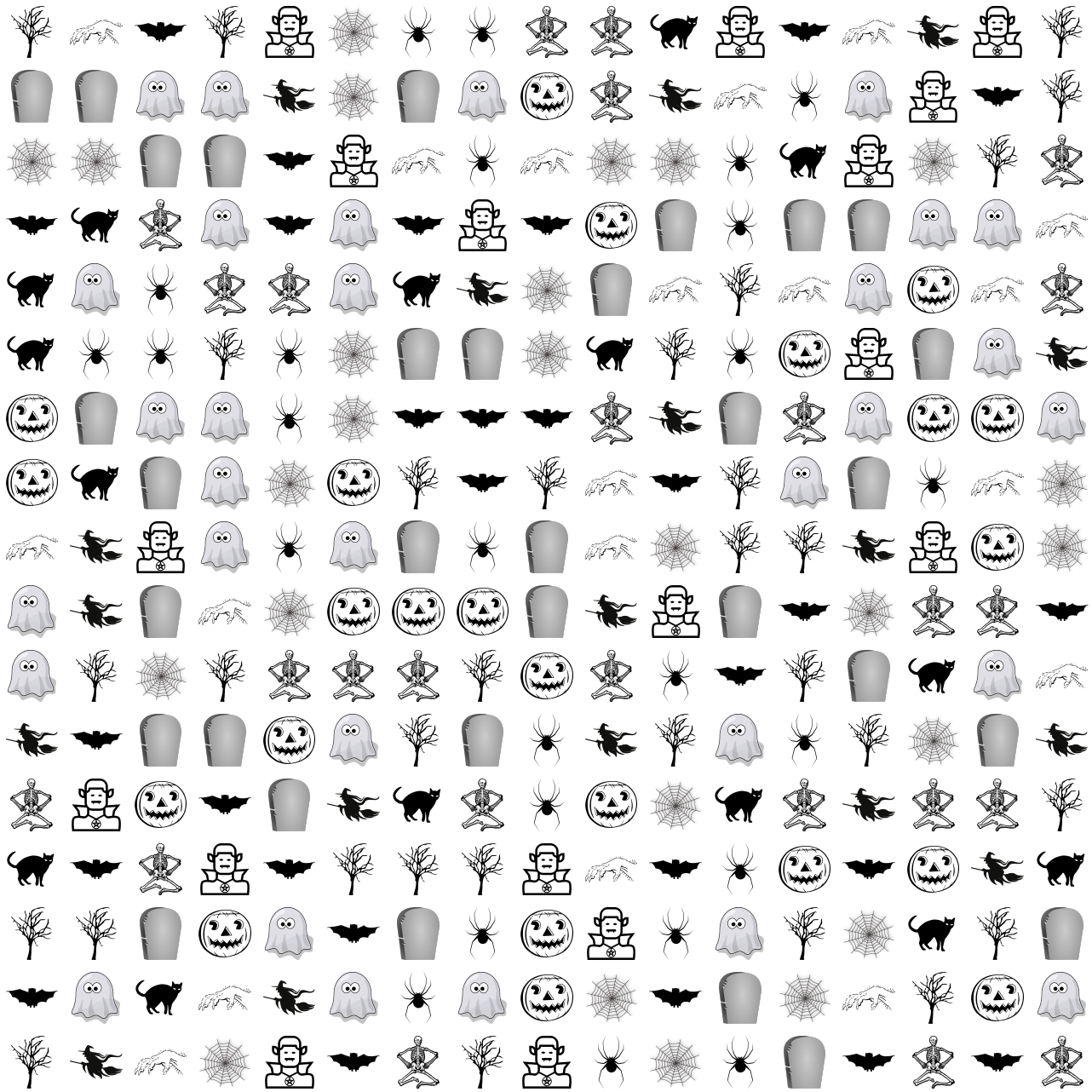

Count each type of Halloween picture.

| | | | | | |
|---|---|---|---|---|---|
| 28 | bats | 23 | pumpkins | 31 | trees |
| 15 | cats | 25 | skeletons | 17 | vampires |
| 31 | ghosts | 25 | spiders | 25 | spider webs |
| 19 | monster hands | 32 | tombstones | 18 | witches |

# Counting Halloween Super Scatters (D)

Name: _____ Date: _____

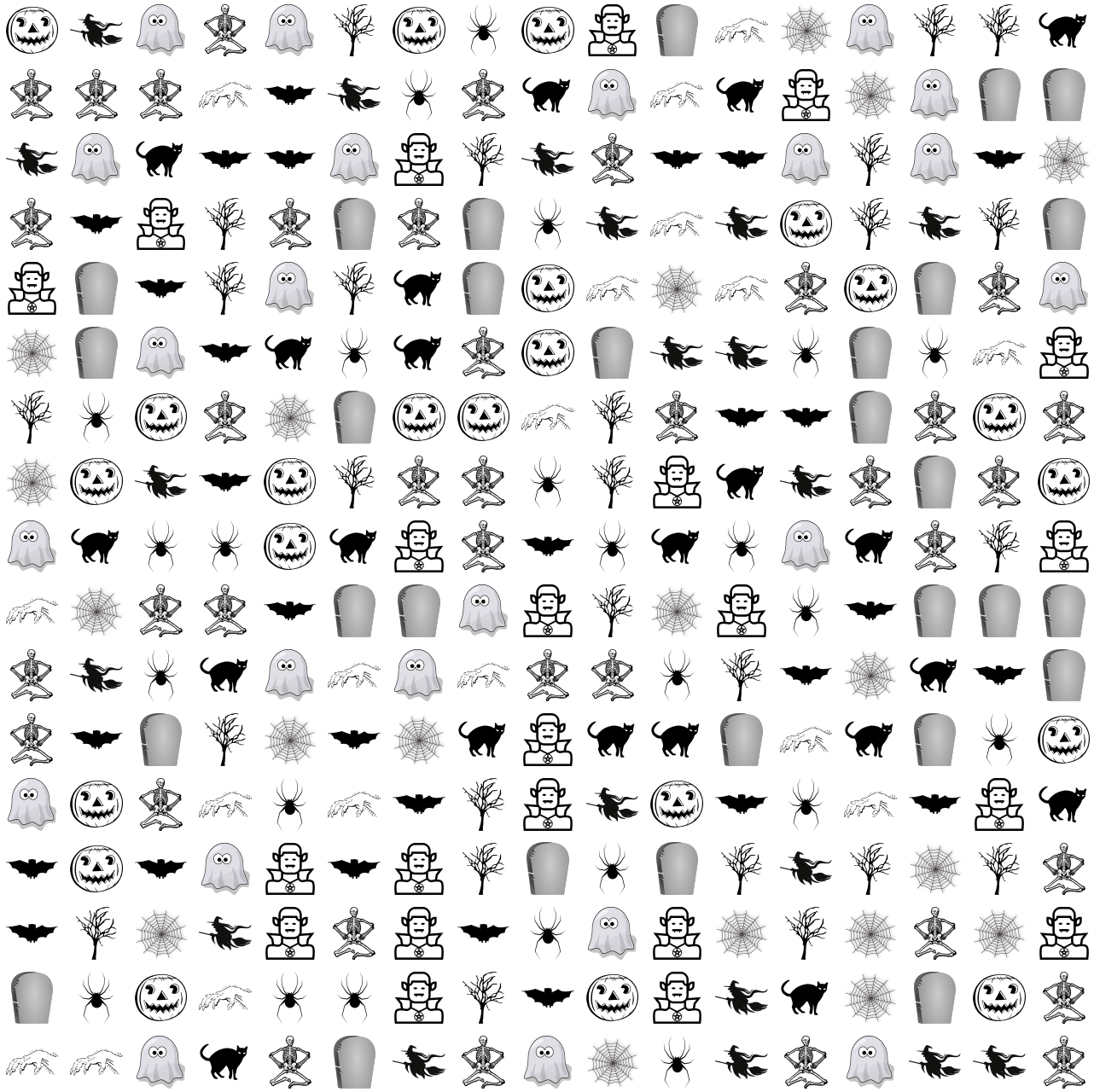

Count each type of Halloween picture.

| | | | | | |
|---|---|---|---|---|---|
| | bats | | pumpkins | | trees |
| | cats | | skeletons | | vampires |
| | ghosts | | spiders | | spider webs |
| | monster hands | | tombstones | | witches |

# Counting Halloween Super Scatters (D) Answers

Name: _____ Date: _____

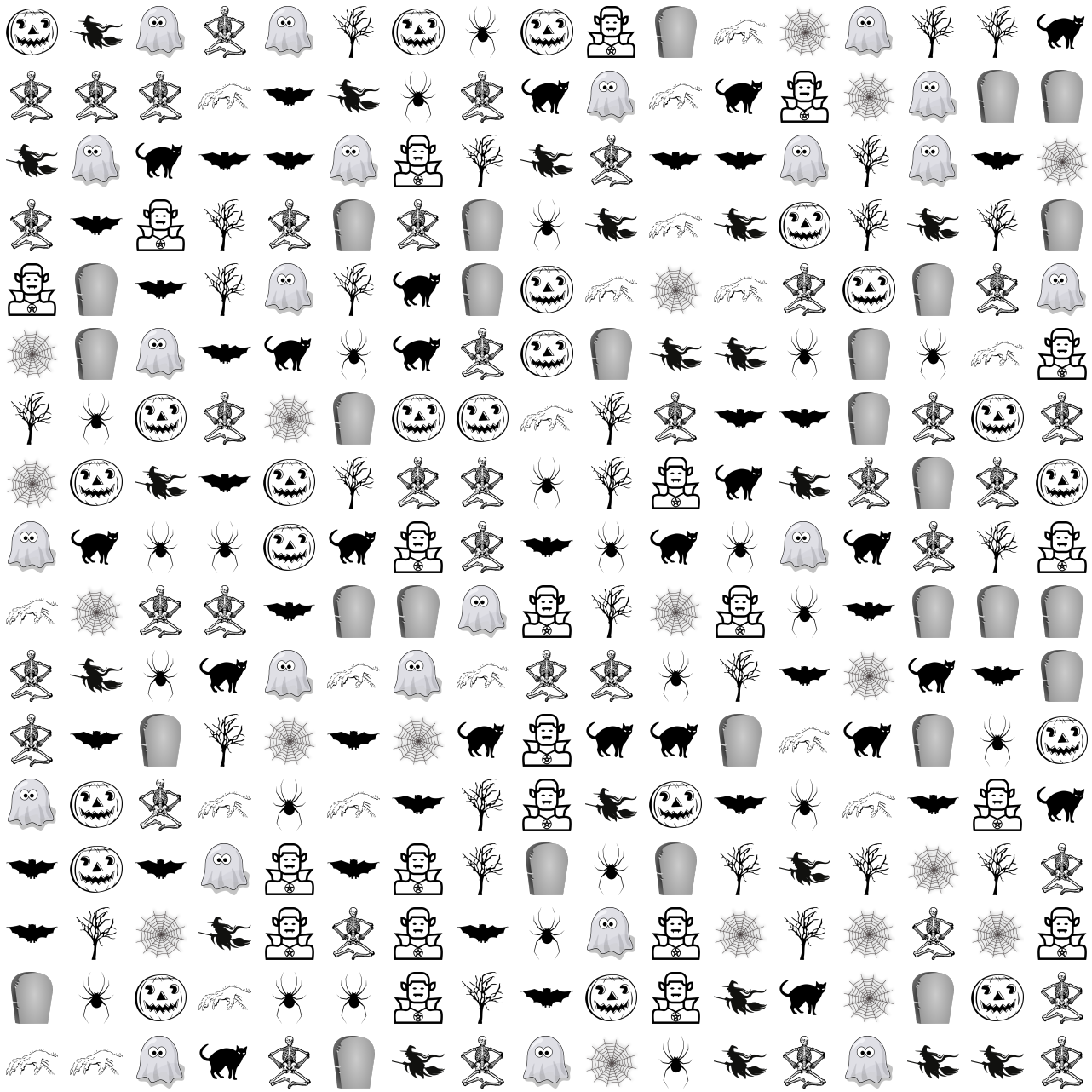

Count each type of Halloween picture.

| | | | | | |
|---|---|---|---|---|---|
| 28 | bats | 22 | pumpkins | 26 | trees |
| 21 | cats | 37 | skeletons | 22 | vampires |
| 23 | ghosts | 24 | spiders | 19 | spider webs |
| 18 | monster hands | 29 | tombstones | 20 | witches |

# Counting Halloween Super Scatters (B)

Name: _____ Date: _____

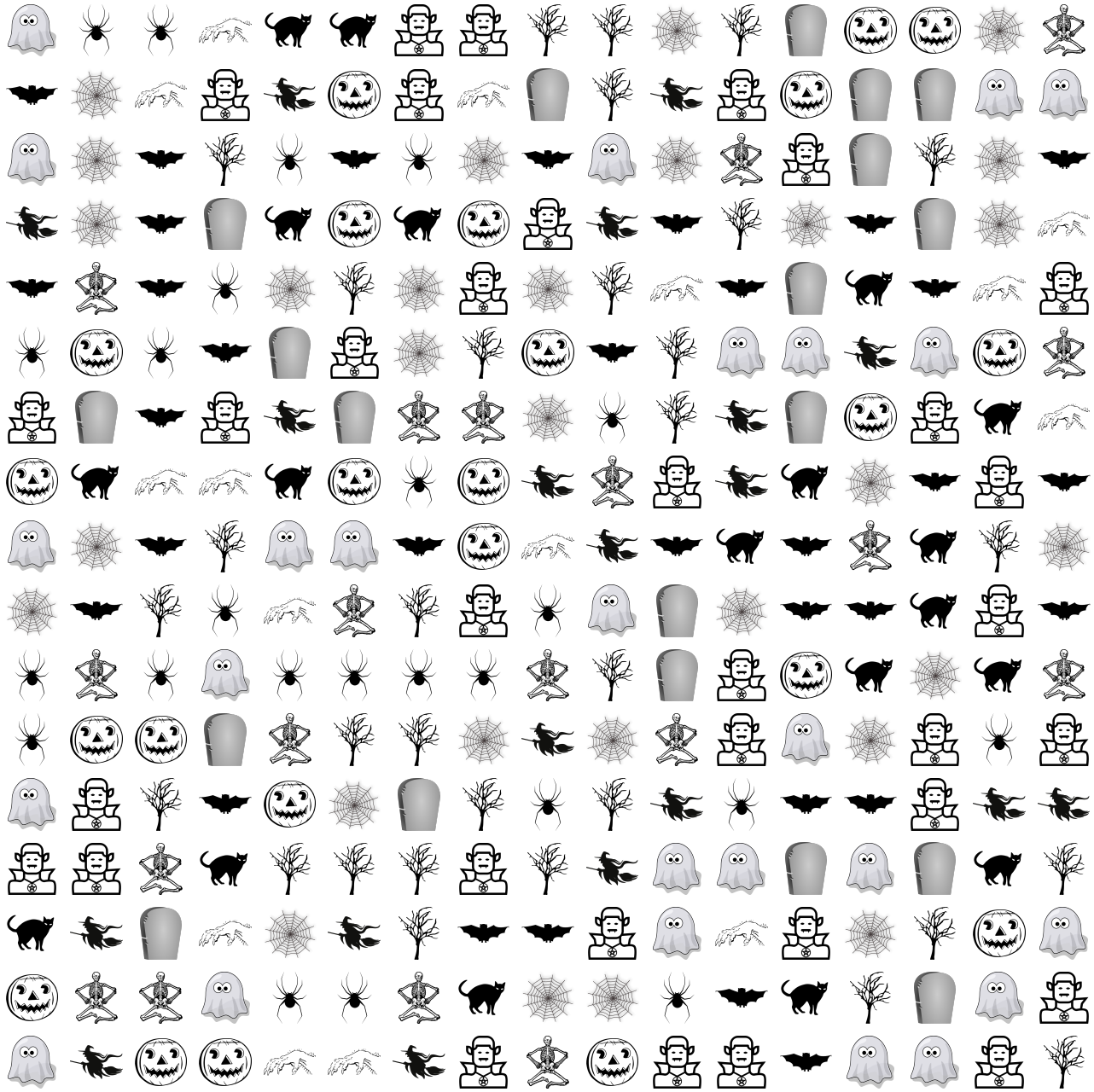

Count each type of Halloween picture.

| | | | | | |
|---|---|---|---|---|---|
| | bats | | pumpkins | | trees |
| | cats | | skeletons | | vampires |
| | ghosts | | spiders | | spider webs |
| | monster hands | | tombstones | | witches |

# Counting Halloween Super Scatters (E) Answers

Name: _____ Date: _____

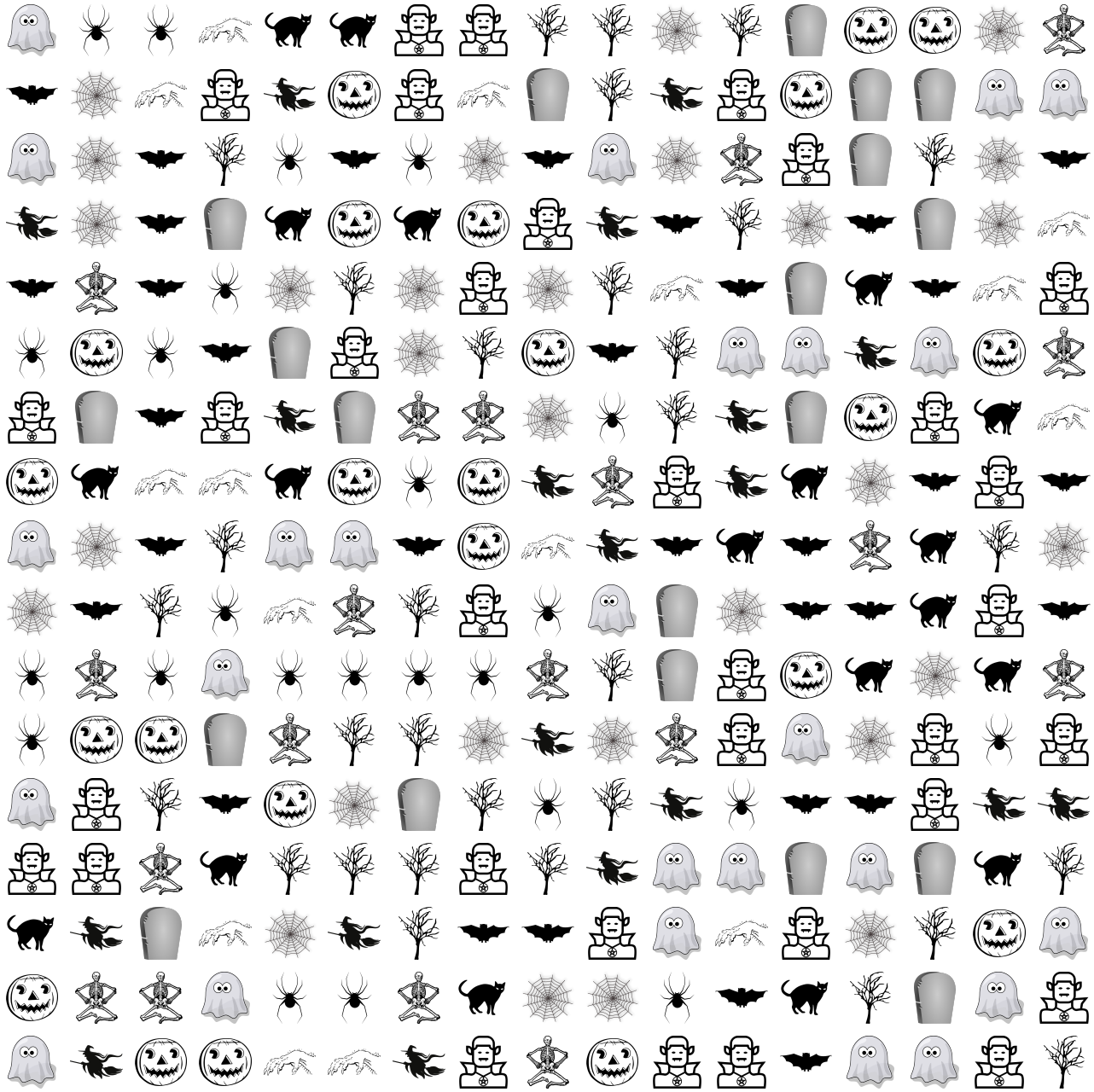

Count each type of Halloween picture.

| | | | | | |
|---|---|---|---|---|---|
| 32 | bats | 23 | pumpkins | 31 | trees |
| 19 | cats | 19 | skeletons | 33 | vampires |
| 25 | ghosts | 24 | spiders | 29 | spider webs |
| 15 | monster hands | 20 | tombstones | 19 | witches |

# Counting Halloween Super Scatters (F)

Name: _____ Date: _____

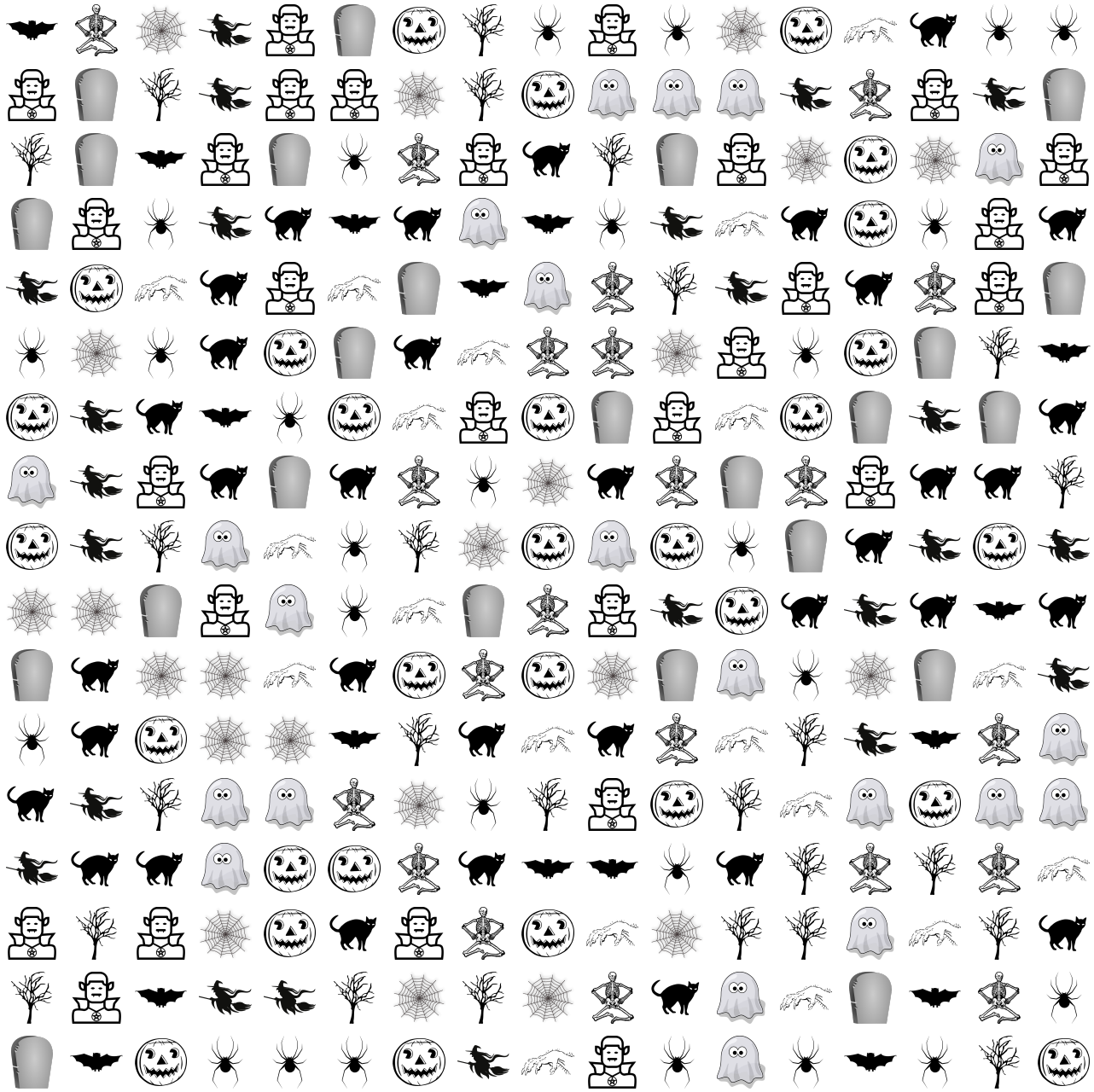

Count each type of Halloween picture.

| | | | | | |
|---|---|---|---|---|---|
| | bats | | pumpkins | | trees |
| | cats | | skeletons | | vampires |
| | ghosts | | spiders | | spider webs |
| | monster hands | | tombstones | | witches |

# Counting Halloween Super Scatters (F) Answers

Name: _____ Date: _____

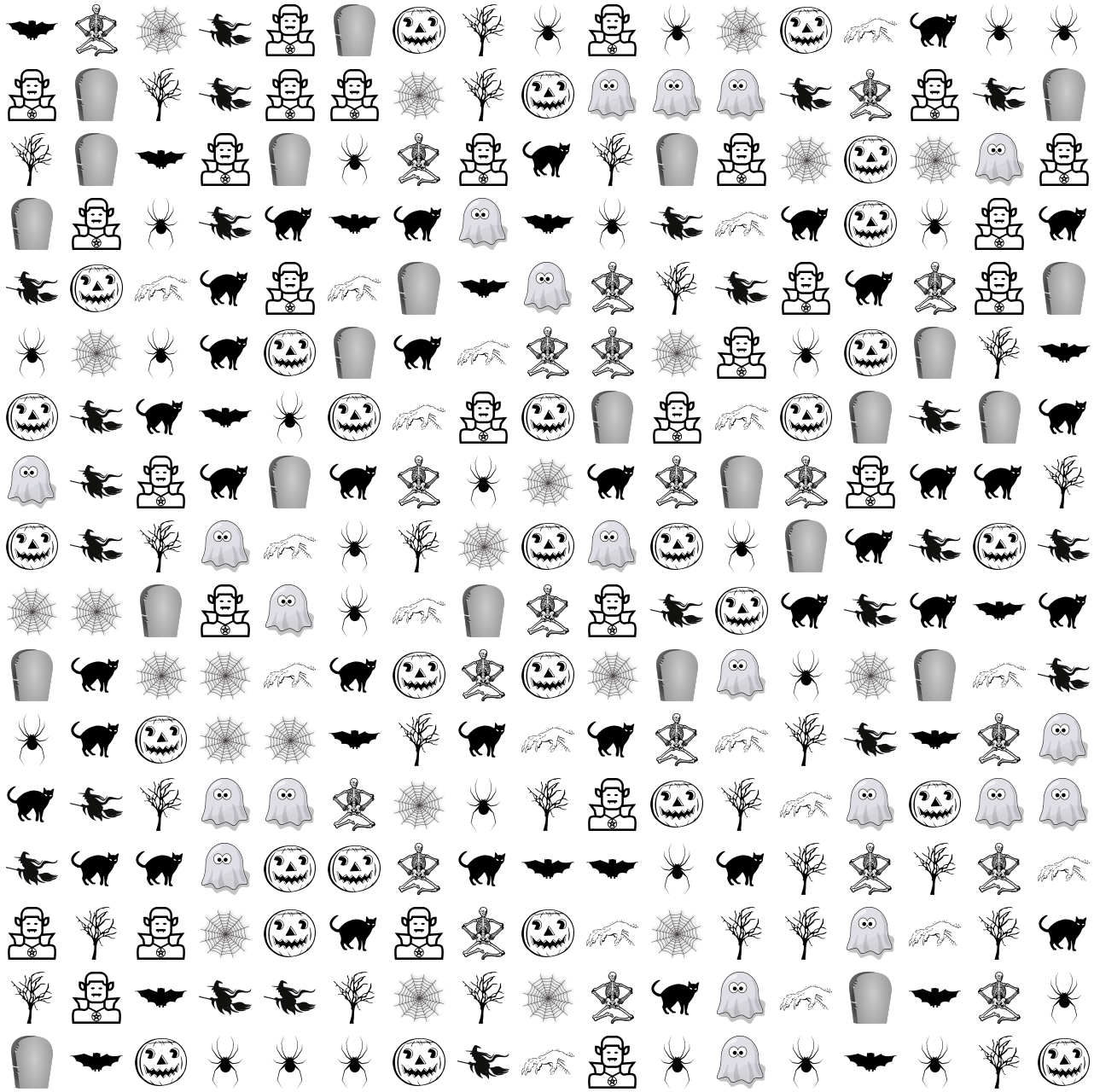

Count each type of Halloween picture.

| | | | | | |
|---|---|---|---|---|---|
| 16 | bats | 29 | pumpkins | 25 | trees |
| 34 | cats | 21 | skeletons | 28 | vampires |
| 21 | ghosts | 27 | spiders | 22 | spider webs |
| 19 | monster hands | 24 | tombstones | 23 | witches |

# Counting Halloween Super Scatters (G)

Name: _____ Date: _____

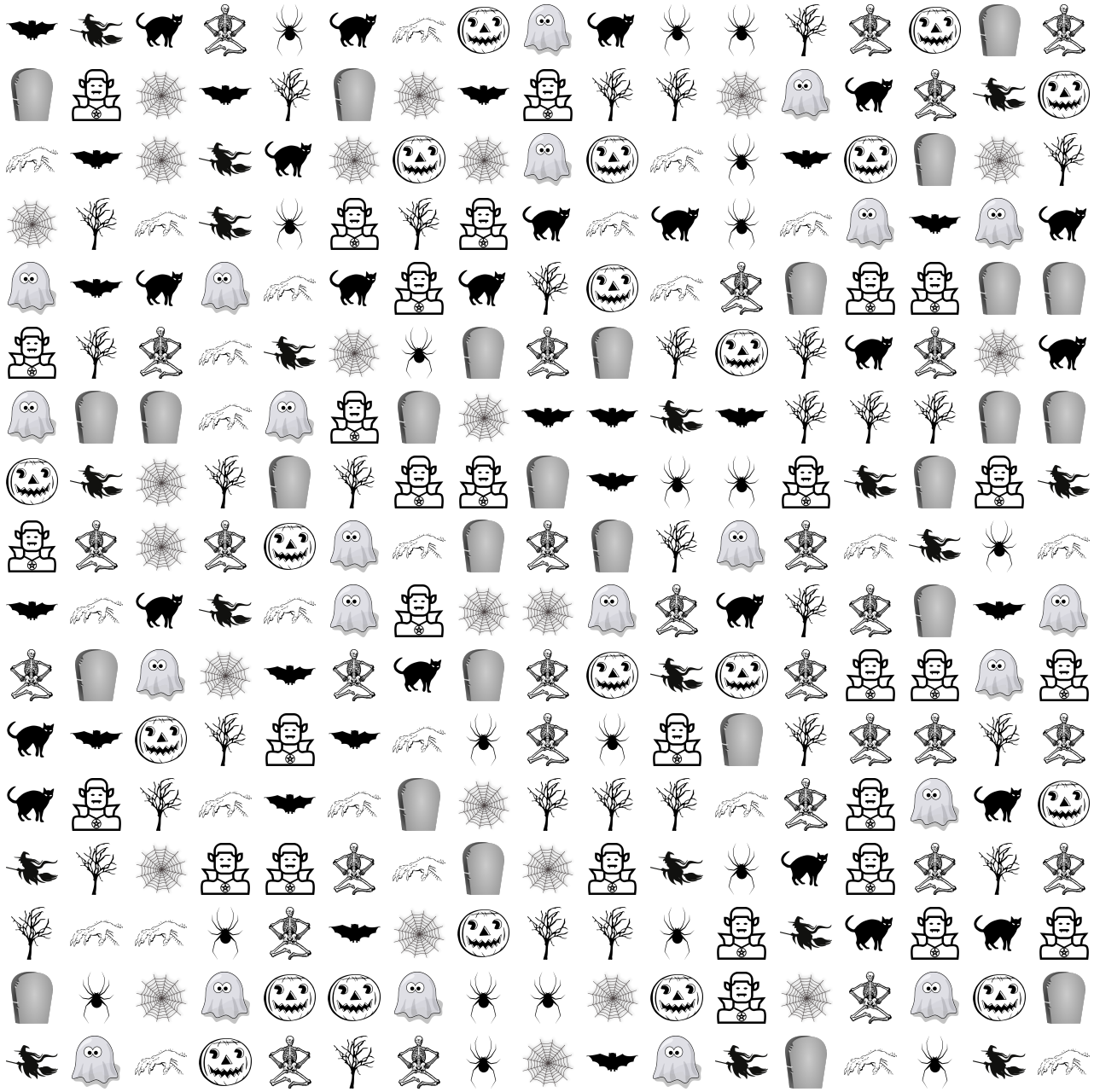

Count each type of Halloween picture.

| | | | | | |
|---|---|---|---|---|---|
| | bats | | pumpkins | | trees |
| | cats | | skeletons | | vampires |
| | ghosts | | spiders | | spider webs |
| | monster hands | | tombstones | | witches |

# Counting Halloween Super Scatters (G) Answers

Name: _____ Date: _____

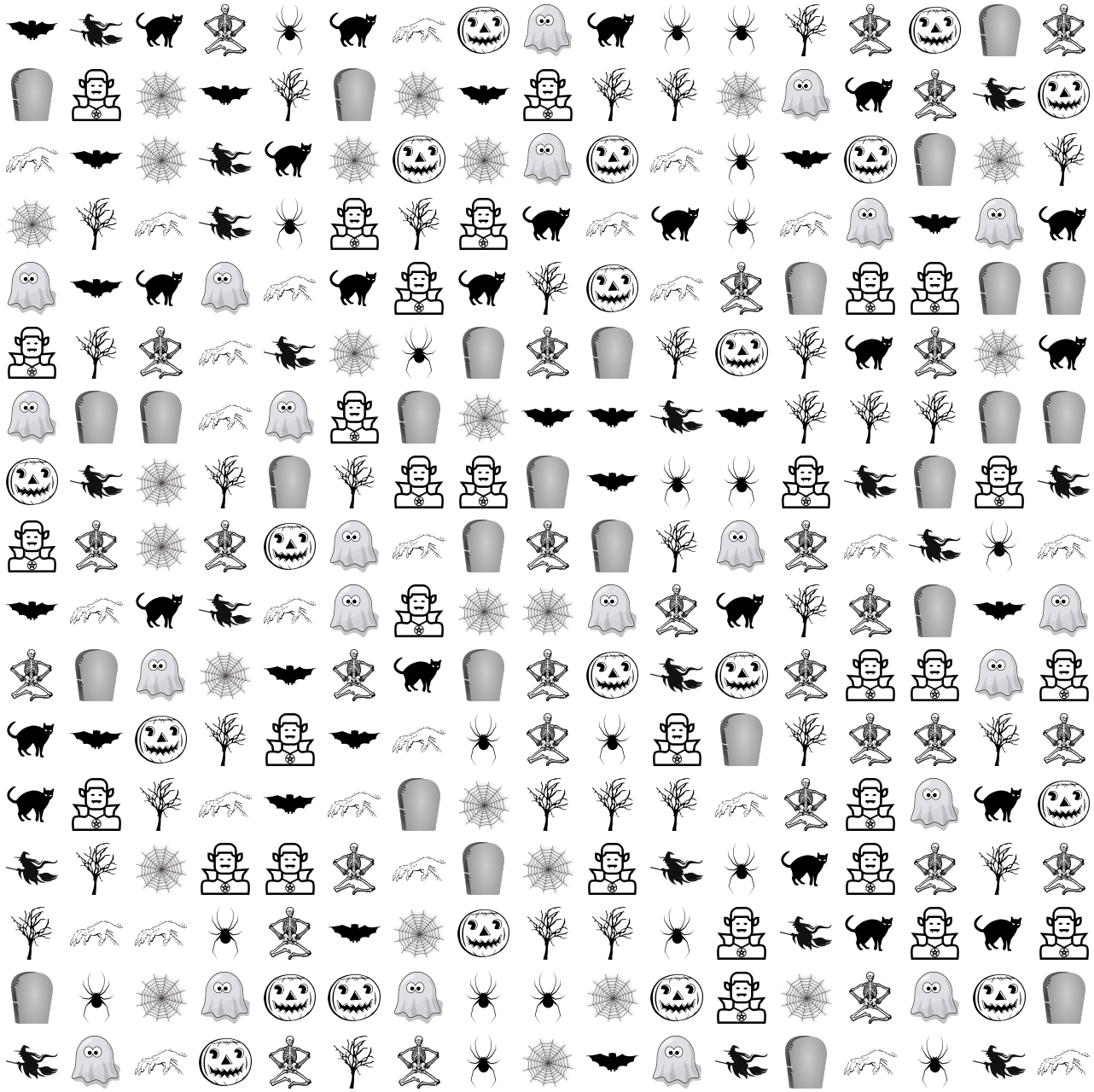

Count each type of Halloween picture.

| | | | | | |
|---|---|---|---|---|---|
| 19 | bats | 20 | pumpkins | 31 | trees |
| 22 | cats | 30 | skeletons | 30 | vampires |
| 22 | ghosts | 20 | spiders | 24 | spider webs |
| 25 | monster hands | 28 | tombstones | 18 | witches |

# Counting Halloween Super Scatters (H)

Name: _____ Date: _____

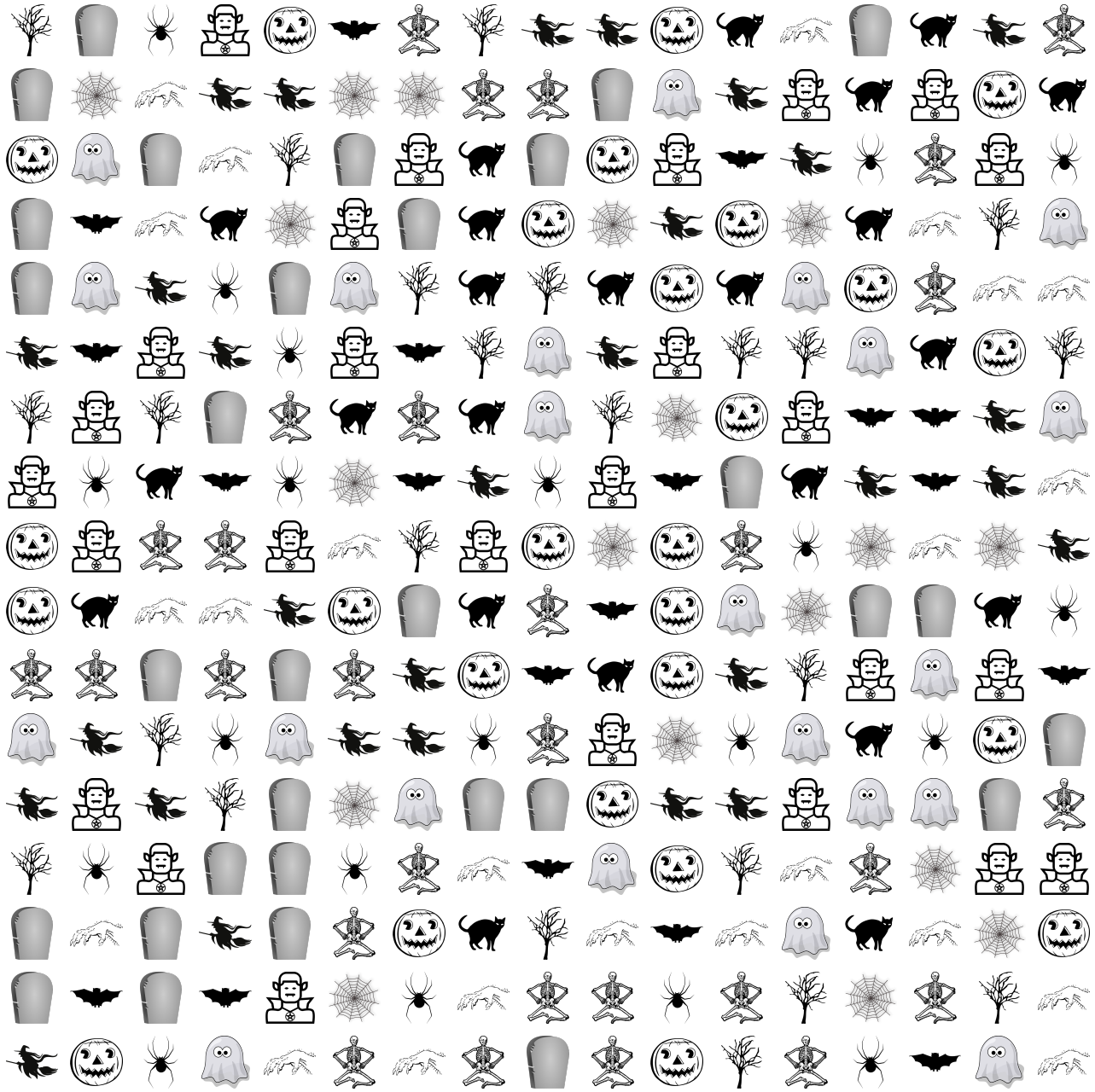

Count each type of Halloween picture.

| | | | | | |
|---|---|---|---|---|---|
| | bats | | pumpkins | | trees |
| | cats | | skeletons | | vampires |
| | ghosts | | spiders | | spider webs |
| | monster hands | | tombstones | | witches |

# Counting Halloween Super Scatters (H) Answers

Name: _____ Date: _____

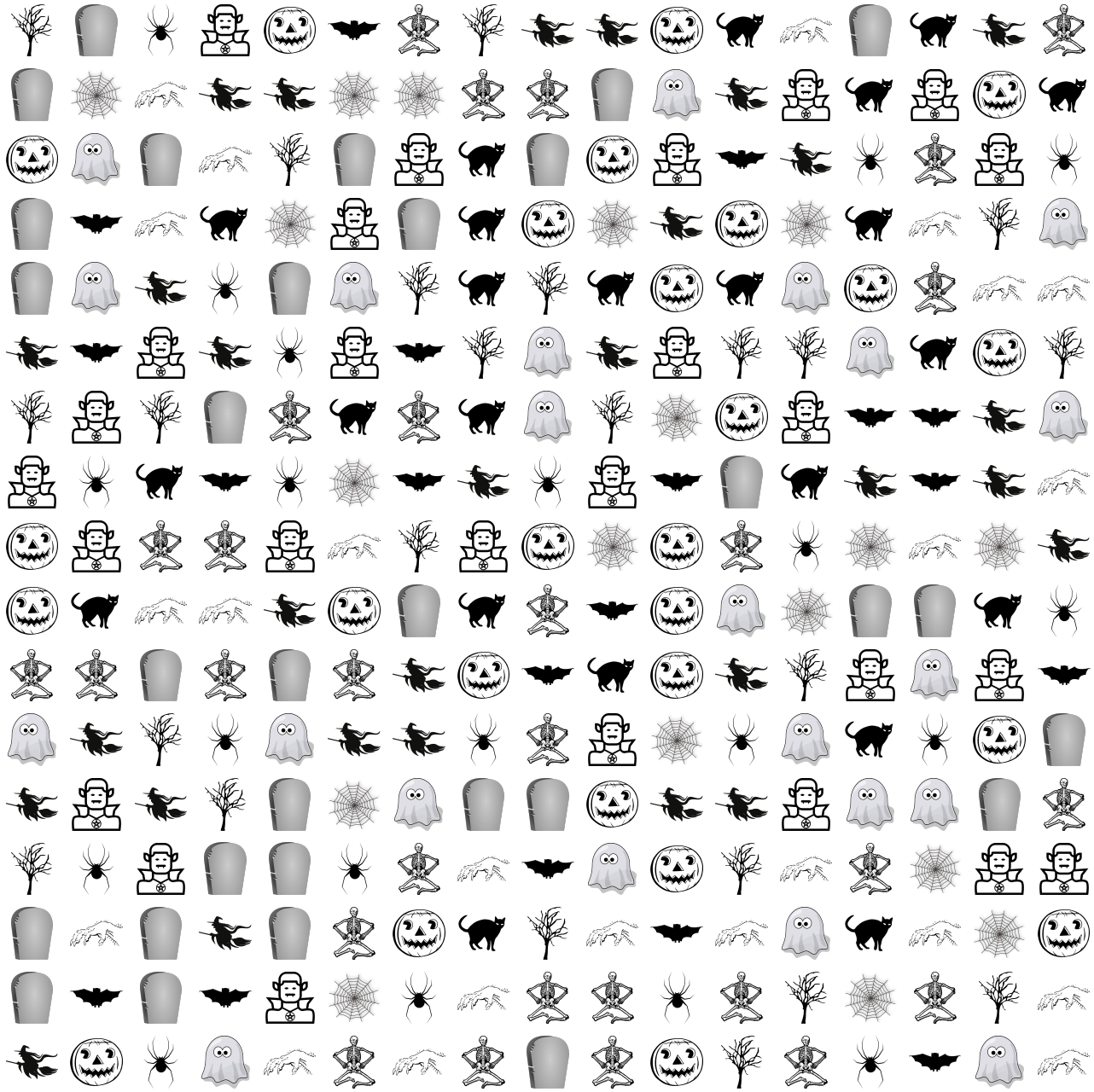

Count each type of Halloween picture.

| | | | | | |
|---|---|---|---|---|---|
| 19 | bats | 26 | pumpkins | 23 | trees |
| 23 | cats | 29 | skeletons | 26 | vampires |
| 22 | ghosts | 20 | spiders | 18 | spider webs |
| 23 | monster hands | 31 | tombstones | 29 | witches |

# Counting Halloween Super Scatters (I)

Name: _____ Date: _____

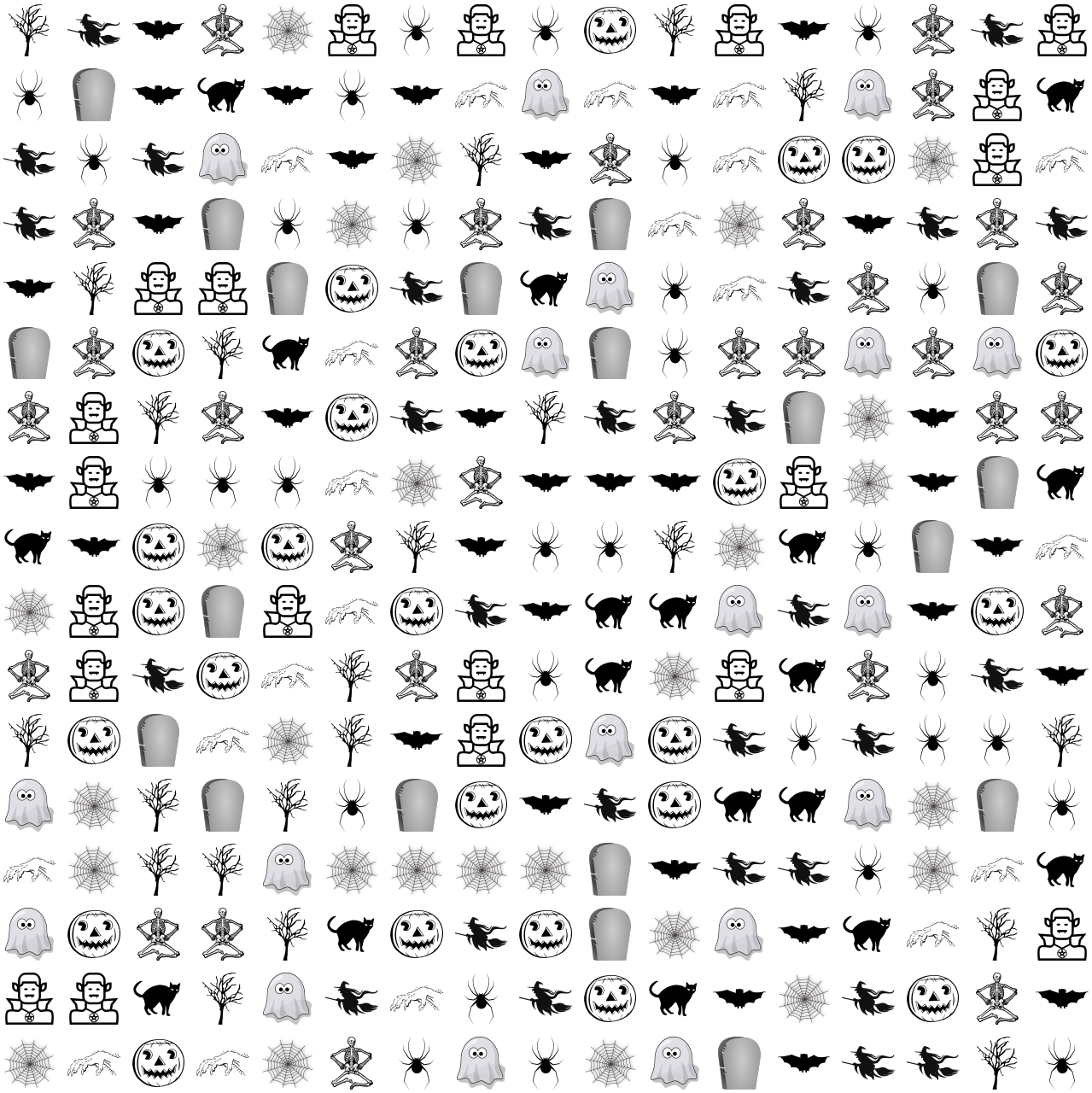

Count each type of Halloween picture.

| | | | | | |
|---|---|---|---|---|---|
| | bats | | pumpkins | | trees |
| | cats | | skeletons | | vampires |
| | ghosts | | spiders | | spider webs |
| | monster hands | | tombstones | | witches |

# Counting Halloween Super Scatters (I) Answers

Name: _____ Date: _____

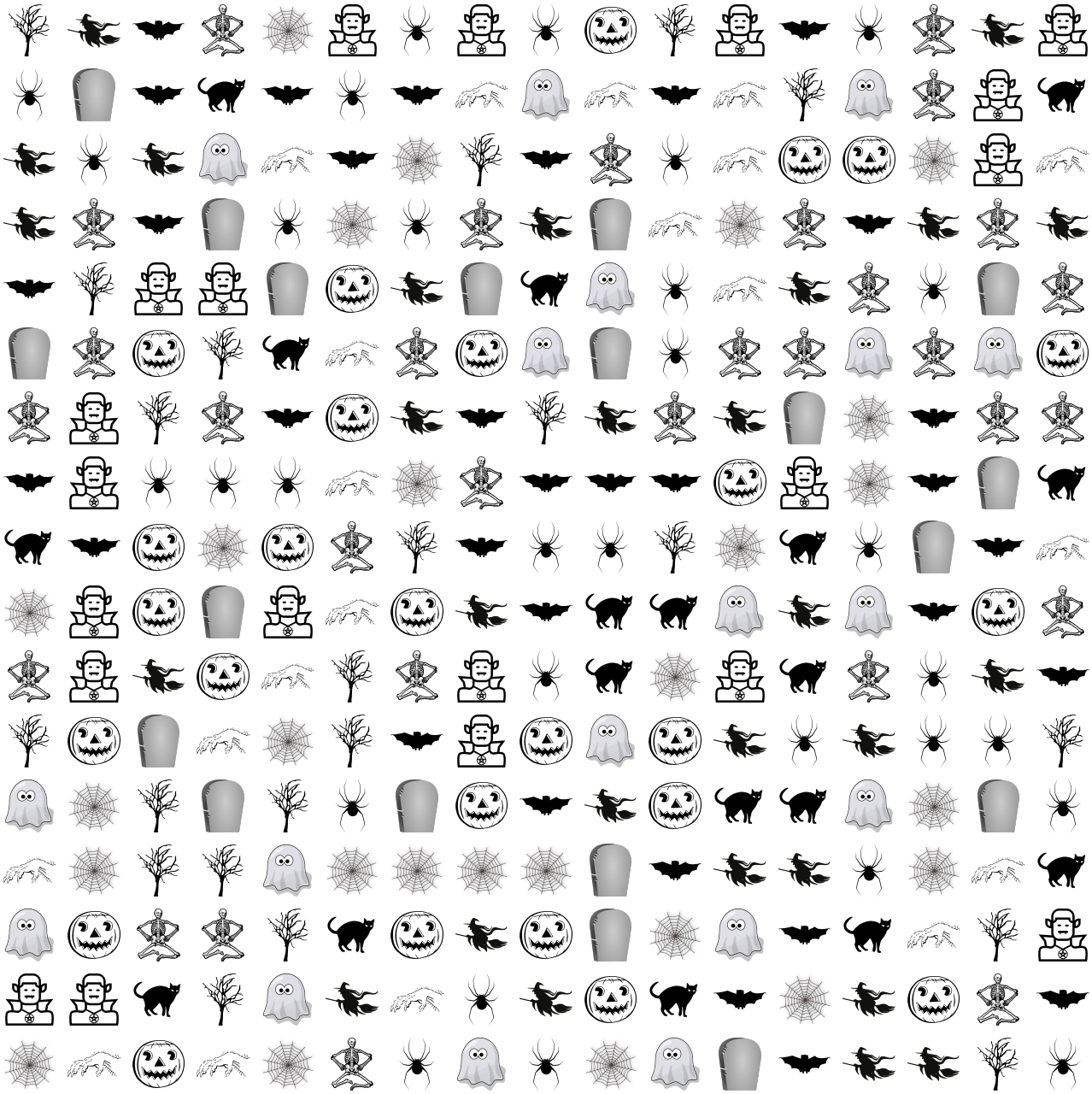

Count each type of Halloween picture.

| | | | | | |
|---|---|---|---|---|---|
| 32 | bats | 26 | pumpkins | 22 | trees |
| 18 | cats | 30 | skeletons | 20 | vampires |
| 18 | ghosts | 30 | spiders | 26 | spider webs |
| 20 | monster hands | 19 | tombstones | 28 | witches |

# Counting Halloween Super Scatters (J)

Name: _____ Date: _____

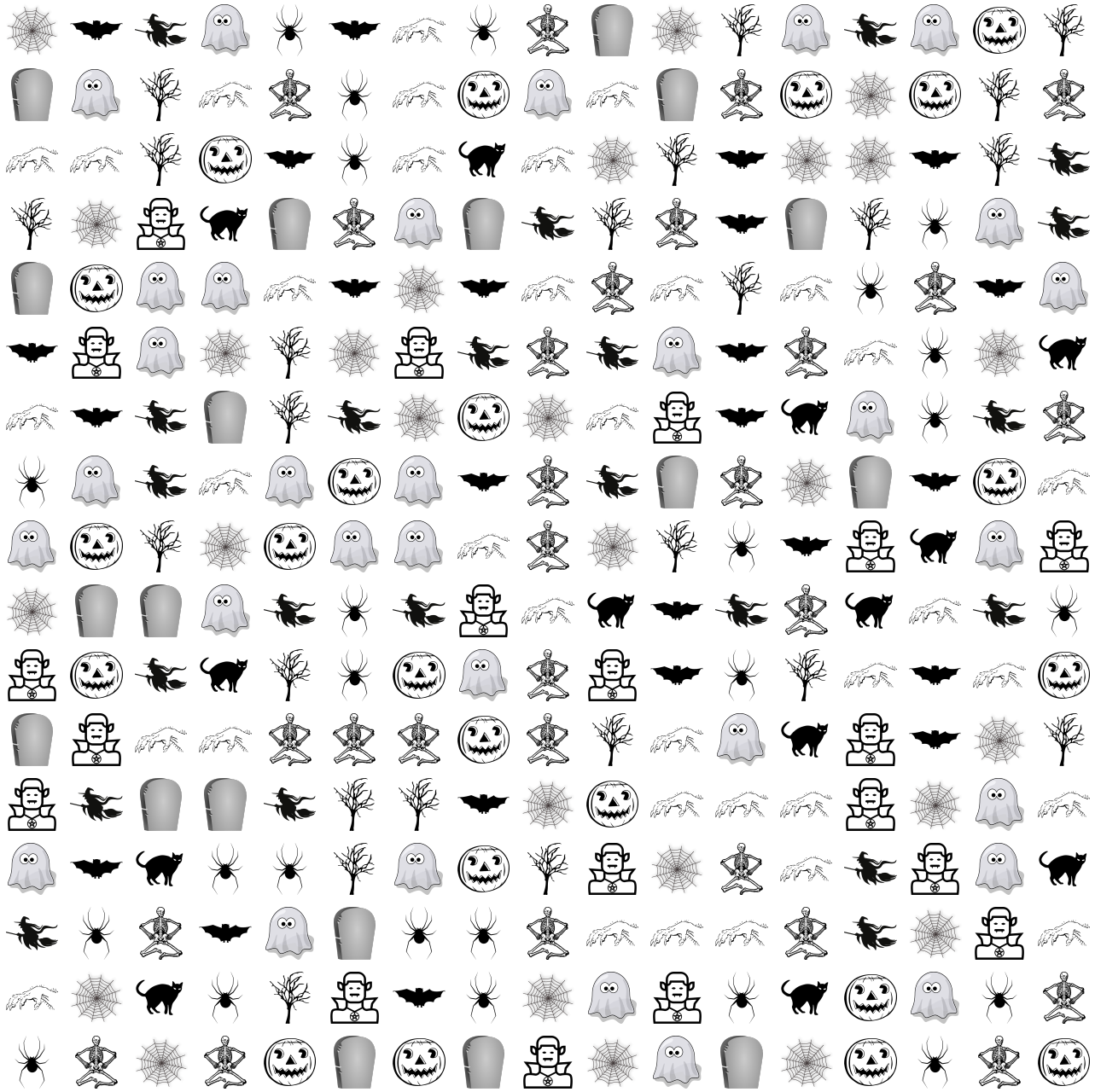

Count each type of Halloween picture.

| | | | | | |
|---|---|---|---|---|---|
| | bats | | pumpkins | | trees |
| | cats | | skeletons | | vampires |
| | ghosts | | spiders | | spider webs |
| | monster hands | | tombstones | | witches |

# Counting Halloween Super Scatters (J) Answers

Name: _____ Date: _____

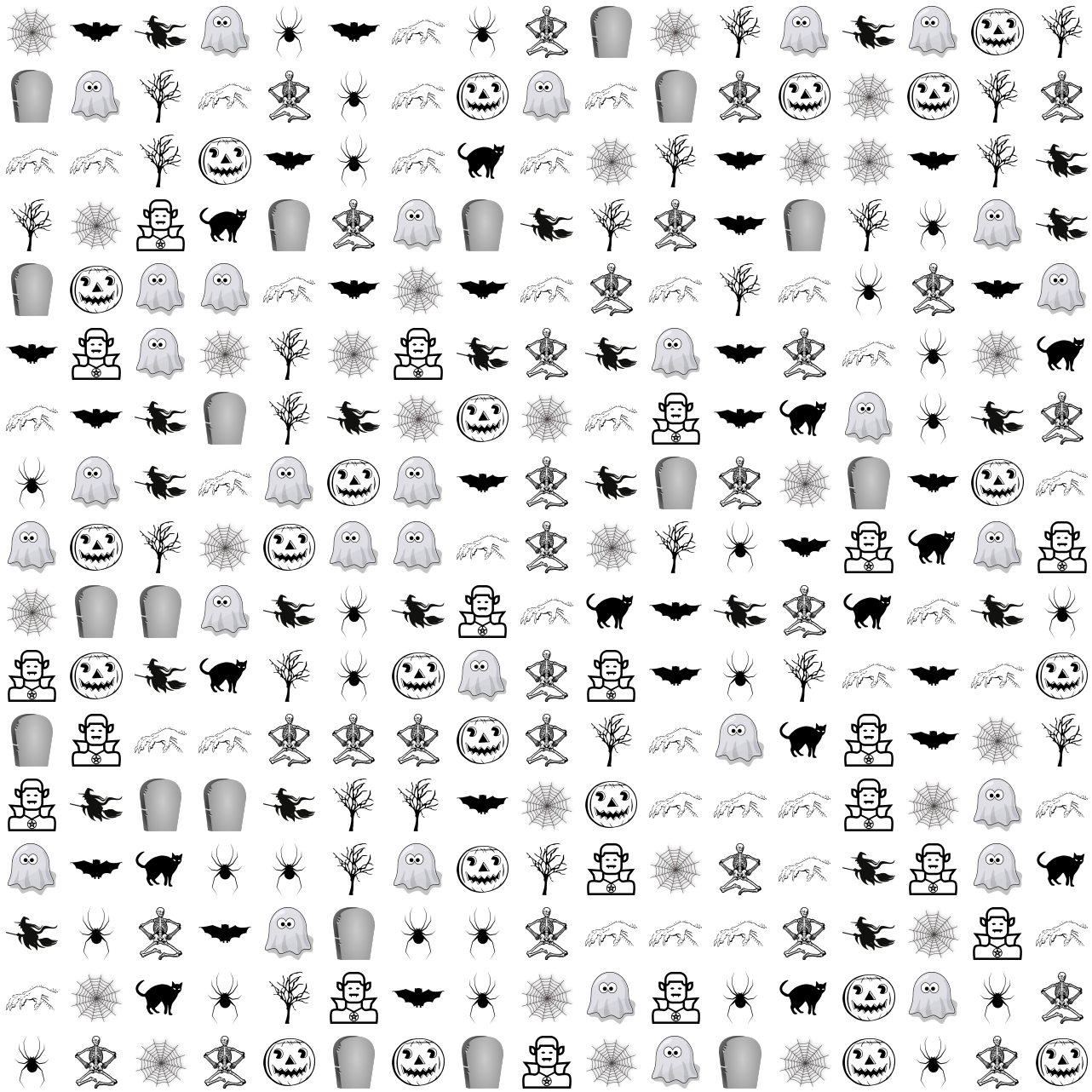

Count each type of Halloween picture.

| | | | | | |
|---|---|---|---|---|---|
| 24 | bats | 22 | pumpkins | 24 | trees |
| 13 | cats | 28 | skeletons | 19 | vampires |
| 31 | ghosts | 25 | spiders | 27 | spider webs |
| 35 | monster hands | 19 | tombstones | 22 | witches |