# Halloween Counting (A)

Count the number of items in each group.

____

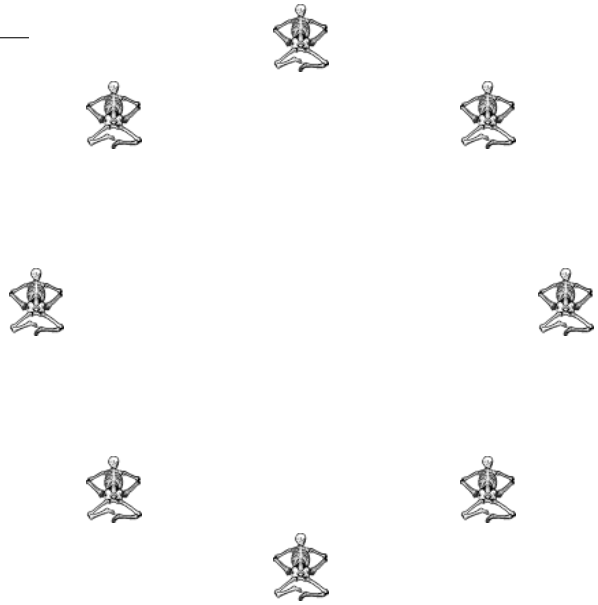

____

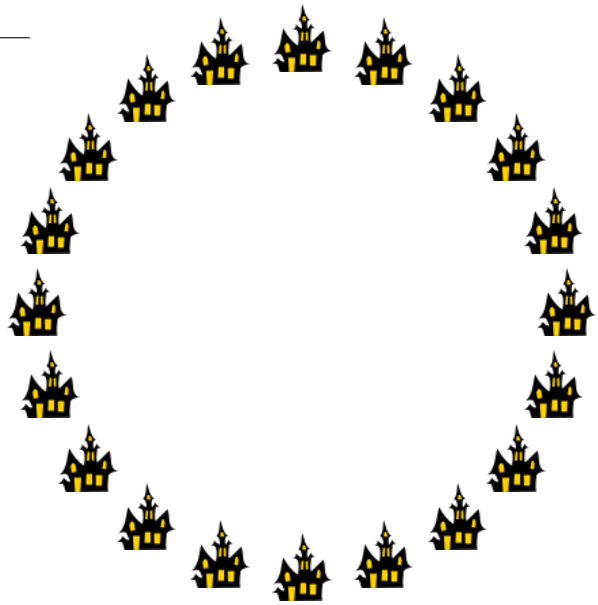

____

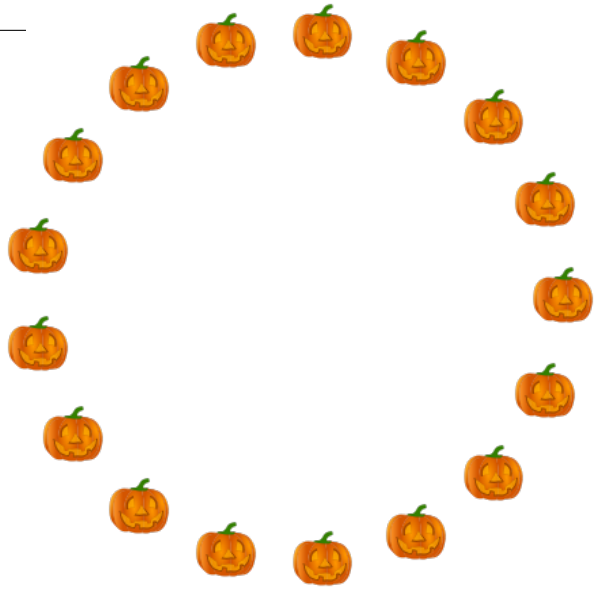

____

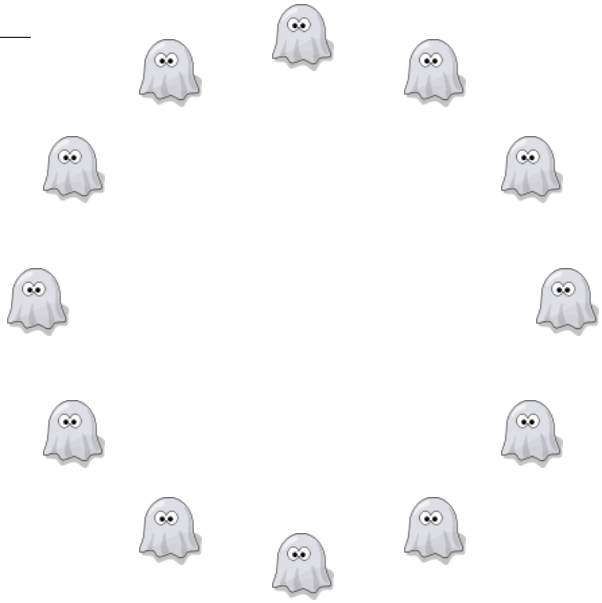

Happy Halloween from Math-Drills.com!

# Halloween Counting (A) Answers

Count the number of items in each group.

8

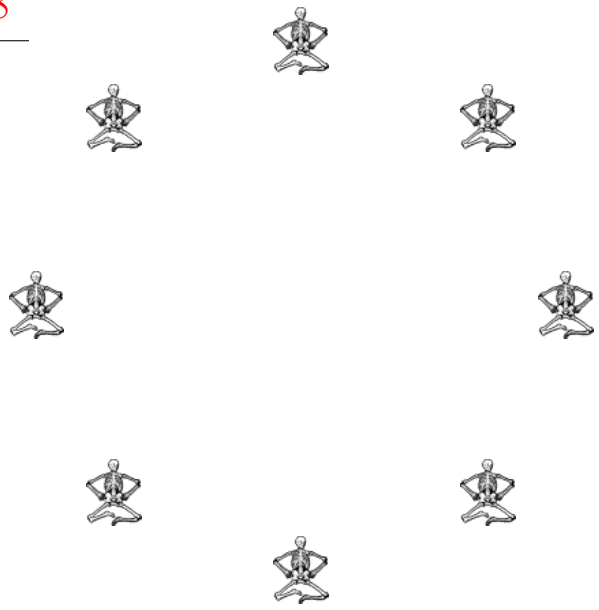

20

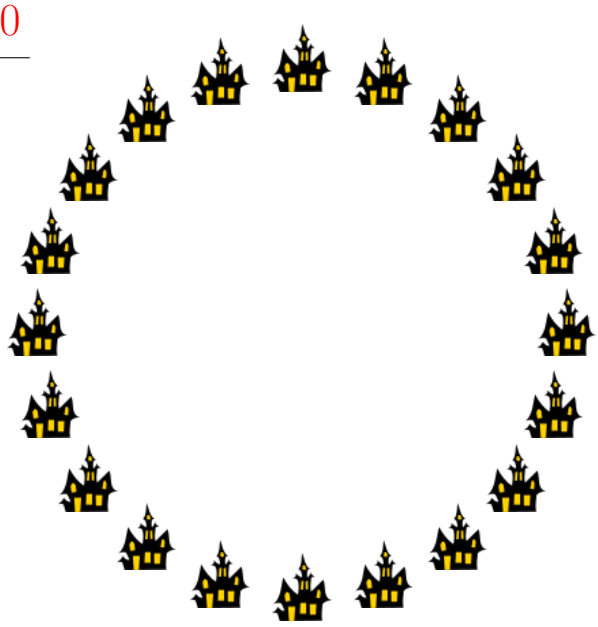

17

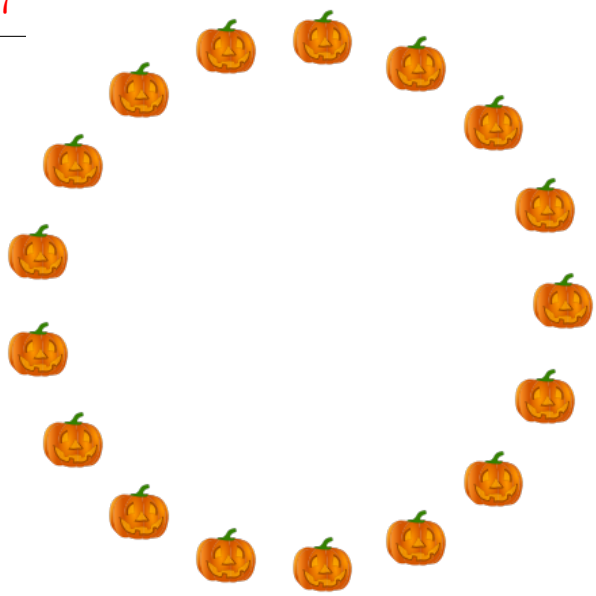

12

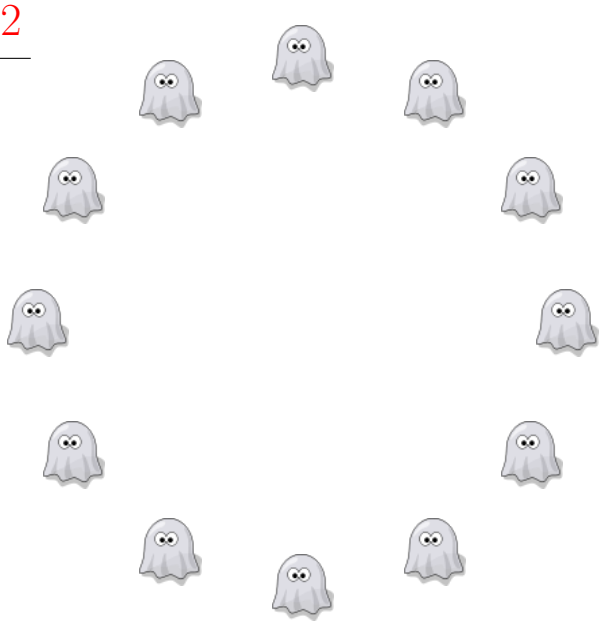

Happy Halloween from Math-Drills.com!