Counting Halloween Rectangles (C)

Name: _____ Date: _____

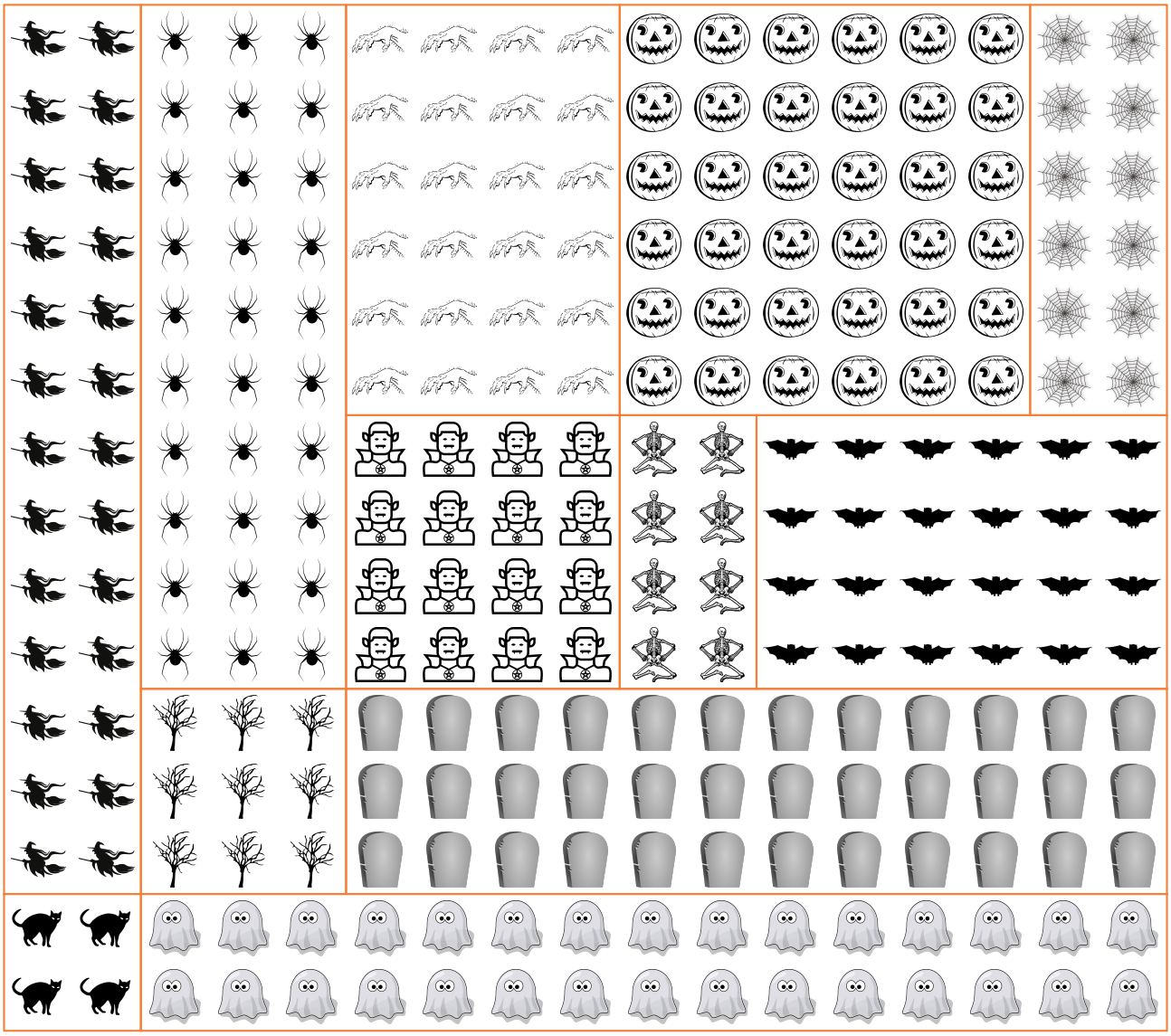

Count each group of Halloween pictures.

	cats		vampires
	ghosts		skeletons
	witches		bats
	trees		monster hands
	tombstones		pumpkins
	spiders		spider webs

Counting Halloween Rectangles (C) Answers

Name: _____ Date: _____

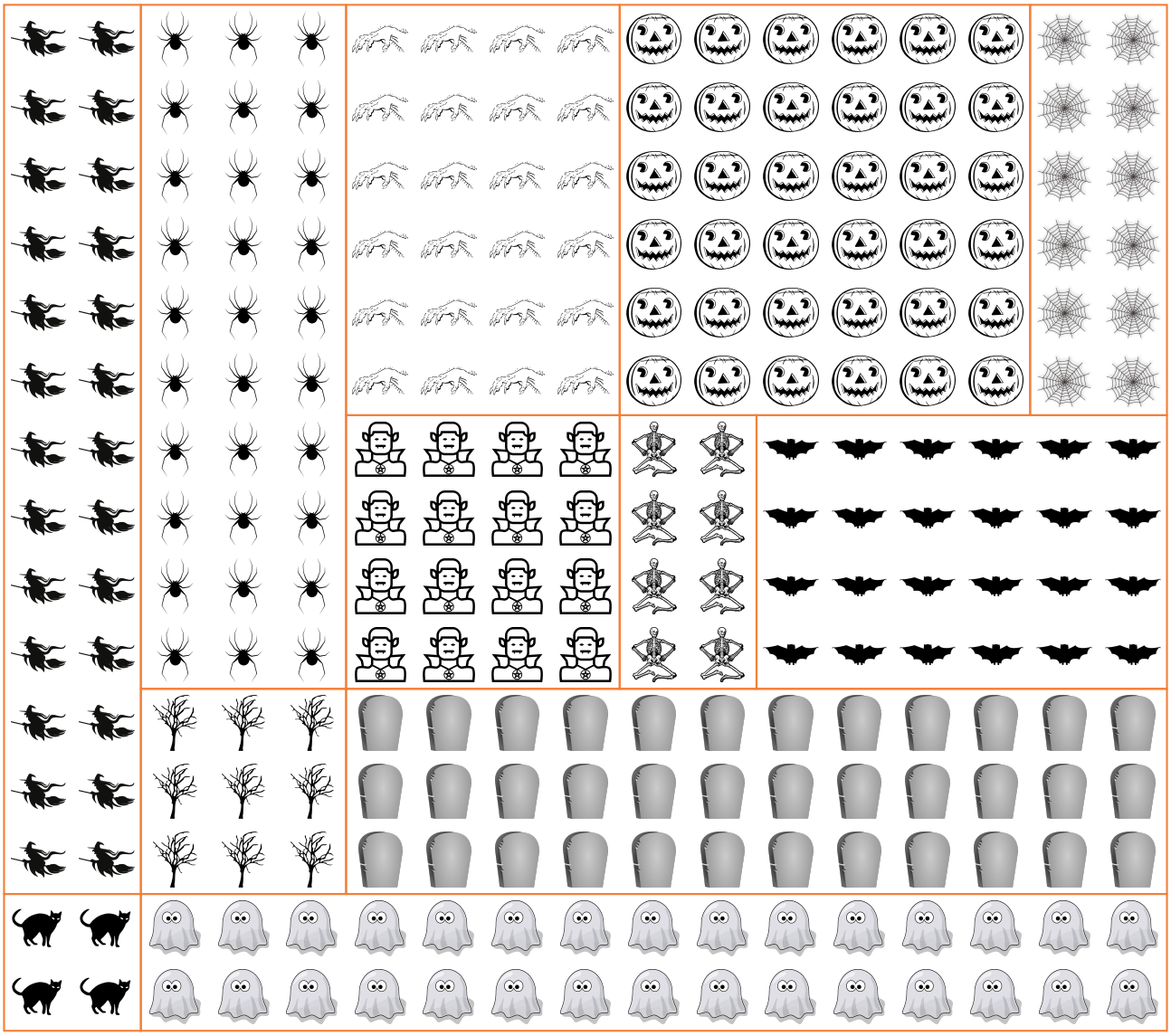

Count each group of Halloween pictures.

4	cats	16	vampires
30	ghosts	8	skeletons
26	witches	24	bats
9	trees	24	monster hands
36	tombstones	36	pumpkins
30	spiders	12	spider webs