Counting Halloween Rectangles (D)

Name: _____ Date: _____

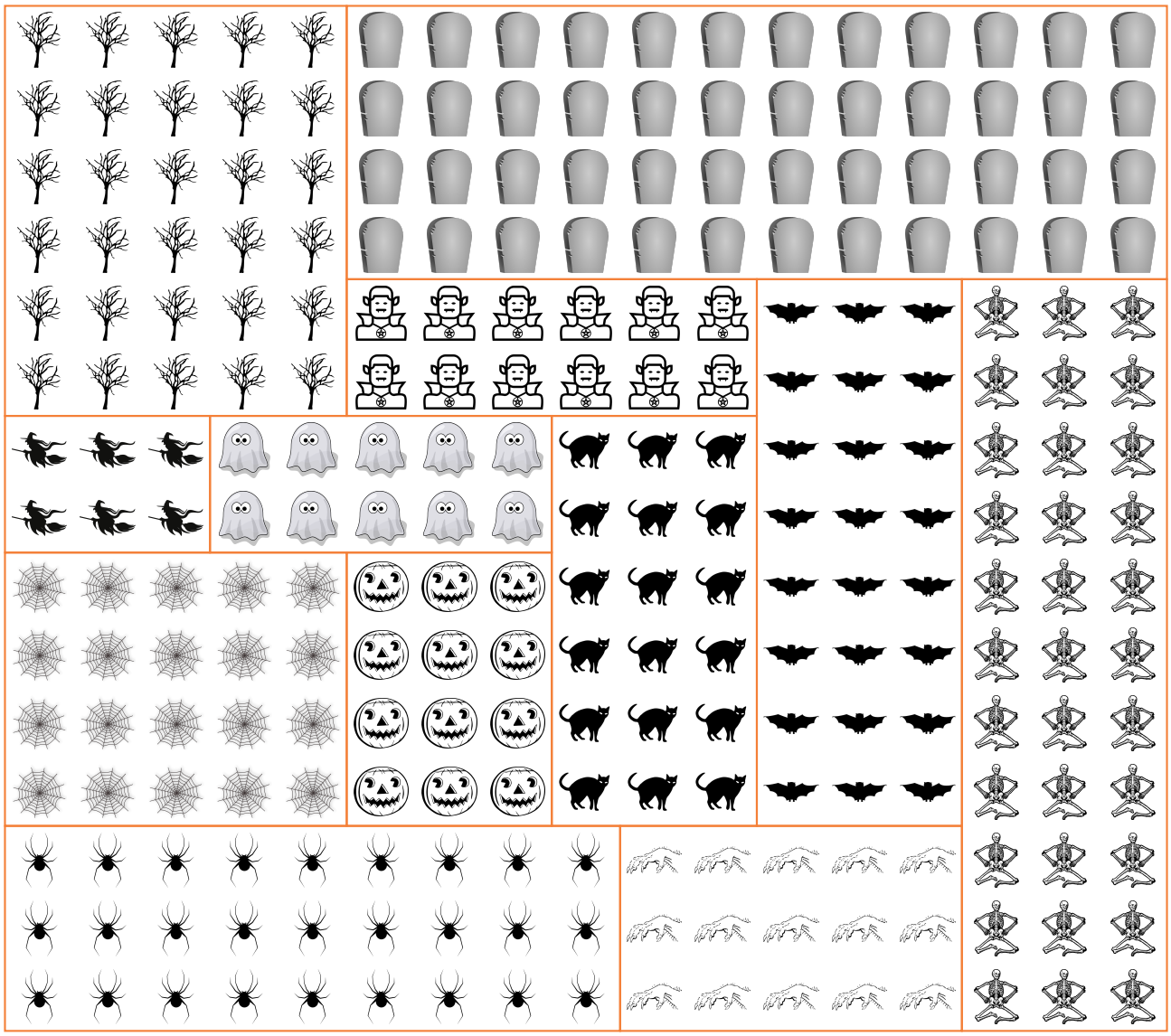

Count each group of Halloween pictures.

☐	spiders	☐	bats
☐	monster hands	☐	witches
☐	skeletons	☐	ghosts
☐	spider webs	☐	trees
☐	pumpkins	☐	vampires
☐	cats	☐	tombstones

Counting Halloween Rectangles (D) Answers

Name: _____ Date: _____

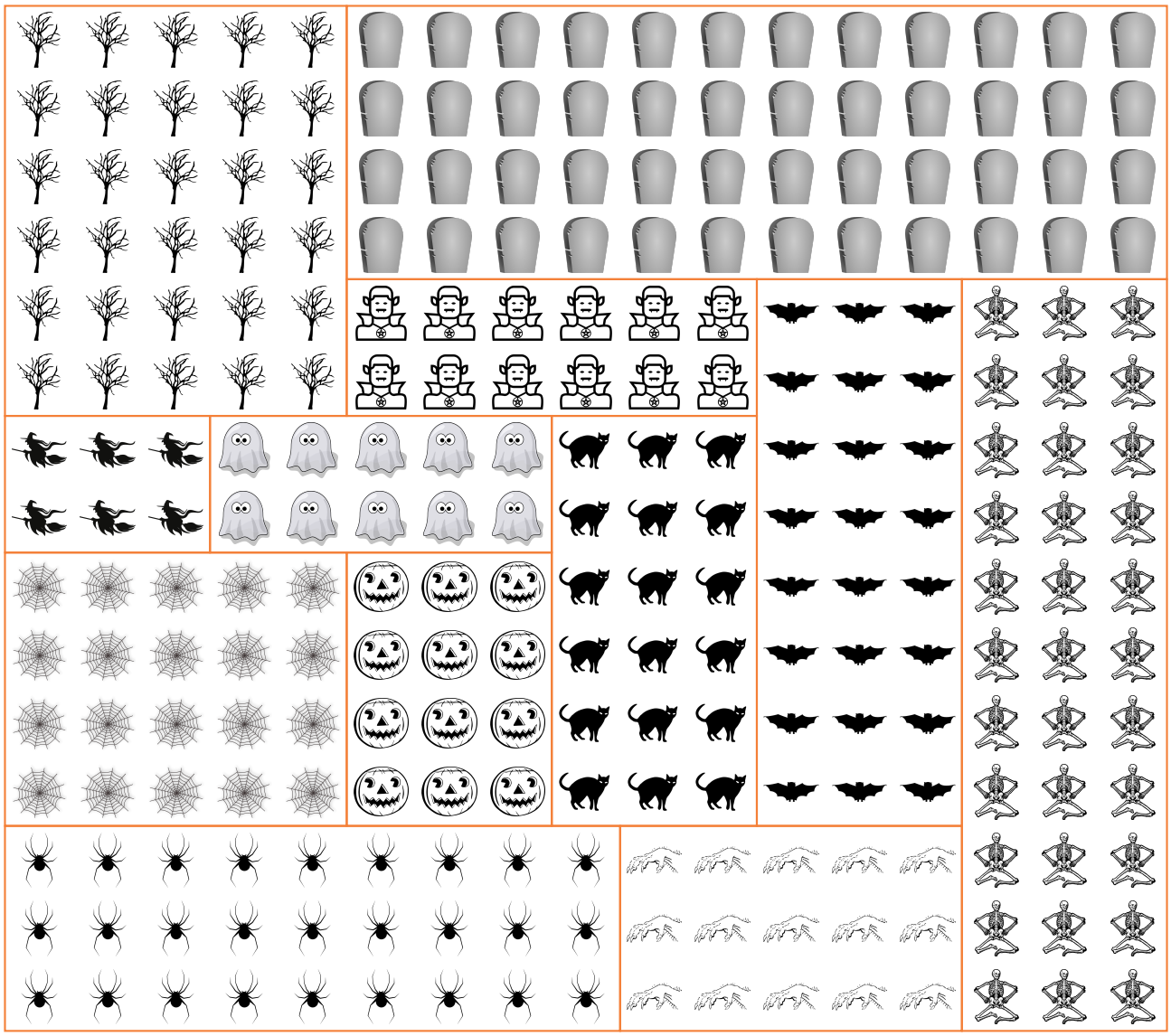

Count each group of Halloween pictures.

27	spiders	24	bats
15	monster hands	6	witches
33	skeletons	10	ghosts
20	spider webs	30	trees
12	pumpkins	12	vampires
18	cats	48	tombstones