Counting Halloween Rectangles (E)

Name: _____ Date: _____

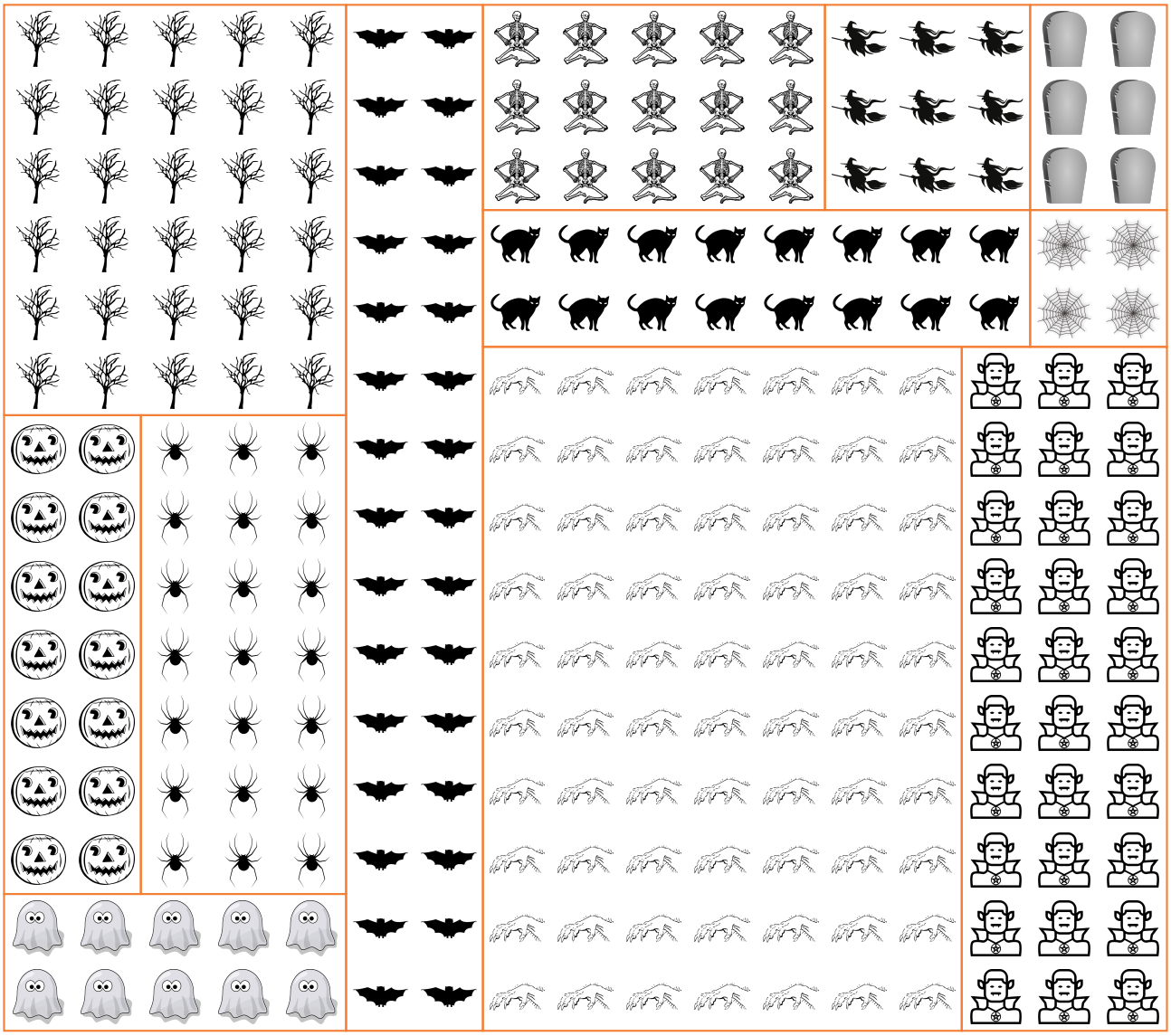

Count each group of Halloween pictures.

☐	ghosts	☐	trees
☐	bats	☐	cats
☐	monster hands	☐	spider webs
☐	vampires	☐	skeletons
☐	pumpkins	☐	witches
☐	spiders	☐	tombstones

Counting Halloween Rectangles (E) Answers

Name: _____ Date: _____

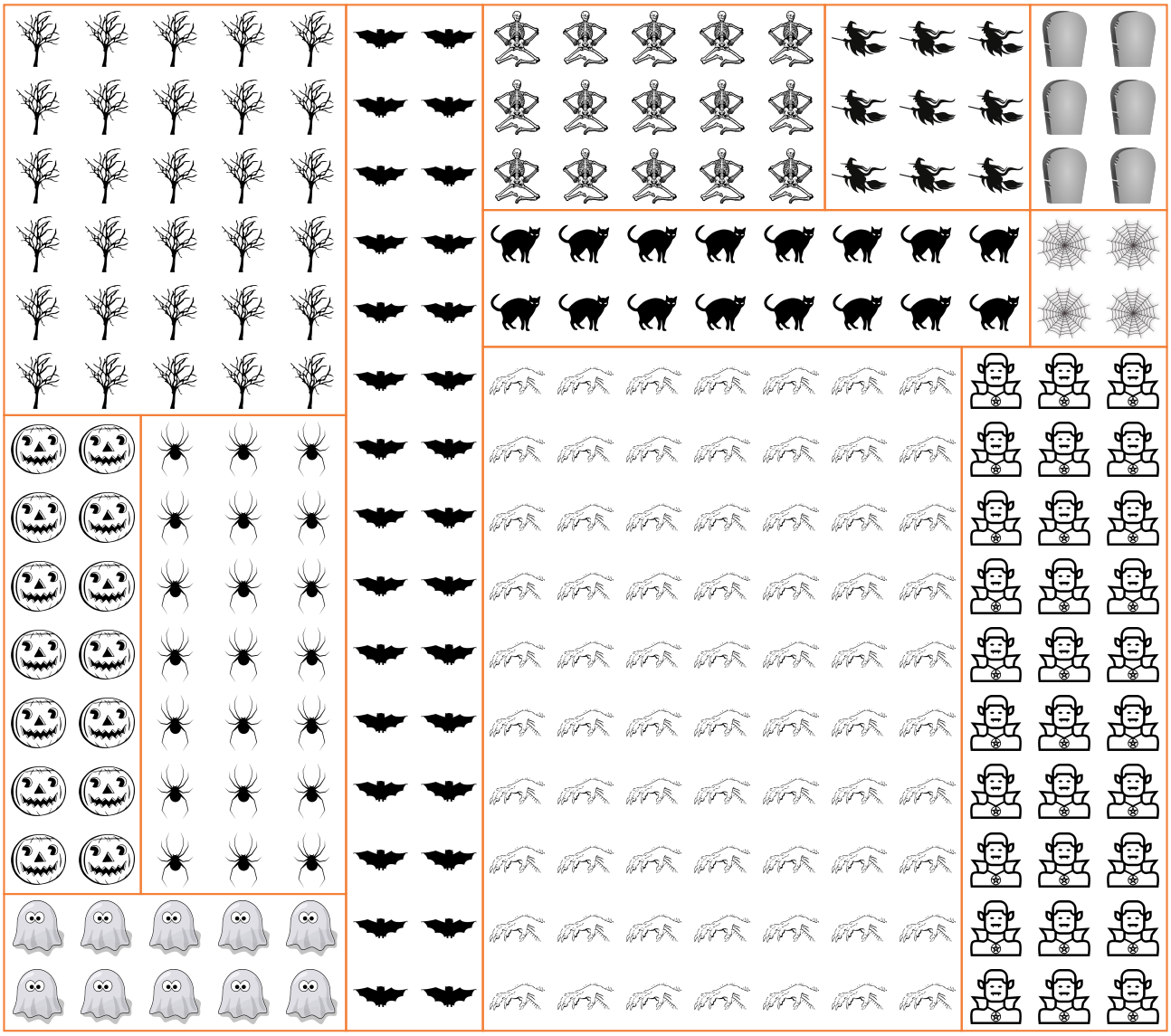

Count each group of Halloween pictures.

10	ghosts	30	trees
30	bats	16	cats
70	monster hands	4	spider webs
30	vampires	15	skeletons
14	pumpkins	9	witches
21	spiders	6	tombstones