Counting Halloween Rectangles (G)

Name: _____ Date: _____

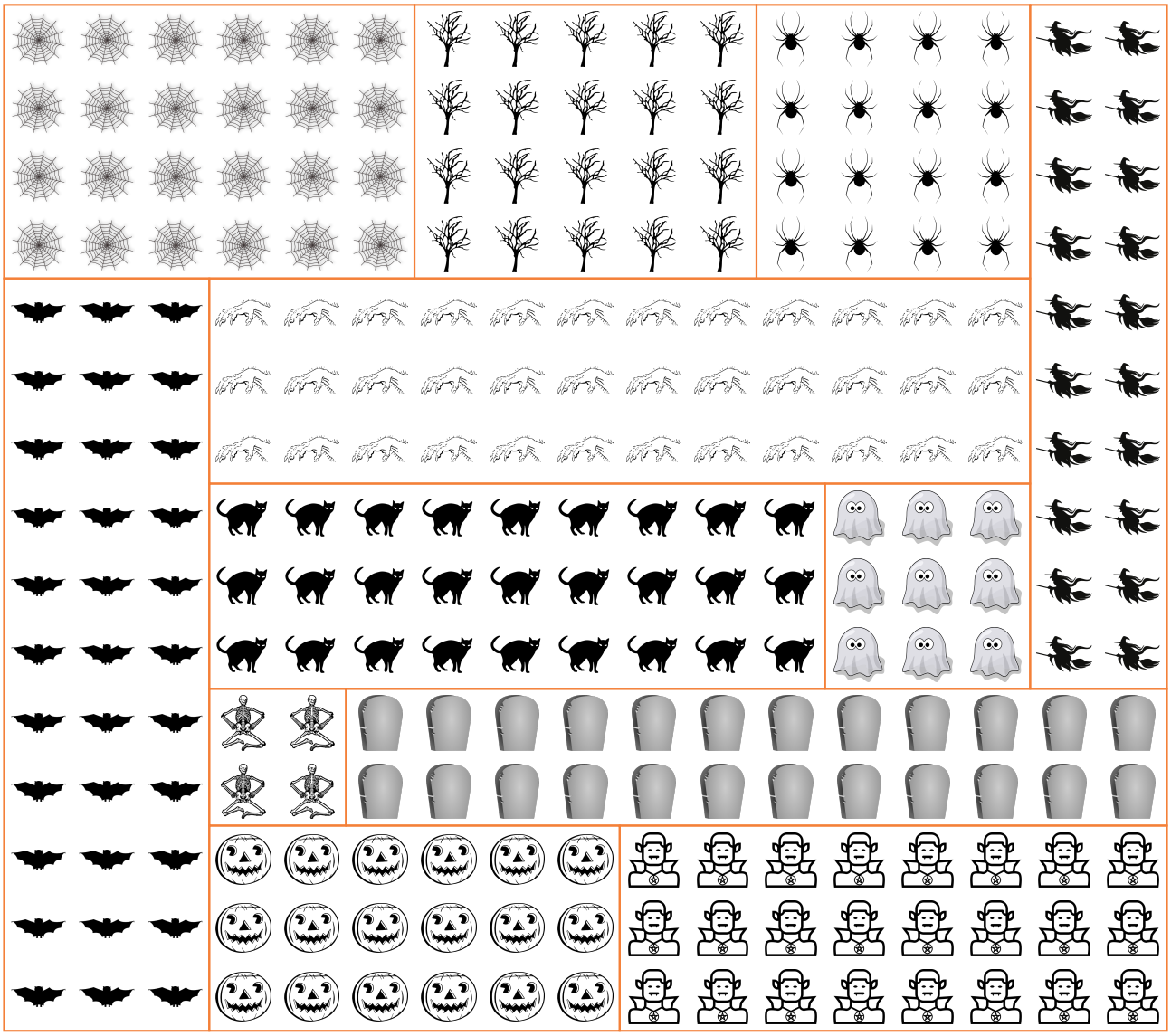

Count each group of Halloween pictures.

☐	bats	☐	ghosts
☐	pumpkins	☐	witches
☐	vampires	☐	monster hands
☐	skeletons	☐	spider webs
☐	tombstones	☐	trees
☐	cats	☐	spiders

Counting Halloween Rectangles (G) Answers

Name: _____ Date: _____

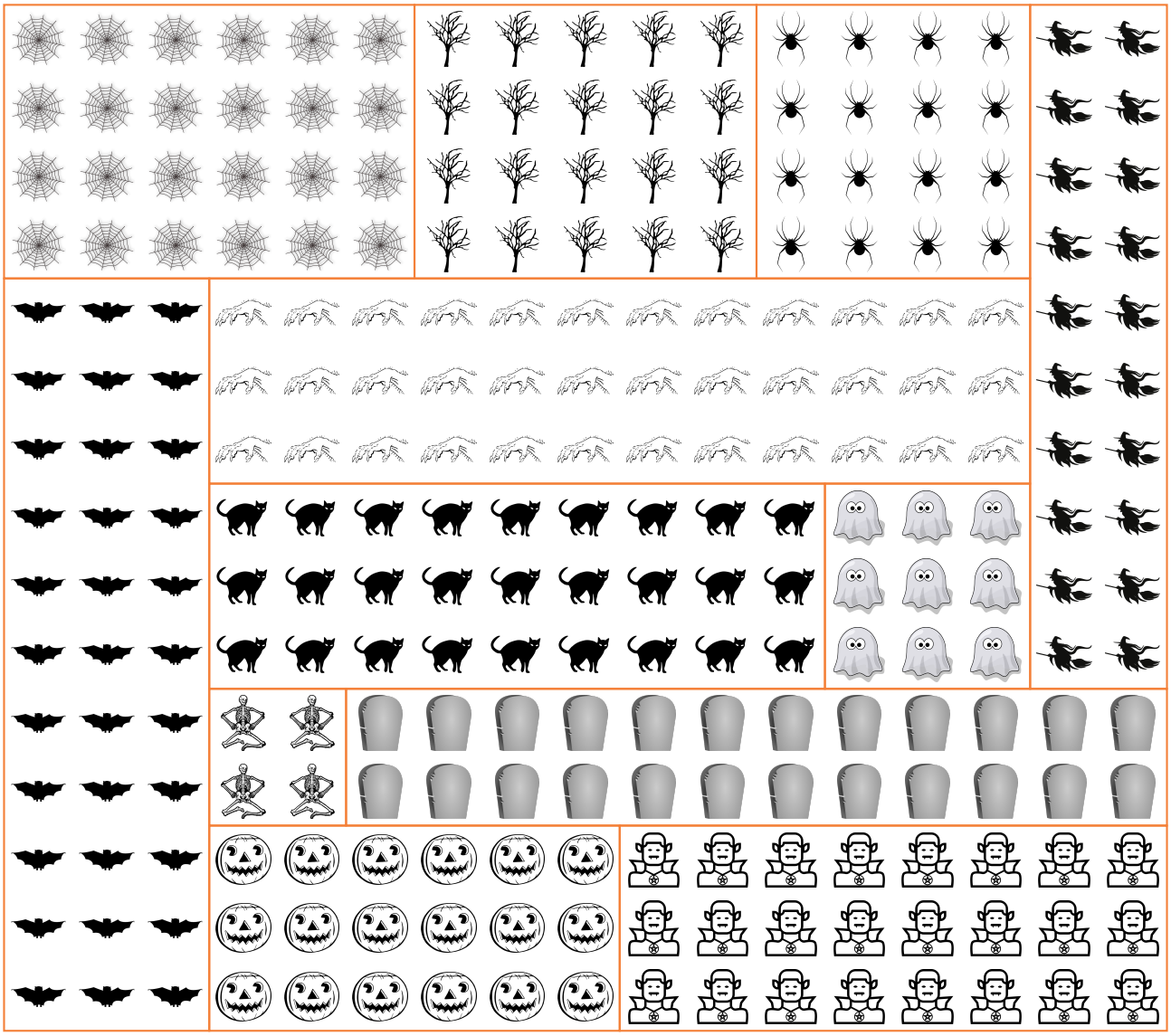

Count each group of Halloween pictures.

33	bats	9	ghosts
18	pumpkins	20	witches
24	vampires	36	monster hands
4	skeletons	24	spider webs
24	tombstones	20	trees
27	cats	16	spiders