HALLOWEEN COUNTING (B)

Name: _____ Date: _____ Score: _____ /4

Count the number of items in each group, if you dare!

1.

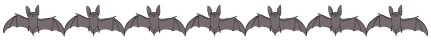

There are ☐ bats.

2.

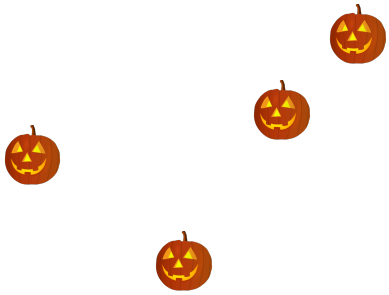

There are ☐ jack-o'-lanterns.

3.

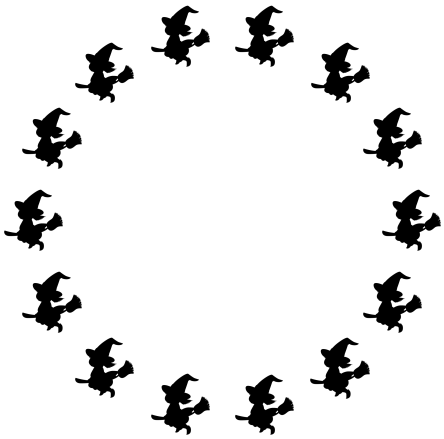

There are ☐ witches.

4.

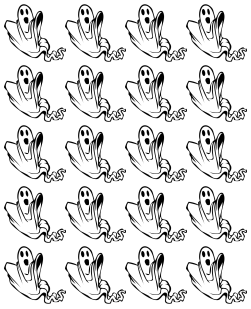

There are ☐ ghosts.

HALLOWEEN COUNTING (B) ANSWERS

Name: _____ Date: _____ Score: _____ /4

Count the number of items in each group, if you dare!

1.

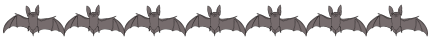

There are 7 bats.

2.

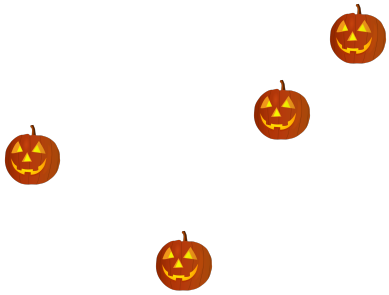

There are 4 jack-o'-lanterns.

3.

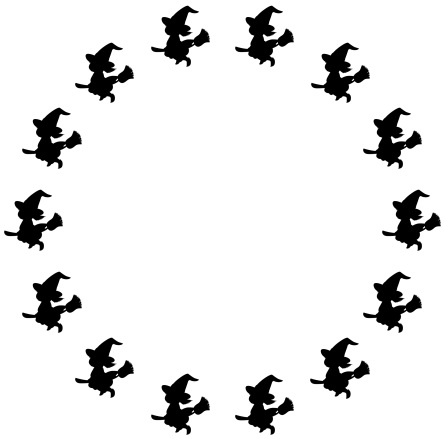

There are 14 witches.

4.

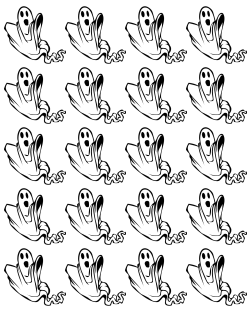

There are 20 ghosts.