HALLOWEEN COUNTING (A)

Name: _____ Date: _____ Score: _____ /4

Count the number of items in each group, if you dare!

1.

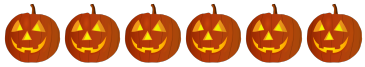

There are ☐ jack-o'-lanterns.

2.

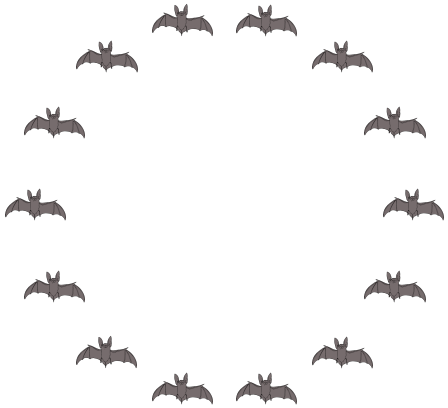

There are ☐ bats.

3.

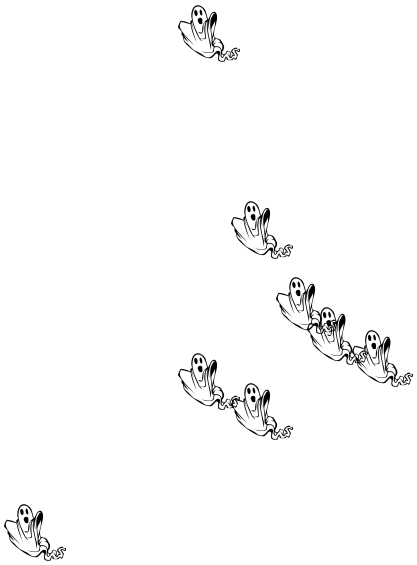

There are ☐ ghosts.

4.

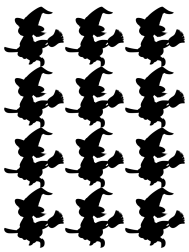

There are ☐ witches.

Halloween Counting (A) Answers

Name: _____ Date: _____ Score: _____ /4

Count the number of items in each group, if you dare!

1.

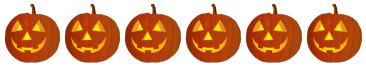

There are 6 jack-o'-lanterns.

2.

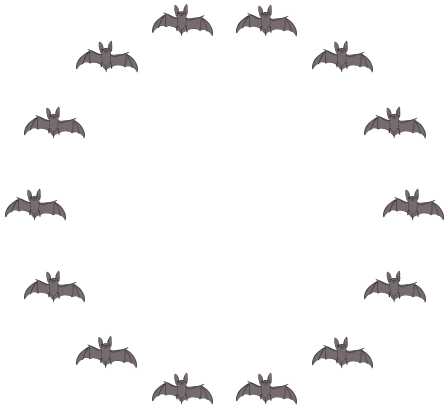

There are 14 bats.

3.

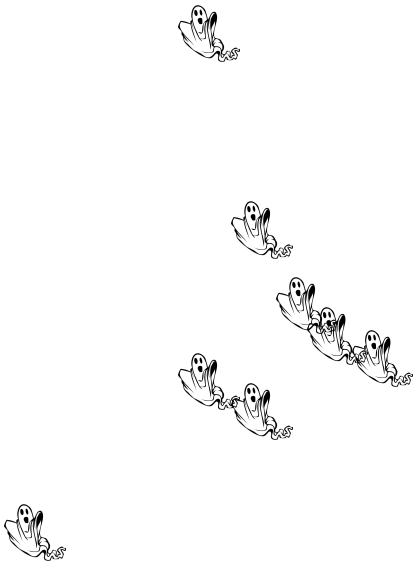

There are 8 ghosts.

4.

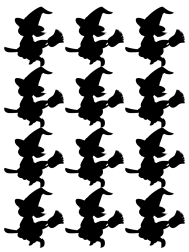

There are 12 witches.

HALLOWEEN COUNTING (B)

Name: _____ Date: _____ Score: _____ /4

Count the number of items in each group, if you dare!

1.

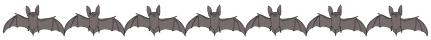

There are ☐ bats.

2.

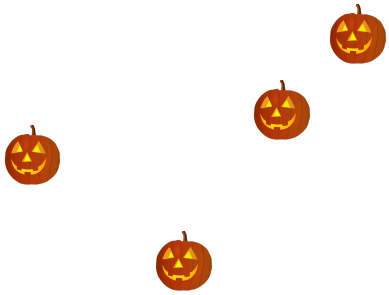

There are ☐ jack-o'-lanterns.

3.

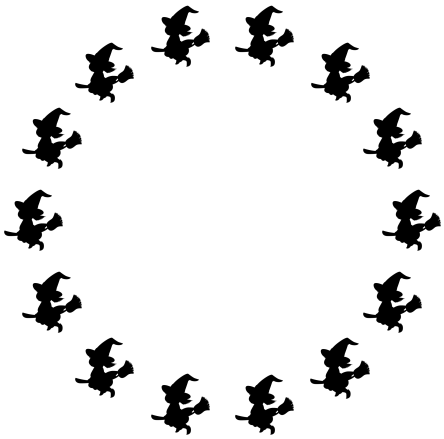

There are ☐ witches.

4.

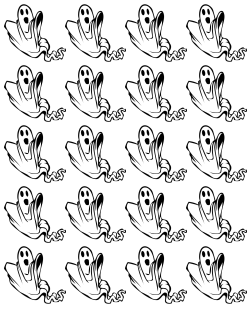

There are ☐ ghosts.

HALLOWEEN COUNTING (B) ANSWERS

Name: _____ Date: _____ Score: _____ /4

Count the number of items in each group, if you dare!

1.

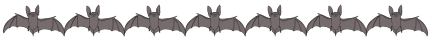

There are 7 bats.

2.

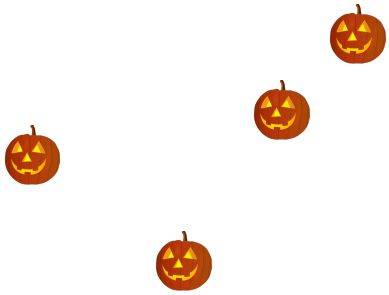

There are 4 jack-o'-lanterns.

3.

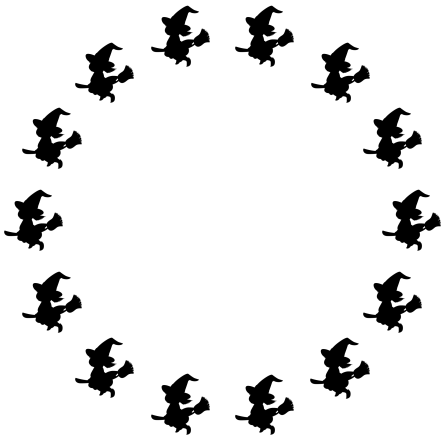

There are 14 witches.

4.

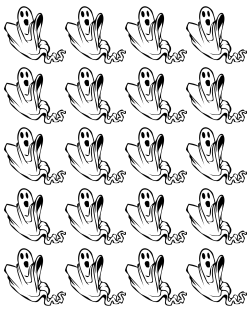

There are 20 ghosts.

HALLOWEEN COUNTING (C)

Name: _____ Date: _____ Score: _____ /4

Count the number of items in each group, if you dare!

1.

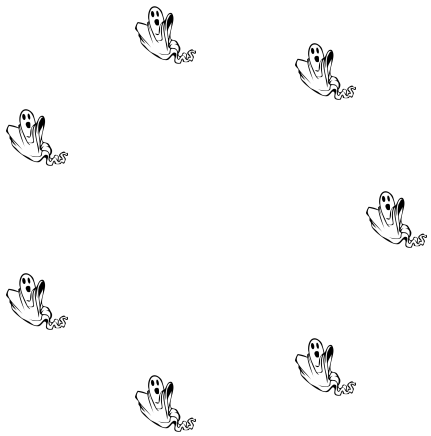

There are ____ ghosts.

2.

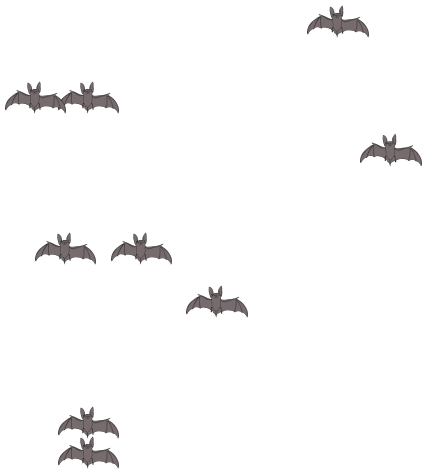

There are ____ bats.

3.

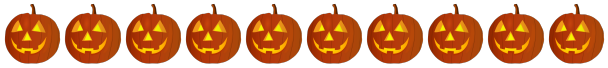

There are ____ jack-o'-lanterns.

4.

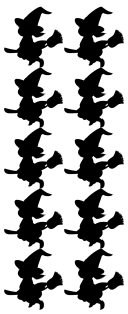

There are ____ witches.

Halloween Counting (C) Answers

Name: _____ Date: _____ Score: _____ /4

Count the number of items in each group, if you dare!

1.

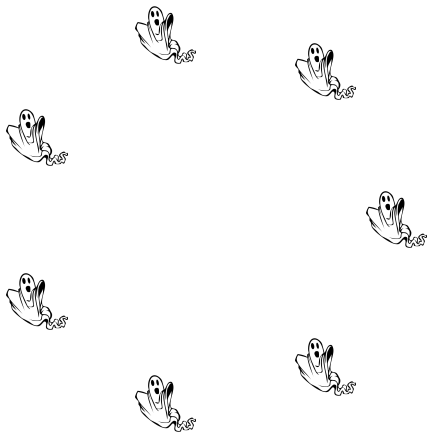

There are 7 ghosts.

2.

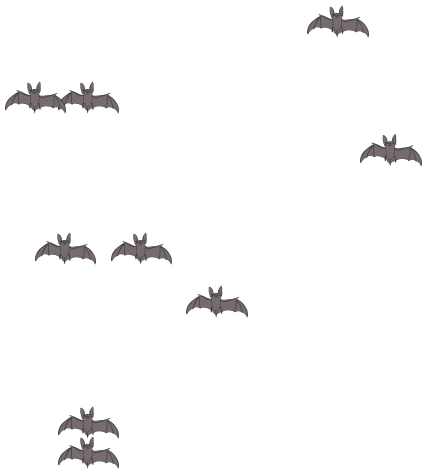

There are 9 bats.

3.

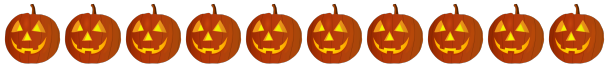

There are 10 jack-o'-lanterns.

4.

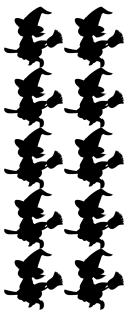

There are 10 witches.

HALLOWEEN COUNTING (D)

Name: _____ Date: _____ Score: _____ /4

Count the number of items in each group, if you dare!

1.

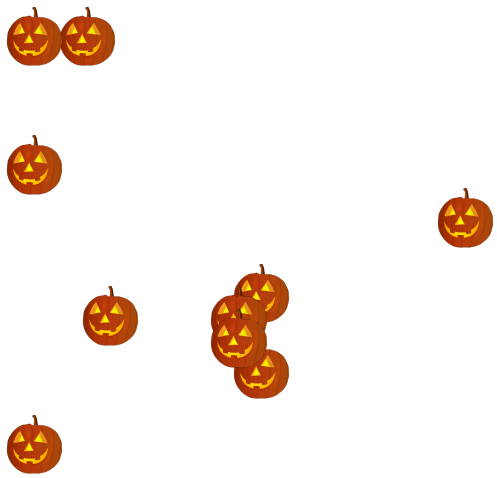

There are ☐ jack-o'-lanterns.

2.

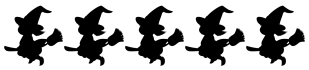

There are ☐ witches.

3.

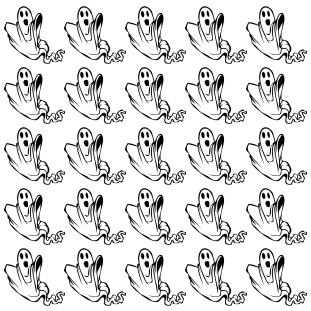

There are ☐ ghosts.

4.

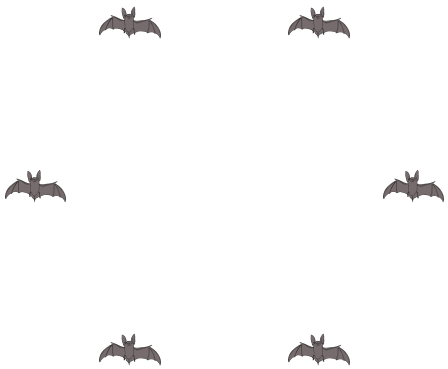

There are ☐ bats.

HALLOWEEN COUNTING (D) ANSWERS

Name: _____ Date: _____ Score: _____ /4

Count the number of items in each group, if you dare!

1.

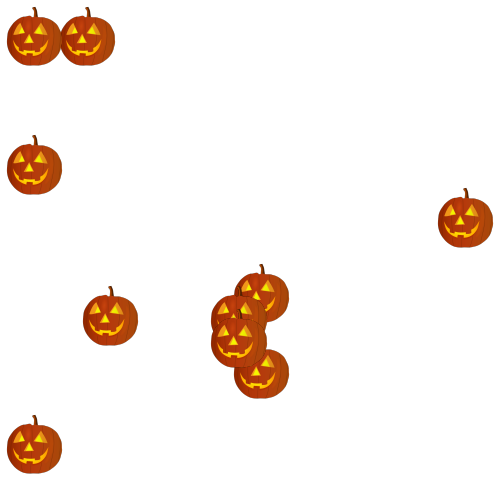

There are 10 jack-o'-lanterns.

2.

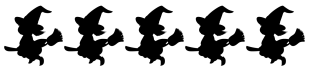

There are 5 witches.

3.

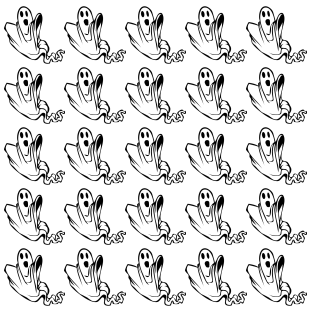

There are 25 ghosts.

4.

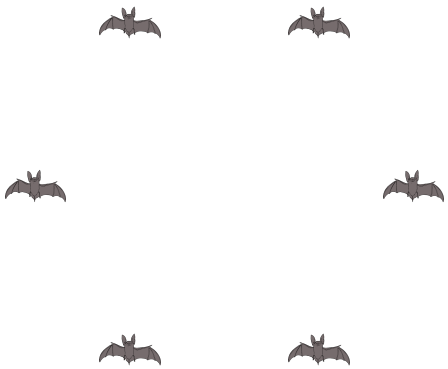

There are 6 bats.

HALLOWEEN COUNTING (E)

Name: _____ Date: _____ Score: _____ /4

Count the number of items in each group, if you dare!

1.

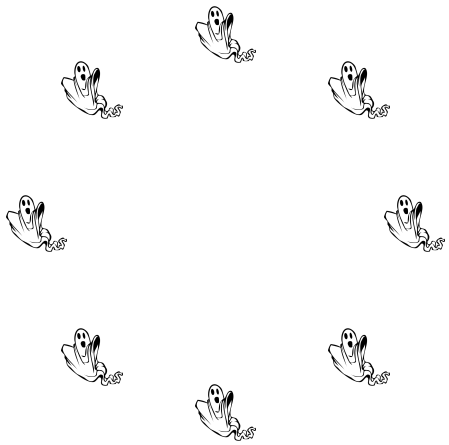

There are ____ ghosts.

2.

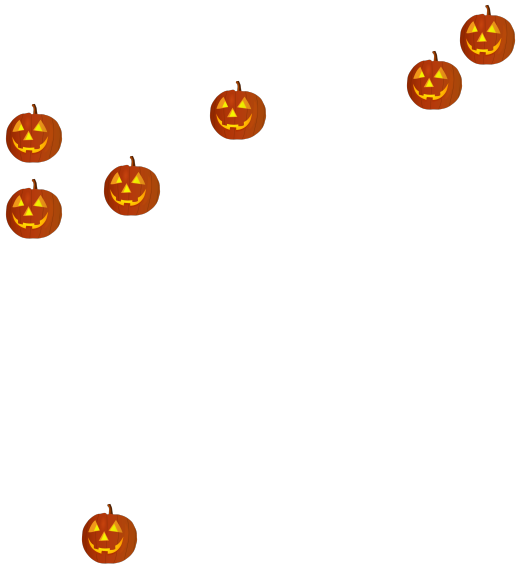

There are ____ jack-o'-lanterns.

3.

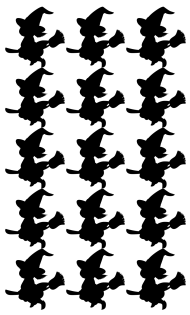

There are ____ witches.

4.

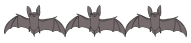

There are ____ bats.

HALLOWEEN COUNTING (E) ANSWERS

Name: _____ Date: _____ Score: _____ /4

Count the number of items in each group, if you dare!

1.

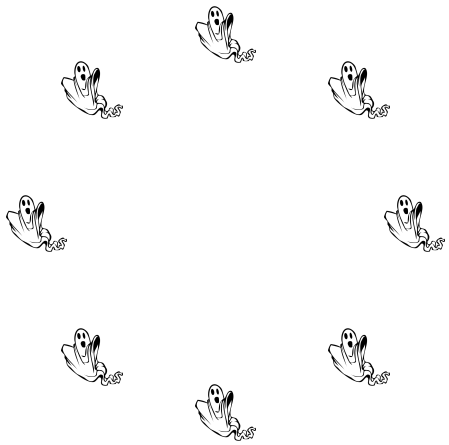

There are 8 ghosts.

2.

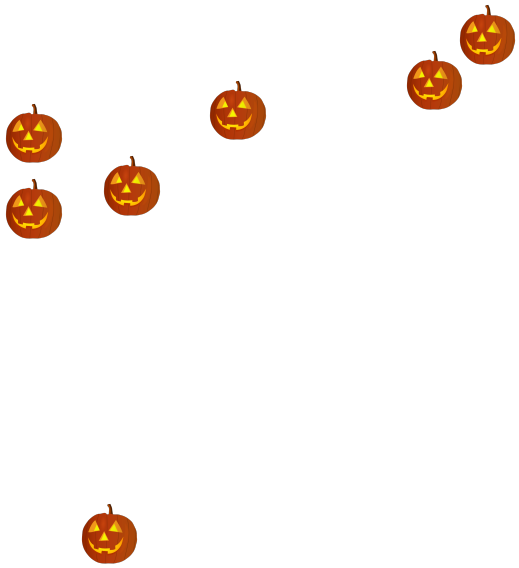

There are 7 jack-o'-lanterns.

3.

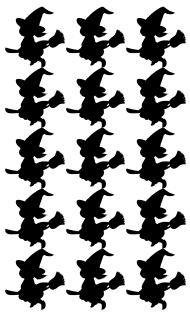

There are 15 witches.

4.

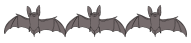

There are 3 bats.

HALLOWEEN COUNTING (F)

Name: _____ Date: _____ Score: _____ /4

Count the number of items in each group, if you dare!

1.

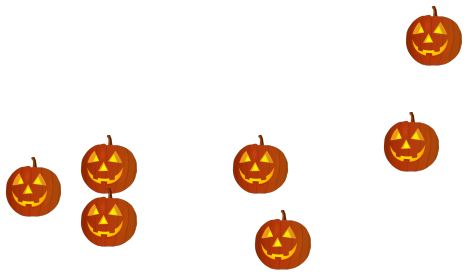

There are ☐ jack-o'-lanterns.

2.

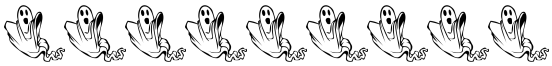

There are ☐ ghosts.

3.

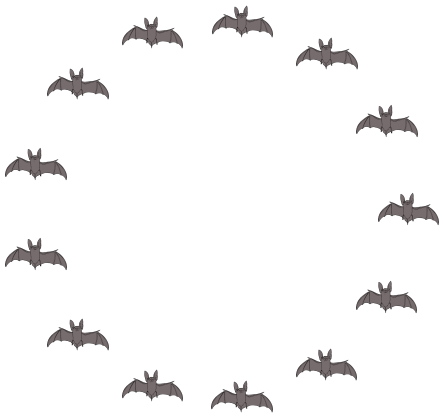

There are ☐ bats.

4.

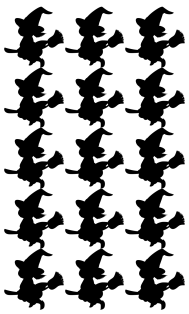

There are ☐ witches.

HALLOWEEN COUNTING (F) ANSWERS

Name: _____ Date: _____ Score: _____ /4

Count the number of items in each group, if you dare!

1.

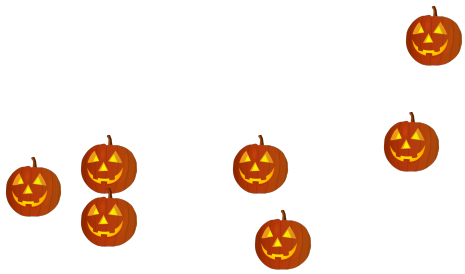

There are 7 jack-o'-lanterns.

2.

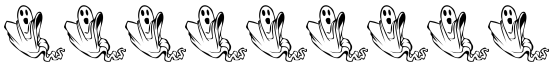

There are 9 ghosts.

3.

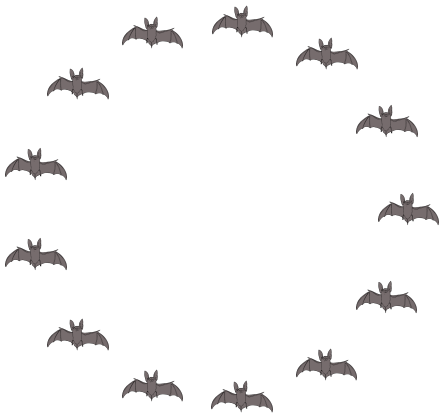

There are 13 bats.

4.

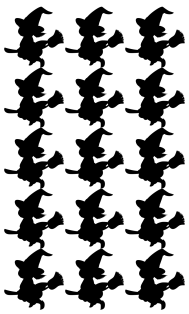

There are 15 witches.

HALLOWEEN COUNTING (G)

Name: _____ Date: _____ Score: _____ /4

Count the number of items in each group, if you dare!

1.

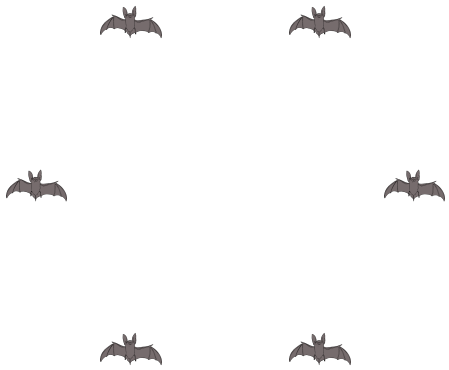

There are ☐ bats.

2.

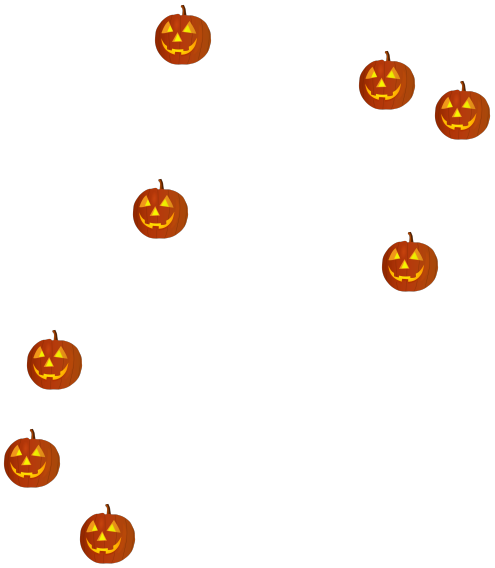

There are ☐ jack-o'-lanterns.

3.

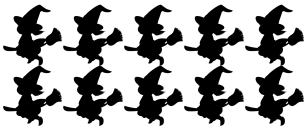

There are ☐ witches.

4.

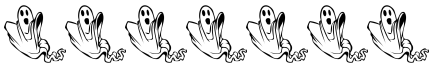

There are ☐ ghosts.

Halloween Counting (G) Answers

Name: _____ Date: _____ Score: _____ /4

Count the number of items in each group, if you dare!

1.

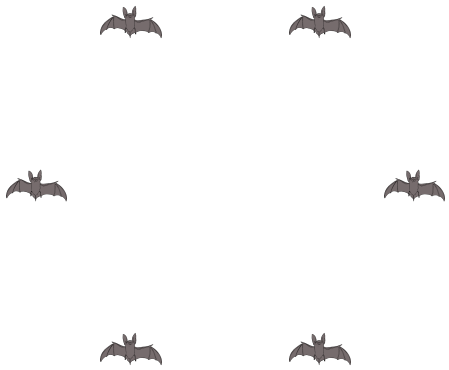

There are 6 bats.

2.

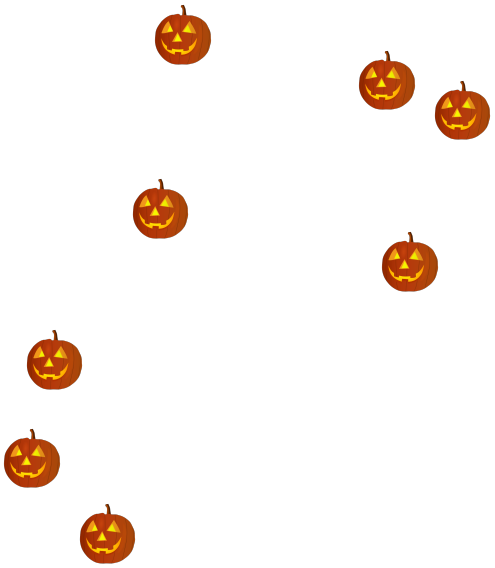

There are 8 jack-o'-lanterns.

3.

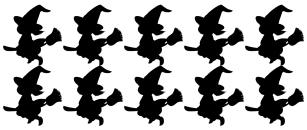

There are 10 witches.

4.

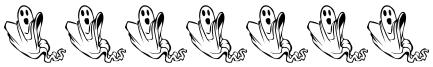

There are 7 ghosts.

HALLOWEEN COUNTING (H)

Name: _____ Date: _____ Score: _____ /4

Count the number of items in each group, if you dare!

1.

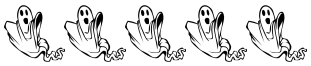

There are ____ ghosts.

2.

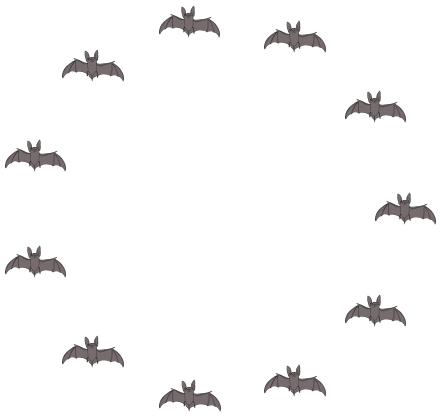

There are ____ bats.

3.

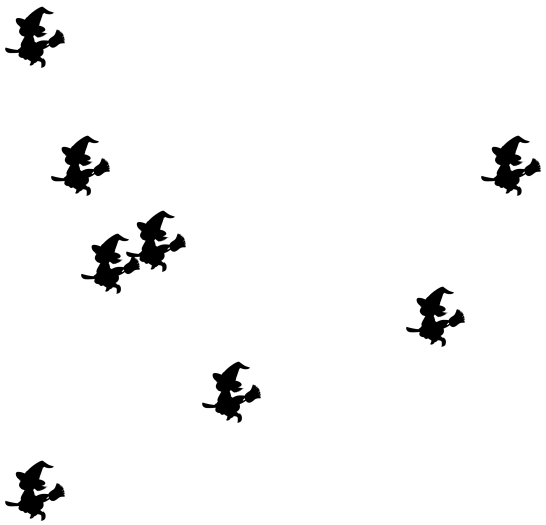

There are ____ witches.

4.

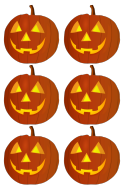

There are ____ jack-o'-lanterns.

HALLOWEEN COUNTING (H) ANSWERS

Name: _____ Date: _____ Score: _____ /4

Count the number of items in each group, if you dare!

1.

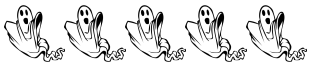

There are 5 ghosts.

2.

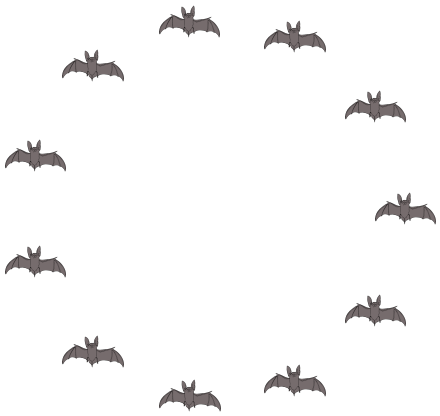

There are 11 bats.

3.

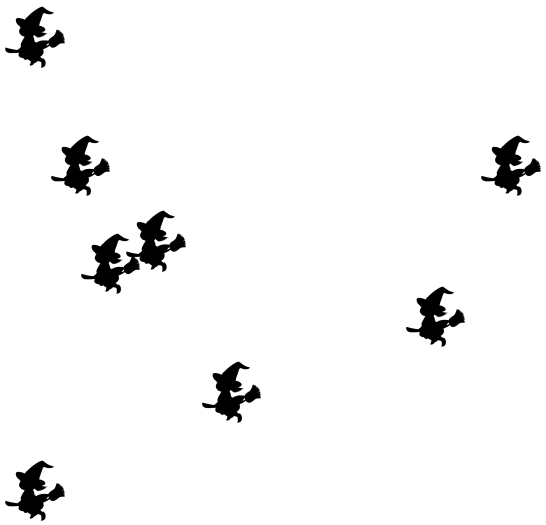

There are 8 witches.

4.

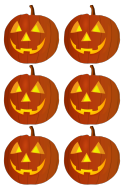

There are 6 jack-o'-lanterns.

HALLOWEEN COUNTING (1)

Name: _____ Date: _____ Score: _____ /4

Count the number of items in each group, if you dare!

1.

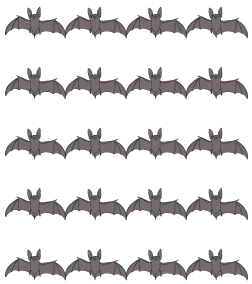

There are ☐ bats.

2.

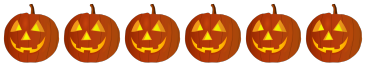

There are ☐ jack-o'-lanterns.

3.

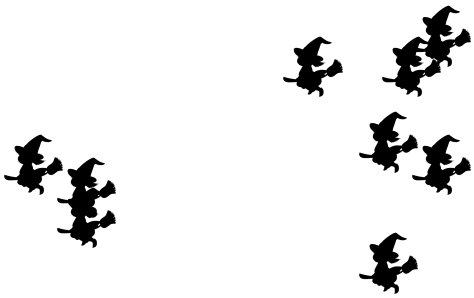

There are ☐ witches.

4.

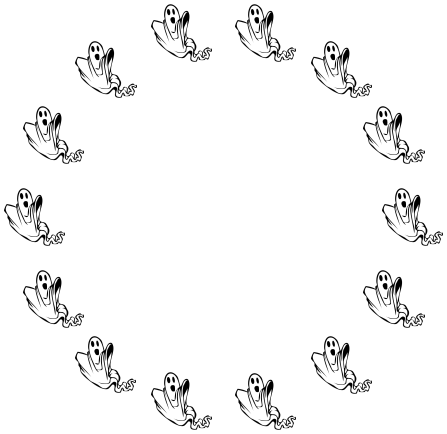

There are ☐ ghosts.

Halloween Counting (I) Answers

Name: _____ Date: _____ Score: _____ /4

Count the number of items in each group, if you dare!

1.

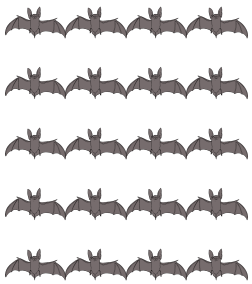

There are 20 bats.

2.

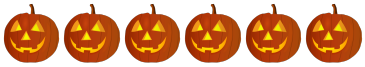

There are 6 jack-o'-lanterns.

3.

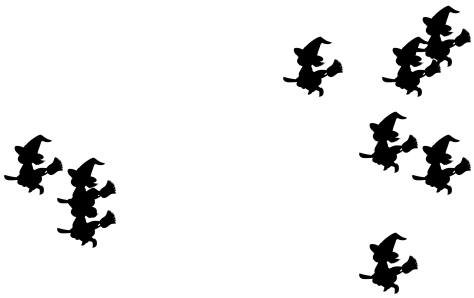

There are 9 witches.

4.

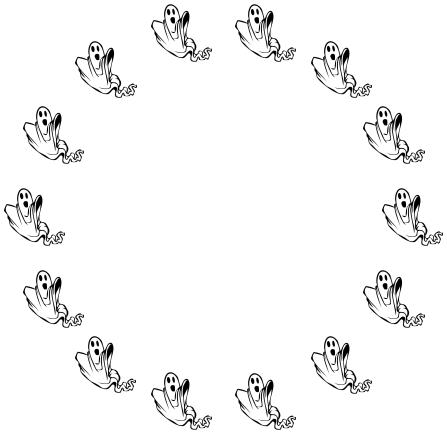

There are 14 ghosts.

HALLOWEEN COUNTING (J)

Name: _____ Date: _____ Score: _____ /4

Count the number of items in each group, if you dare!

1.

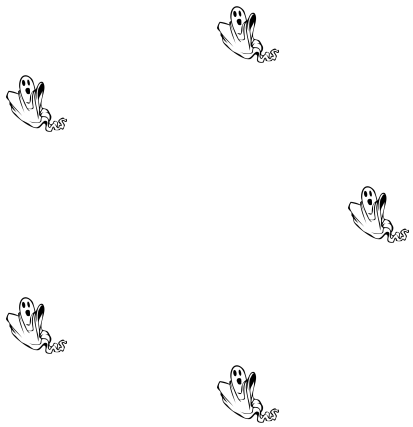

There are ____ ghosts.

2.

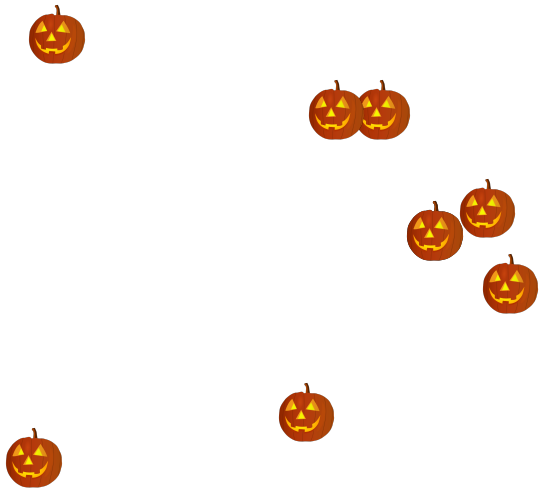

There are ____ jack-o'-lanterns.

3.

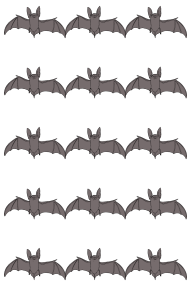

There are ____ bats.

4.

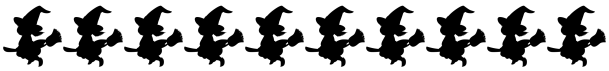

There are ____ witches.

Halloween Counting (J) Answers

Name: _____ Date: _____ Score: _____ /4

Count the number of items in each group, if you dare!

1.

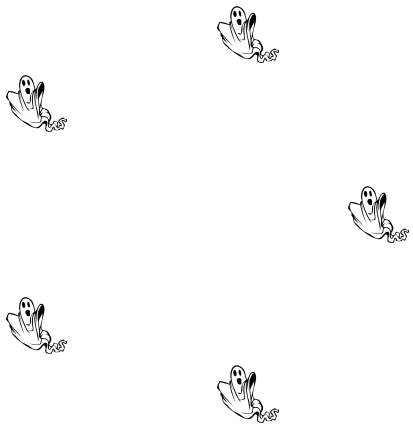

There are 5 ghosts.

2.

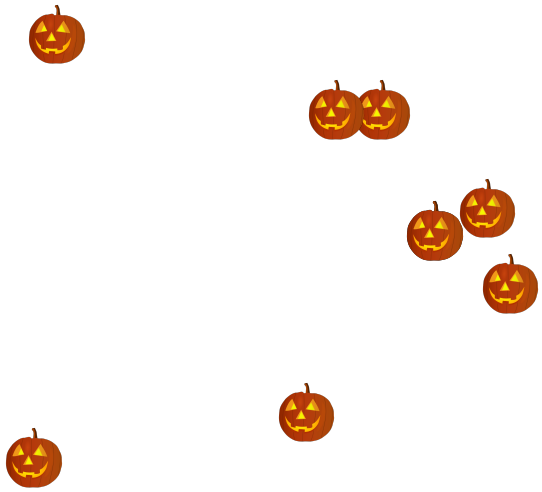

There are 8 jack-o'-lanterns.

3.

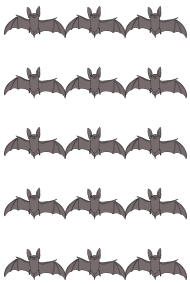

There are 15 bats.

4.

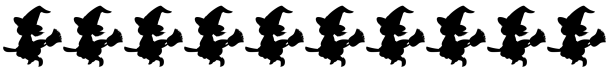

There are 10 witches.