# HALLOWEEN COUNTING (D)

Name: _____ Date: _____ Score: _____ /4

Count the number of items in each group, if you dare!

1.

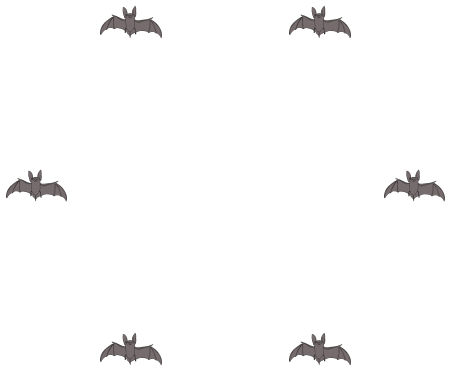

There are ☐ bats.

2.

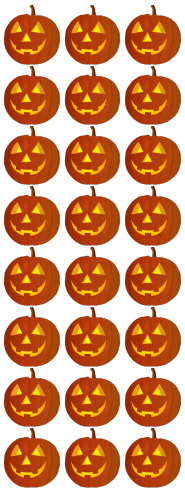

There are ☐ jack-o'-lanterns.

3.

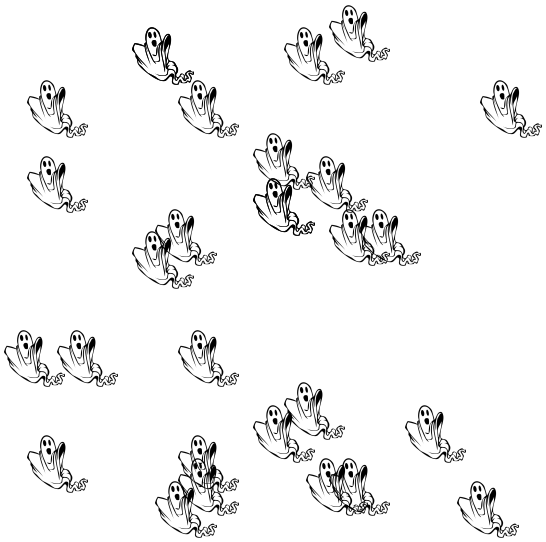

There are ☐ ghosts.

4.

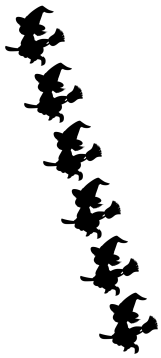

There are ☐ witches.

# HALLOWEEN COUNTING (D) ANSWERS

Name: _____ Date: _____ Score: _____ /4

Count the number of items in each group, if you dare!

1.

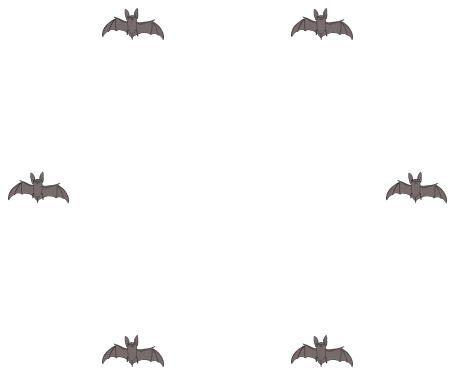

There are 6 bats.

2.

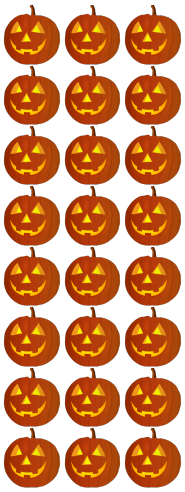

There are 24 jack-o'-lanterns.

3.

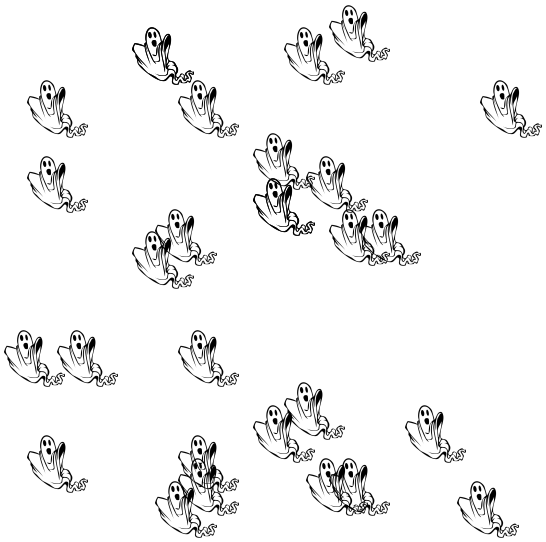

There are 27 ghosts.

4.

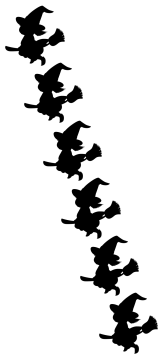

There are 6 witches.