Halloween Counting (A)

Count the number of items in each group.

____

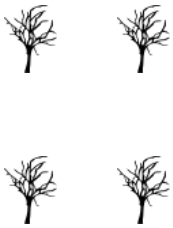

____

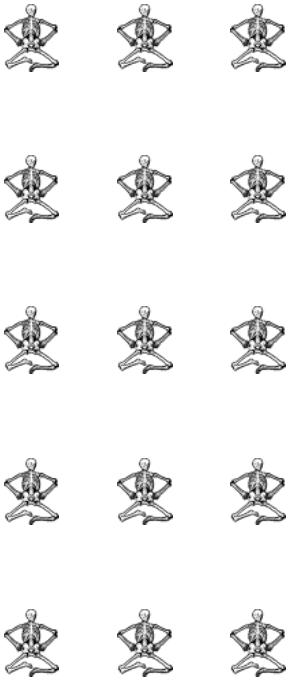

____

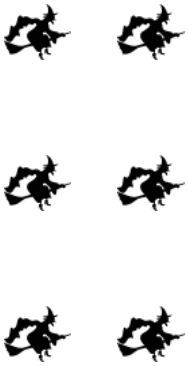

____

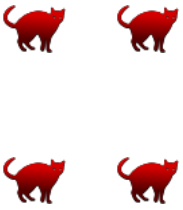

Happy Halloween from Math-Drills.com!

Halloween Counting (A) Answers

Count the number of items in each group.

4

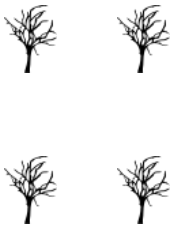

15

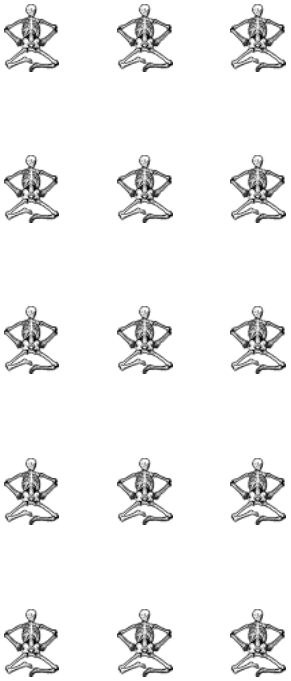

6

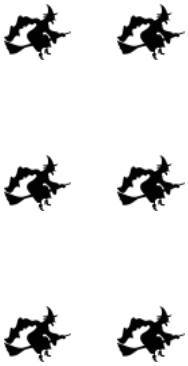

4

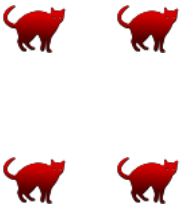

Happy Halloween from Math-Drills.com!