HALLOWEEN COUNTING (A)

Name: _____ Date: _____ Score: _____ /4

Count the number of items in each group, if you dare!

1.

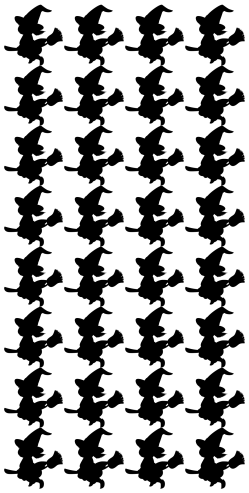

There are ☐ witches.

2.

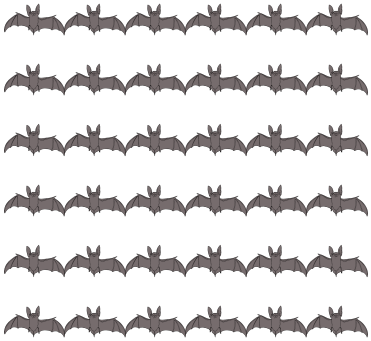

There are ☐ bats.

3.

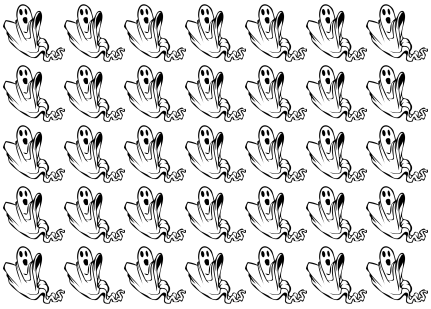

There are ☐ ghosts.

4.

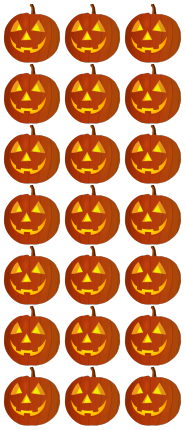

There are ☐ jack-o'-lanterns.

HALLOWEEN COUNTING (A) ANSWERS

Name: _____ Date: _____ Score: _____ /4

Count the number of items in each group, if you dare!

1.

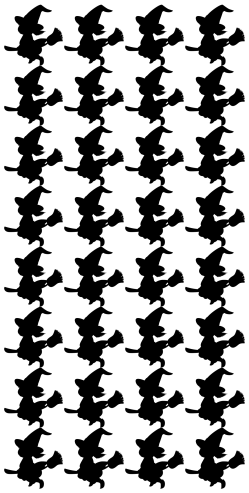

There are 32 witches.

2.

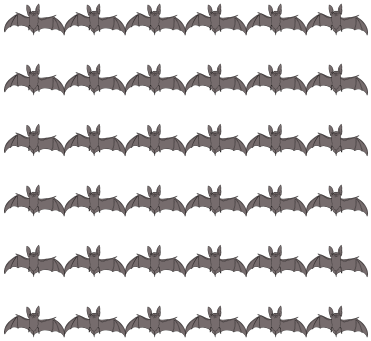

There are 36 bats.

3.

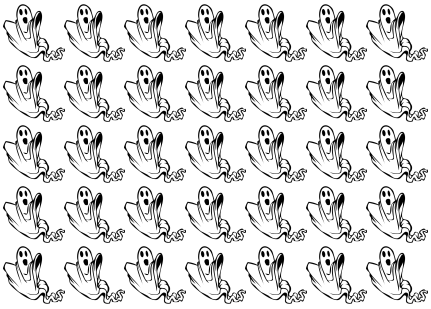

There are 35 ghosts.

4.

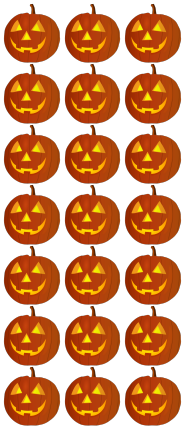

There are 21 jack-o'-lanterns.

HALLOWEEN COUNTING (B)

Name: _____ Date: _____ Score: _____ /4

Count the number of items in each group, if you dare!

1.

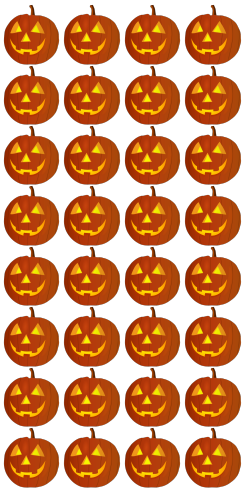

There are ☐ jack-o'-lanterns.

2.

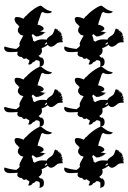

There are ☐ witches.

3.

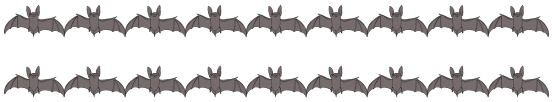

There are ☐ bats.

4.

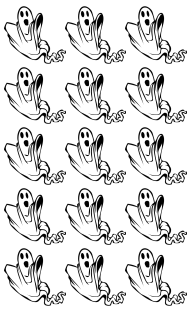

There are ☐ ghosts.

HALLOWEEN COUNTING (B) ANSWERS

Name: _____ Date: _____ Score: _____ /4

Count the number of items in each group, if you dare!

1.

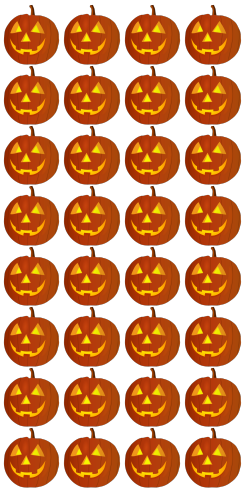

There are 32 jack-o'-lanterns.

2.

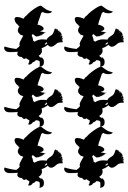

There are 6 witches.

3.

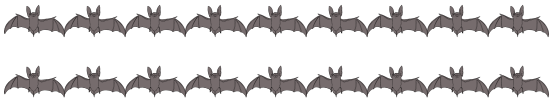

There are 18 bats.

4.

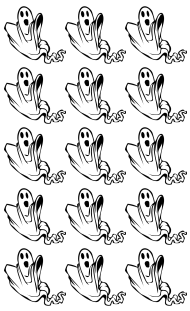

There are 15 ghosts.

HALLOWEEN COUNTING (C)

Name: _____ Date: _____ Score: _____ /4

Count the number of items in each group, if you dare!

1.

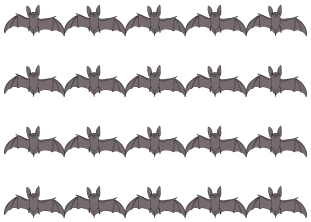

There are ☐ bats.

2.

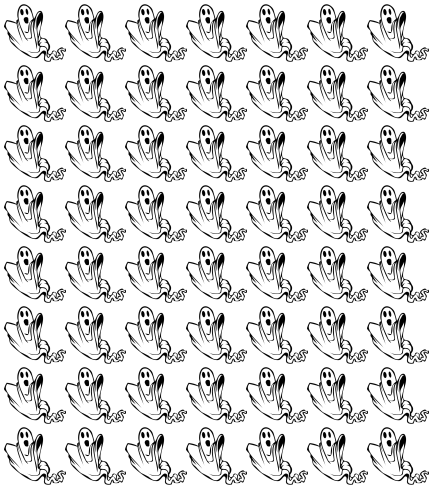

There are ☐ ghosts.

3.

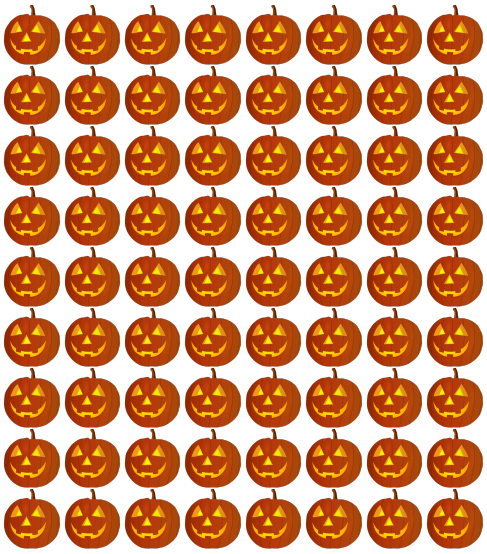

There are ☐ jack-o'-lanterns.

4.

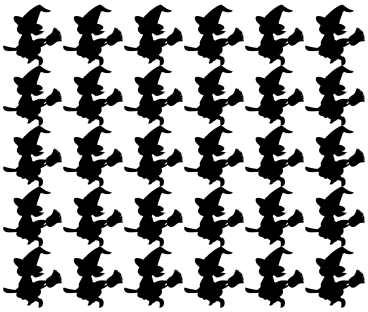

There are ☐ witches.

Halloween Counting (C) Answers

Name: _____ Date: _____ Score: _____ /4

Count the number of items in each group, if you dare!

1.

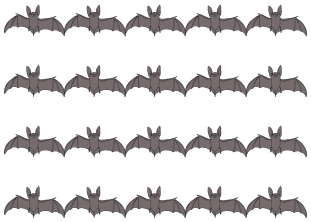

There are 20 bats.

2.

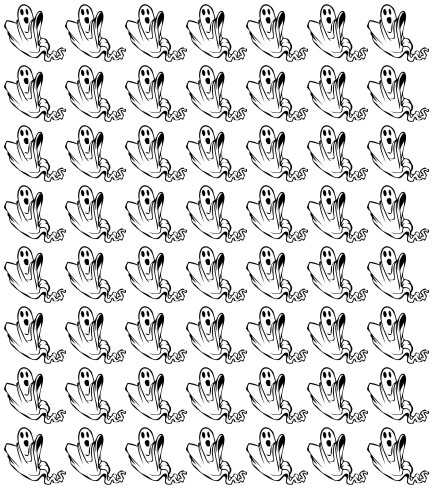

There are 56 ghosts.

3.

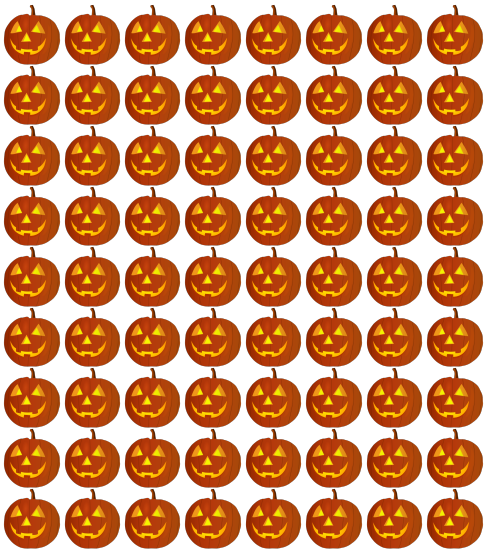

There are 72 jack-o'-lanterns.

4.

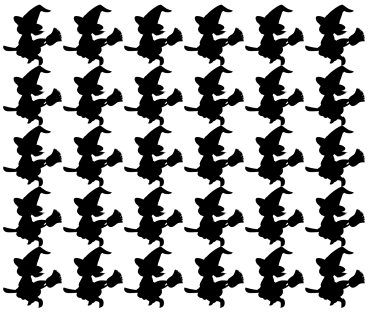

There are 30 witches.

HALLOWEEN COUNTING (D)

Name: _____ Date: _____ Score: _____ /4

Count the number of items in each group, if you dare!

1.

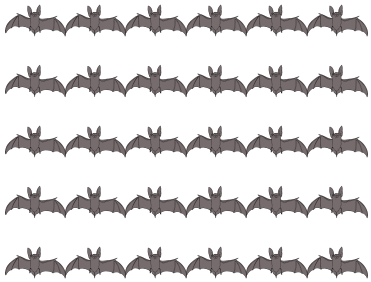

There are ☐ bats.

2.

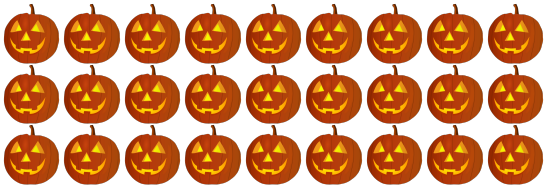

There are ☐ jack-o'-lanterns.

3.

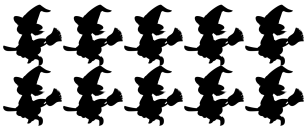

There are ☐ witches.

4.

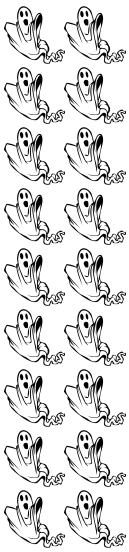

There are ☐ ghosts.

HALLOWEEN COUNTING (D) ANSWERS

Name: _____ Date: _____ Score: _____ /4

Count the number of items in each group, if you dare!

1.

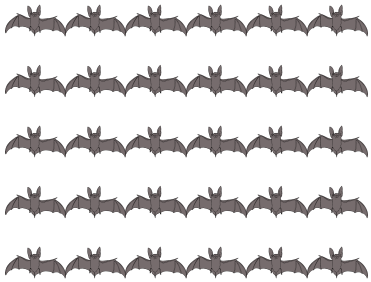

There are 30 bats.

2.

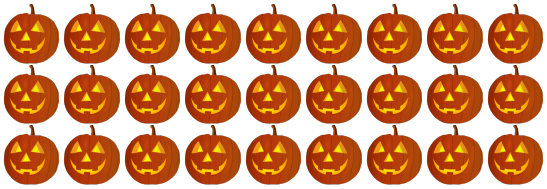

There are 27 jack-o'-lanterns.

3.

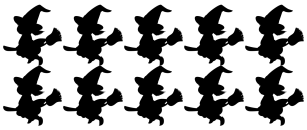

There are 10 witches.

4.

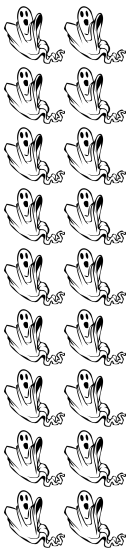

There are 18 ghosts.

HALLOWEEN COUNTING (E)

Name: _____ Date: _____ Score: _____ /4

Count the number of items in each group, if you dare!

1.

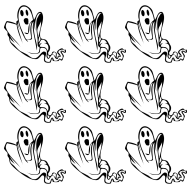

There are ____ ghosts.

2.

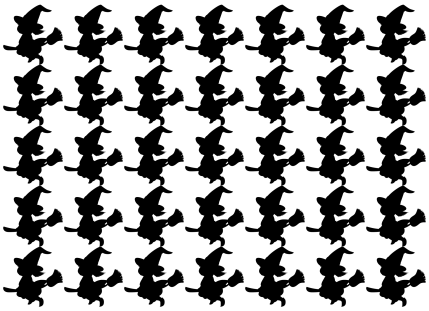

There are ____ witches.

3.

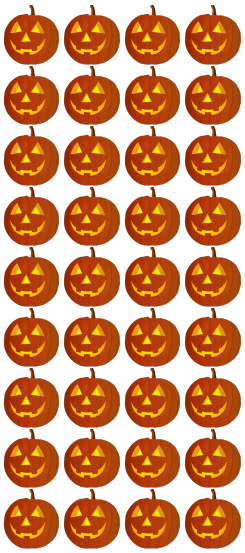

There are ____ jack-o'-lanterns.

4.

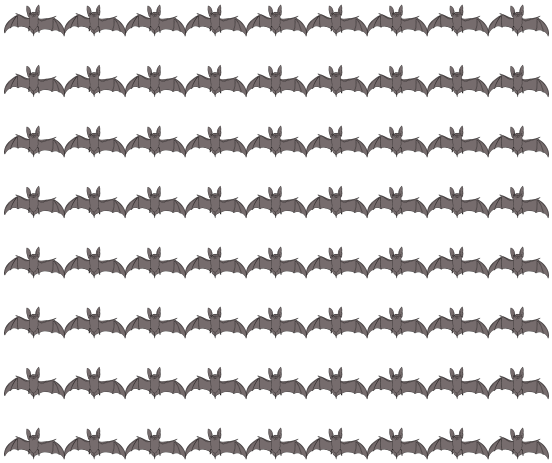

There are ____ bats.

Halloween Counting (E) Answers

Name: _____ Date: _____ Score: _____ /4

Count the number of items in each group, if you dare!

1.

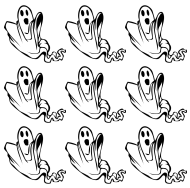

There are 9 ghosts.

2.

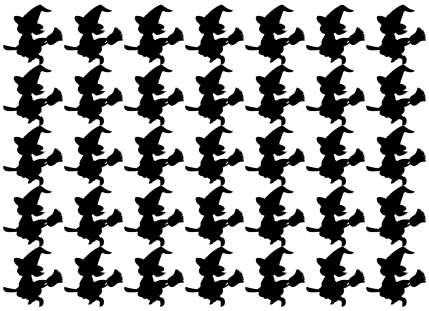

There are 35 witches.

3.

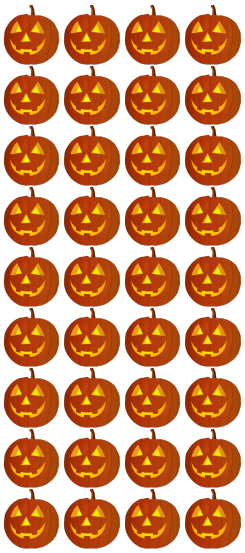

There are 36 jack-o'-lanterns.

4.

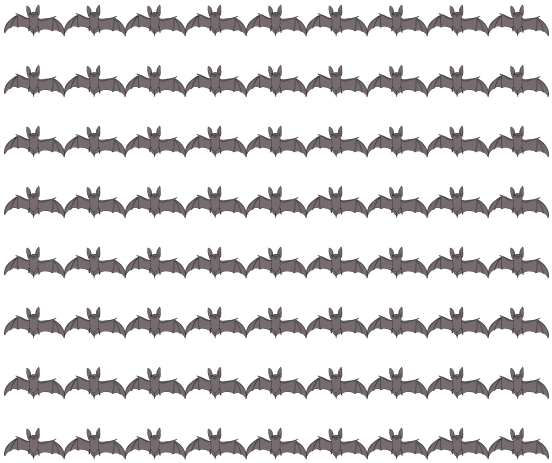

There are 72 bats.

HALLOWEEN COUNTING (F)

Name: _____ Date: _____ Score: _____ /4

Count the number of items in each group, if you dare!

1.

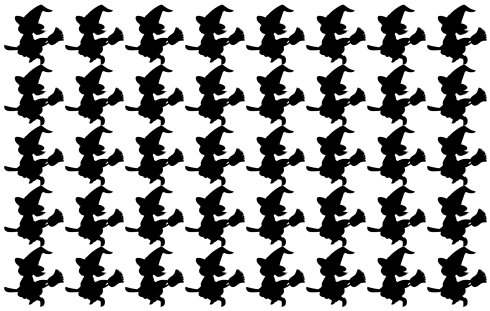

There are ____ witches.

2.

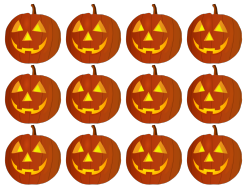

There are ____ jack-o'-lanterns.

3.

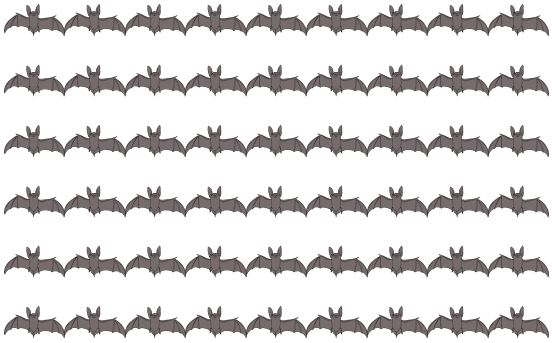

There are ____ bats.

4.

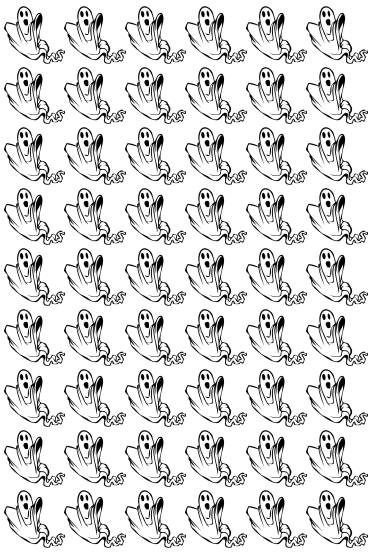

There are ____ ghosts.

Halloween Counting (F) Answers

Name: _____ Date: _____ Score: _____ /4

Count the number of items in each group, if you dare!

1.

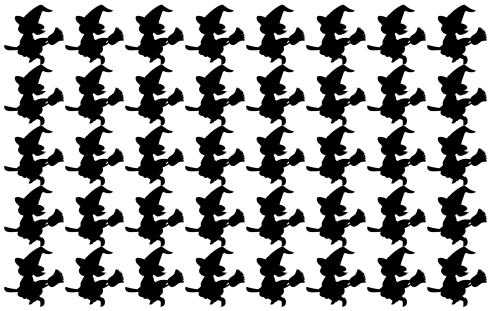

There are 40 witches.

2.

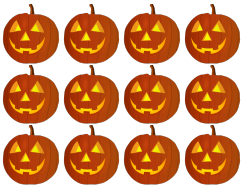

There are 12 jack-o'-lanterns.

3.

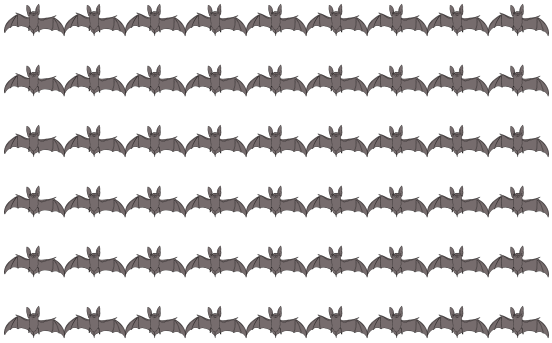

There are 54 bats.

4.

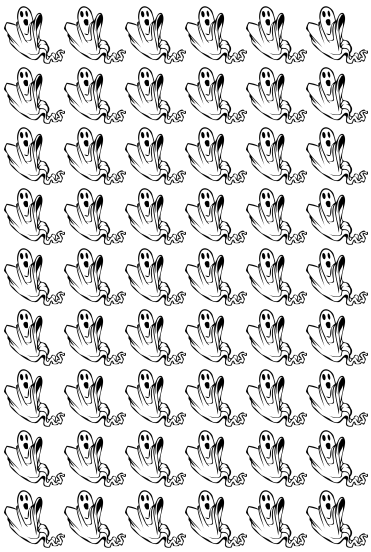

There are 54 ghosts.

HALLOWEEN COUNTING (G)

Name: _____ Date: _____ Score: _____ /4

Count the number of items in each group, if you dare!

1.

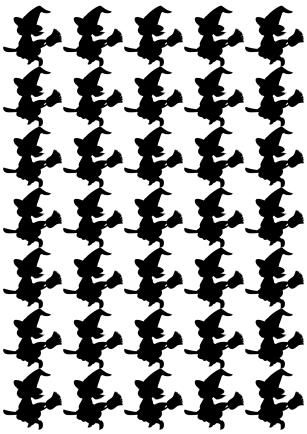

There are ☐ witches.

2.

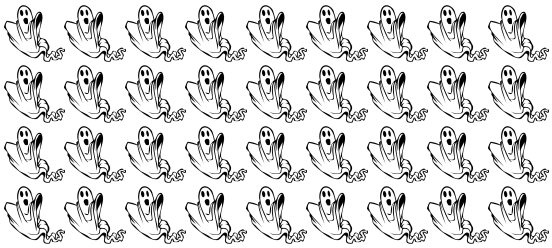

There are ☐ ghosts.

3.

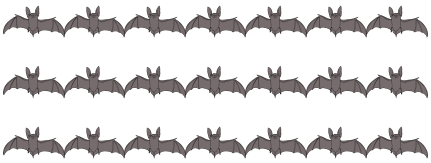

There are ☐ bats.

4.

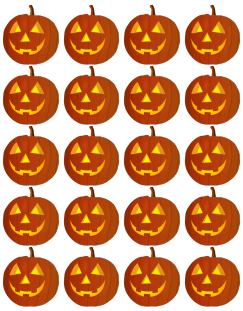

There are ☐ jack-o'-lanterns.

Halloween Counting (G) Answers

Name: _____ Date: _____ Score: _____ /4

Count the number of items in each group, if you dare!

1.

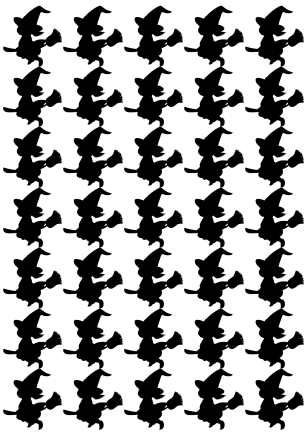

There are 35 witches.

2.

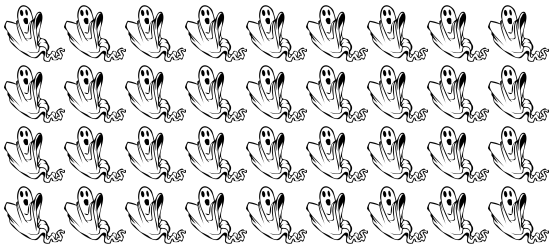

There are 36 ghosts.

3.

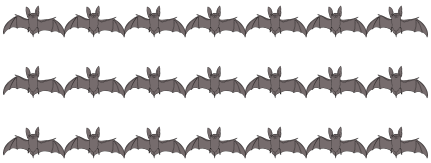

There are 21 bats.

4.

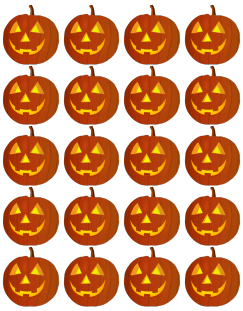

There are 20 jack-o'-lanterns.

HALLOWEEN COUNTING (H)

Name: _____ Date: _____ Score: _____ /4

Count the number of items in each group, if you dare!

1.

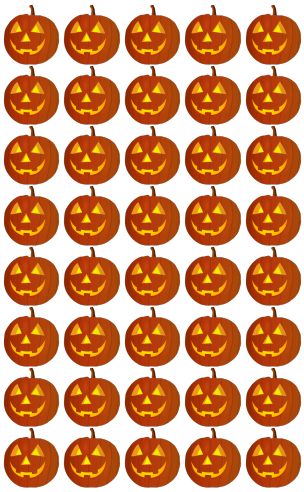

There are ☐ jack-o'-lanterns.

2.

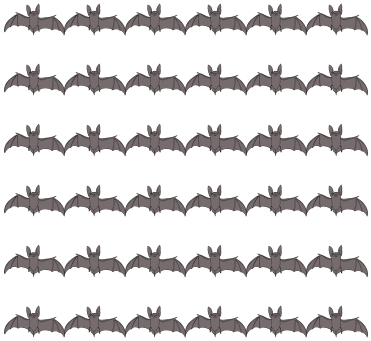

There are ☐ bats.

3.

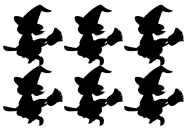

There are ☐ witches.

4.

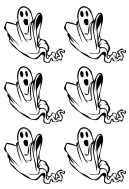

There are ☐ ghosts.

HALLOWEEN COUNTING (H) ANSWERS

Name: _____ Date: _____ Score: _____ /4

Count the number of items in each group, if you dare!

1.

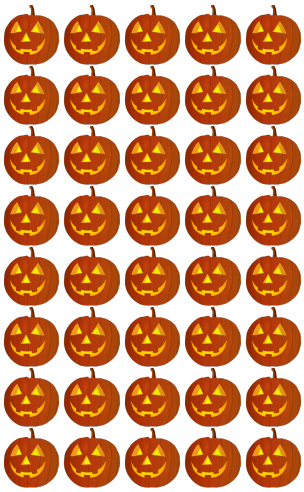

There are 40 jack-o'-lanterns.

2.

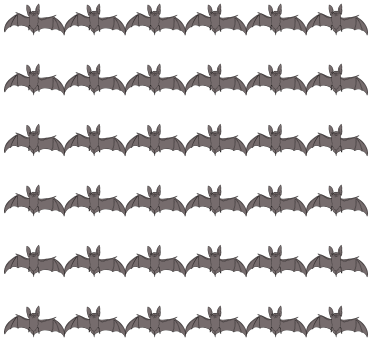

There are 36 bats.

3.

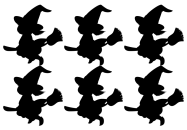

There are 6 witches.

4.

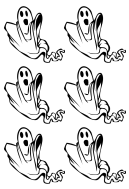

There are 6 ghosts.

HALLOWEEN COUNTING (I)

Name: _____ Date: _____ Score: _____ /4

Count the number of items in each group, if you dare!

1.

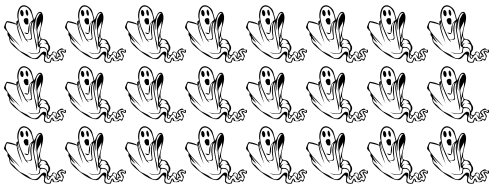

There are ____ ghosts.

2.

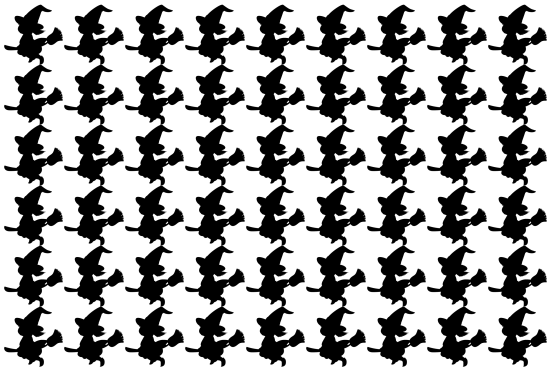

There are ____ witches.

3.

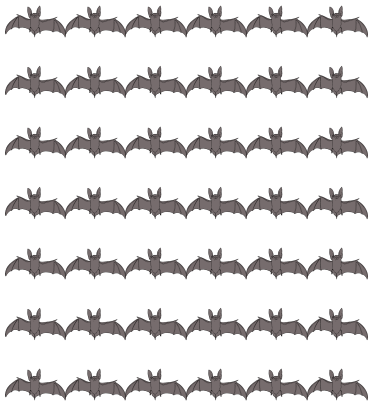

There are ____ bats.

4.

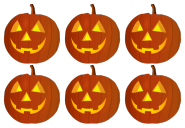

There are ____ jack-o'-lanterns.

Halloween Counting (I) Answers

Name: _____ Date: _____ Score: _____ /4

Count the number of items in each group, if you dare!

1.

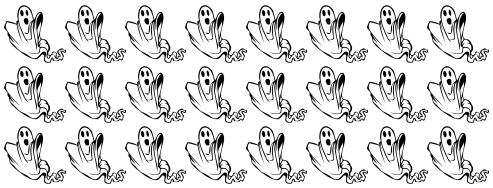

There are 24 ghosts.

2.

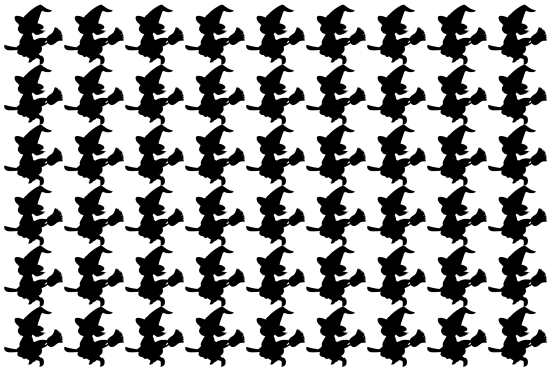

There are 54 witches.

3.

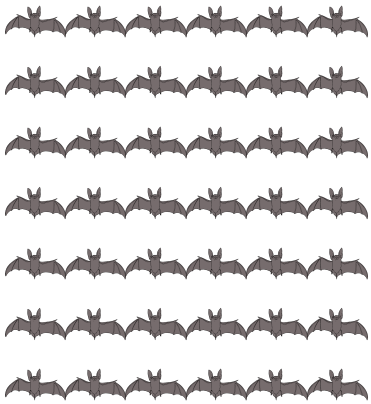

There are 42 bats.

4.

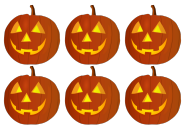

There are 6 jack-o'-lanterns.

HALLOWEEN COUNTING (J)

Name: _____ Date: _____ Score: _____ /4

Count the number of items in each group, if you dare!

1.

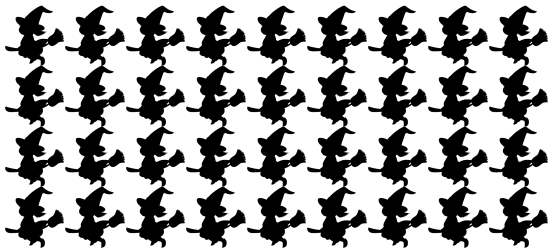

There are ☐ witches.

2.

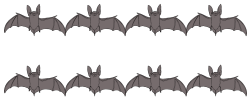

There are ☐ bats.

3.

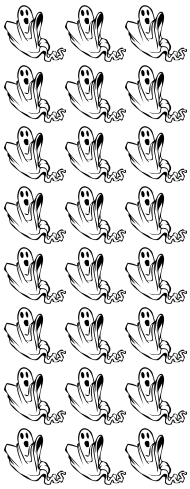

There are ☐ ghosts.

4.

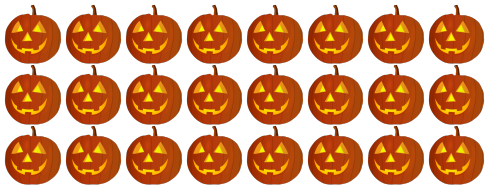

There are ☐ jack-o'-lanterns.

HALLOWEEN COUNTING (J) ANSWERS

Name: _____ Date: _____ Score: _____ /4

Count the number of items in each group, if you dare!

1.

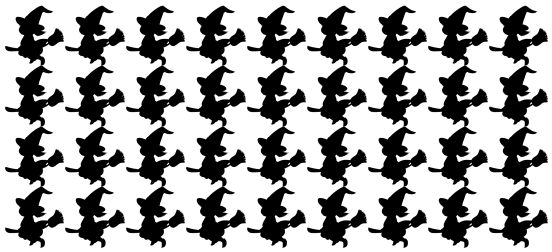

There are 36 witches.

2.

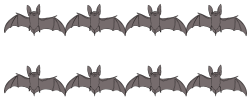

There are 8 bats.

3.

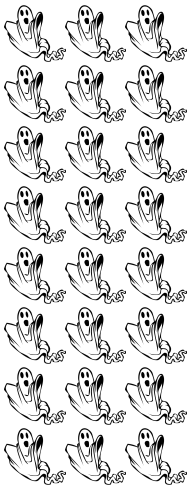

There are 24 ghosts.

4.

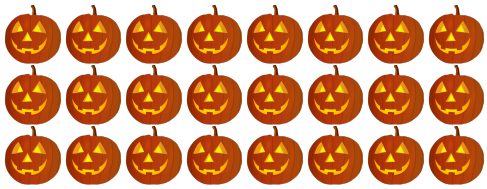

There are 24 jack-o'-lanterns.