HALLOWEEN COUNTING (C)

Name: _____ Date: _____ Score: _____ /4

Count the number of items in each group, if you dare!

1.

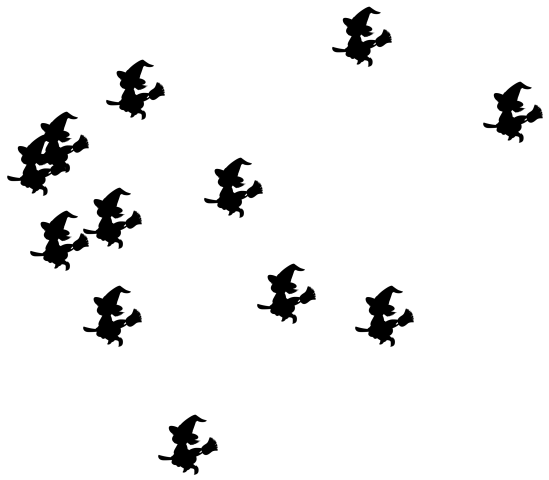

There are ☐ witches.

2.

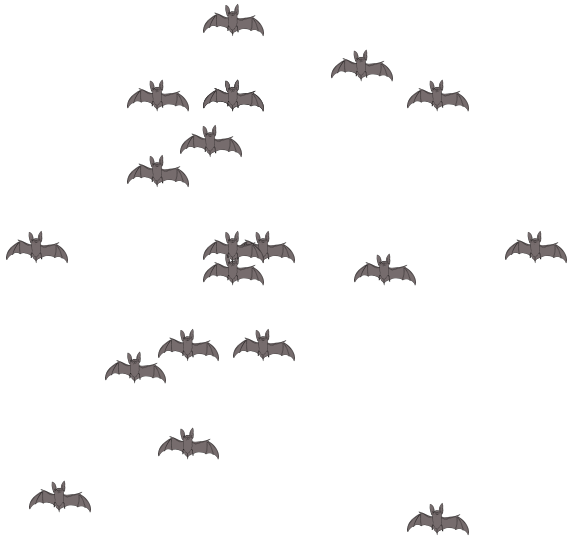

There are ☐ bats.

3.

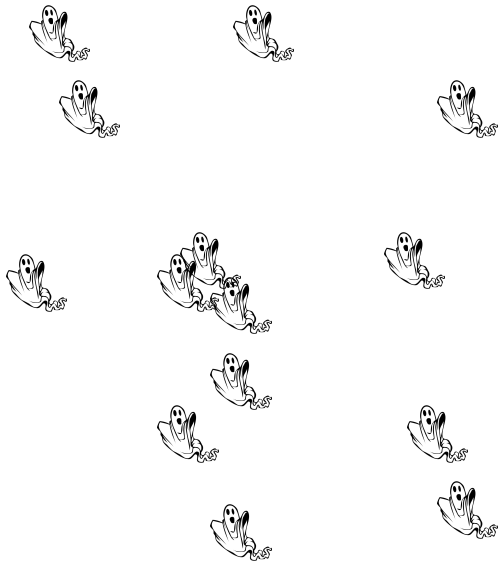

There are ☐ ghosts.

4.

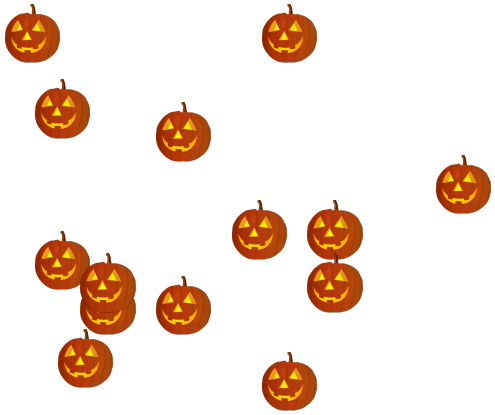

There are ☐ jack-o'-lanterns.

Halloween Counting (C) Answers

Name: _____ Date: _____ Score: _____ /4

Count the number of items in each group, if you dare!

1.

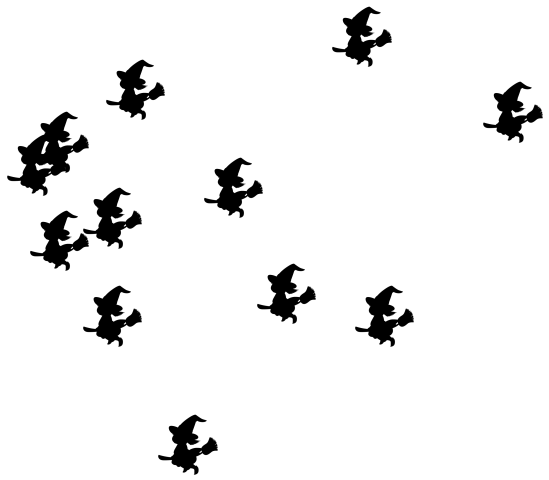

There are 12 witches.

2.

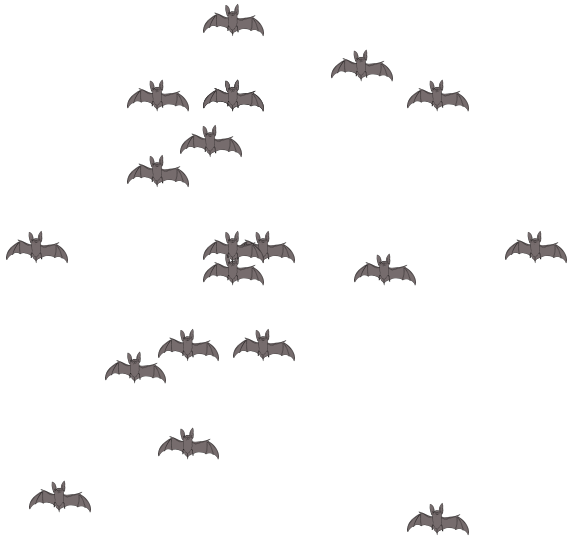

There are 19 bats.

3.

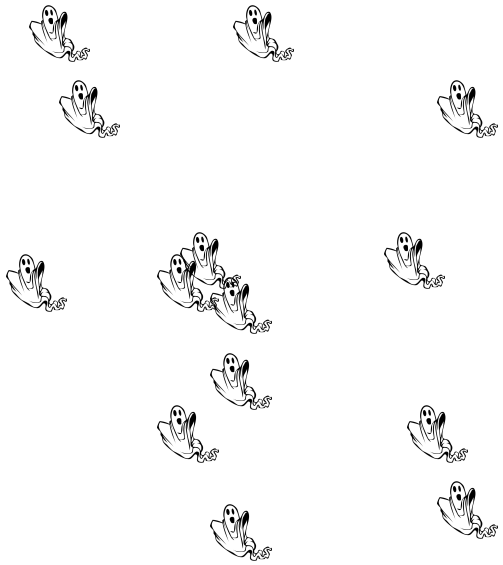

There are 14 ghosts.

4.

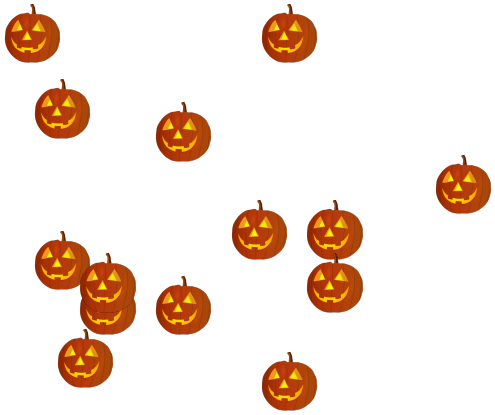

There are 14 jack-o'-lanterns.