HALLOWEEN COUNTING (D)

Name: _____ Date: _____ Score: _____ /4

Count the number of items in each group, if you dare!

1.

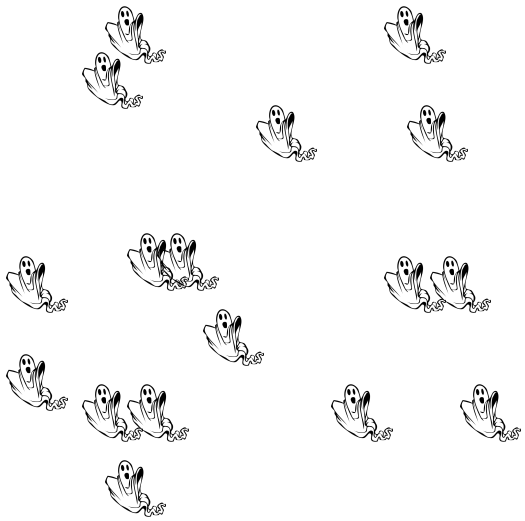

There are ____ ghosts.

2.

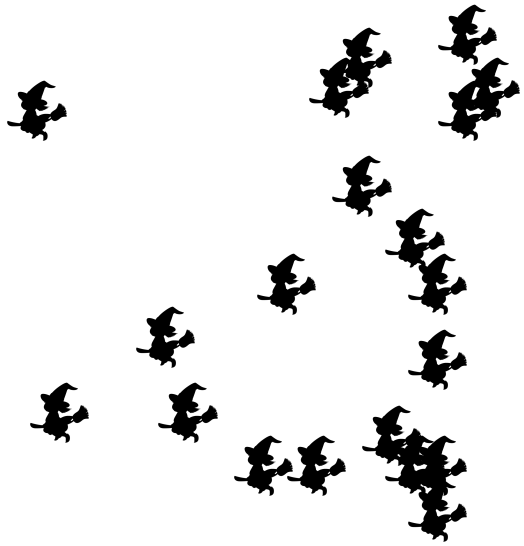

There are ____ witches.

3.

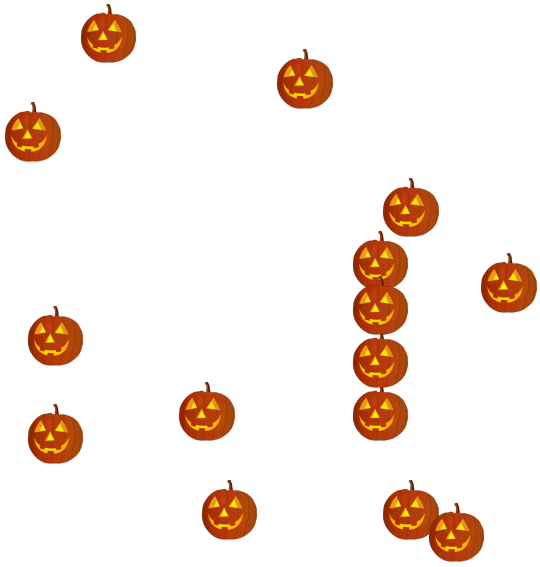

There are ____ jack-o'-lanterns.

4.

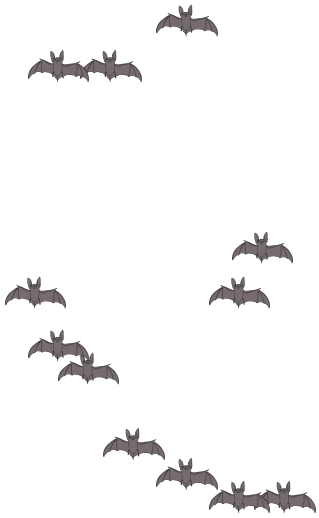

There are ____ bats.

HALLOWEEN COUNTING (D) ANSWERS

Name: _____ Date: _____ Score: _____ /4

Count the number of items in each group, if you dare!

1.

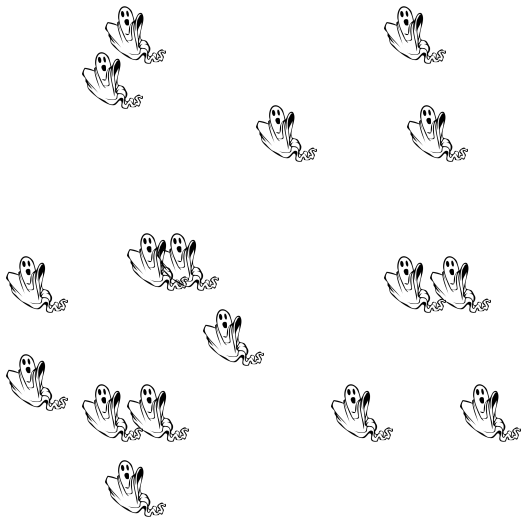

There are 17 ghosts.

2.

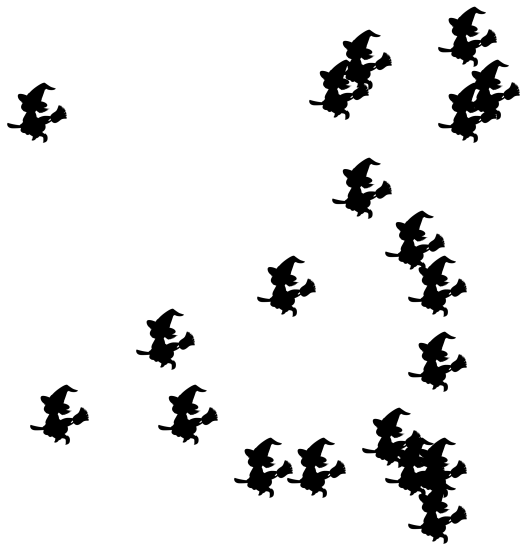

There are 20 witches.

3.

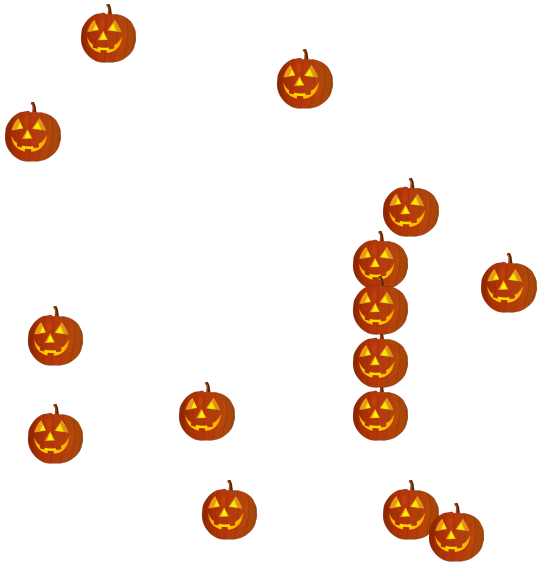

There are 15 jack-o'-lanterns.

4.

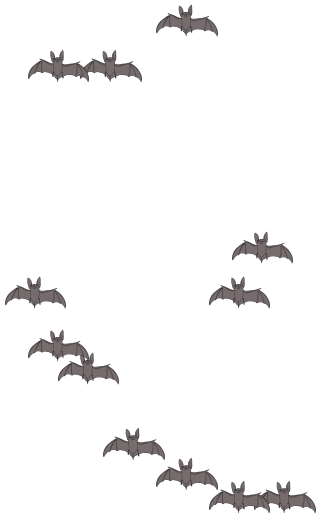

There are 12 bats.