HALLOWEEN COUNTING (B)

Name: _____ Date: _____ Score: _____ /4

Count the number of items in each group, if you dare!

1.

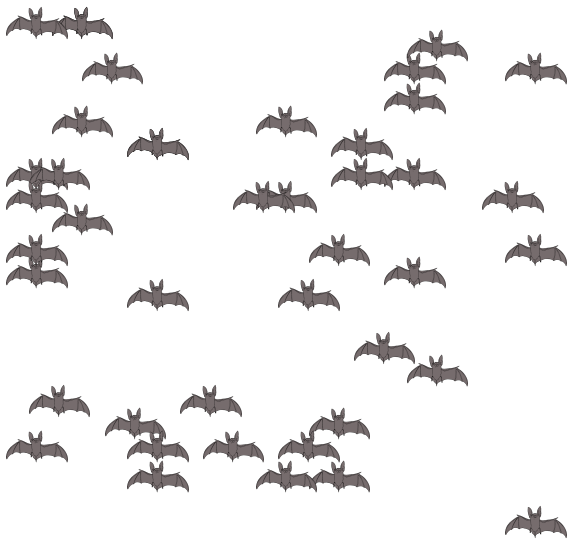

There are ☐ bats.

2.

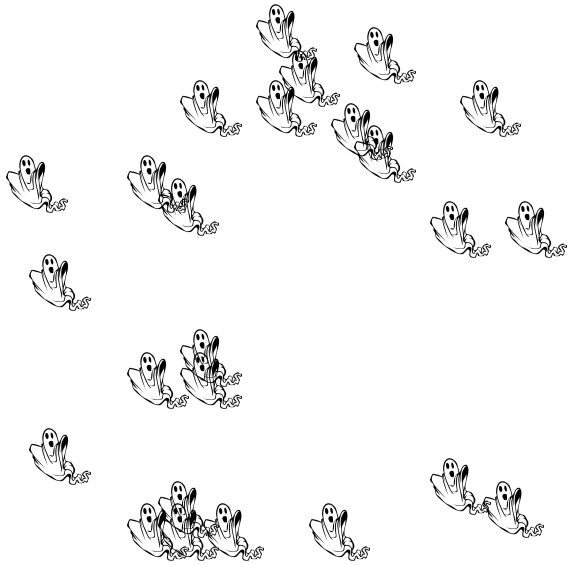

There are ☐ ghosts.

3.

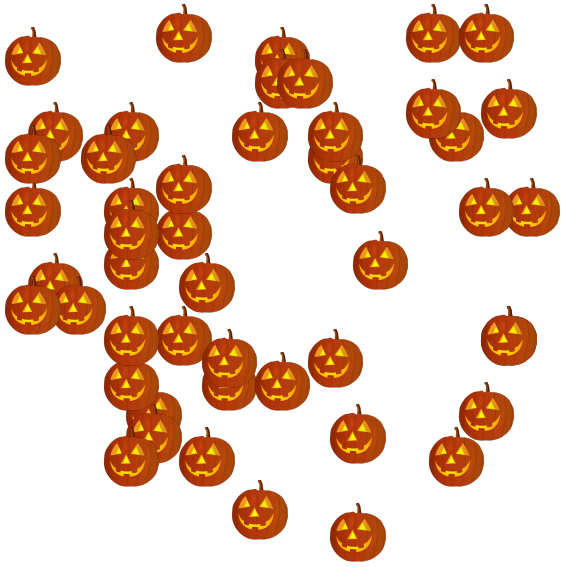

There are ☐ jack-o'-lanterns.

4.

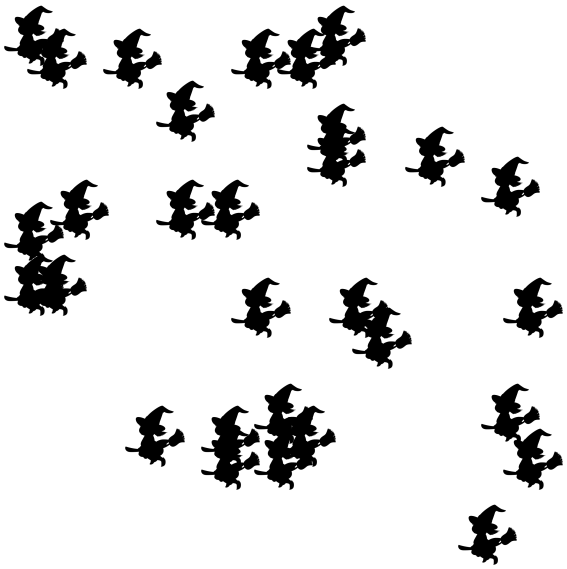

There are ☐ witches.

Halloween Counting (B) Answers

Name: _____ Date: _____ Score: _____ /4

Count the number of items in each group, if you dare!

1.

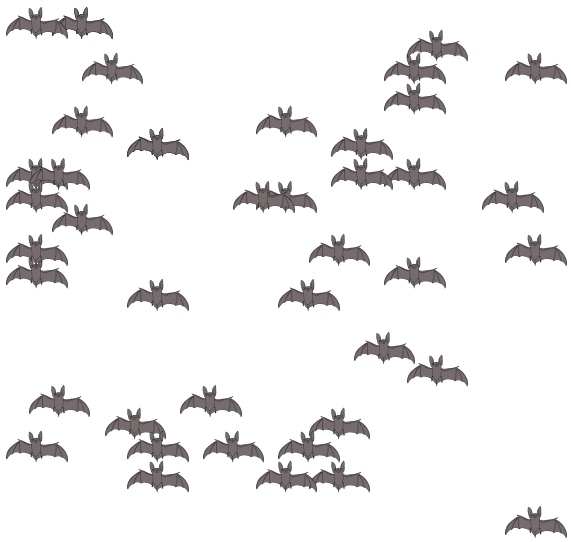

There are 41 bats.

2.

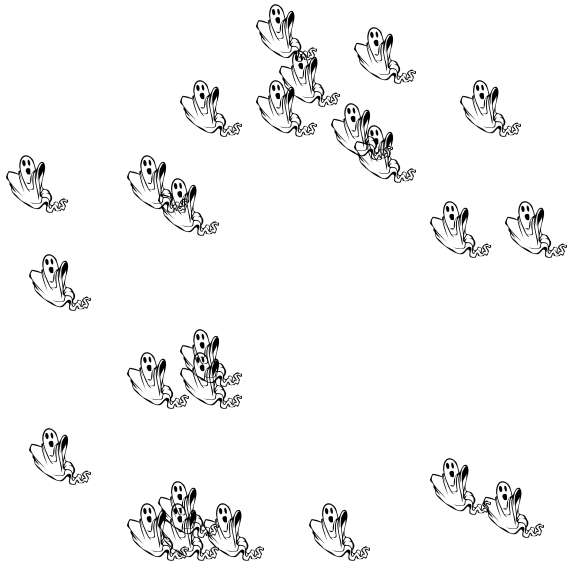

There are 25 ghosts.

3.

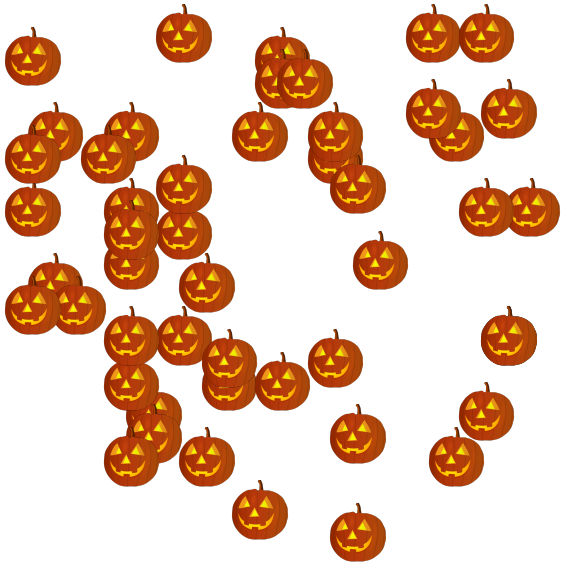

There are 48 jack-o'-lanterns.

4.

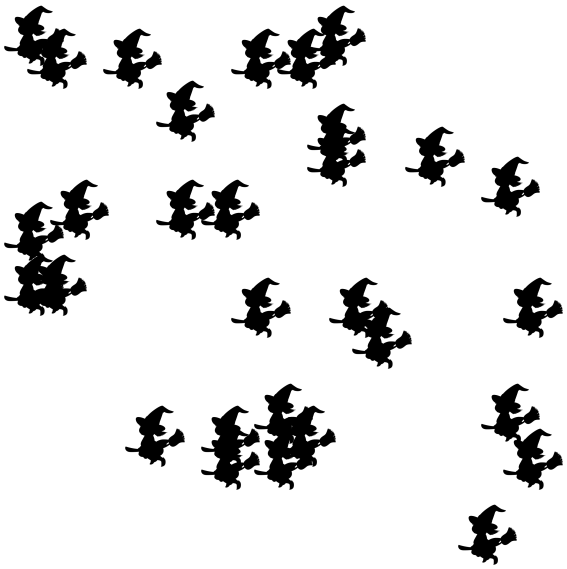

There are 30 witches.