HALLOWEEN COUNTING (C)

Name: _____ Date: _____ Score: _____ /4

Count the number of items in each group, if you dare!

1.

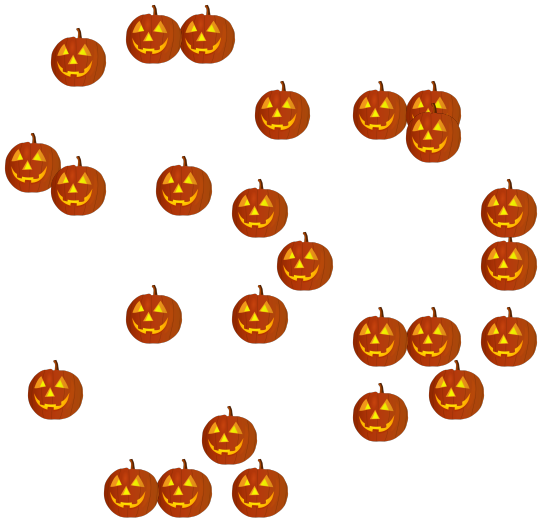

There are ☐ jack-o'-lanterns.

2.

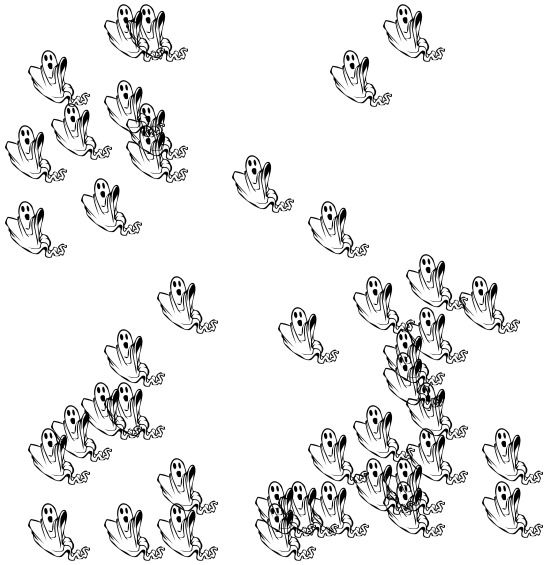

There are ☐ ghosts.

3.

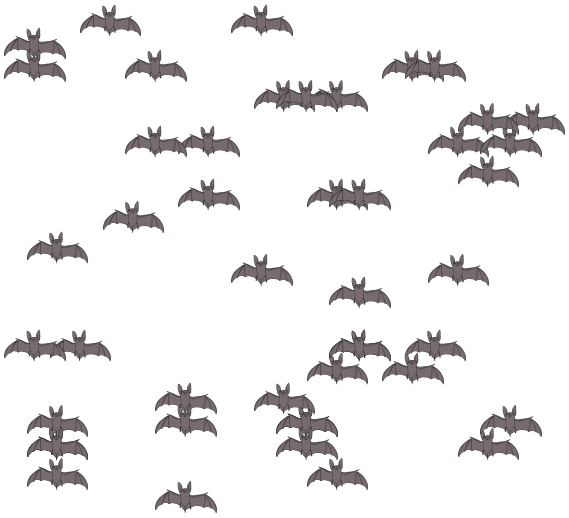

There are ☐ bats.

4.

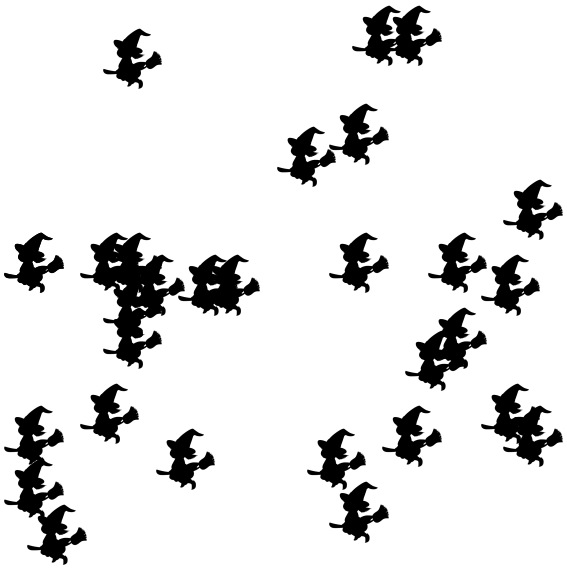

There are ☐ witches.

Halloween Counting (C) Answers

Name: _____ Date: _____ Score: _____ /4

Count the number of items in each group, if you dare!

1.

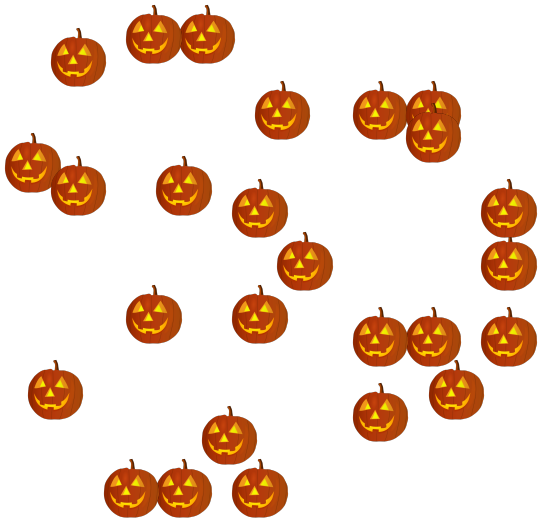

There are 26 jack-o'-lanterns.

2.

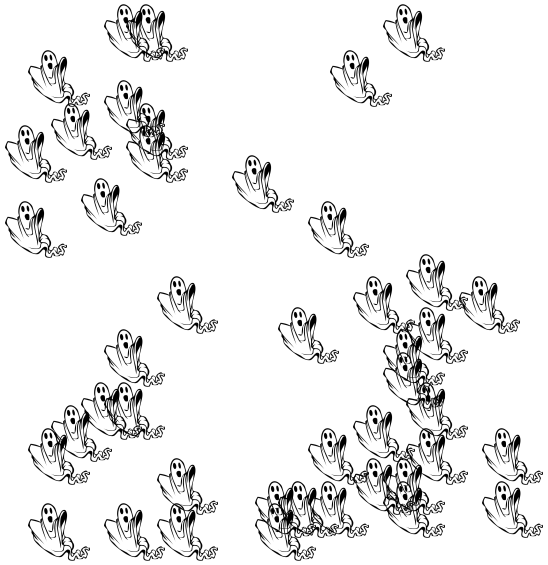

There are 44 ghosts.

3.

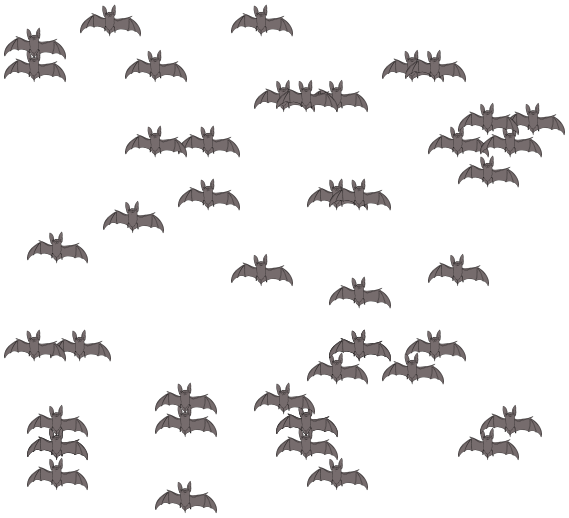

There are 43 bats.

4.

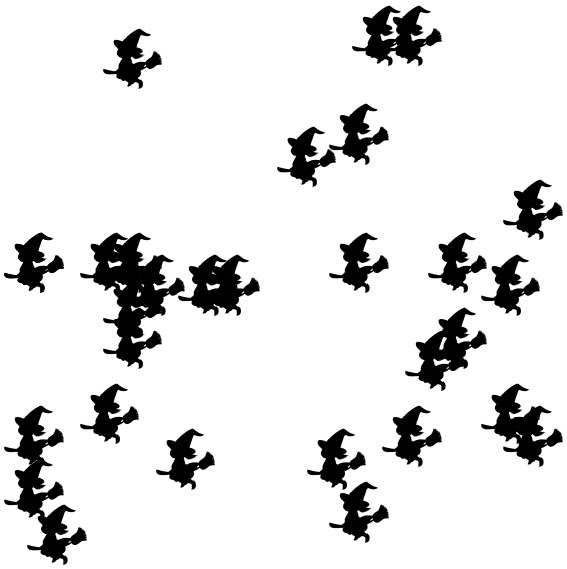

There are 29 witches.