HALLOWEEN COUNTING (D)

Name: _____ Date: _____ Score: _____ /4

Count the number of items in each group, if you dare!

1.

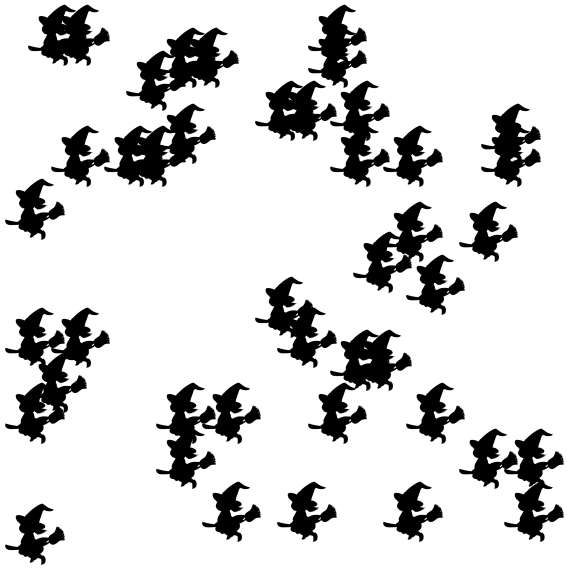

There are ☐ witches.

2.

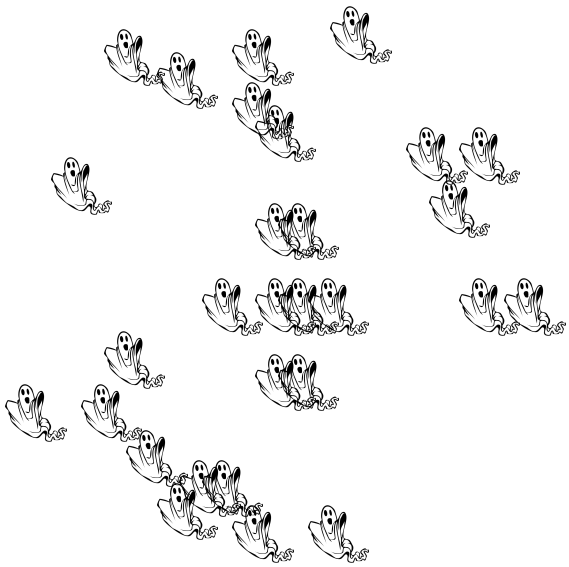

There are ☐ ghosts.

3.

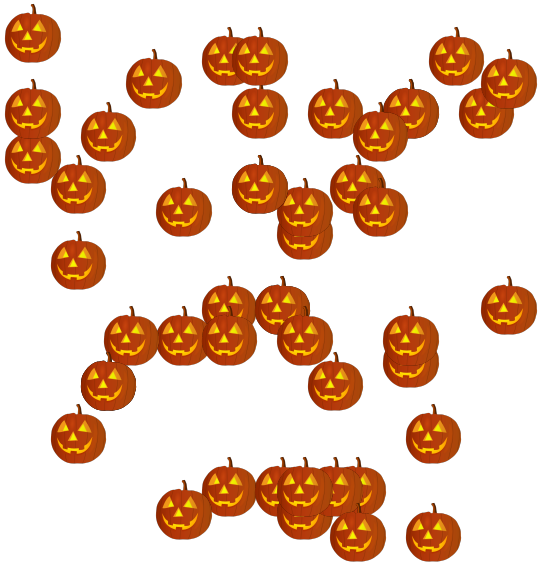

There are ☐ jack-o'-lanterns.

4.

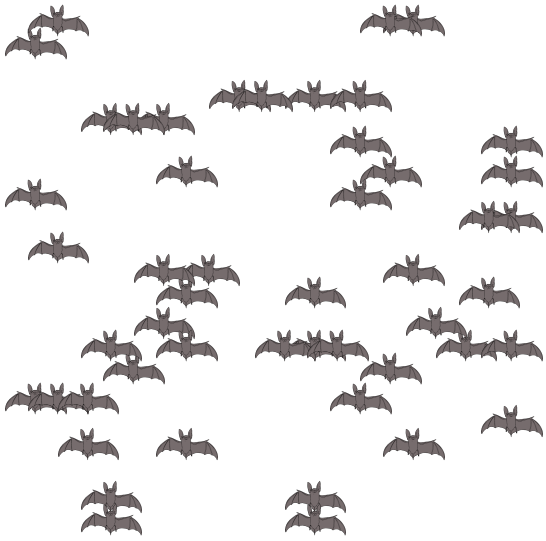

There are ☐ bats.

HALLOWEEN COUNTING (D) ANSWERS

Name: _____ Date: _____ Score: _____ /4

Count the number of items in each group, if you dare!

1.

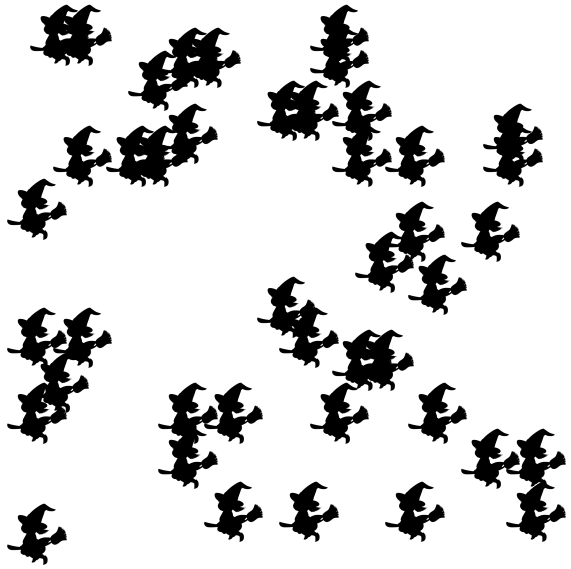

There are 43 witches.

2.

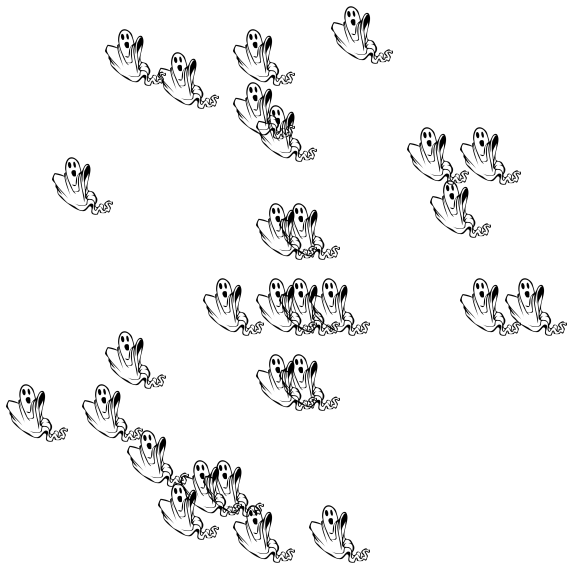

There are 29 ghosts.

3.

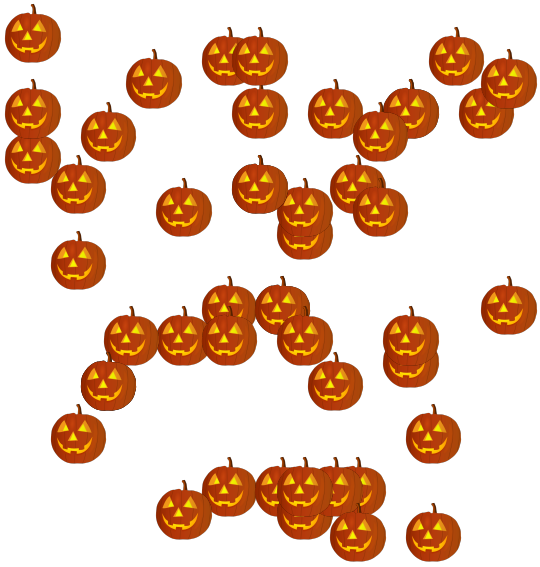

There are 45 jack-o'-lanterns.

4.

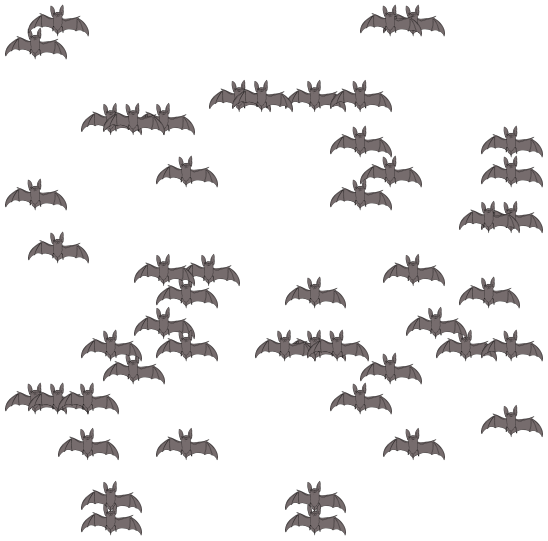

There are 50 bats.