HALLOWEEN COUNTING (E)

Name: _____ Date: _____ Score: _____ /4

Count the number of items in each group, if you dare!

1.

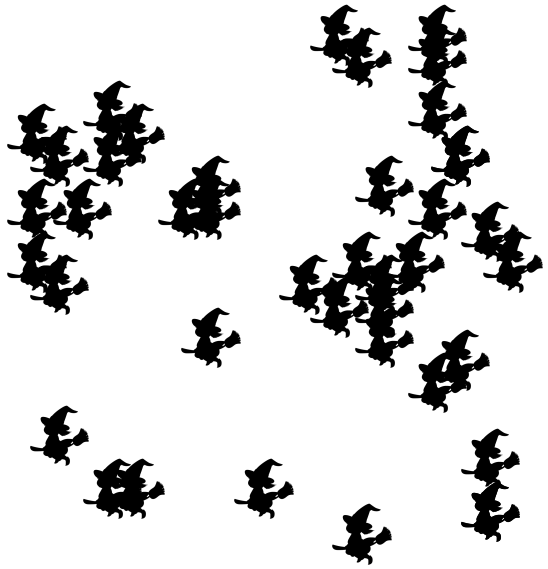

There are ____ witches.

2.

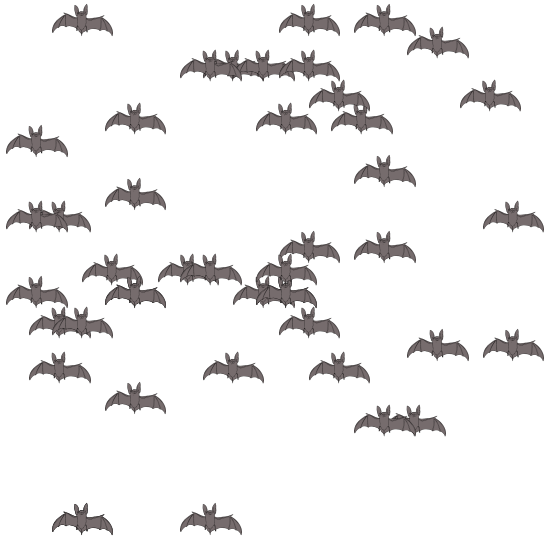

There are ____ bats.

3.

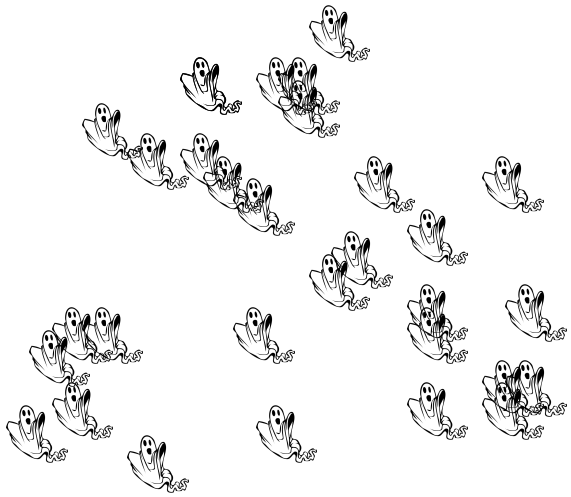

There are ____ ghosts.

4.

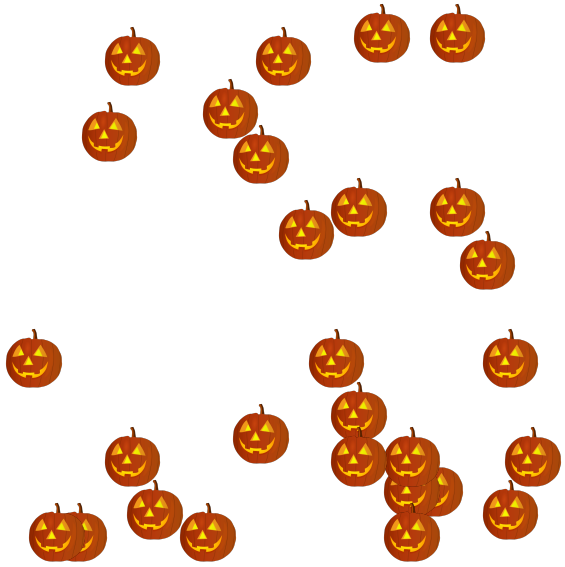

There are ____ jack-o'-lanterns.

Halloween Counting (E) Answers

Name: _____ Date: _____ Score: _____ /4

Count the number of items in each group, if you dare!

1.

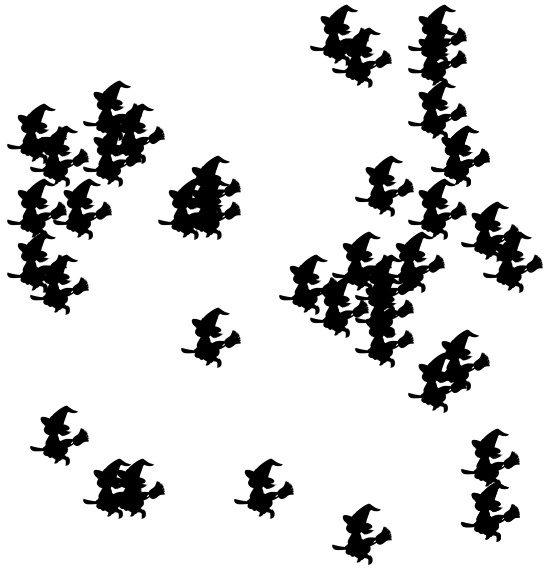

There are 40 witches.

2.

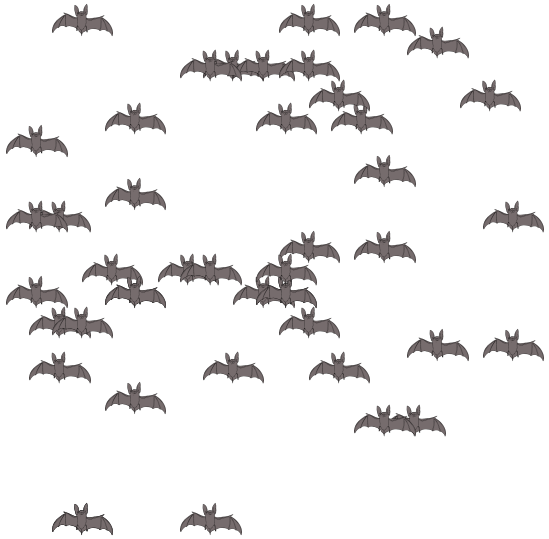

There are 42 bats.

3.

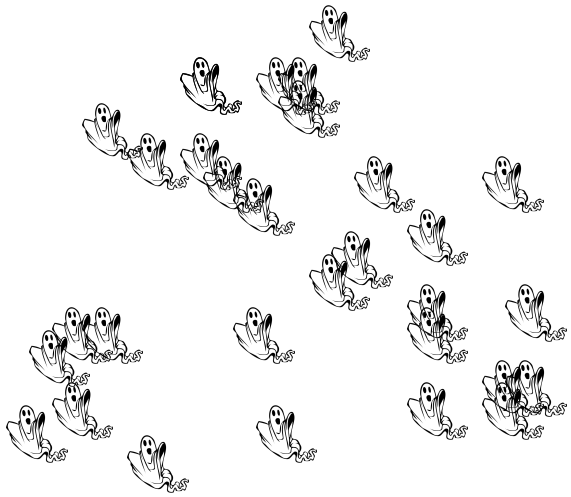

There are 30 ghosts.

4.

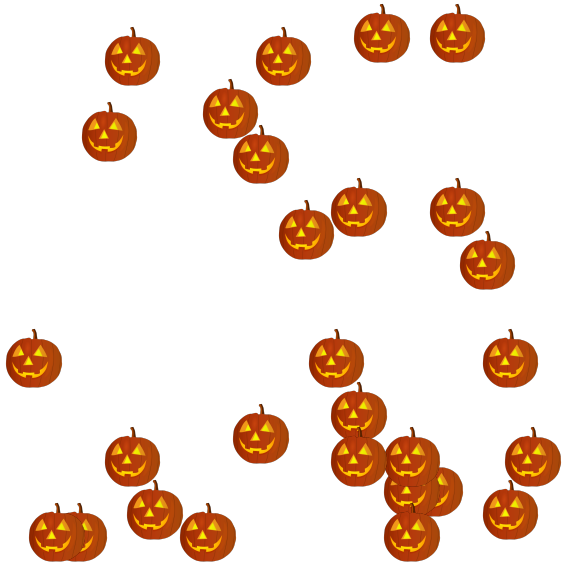

There are 28 jack-o'-lanterns.