HALLOWEEN COUNTING (G)

Name: _____ Date: _____ Score: _____ /4

Count the number of items in each group, if you dare!

1.

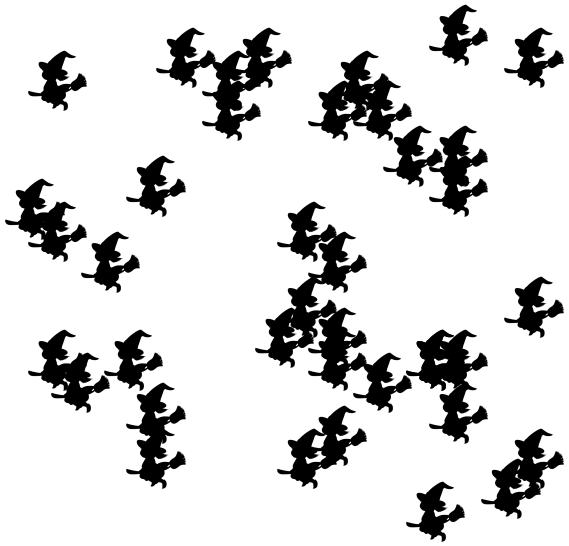

There are ☐ witches.

2.

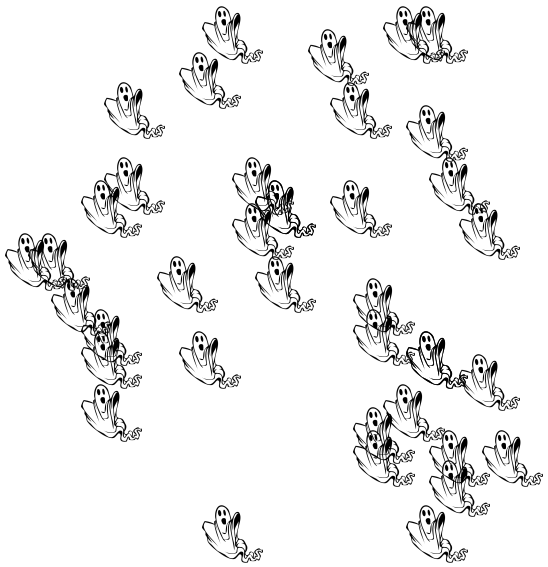

There are ☐ ghosts.

3.

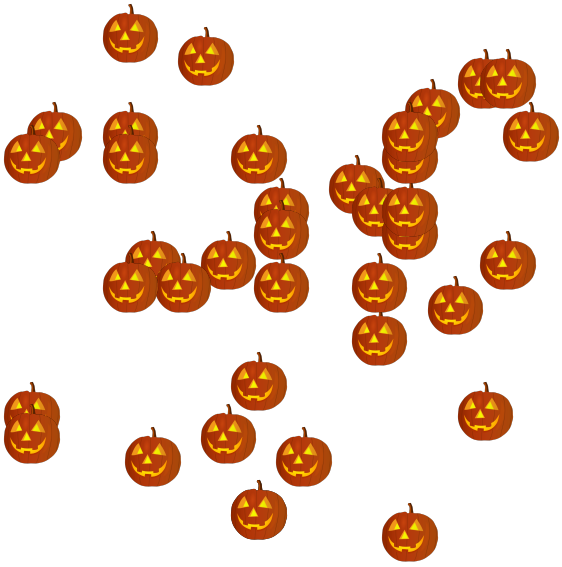

There are ☐ jack-o'-lanterns.

4.

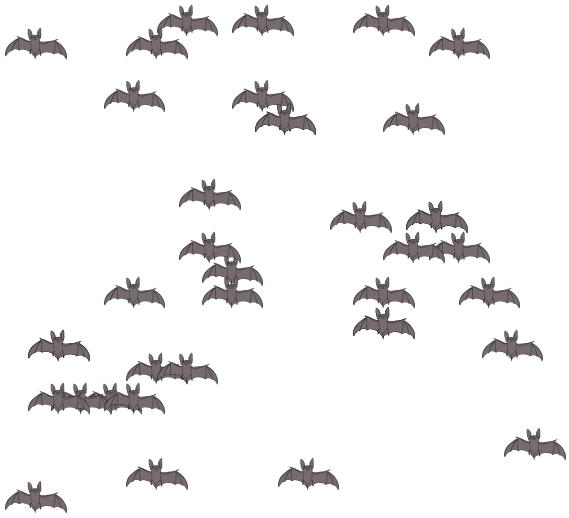

There are ☐ bats.

Halloween Counting (G) Answers

Name: _____ Date: _____ Score: _____ /4

Count the number of items in each group, if you dare!

1.

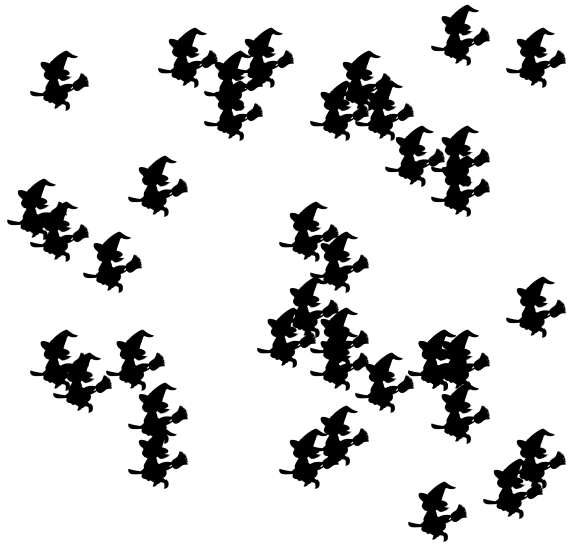

There are 38 witches.

2.

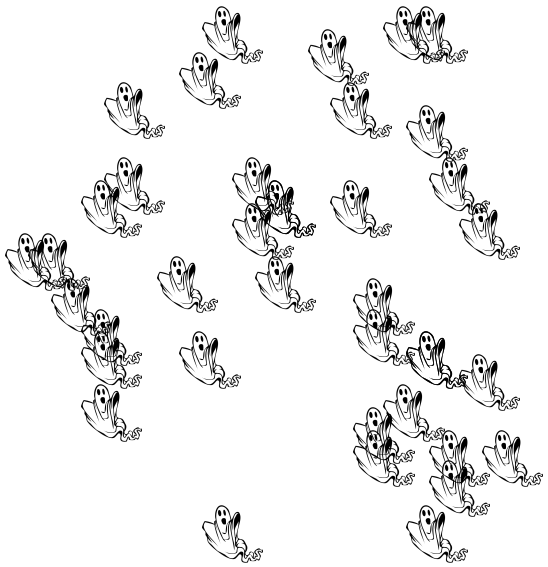

There are 38 ghosts.

3.

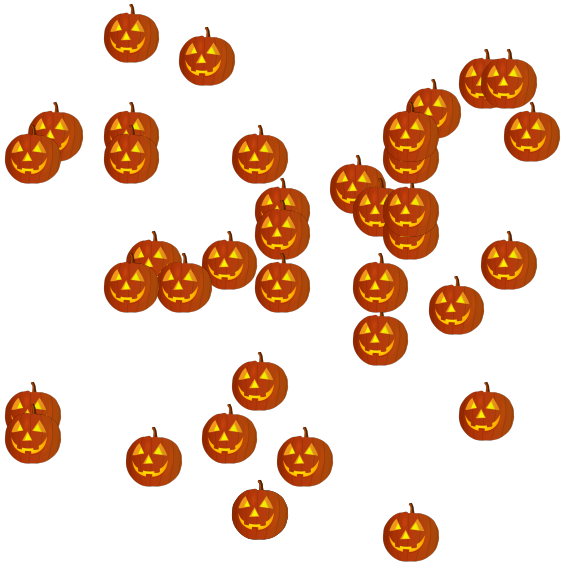

There are 37 jack-o'-lanterns.

4.

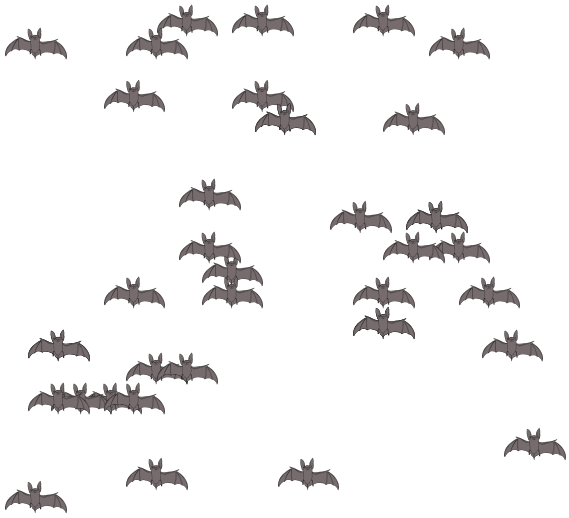

There are 34 bats.