HALLOWEEN COUNTING (H)

Name: _____ Date: _____ Score: _____ /4

Count the number of items in each group, if you dare!

1.

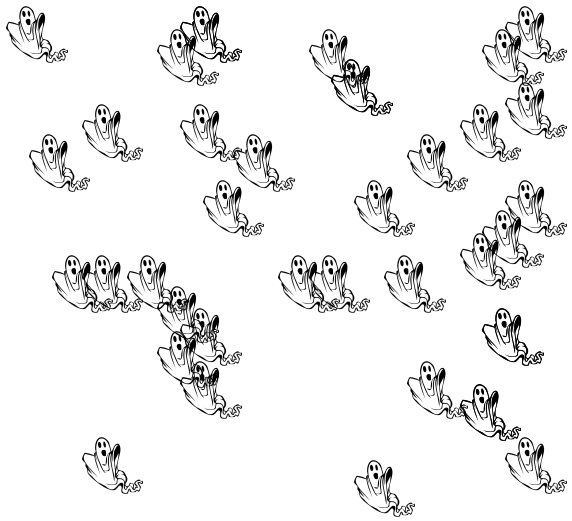

There are ____ ghosts.

2.

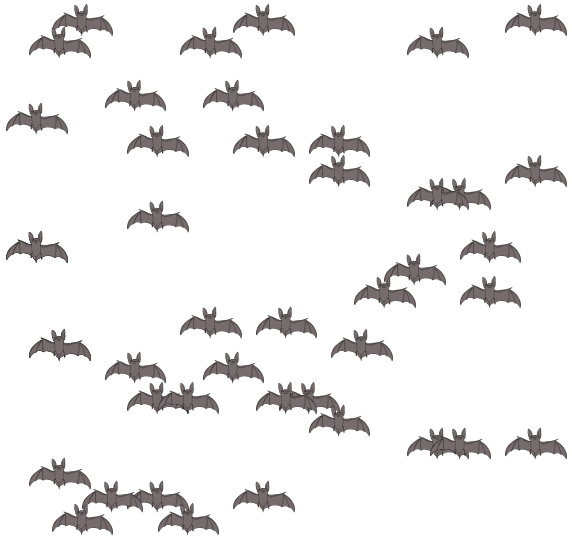

There are ____ bats.

3.

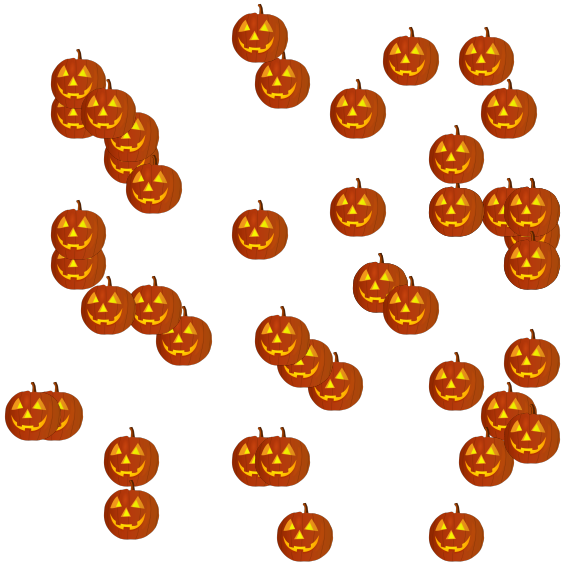

There are ____ jack-o'-lanterns.

4.

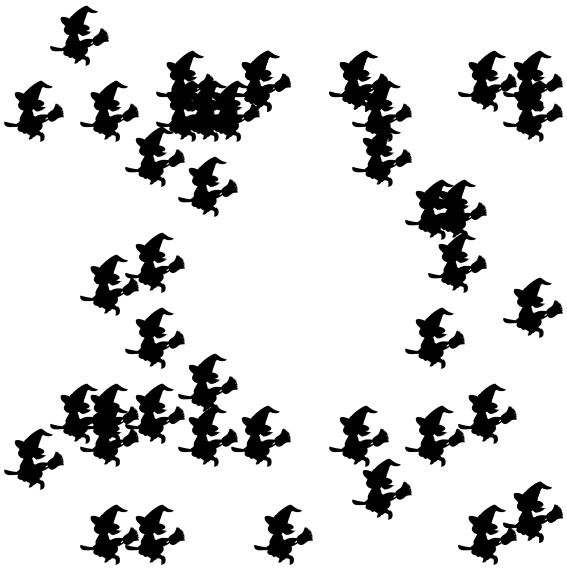

There are ____ witches.

HALLOWEEN COUNTING (H) ANSWERS

Name: _____ Date: _____ Score: _____ /4

Count the number of items in each group, if you dare!

1.

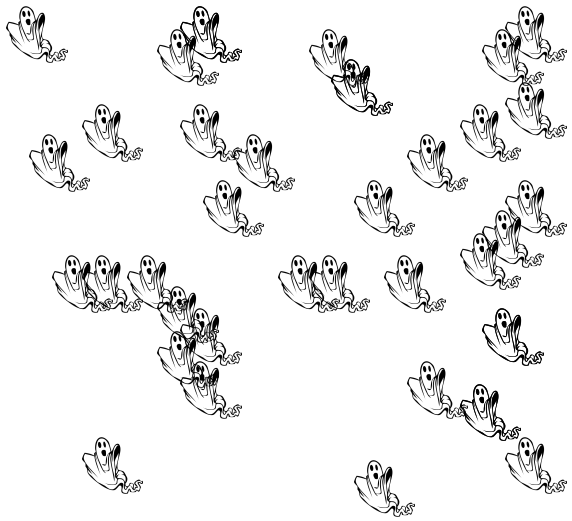

There are 35 ghosts.

2.

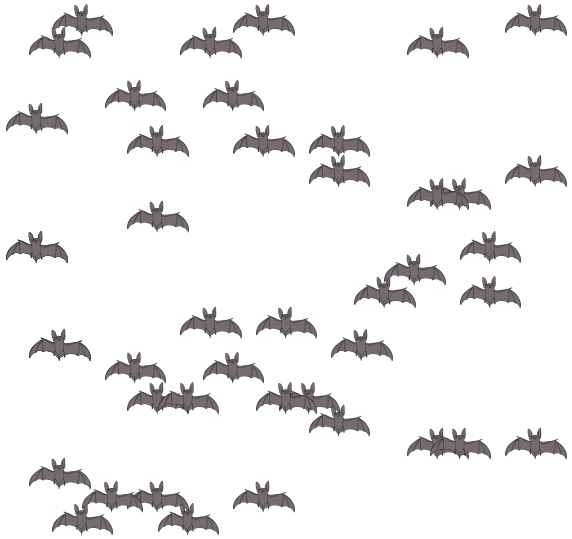

There are 42 bats.

3.

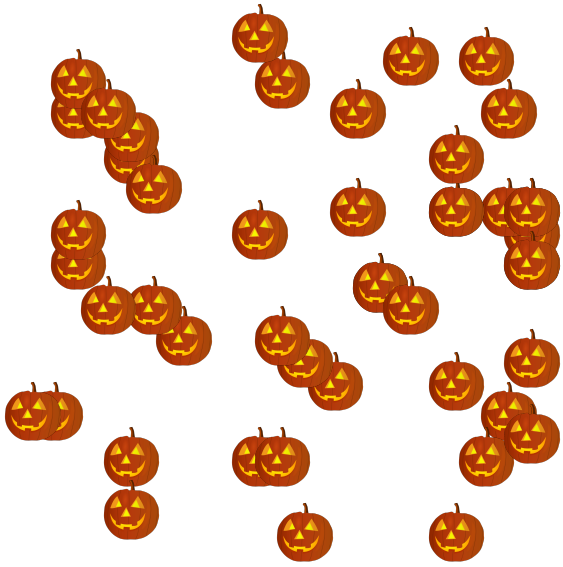

There are 43 jack-o'-lanterns.

4.

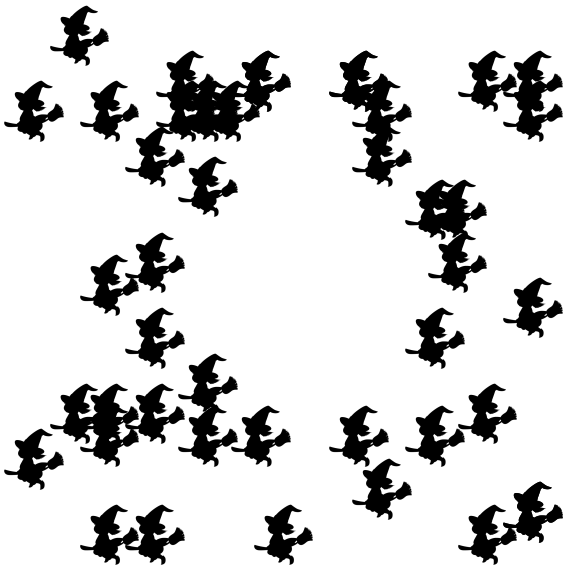

There are 41 witches.