HALLOWEEN COUNTING (1)

Name: _____ Date: _____ Score: _____ /4

Count the number of items in each group, if you dare!

1.

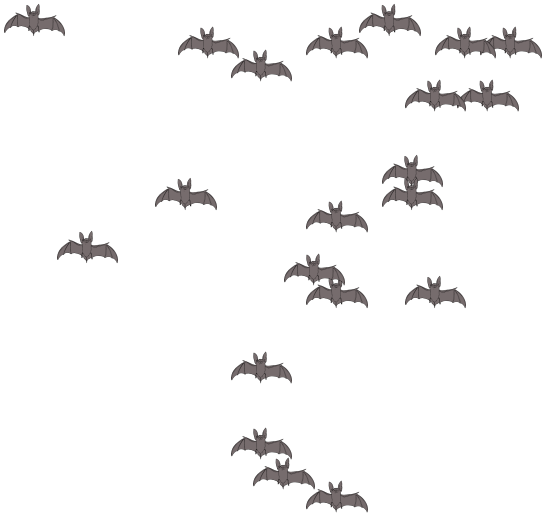

There are ____ bats.

2.

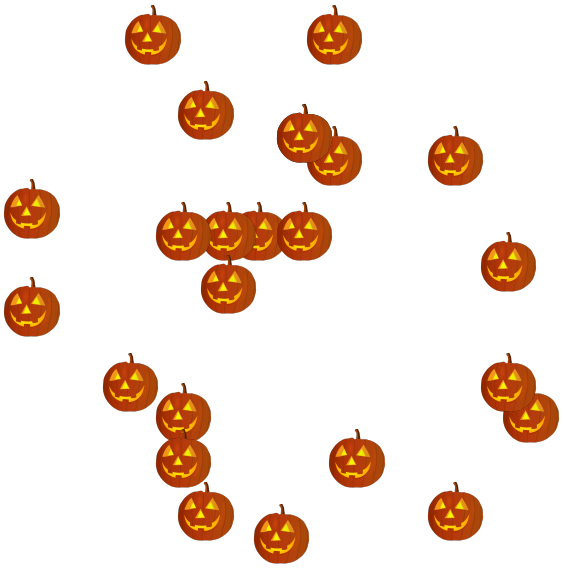

There are ____ jack-o'-lanterns.

3.

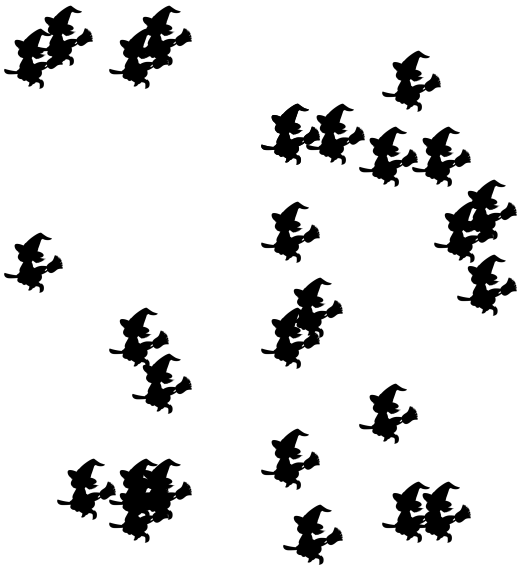

There are ____ witches.

4.

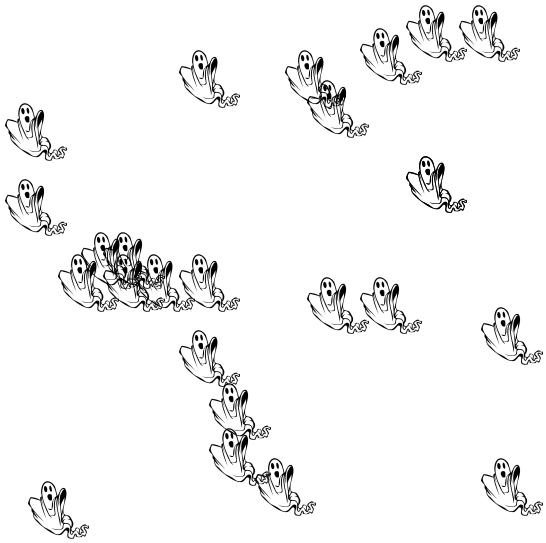

There are ____ ghosts.

HALLOWEEN COUNTING (1) ANSWERS

Name: _____ Date: _____ Score: _____ /4

Count the number of items in each group, if you dare!

1.

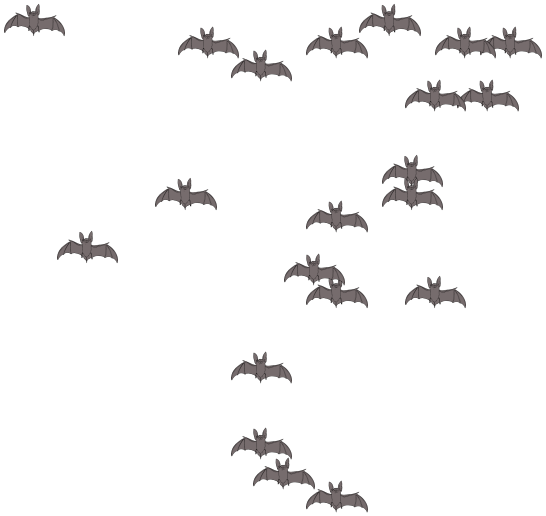

There are 21 bats.

2.

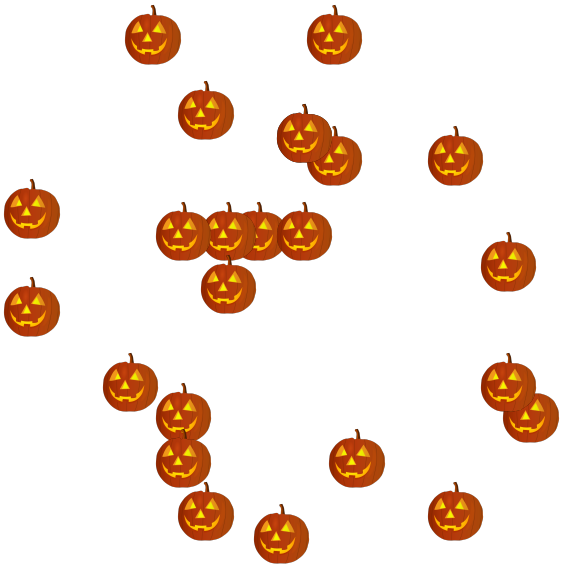

There are 24 jack-o'-lanterns.

3.

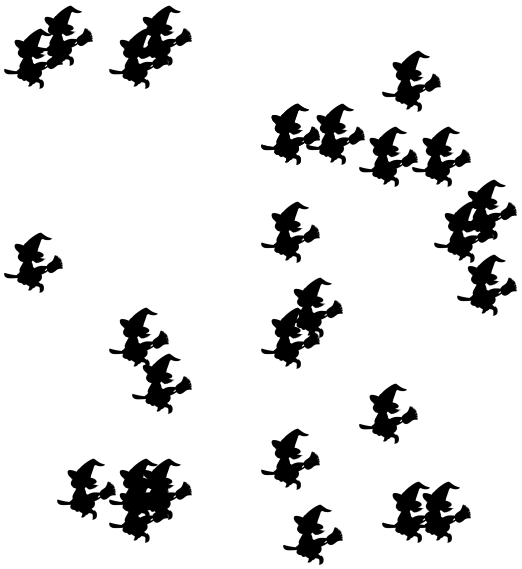

There are 28 witches.

4.

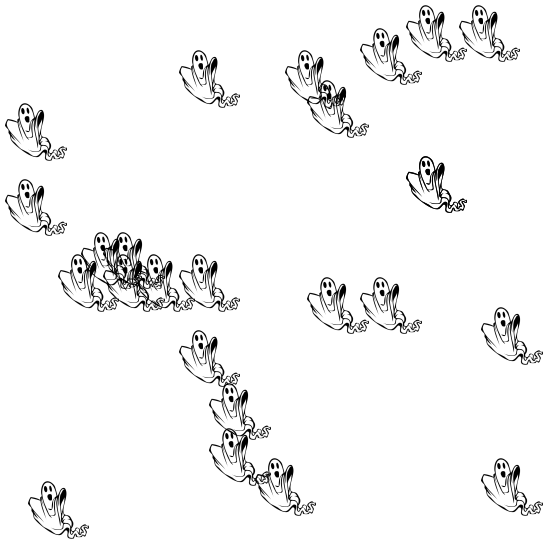

There are 24 ghosts.