HALLOWEEN COUNTING (J)

Name: _____ Date: _____ Score: _____ /4

Count the number of items in each group, if you dare!

1.

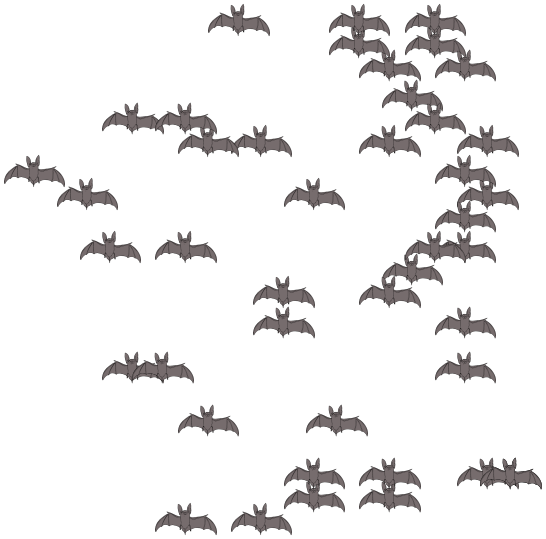

There are ☐ bats.

2.

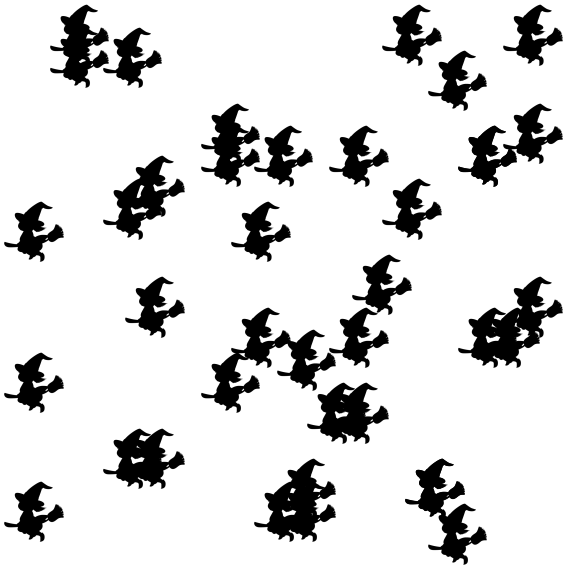

There are ☐ witches.

3.

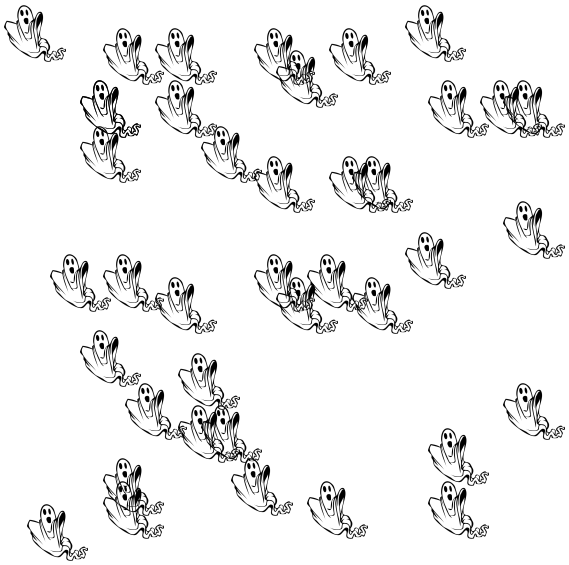

There are ☐ ghosts.

4.

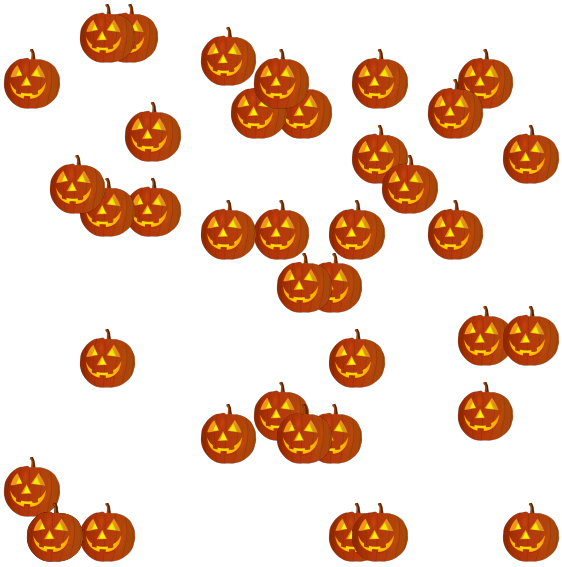

There are ☐ jack-o'-lanterns.

Halloween Counting (J) Answers

Name: _____ Date: _____ Score: _____ /4

Count the number of items in each group, if you dare!

1.

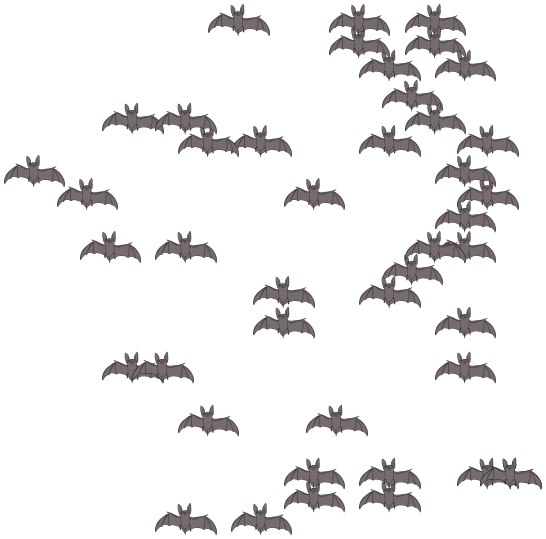

There are 43 bats.

2.

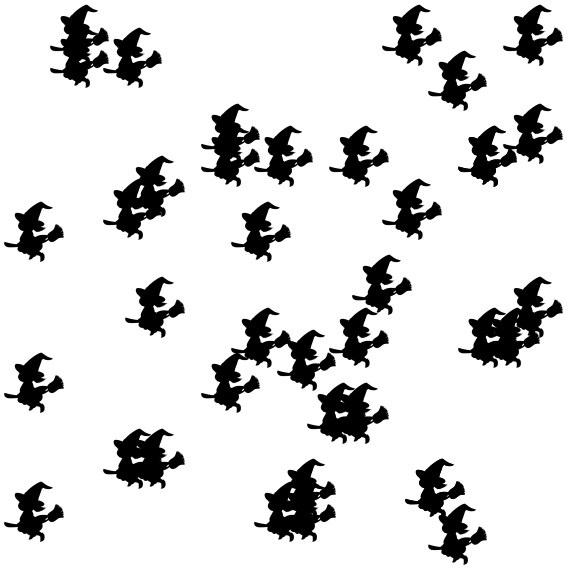

There are 37 witches.

3.

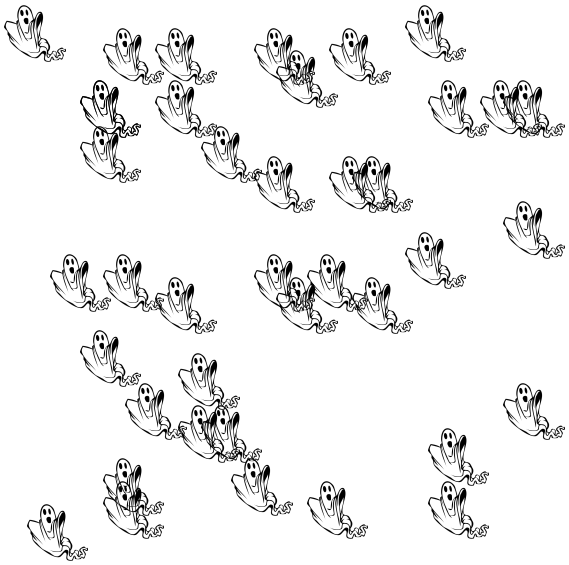

There are 40 ghosts.

4.

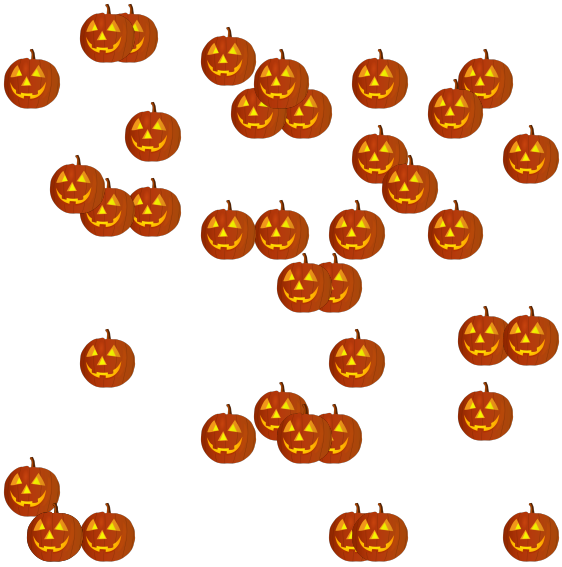

There are 38 jack-o'-lanterns.