HALLOWEEN COUNTING (A)

Name: _____ Date: _____ Score: _____ /4

Count the number of items in each group, if you dare!

1.

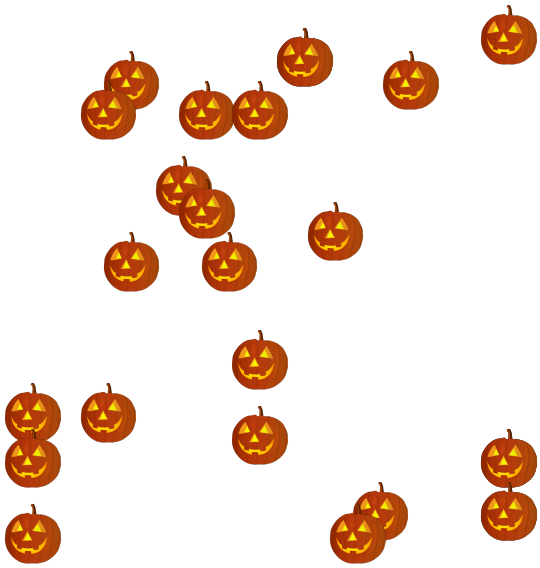

There are ____ jack-o'-lanterns.

2.

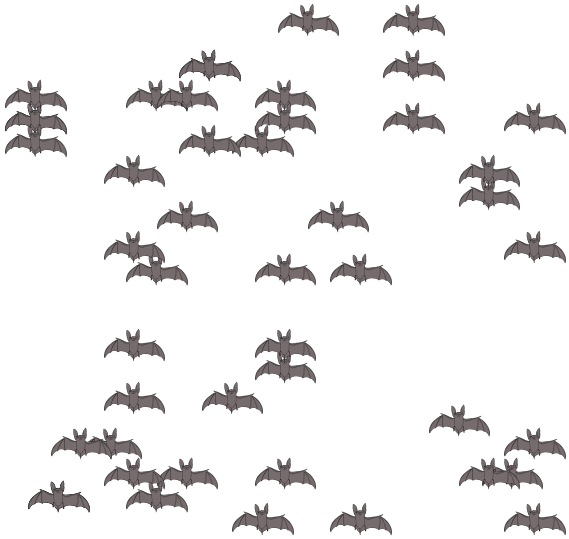

There are ____ bats.

3.

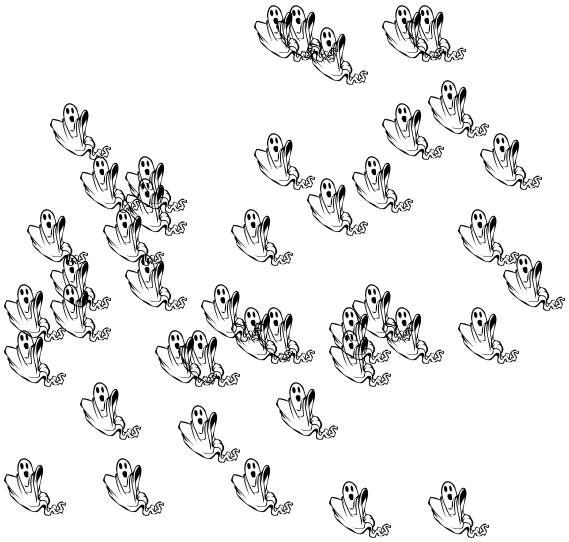

There are ____ ghosts.

4.

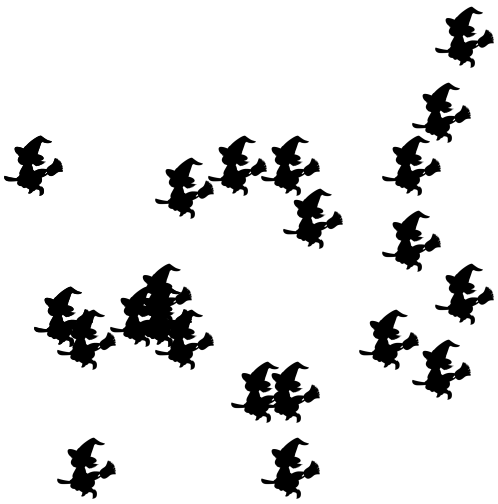

There are ____ witches.

HALLOWEEN COUNTING (A) ANSWERS

Name: _____ Date: _____ Score: _____ /4

Count the number of items in each group, if you dare!

1.

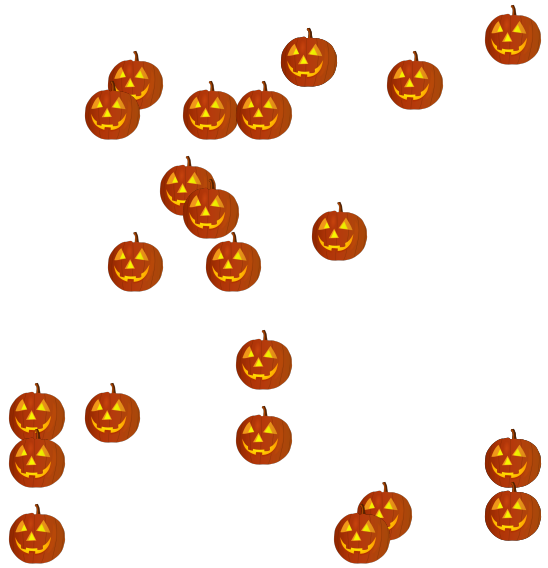

There are 22 jack-o'-lanterns.

2.

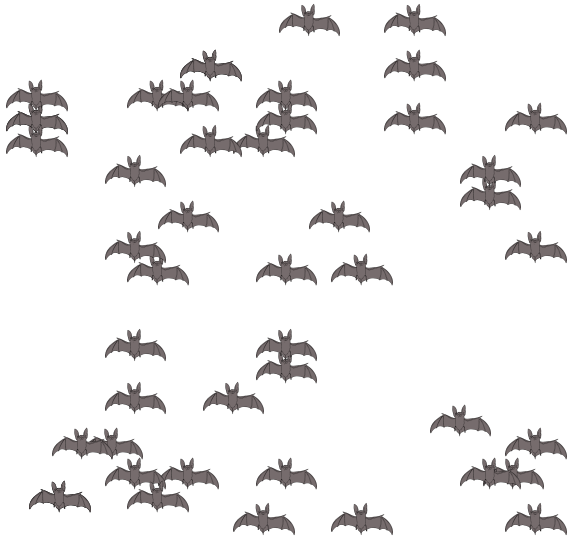

There are 44 bats.

3.

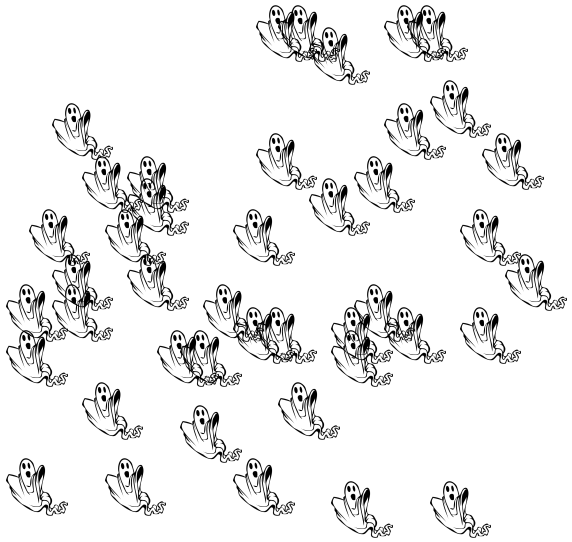

There are 43 ghosts.

4.

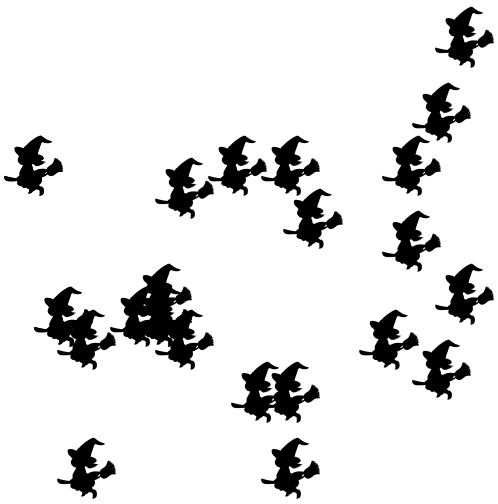

There are 22 witches.

HALLOWEEN COUNTING (B)

Name: _____ Date: _____ Score: _____ /4

Count the number of items in each group, if you dare!

1.

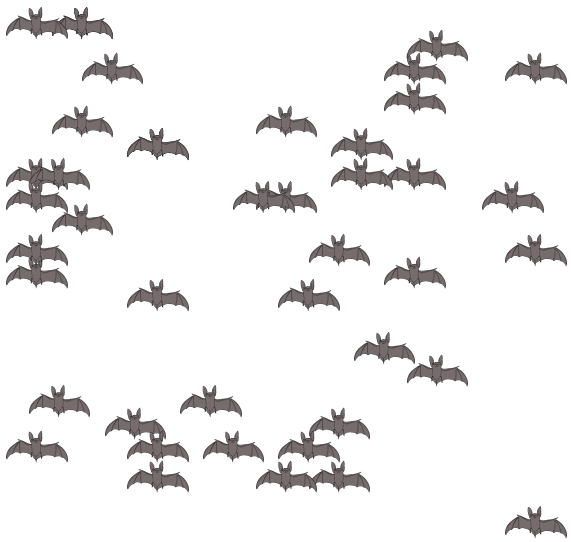

There are ☐ bats.

2.

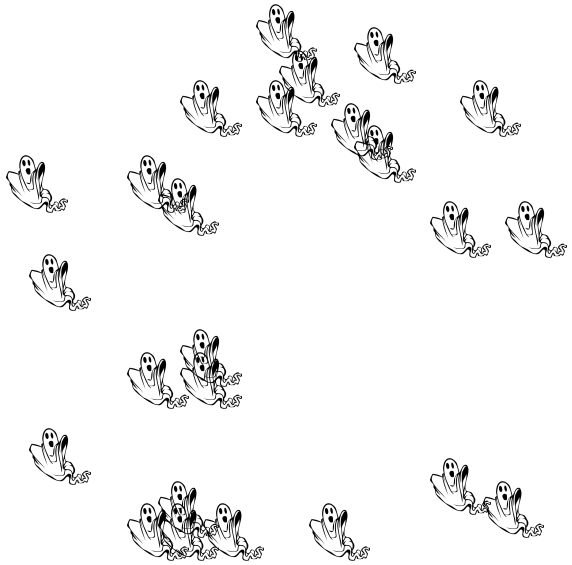

There are ☐ ghosts.

3.

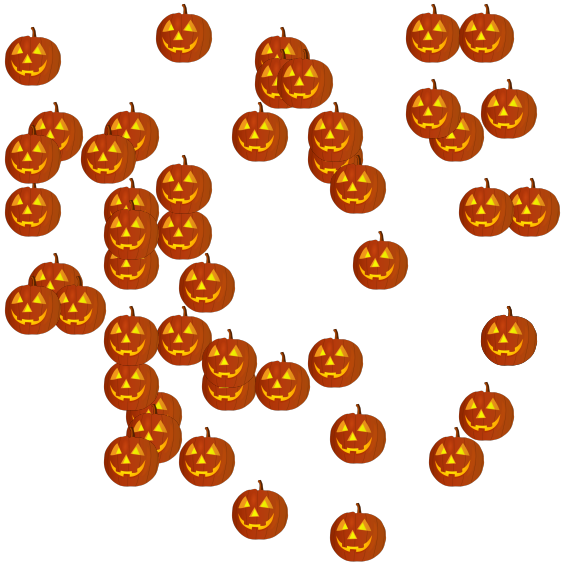

There are ☐ jack-o'-lanterns.

4.

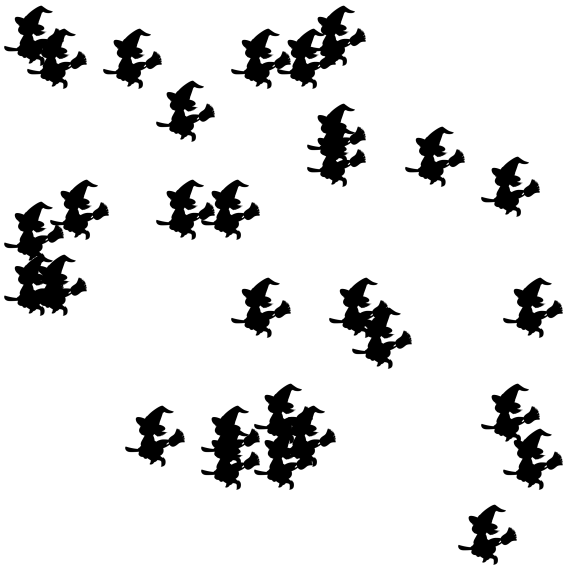

There are ☐ witches.

Halloween Counting (B) Answers

Name: _____ Date: _____ Score: _____ /4

Count the number of items in each group, if you dare!

1.

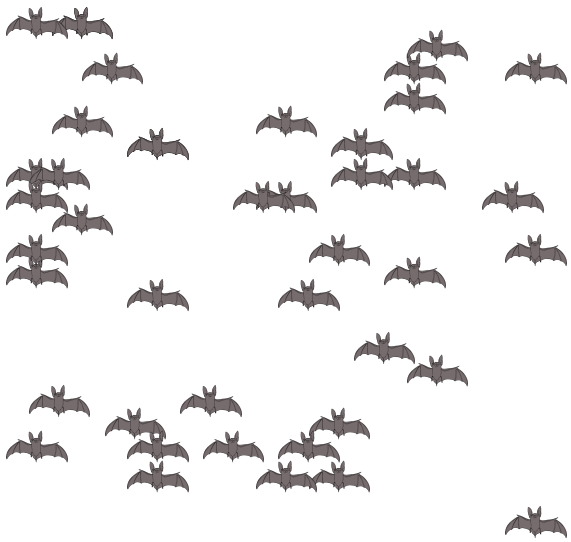

There are 41 bats.

2.

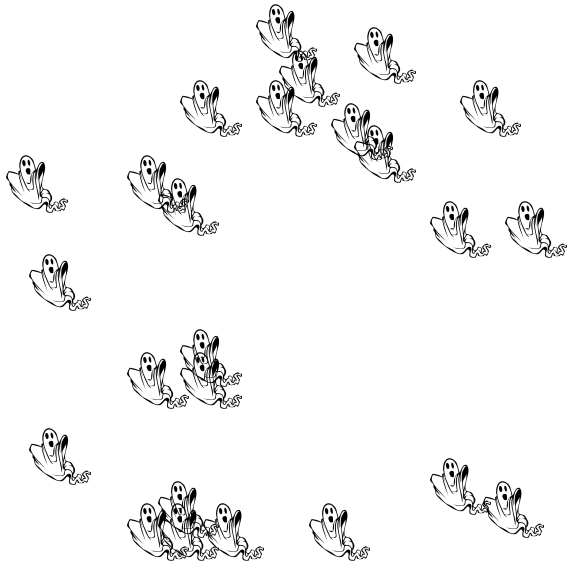

There are 25 ghosts.

3.

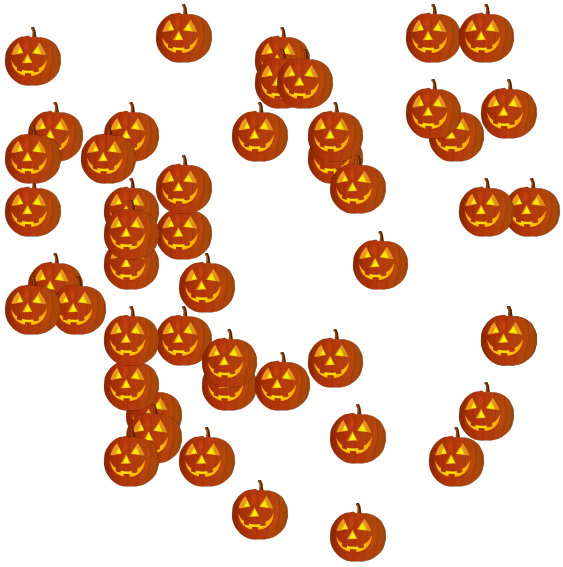

There are 48 jack-o'-lanterns.

4.

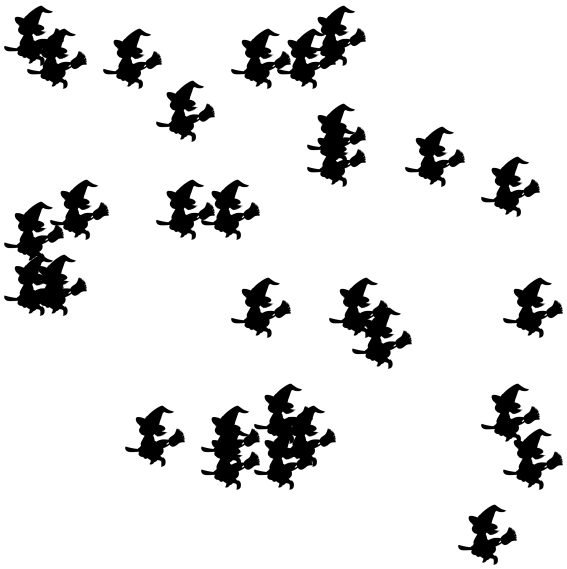

There are 30 witches.

HALLOWEEN COUNTING (C)

Name: _____ Date: _____ Score: _____ /4

Count the number of items in each group, if you dare!

1.

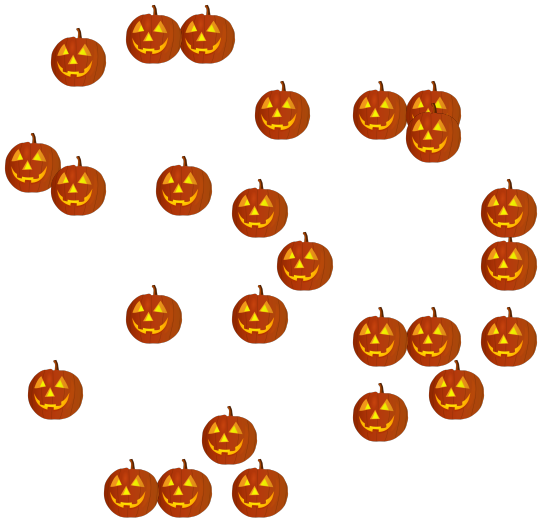

There are ☐ jack-o'-lanterns.

2.

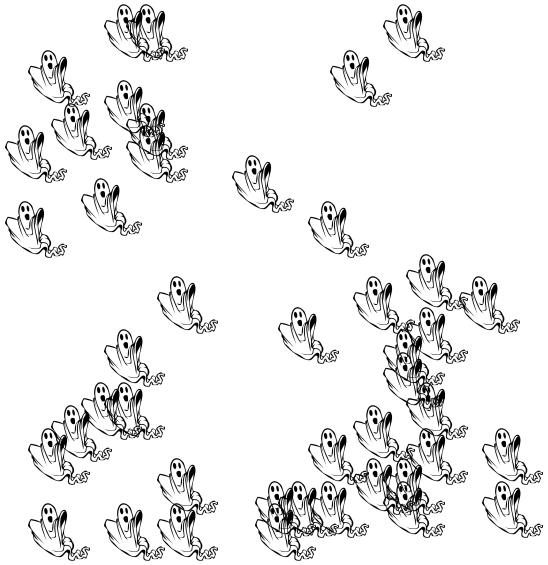

There are ☐ ghosts.

3.

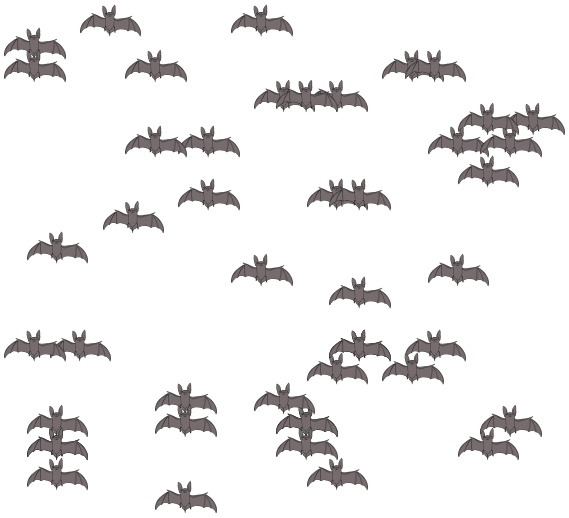

There are ☐ bats.

4.

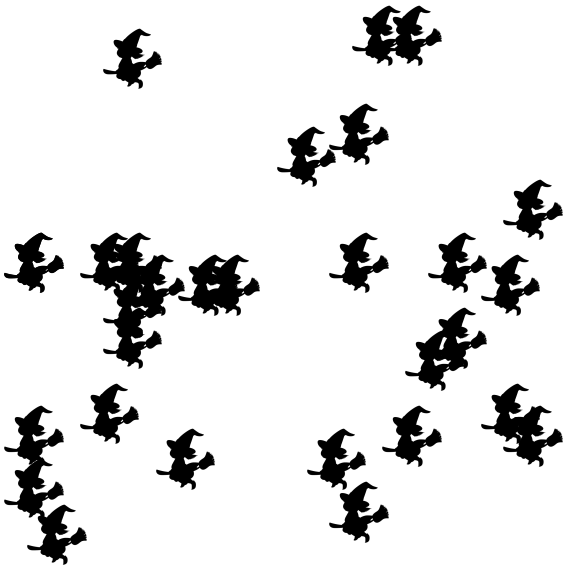

There are ☐ witches.

Halloween Counting (C) Answers

Name: _____ Date: _____ Score: _____ /4

Count the number of items in each group, if you dare!

1.

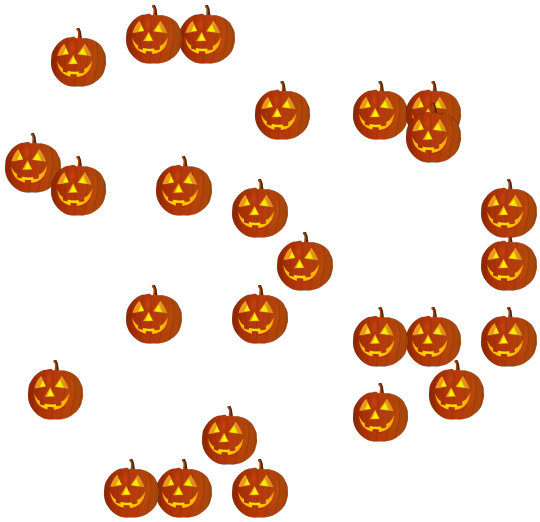

There are 26 jack-o'-lanterns.

2.

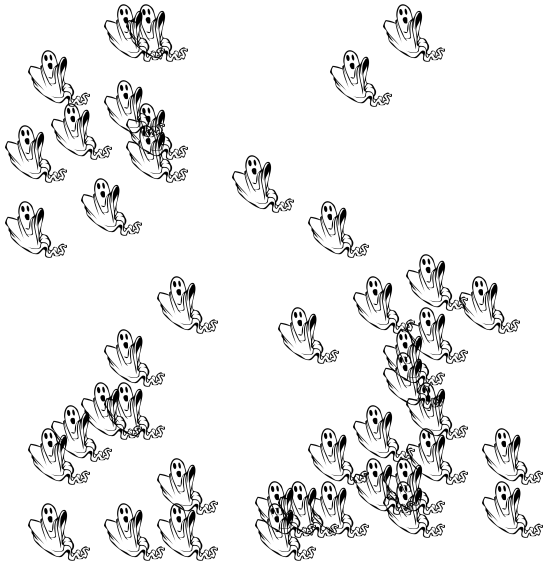

There are 44 ghosts.

3.

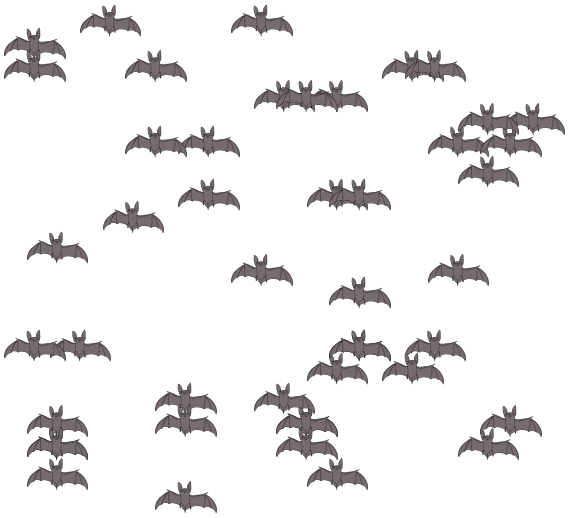

There are 43 bats.

4.

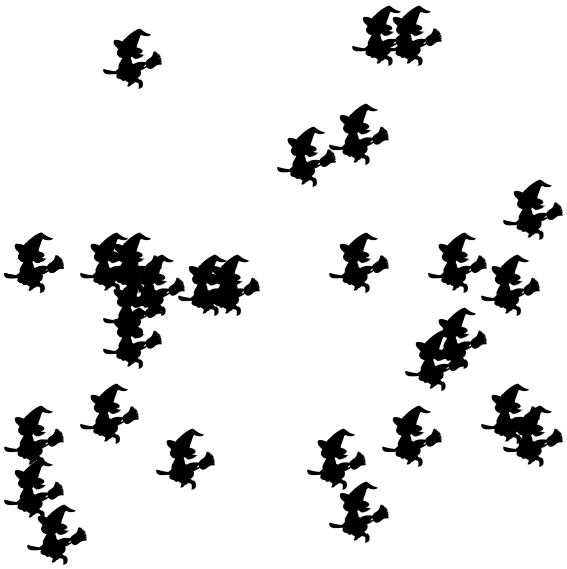

There are 29 witches.

HALLOWEEN COUNTING (D)

Name: _____ Date: _____ Score: _____ /4

Count the number of items in each group, if you dare!

1.

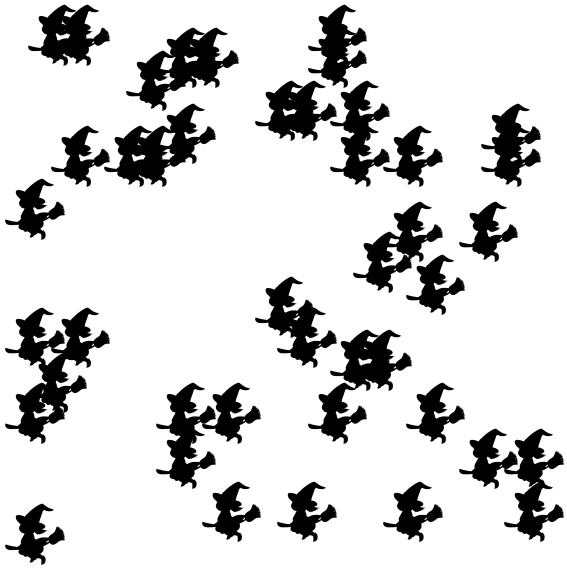

There are ☐ witches.

2.

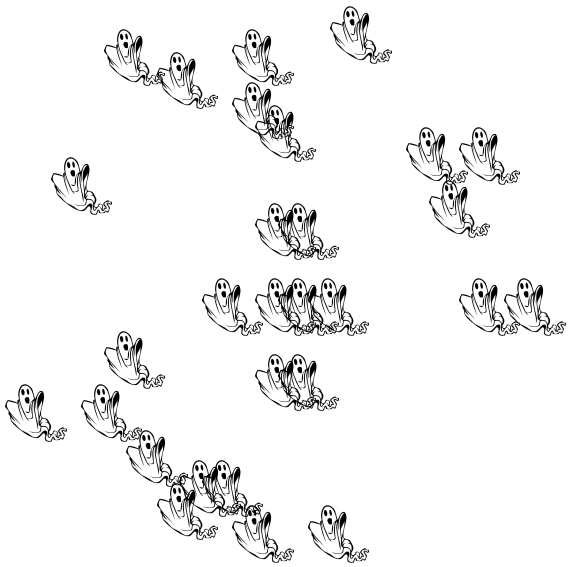

There are ☐ ghosts.

3.

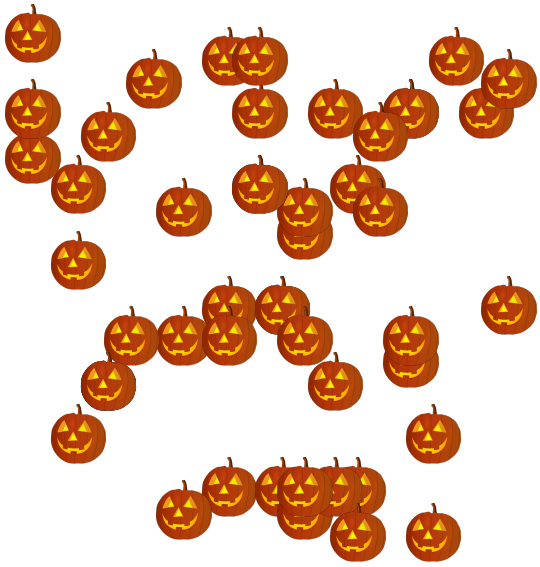

There are ☐ jack-o'-lanterns.

4.

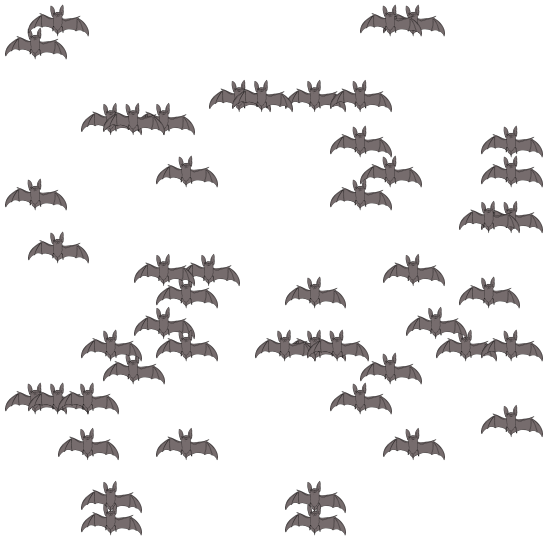

There are ☐ bats.

HALLOWEEN COUNTING (D) ANSWERS

Name: _____ Date: _____ Score: _____ /4

Count the number of items in each group, if you dare!

1.

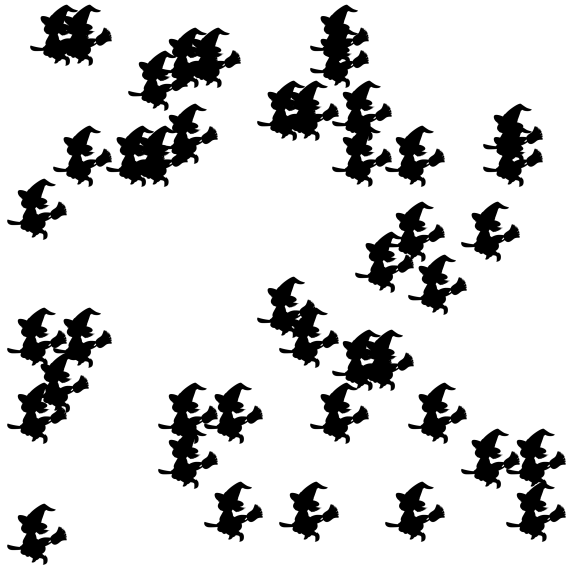

There are 43 witches.

2.

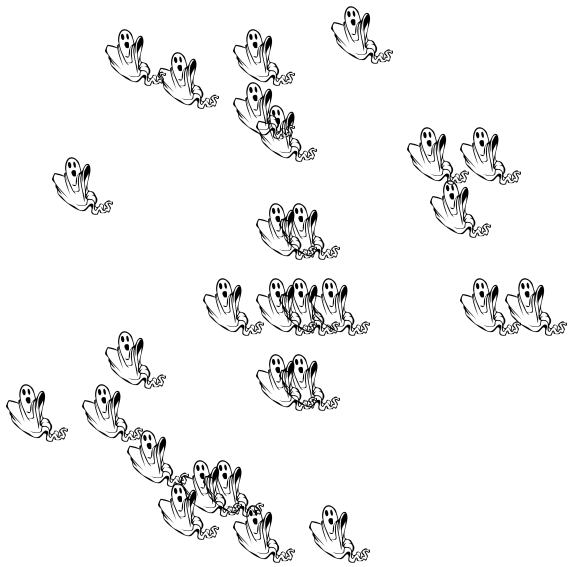

There are 29 ghosts.

3.

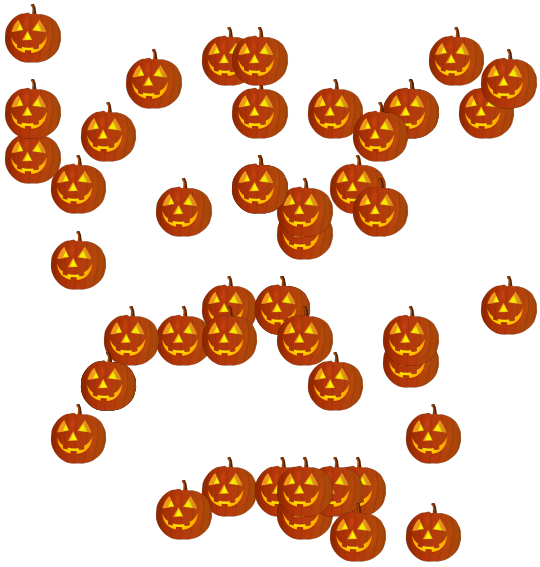

There are 45 jack-o'-lanterns.

4.

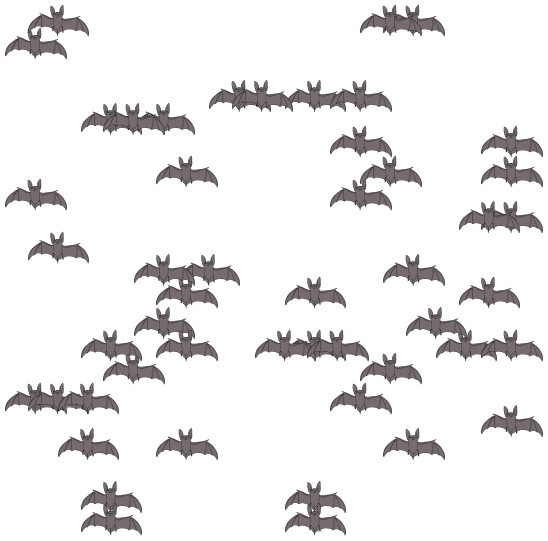

There are 50 bats.

HALLOWEEN COUNTING (E)

Name: _____ Date: _____ Score: _____ /4

Count the number of items in each group, if you dare!

1.

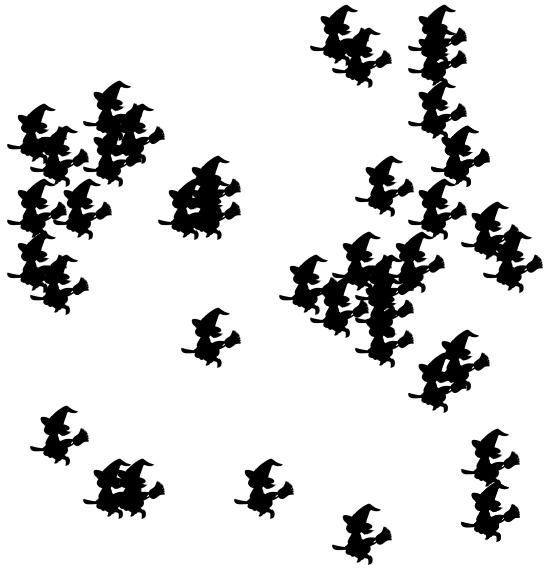

There are ____ witches.

2.

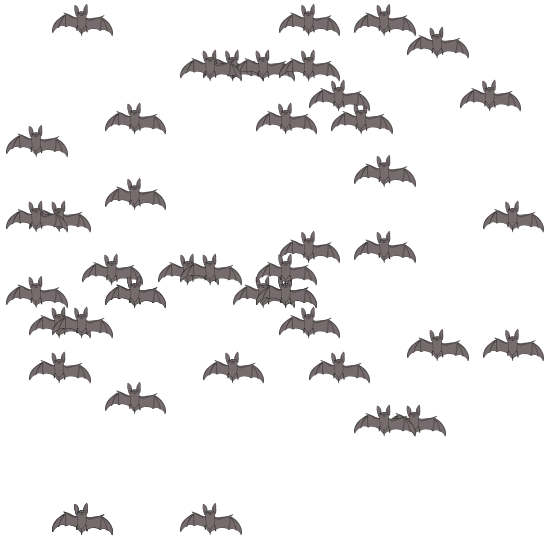

There are ____ bats.

3.

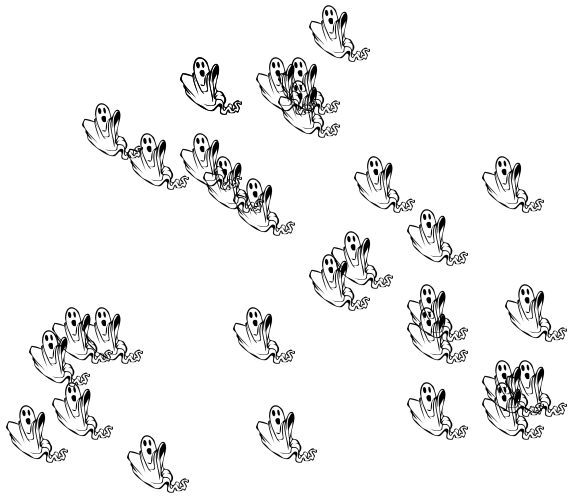

There are ____ ghosts.

4.

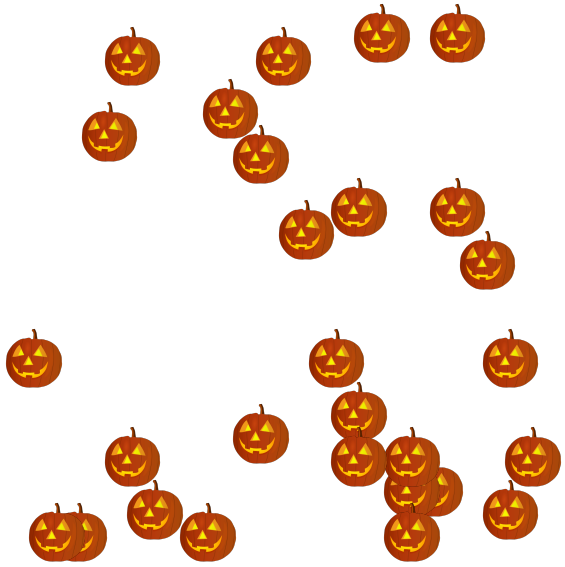

There are ____ jack-o'-lanterns.

Halloween Counting (E) Answers

Name: _____ Date: _____ Score: _____ /4

Count the number of items in each group, if you dare!

1.

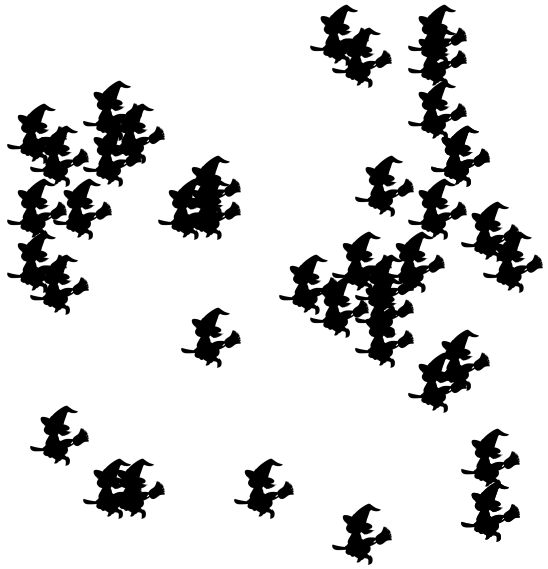

There are 40 witches.

2.

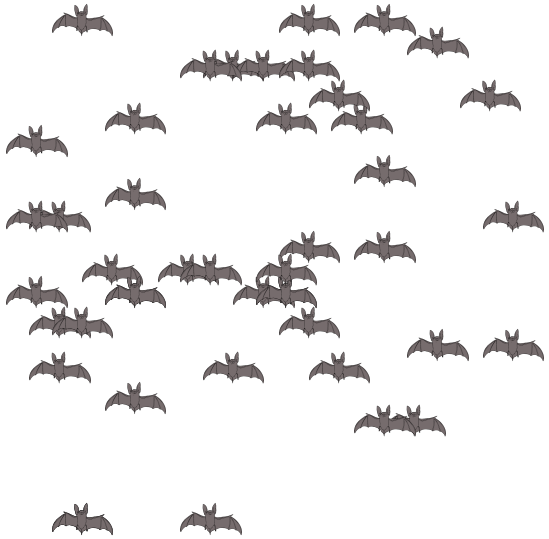

There are 42 bats.

3.

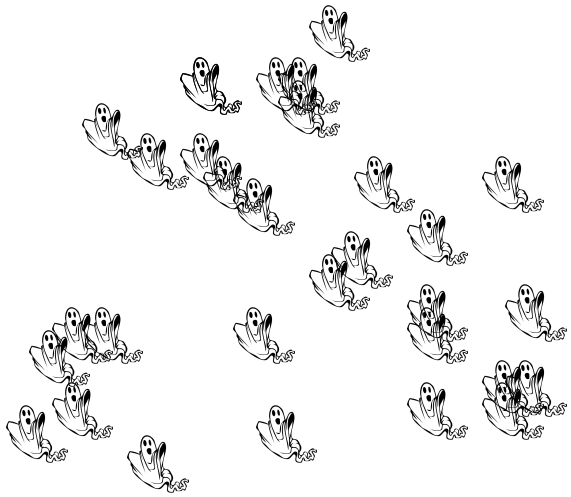

There are 30 ghosts.

4.

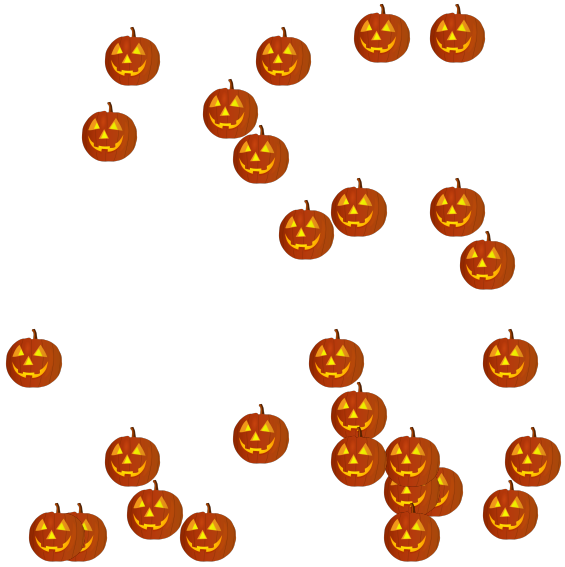

There are 28 jack-o'-lanterns.

HALLOWEEN COUNTING (F)

Name: _____ Date: _____ Score: _____ /4

Count the number of items in each group, if you dare!

1.

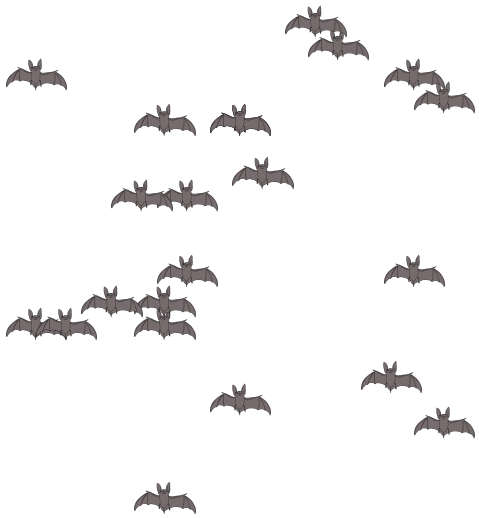

There are ☐ bats.

2.

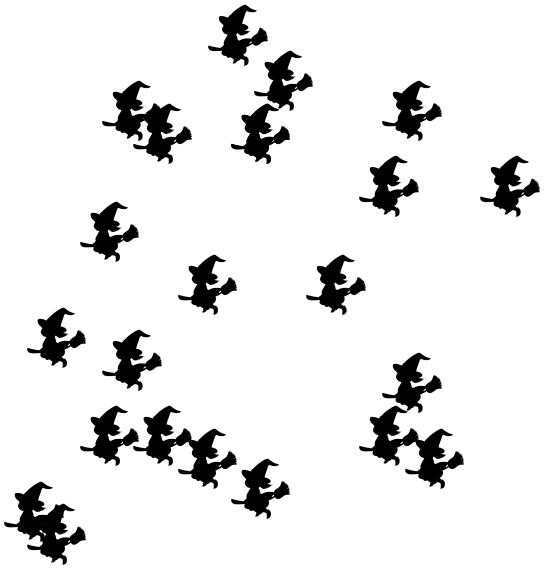

There are ☐ witches.

3.

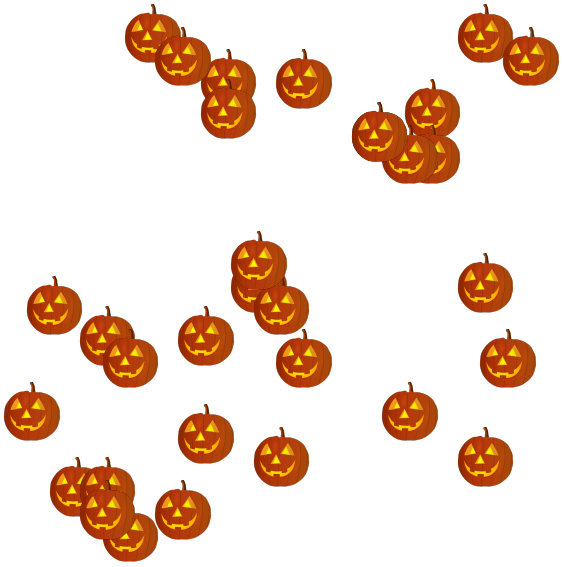

There are ☐ jack-o'-lanterns.

4.

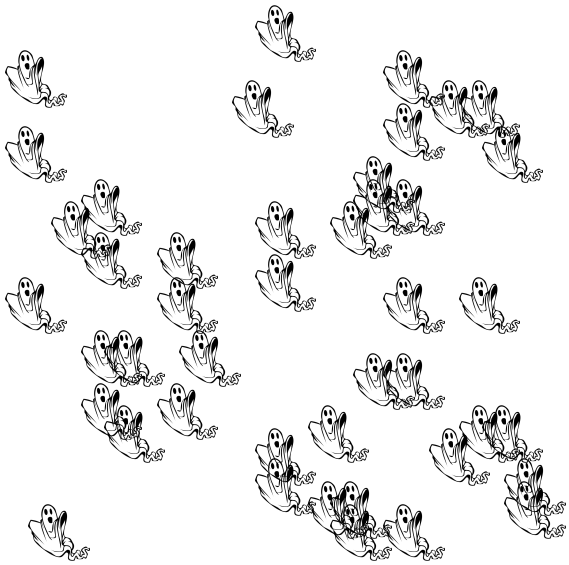

There are ☐ ghosts.

HALLOWEEN COUNTING (F) ANSWERS

Name: _____ Date: _____ Score: _____ /4

Count the number of items in each group, if you dare!

1.

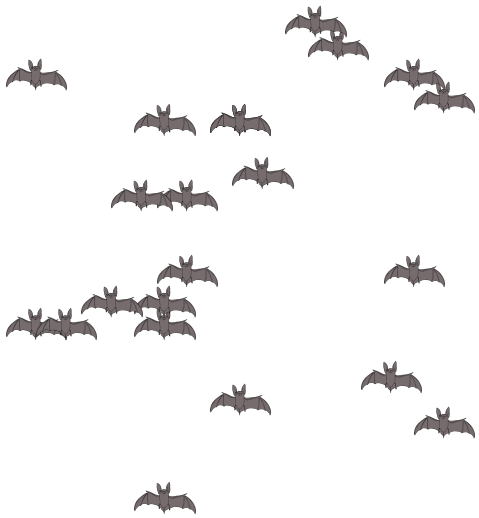

There are 21 bats.

2.

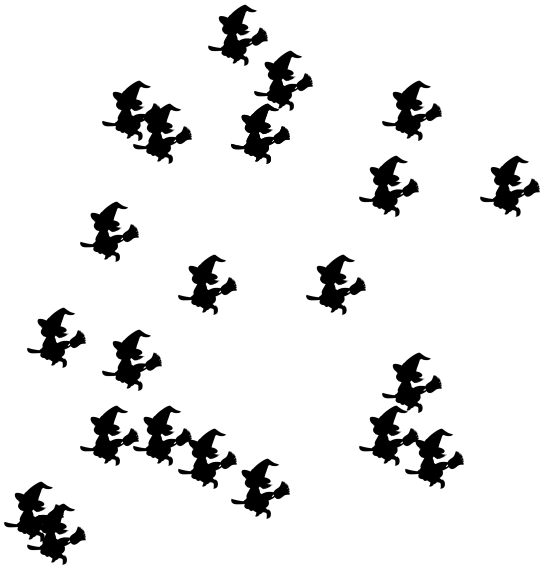

There are 23 witches.

3.

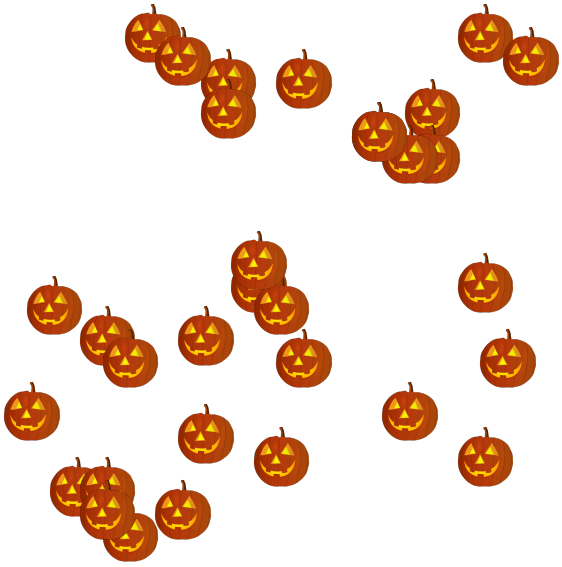

There are 31 jack-o'-lanterns.

4.

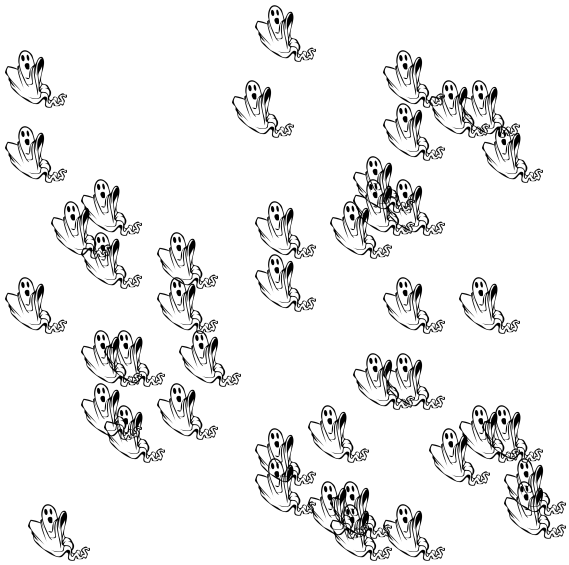

There are 44 ghosts.

HALLOWEEN COUNTING (G)

Name: _____ Date: _____ Score: _____ /4

Count the number of items in each group, if you dare!

1.

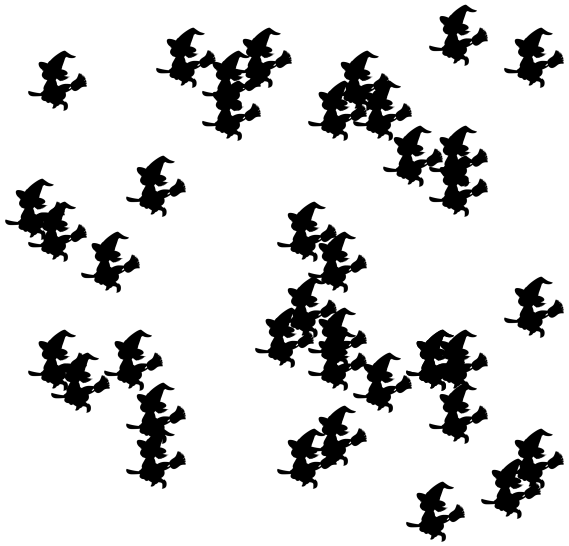

There are ☐ witches.

2.

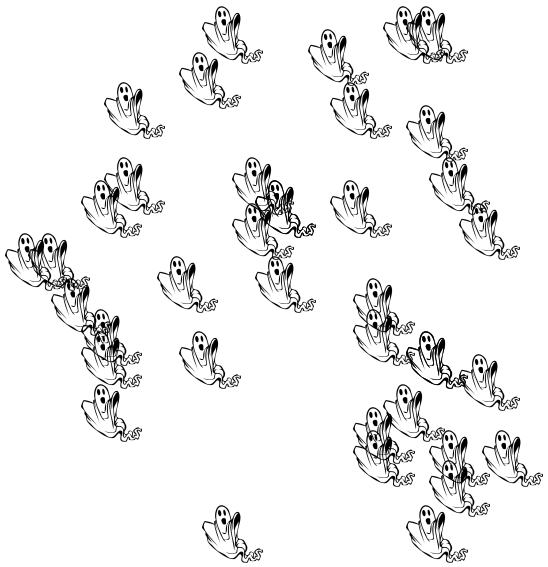

There are ☐ ghosts.

3.

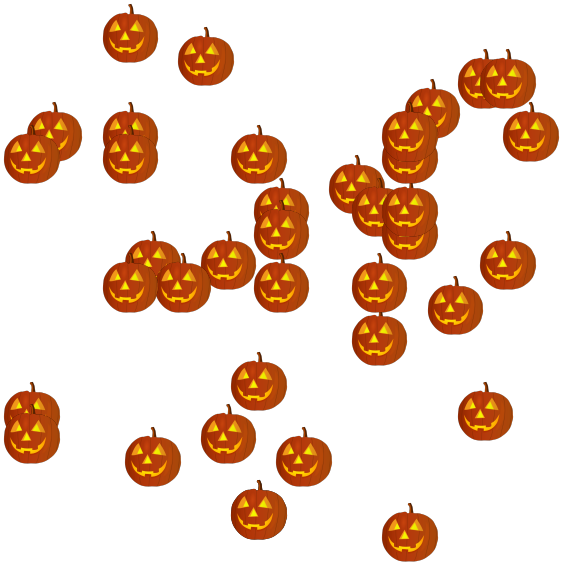

There are ☐ jack-o'-lanterns.

4.

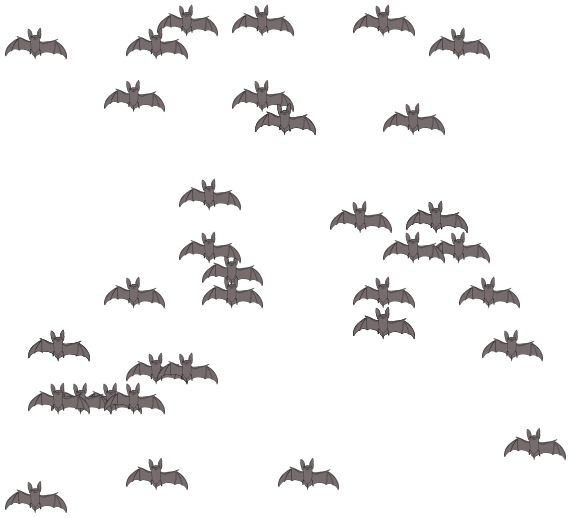

There are ☐ bats.

Halloween Counting (G) Answers

Name: _____ Date: _____ Score: _____ /4

Count the number of items in each group, if you dare!

1.

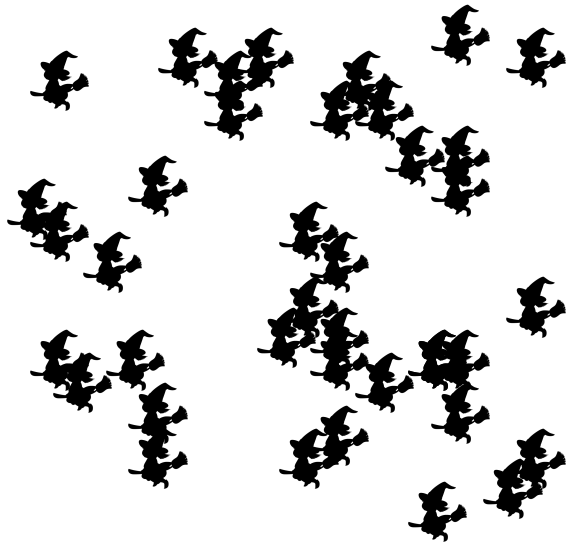

There are 38 witches.

2.

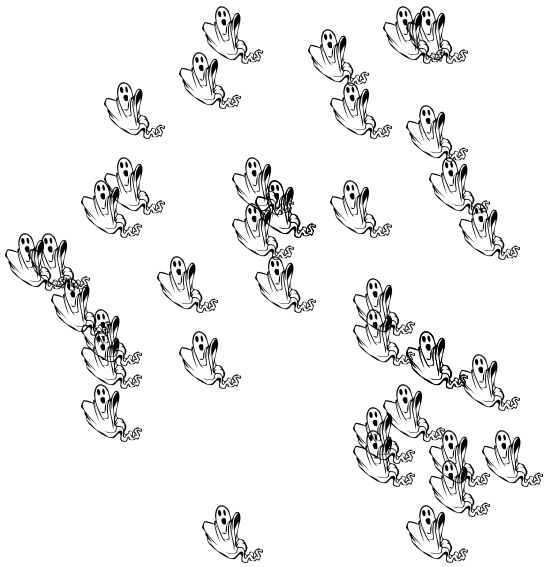

There are 38 ghosts.

3.

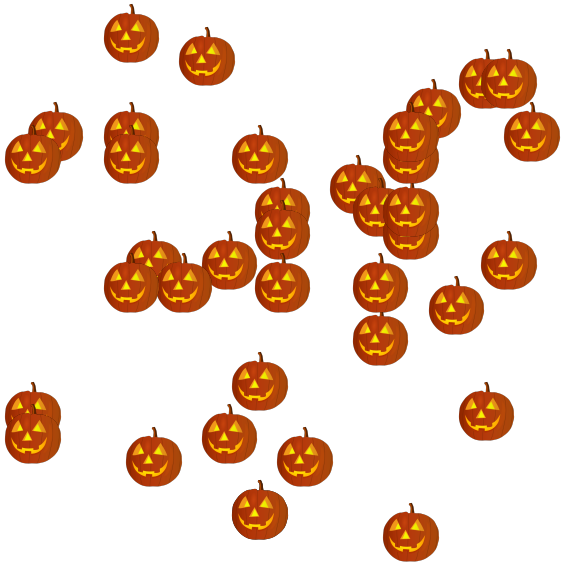

There are 37 jack-o'-lanterns.

4.

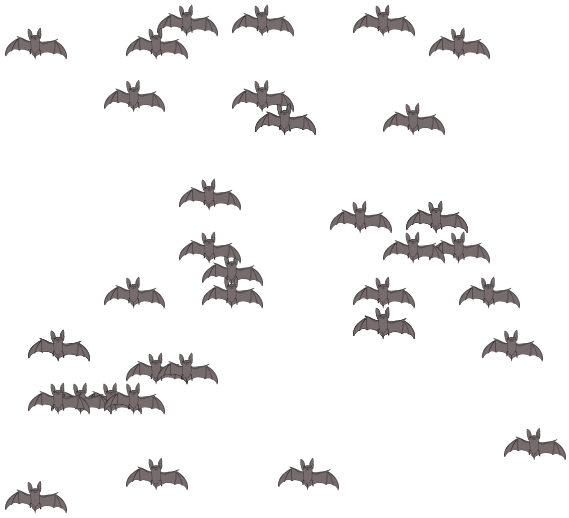

There are 34 bats.

HALLOWEEN COUNTING (H)

Name: _____ Date: _____ Score: _____ /4

Count the number of items in each group, if you dare!

1.

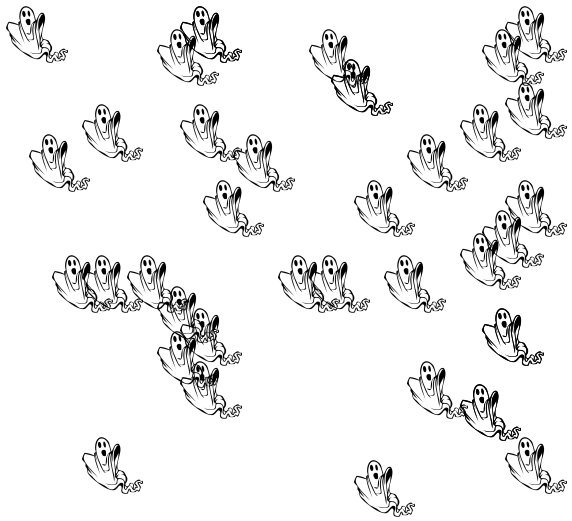

There are ____ ghosts.

2.

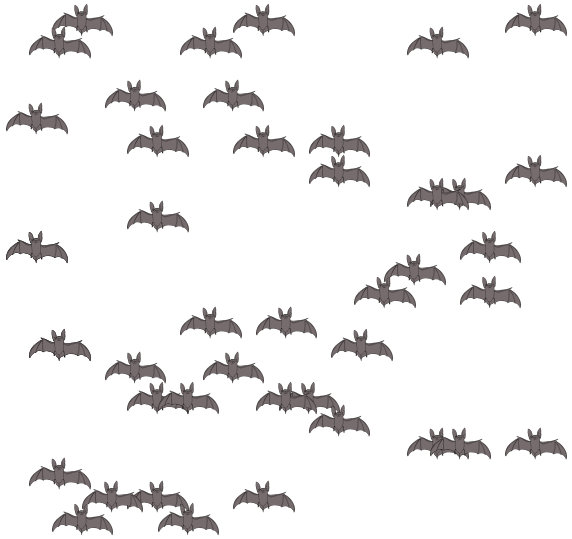

There are ____ bats.

3.

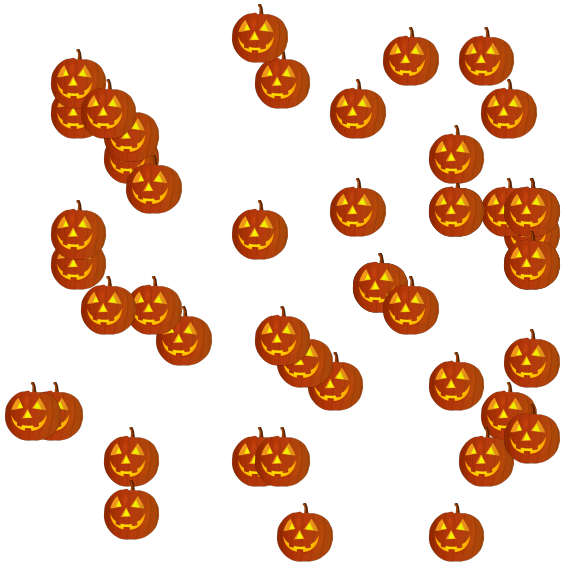

There are ____ jack-o'-lanterns.

4.

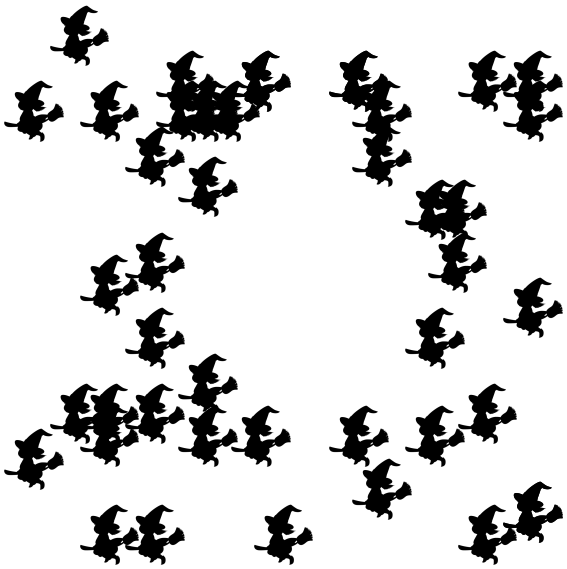

There are ____ witches.

HALLOWEEN COUNTING (H) ANSWERS

Name: _____ Date: _____ Score: _____ /4

Count the number of items in each group, if you dare!

1.

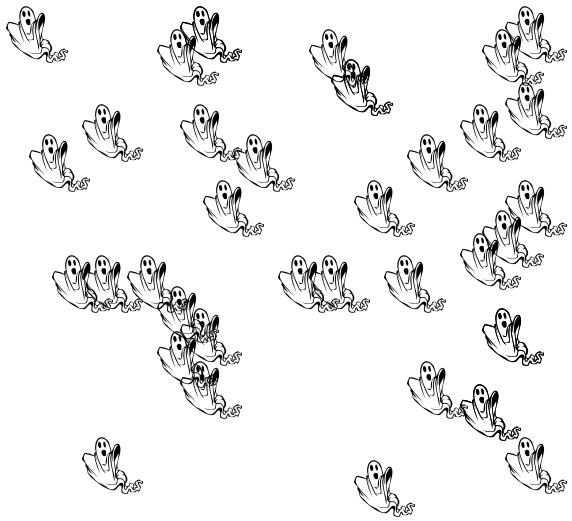

There are 35 ghosts.

2.

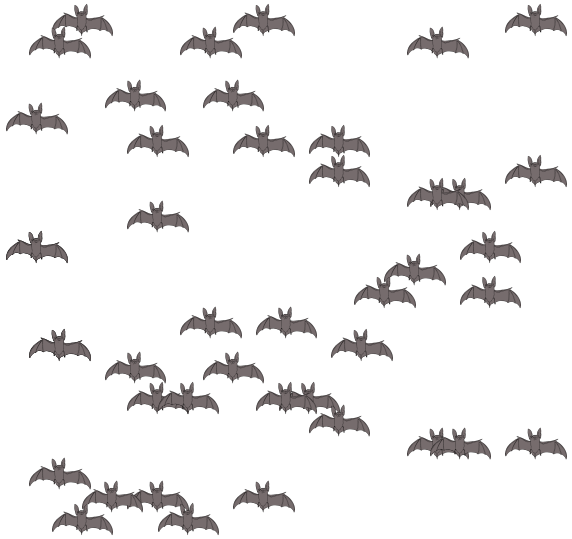

There are 42 bats.

3.

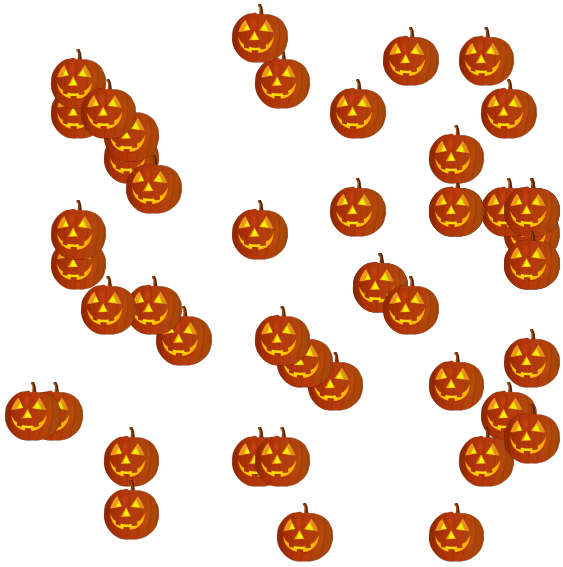

There are 43 jack-o'-lanterns.

4.

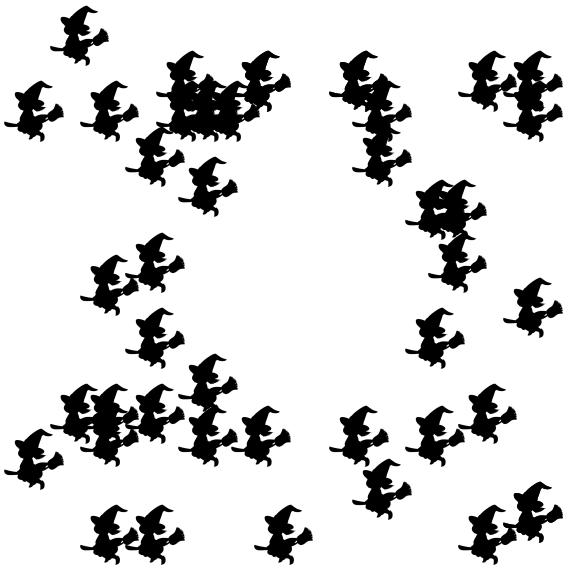

There are 41 witches.

HALLOWEEN COUNTING (1)

Name: _____ Date: _____ Score: _____ /4

Count the number of items in each group, if you dare!

1.

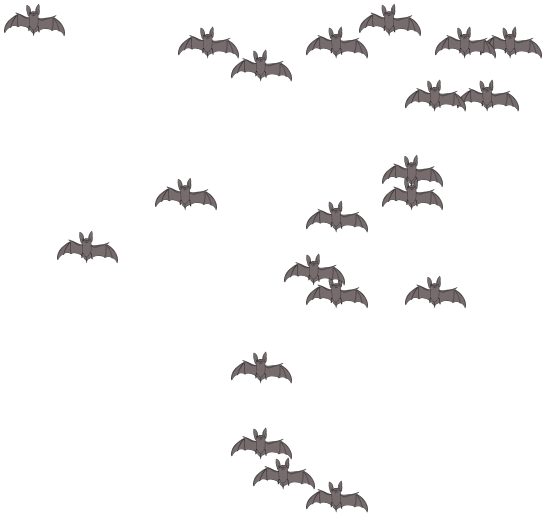

There are ____ bats.

2.

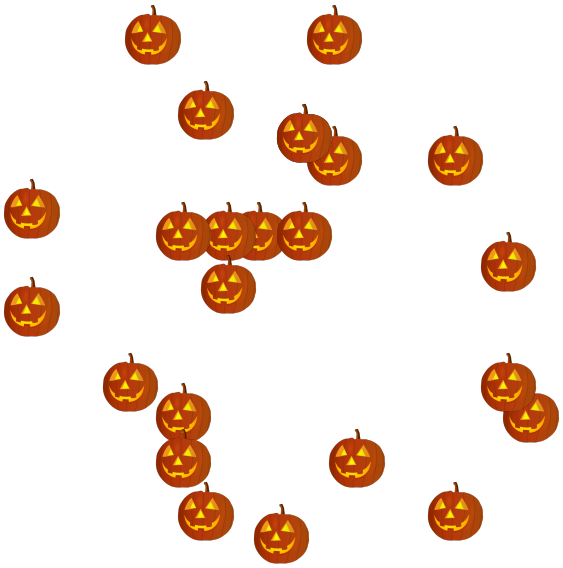

There are ____ jack-o'-lanterns.

3.

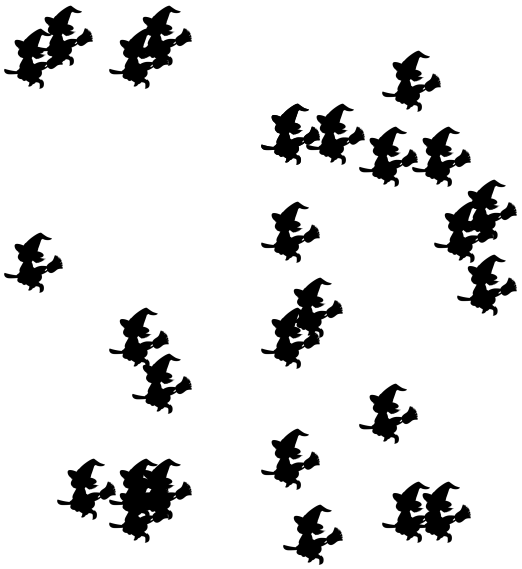

There are ____ witches.

4.

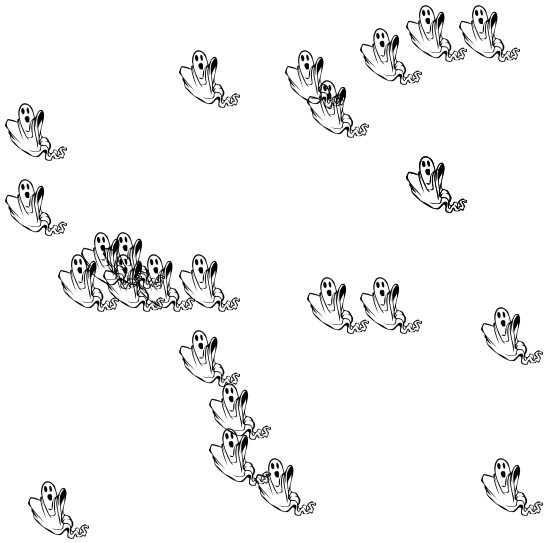

There are ____ ghosts.

HALLOWEEN COUNTING (1) ANSWERS

Name: _____ Date: _____ Score: _____ /4

Count the number of items in each group, if you dare!

1.

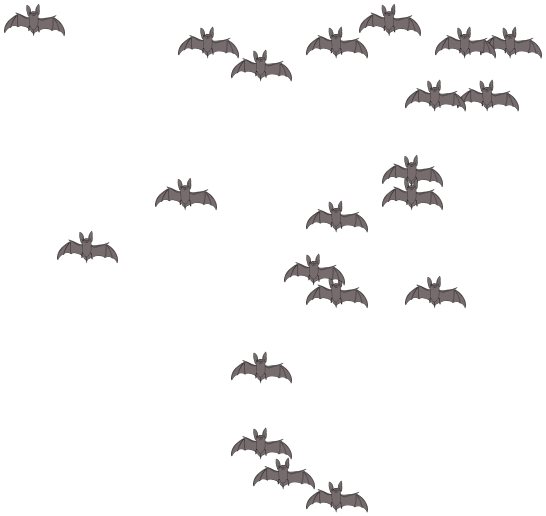

There are 21 bats.

2.

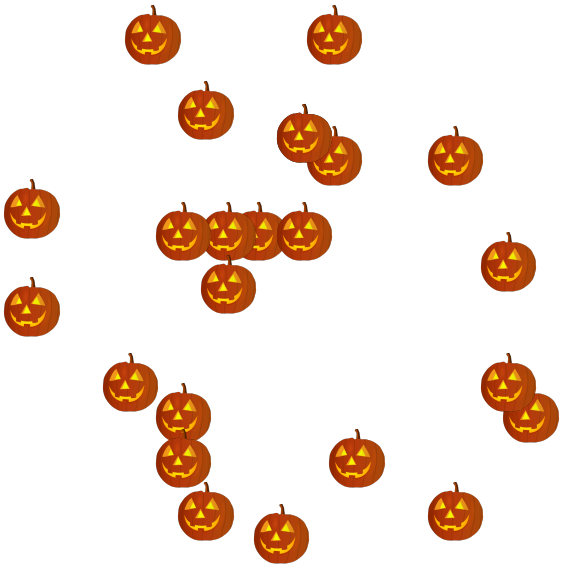

There are 24 jack-o'-lanterns.

3.

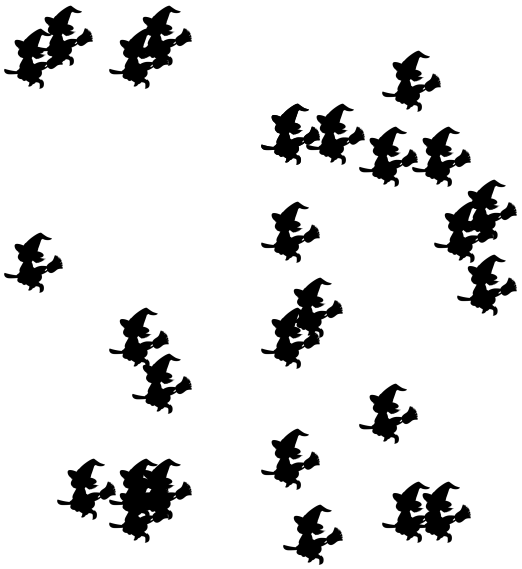

There are 28 witches.

4.

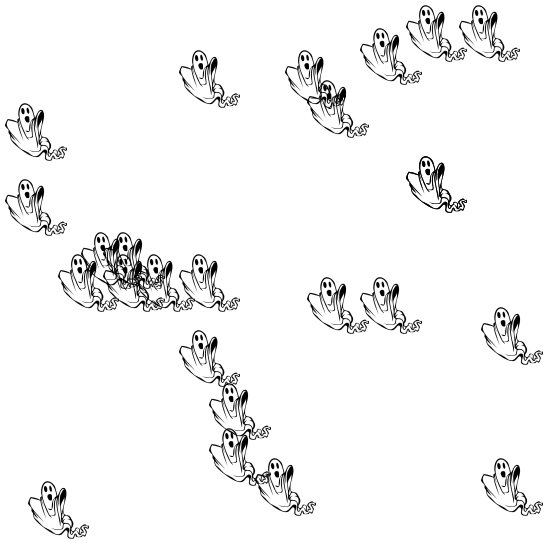

There are 24 ghosts.

HALLOWEEN COUNTING (J)

Name: _____ Date: _____ Score: _____ /4

Count the number of items in each group, if you dare!

1.

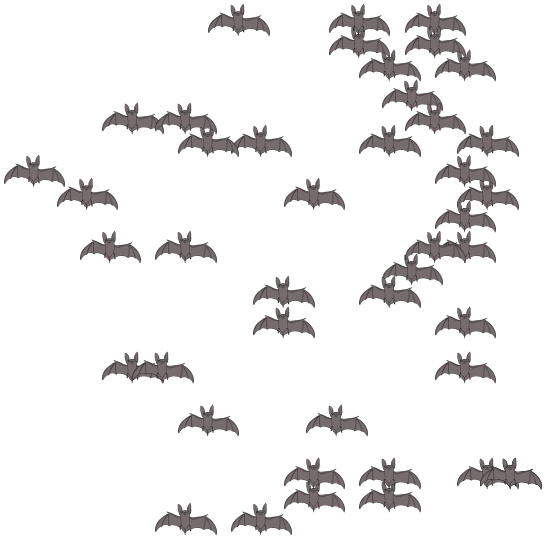

There are ☐ bats.

2.

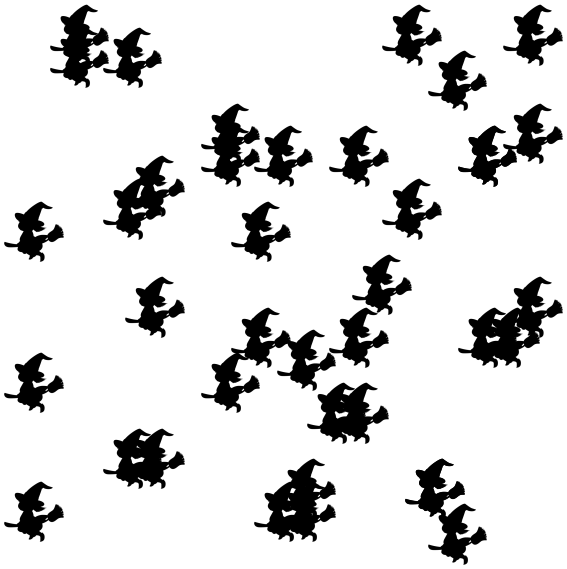

There are ☐ witches.

3.

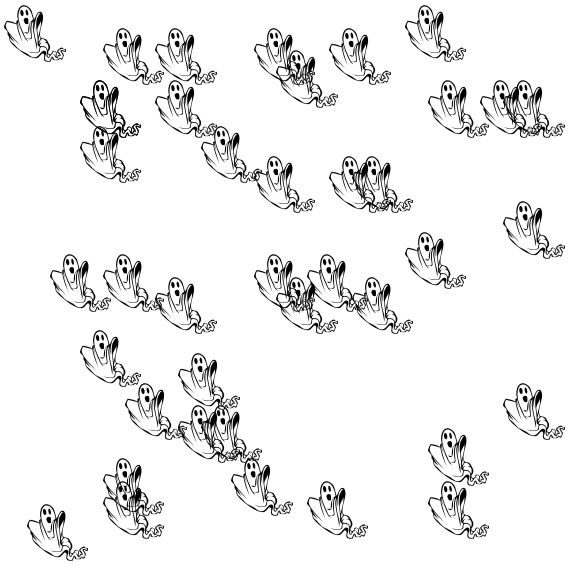

There are ☐ ghosts.

4.

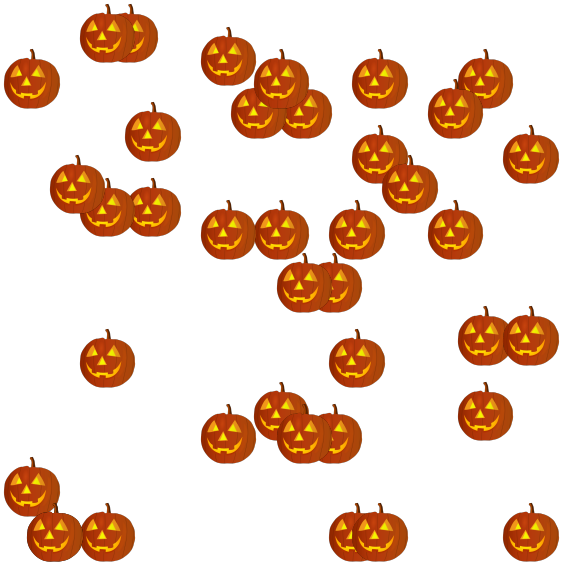

There are ☐ jack-o'-lanterns.

Halloween Counting (J) Answers

Name: _____ Date: _____ Score: _____ /4

Count the number of items in each group, if you dare!

1.

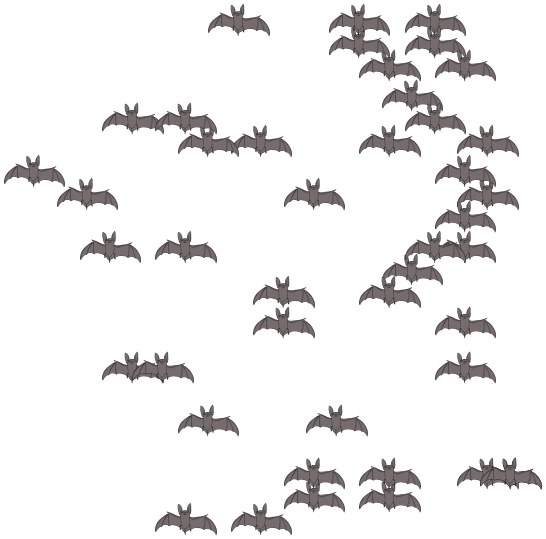

There are 43 bats.

2.

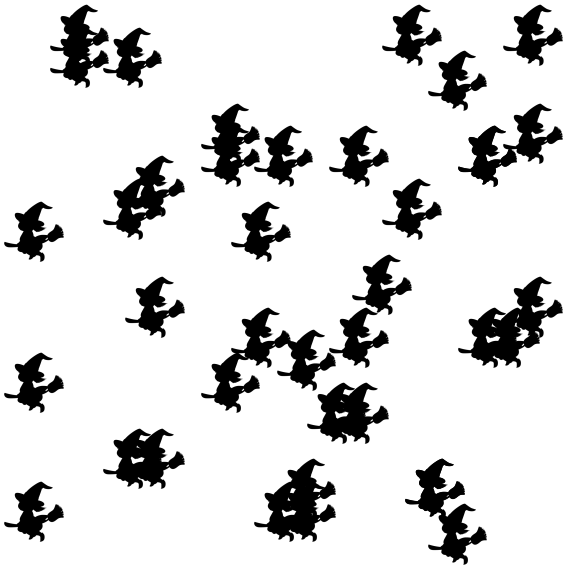

There are 37 witches.

3.

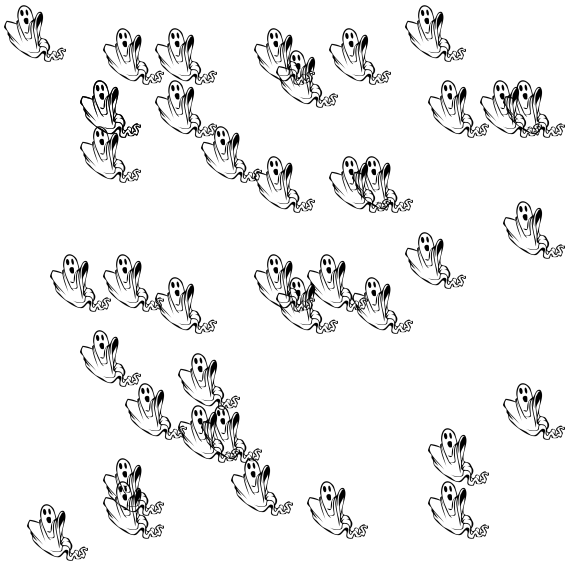

There are 40 ghosts.

4.

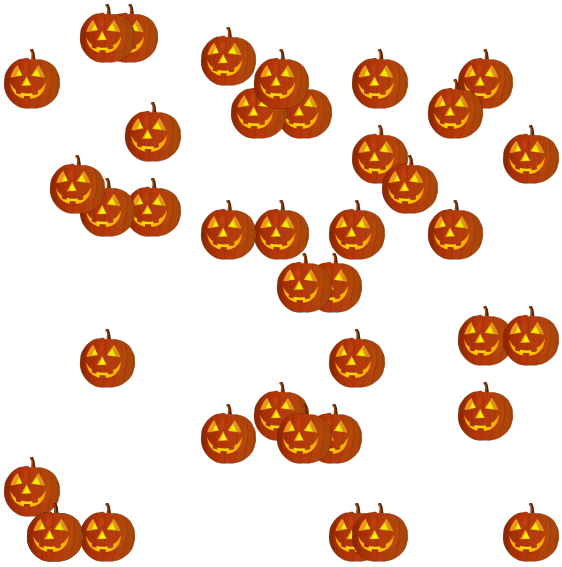

There are 38 jack-o'-lanterns.