Monster Yards (D)

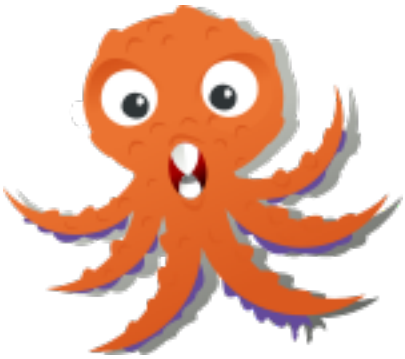

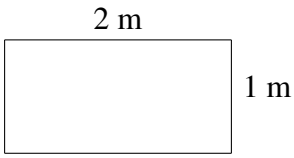

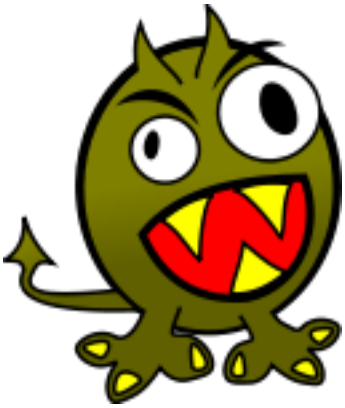

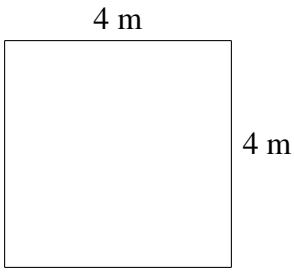

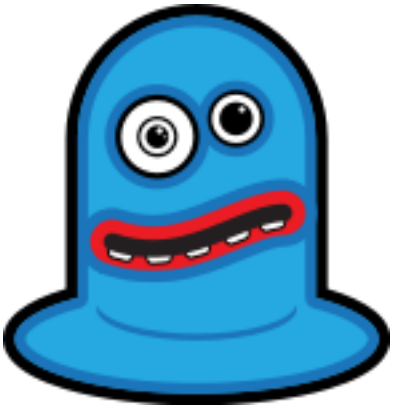

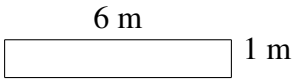

Which monster has the yard with the greatest area? Greatest perimeter?

Monster Yards (D) Answers

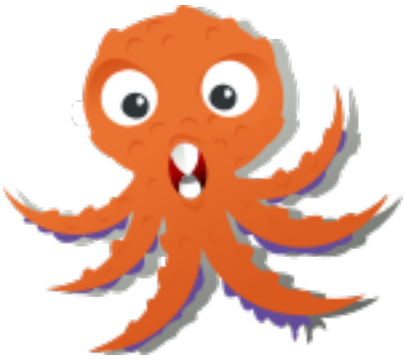

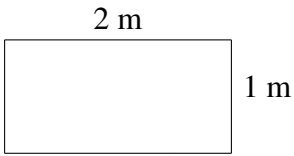

Which monster has the yard with the greatest area? Greatest perimeter?

A = 2 m^2
P = 6 m

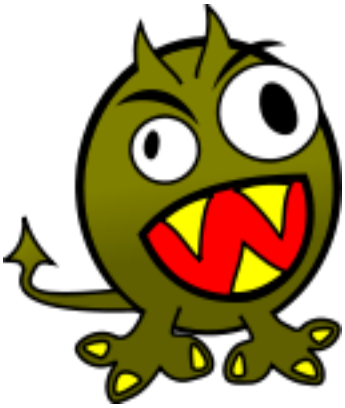

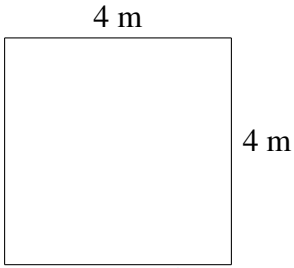

A = 16 m^2
P = 16 m

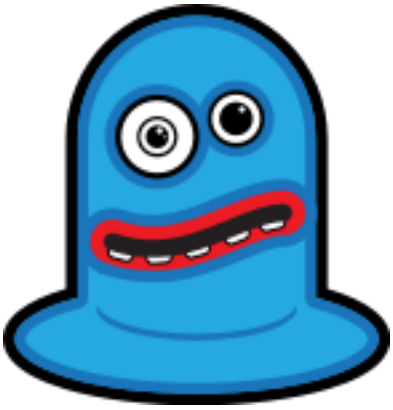

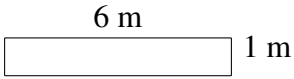

A = 6 m^2
P = 14 m