Monster Yards (I)

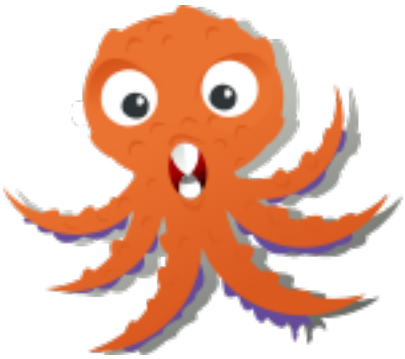

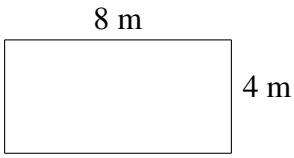

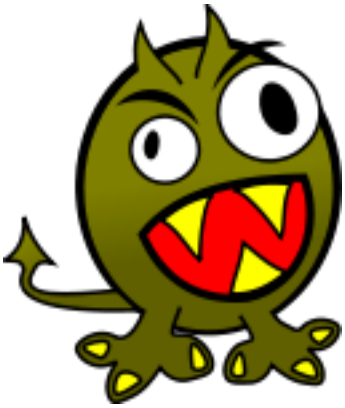

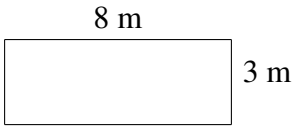

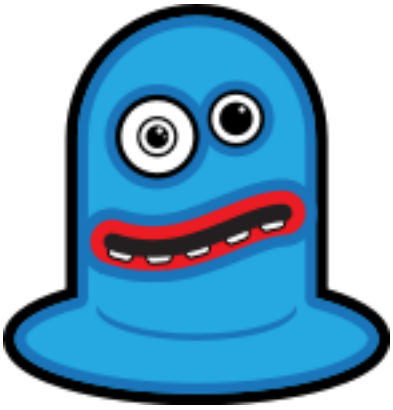

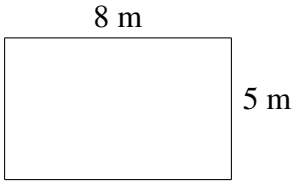

Which monster has the yard with the greatest area? Greatest perimeter?

Monster Yards (I) Answers

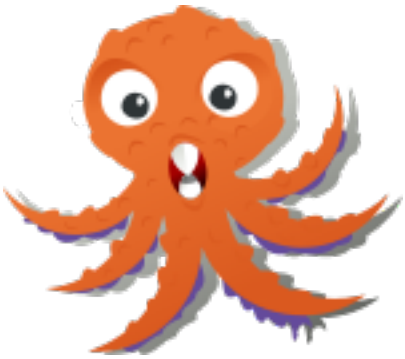

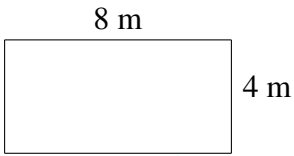

Which monster has the yard with the greatest area? Greatest perimeter?

A = 32 m^2
P = 24 m

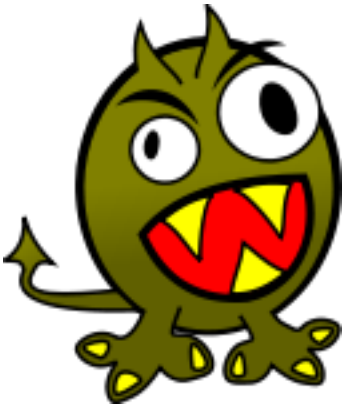

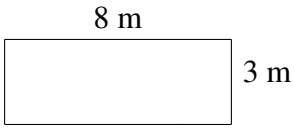

A = 24 m^2
P = 22 m

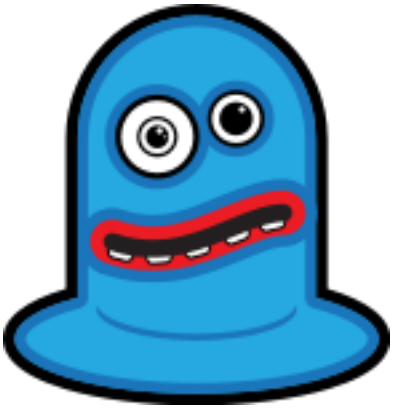

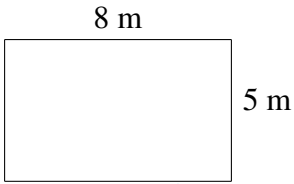

A = 40 m^2
P = 26 m