Monster Yards (A)

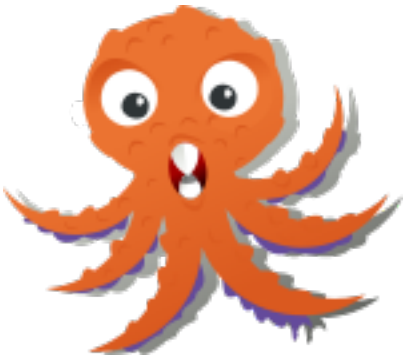

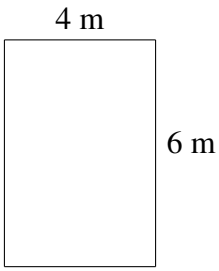

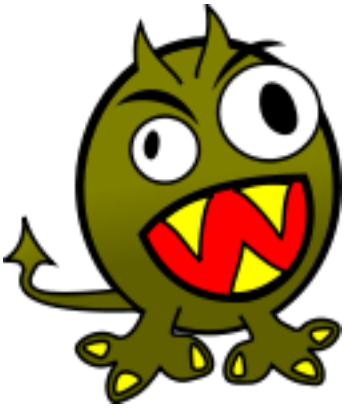

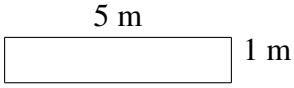

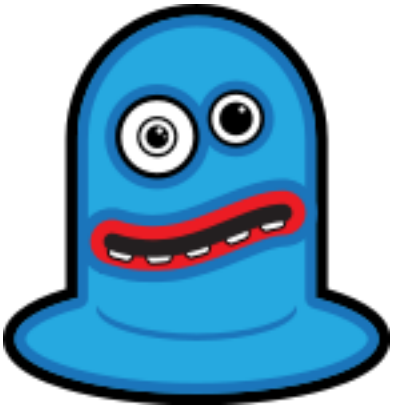

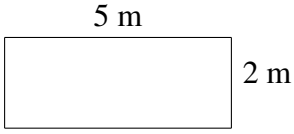

Which monster has the yard with the greatest area? Greatest perimeter?

Monster Yards (A) Answers

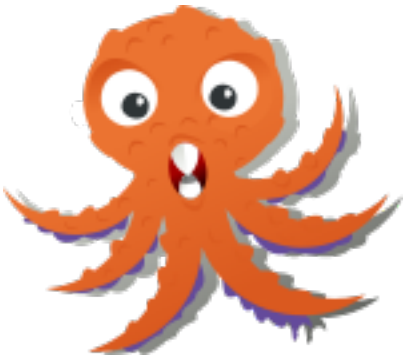

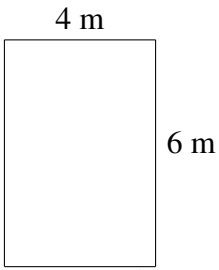

Which monster has the yard with the greatest area? Greatest perimeter?

A = 24 m^2
P = 20 m

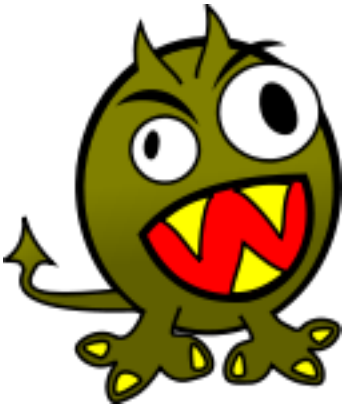

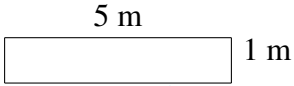

A = 5 m^2
P = 12 m

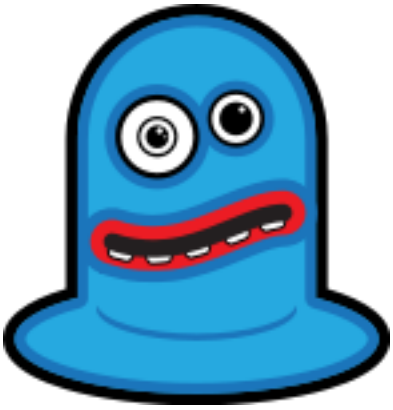

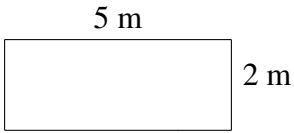

A = 10 m^2
P = 14 m

Monster Yards (B)

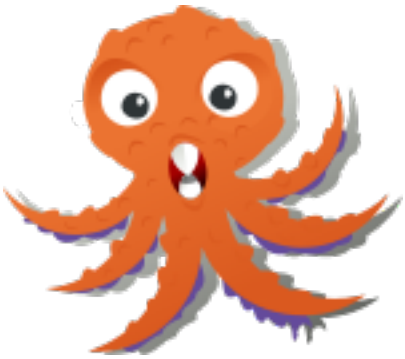

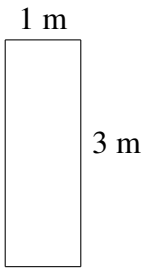

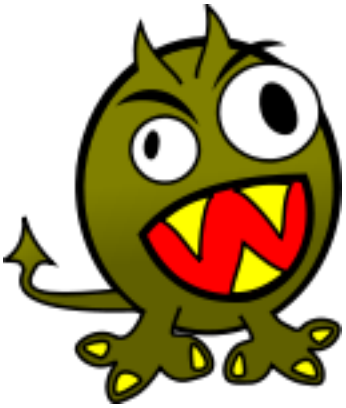

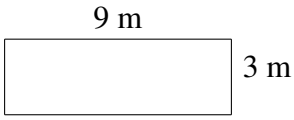

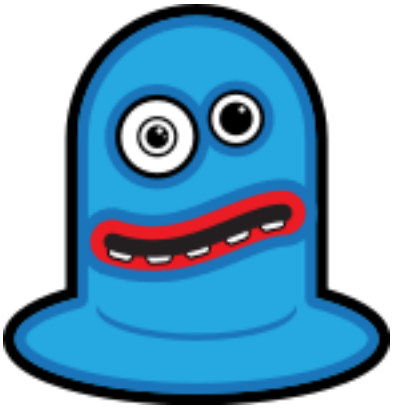

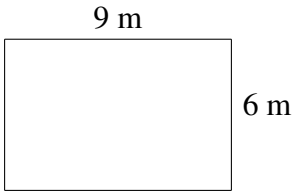

Which monster has the yard with the greatest area? Greatest perimeter?

Monster Yards (B) Answers

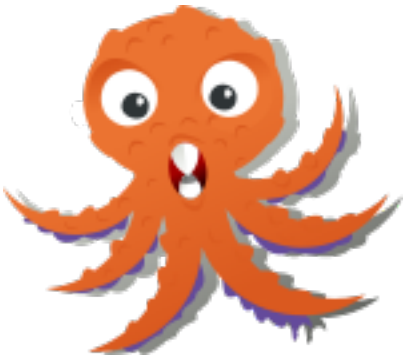

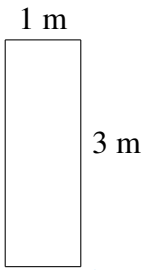

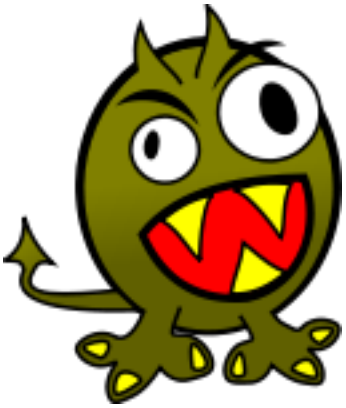

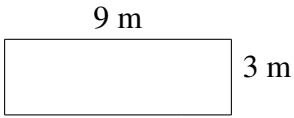

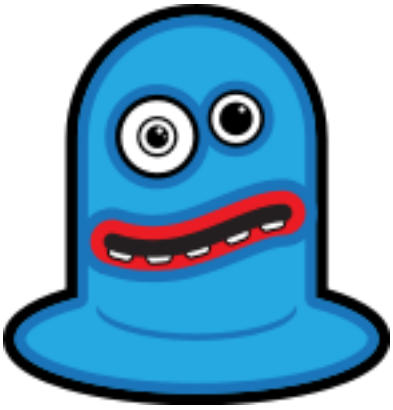

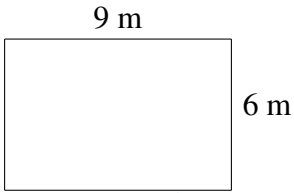

Which monster has the yard with the greatest area? Greatest perimeter?

A = 3 m^2
P = 8 m

A = 27 m^2
P = 24 m

A = 54 m^2
P = 30 m

Monster Yards (C)

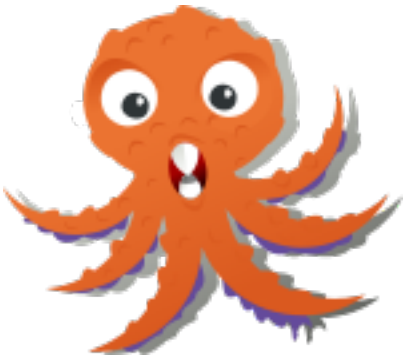

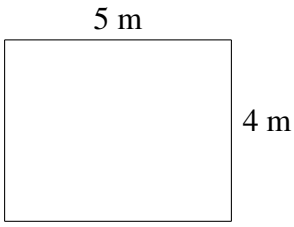

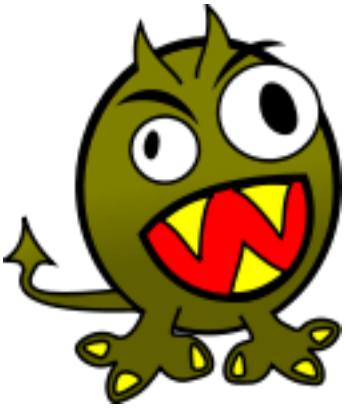

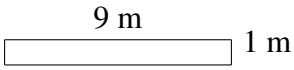

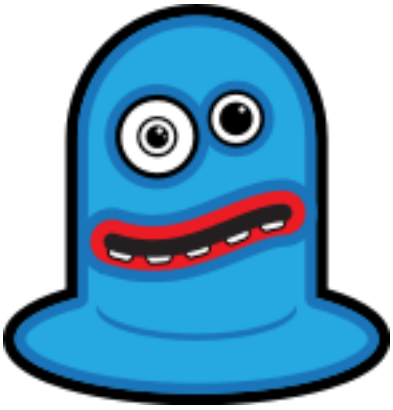

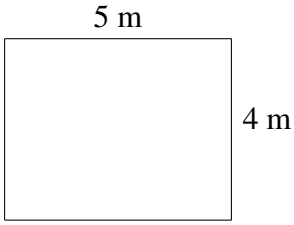

Which monster has the yard with the greatest area? Greatest perimeter?

Monster Yards (C) Answers

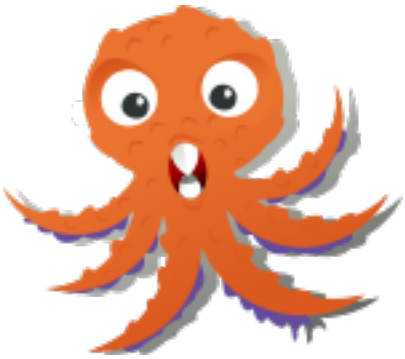

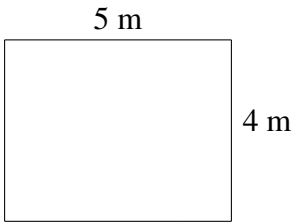

Which monster has the yard with the greatest area? Greatest perimeter?

A = 20 m^2
P = 18 m

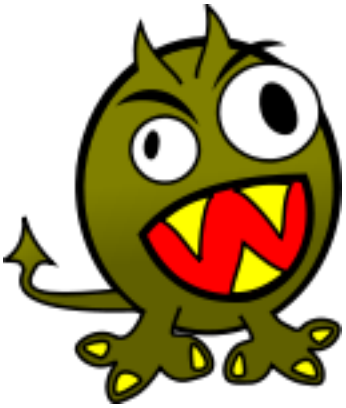

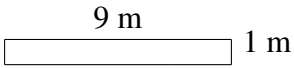

A = 9 m^2
P = 20 m

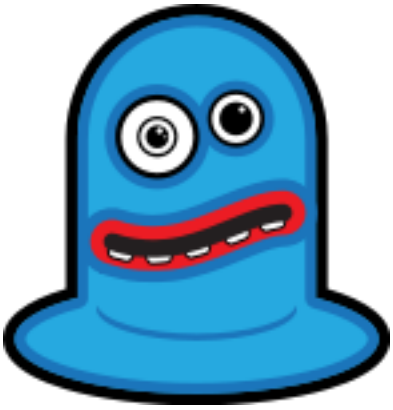

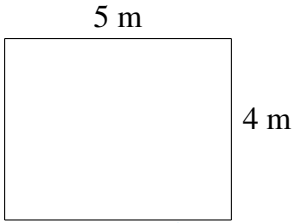

A = 20 m^2
P = 18 m

Monster Yards (D)

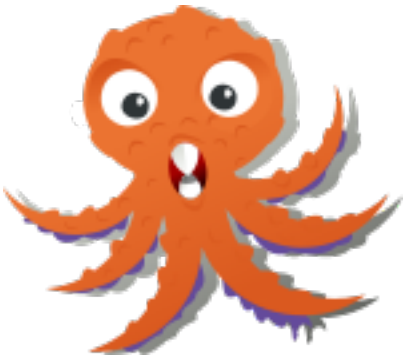

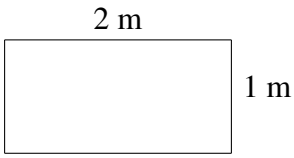

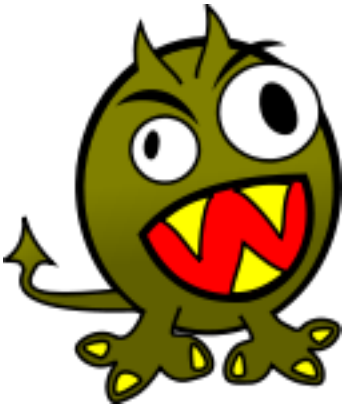

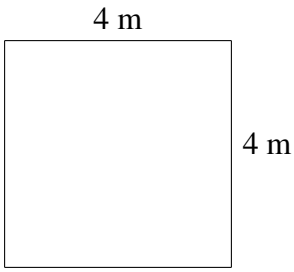

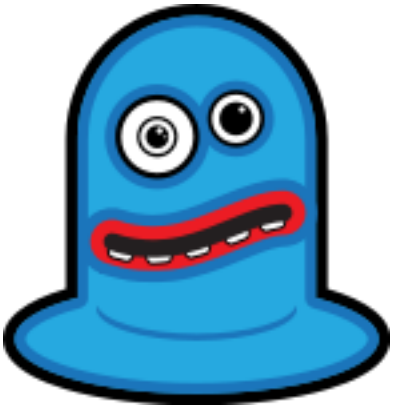

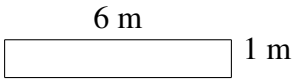

Which monster has the yard with the greatest area? Greatest perimeter?

Monster Yards (D) Answers

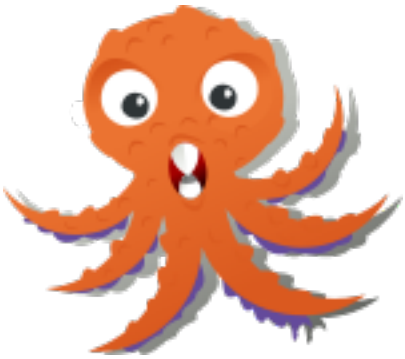

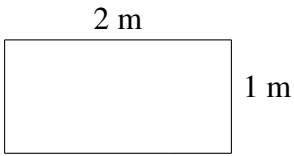

Which monster has the yard with the greatest area? Greatest perimeter?

A = 2 m^2
P = 6 m

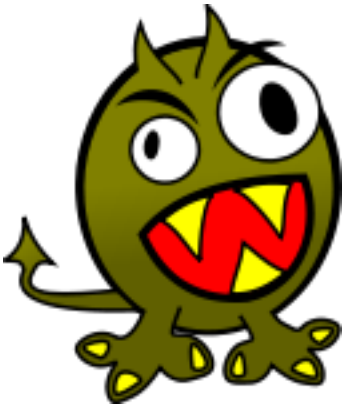

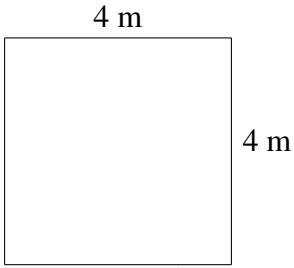

A = 16 m^2
P = 16 m

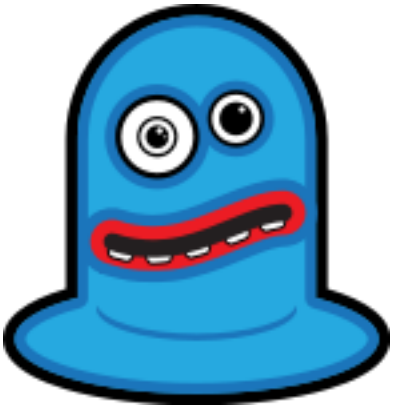

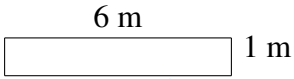

A = 6 m^2
P = 14 m

Monster Yards (E)

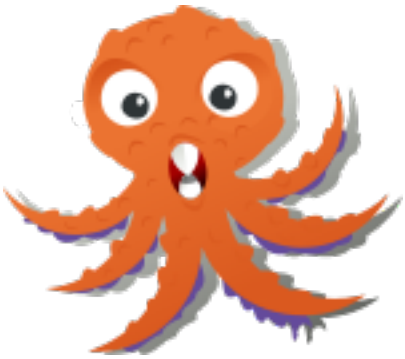

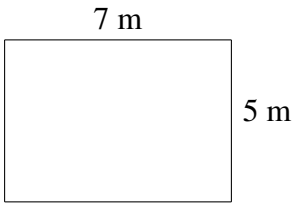

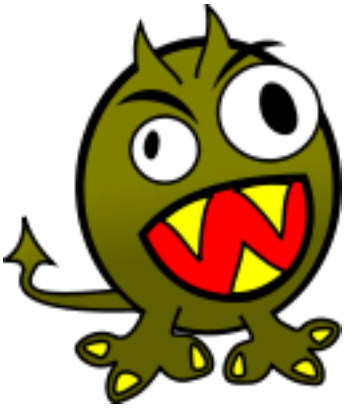

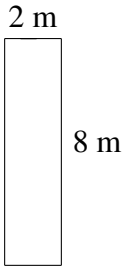

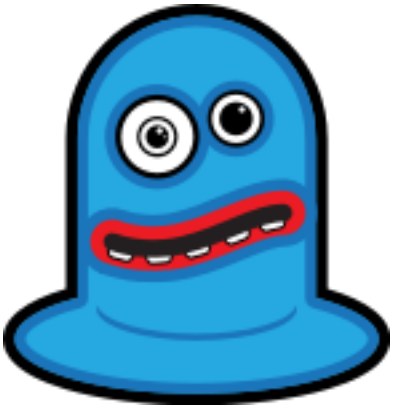

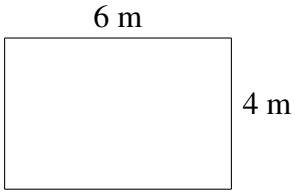

Which monster has the yard with the greatest area? Greatest perimeter?

Monster Yards (E) Answers

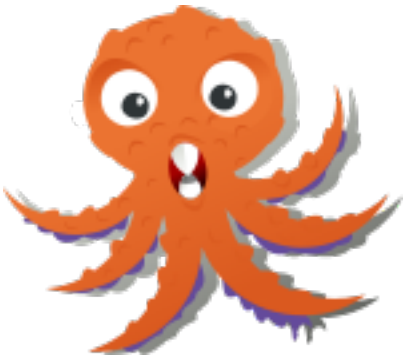

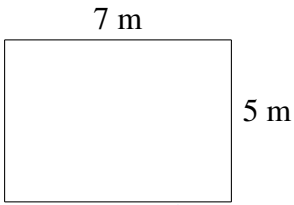

Which monster has the yard with the greatest area? Greatest perimeter?

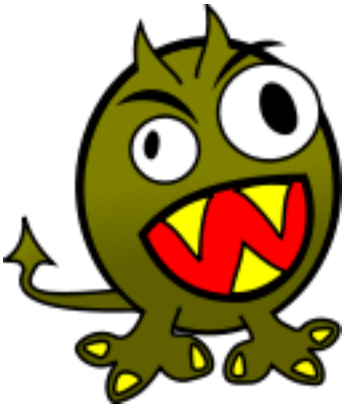

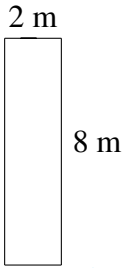

A = 35 m^2
P = 24 m

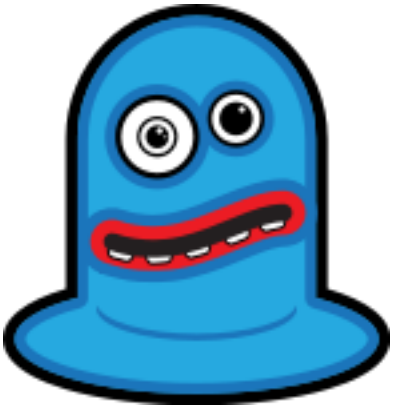

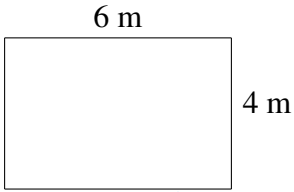

A = 16 m^2
P = 20 m

A = 24 m^2
P = 20 m

Monster Yards (F)

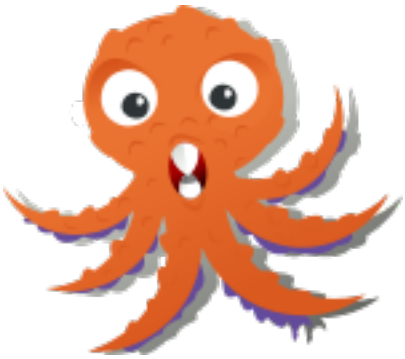

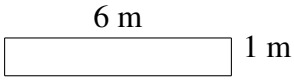

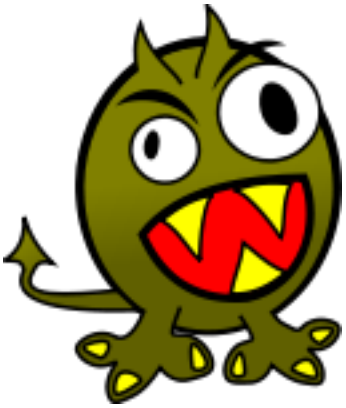

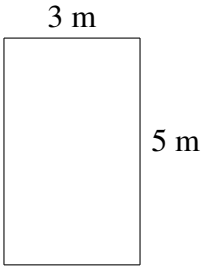

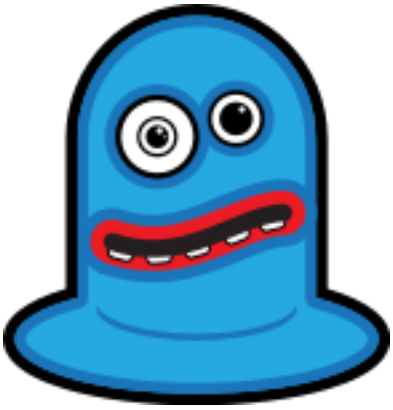

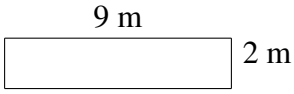

Which monster has the yard with the greatest area? Greatest perimeter?

Monster Yards (F) Answers

Which monster has the yard with the greatest area? Greatest perimeter?

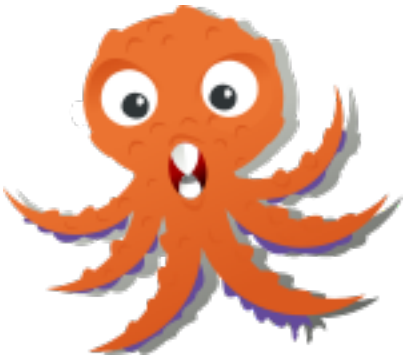

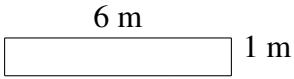

A = 6 m^2
P = 14 m

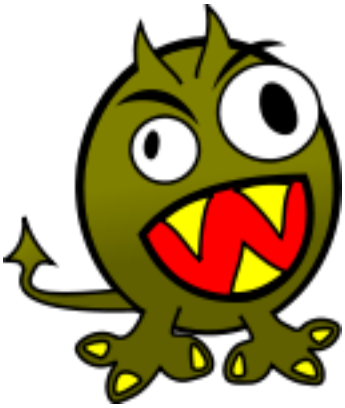

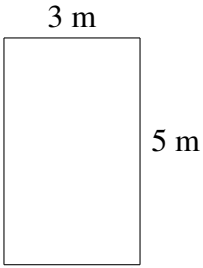

A = 15 m^2
P = 16 m

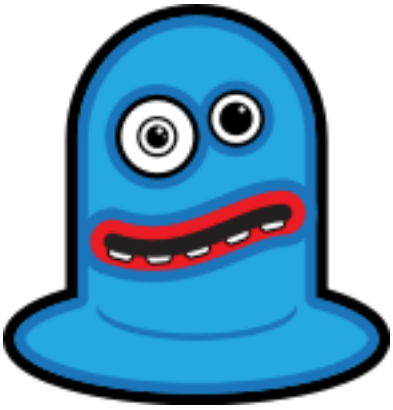

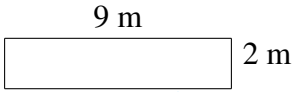

A = 18 m^2
P = 22 m

Monster Yards (G)

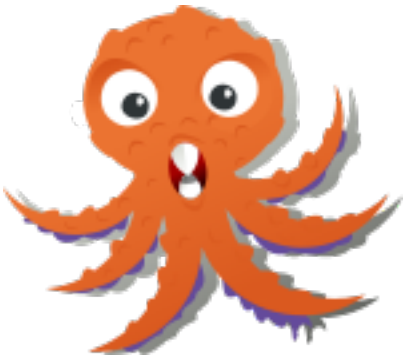

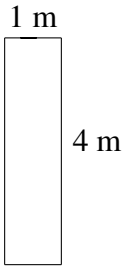

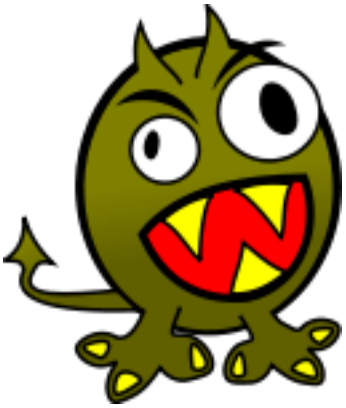

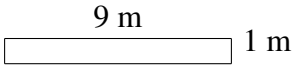

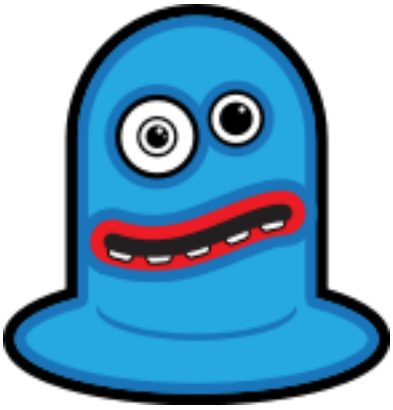

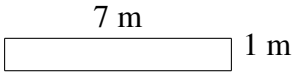

Which monster has the yard with the greatest area? Greatest perimeter?

Monster Yards (G) Answers

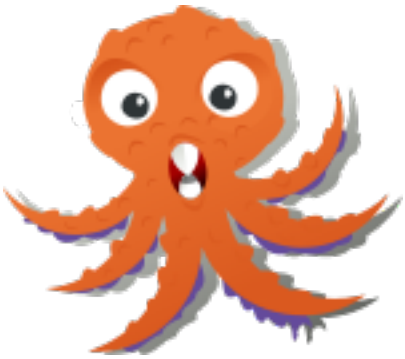

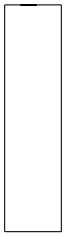

Which monster has the yard with the greatest area? Greatest perimeter?

A = 4 m^2
P = 10 m

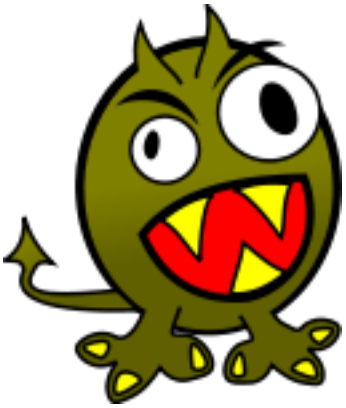

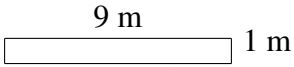

A = 9 m^2
P = 20 m

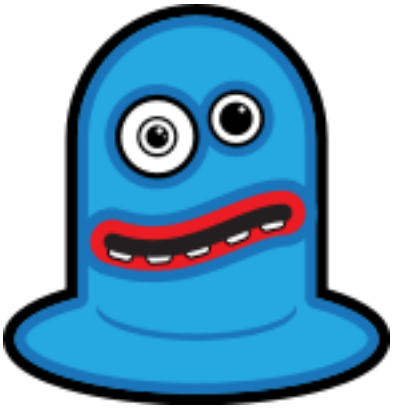

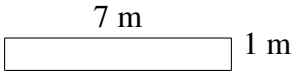

A = 7 m^2
P = 16 m

Monster Yards (H)

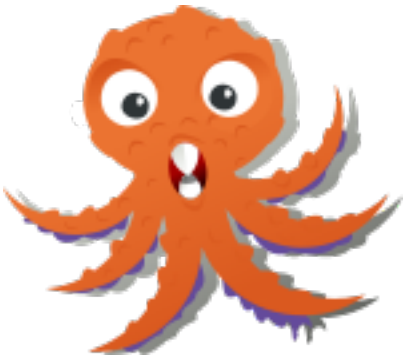

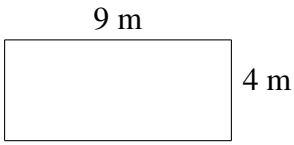

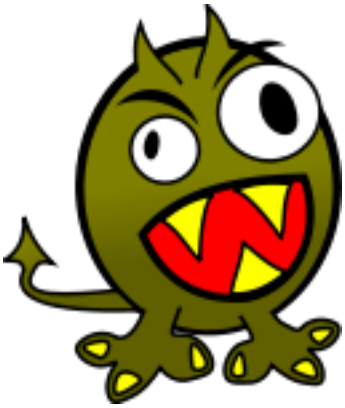

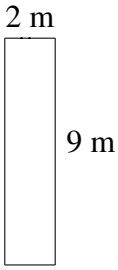

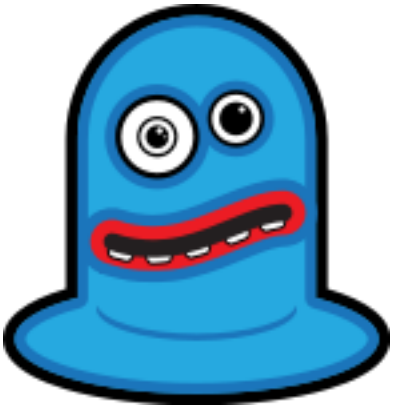

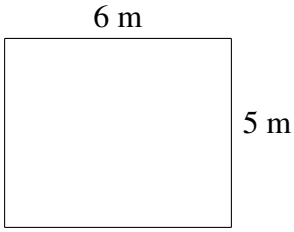

Which monster has the yard with the greatest area? Greatest perimeter?

Monster Yards (H) Answers

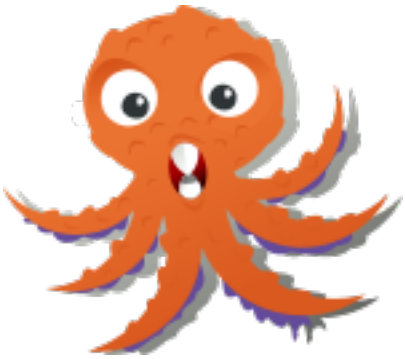

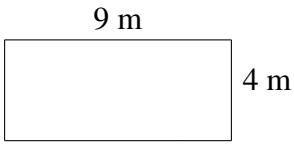

Which monster has the yard with the greatest area? Greatest perimeter?

A = 36 m^2
P = 26 m

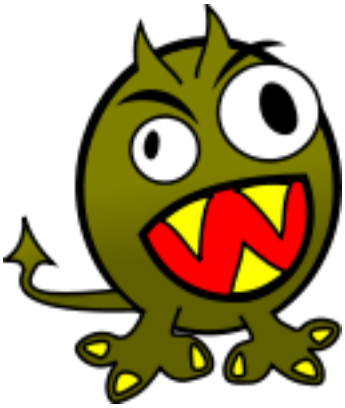

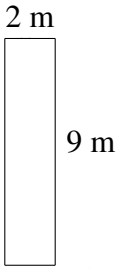

A = 18 m^2
P = 22 m

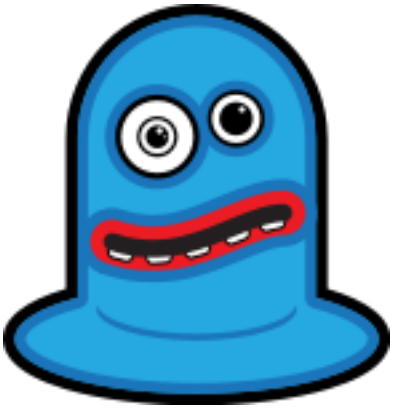

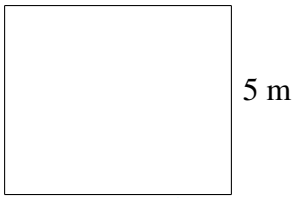

A = 30 m^2
P = 22 m

Monster Yards (I)

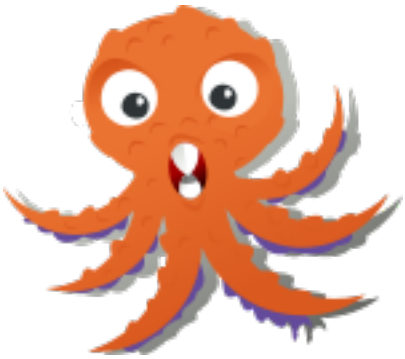

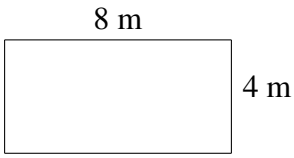

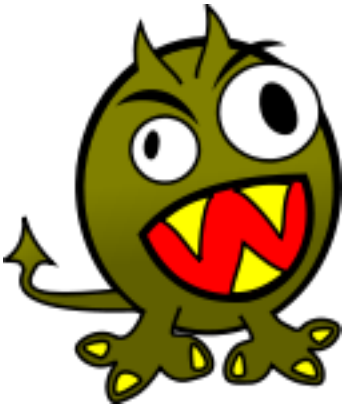

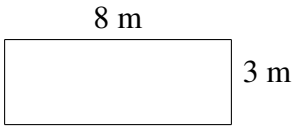

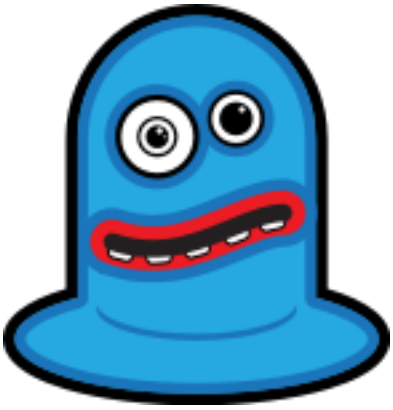

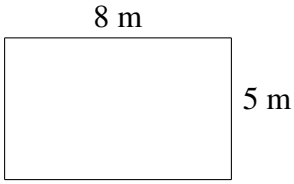

Which monster has the yard with the greatest area? Greatest perimeter?

Monster Yards (I) Answers

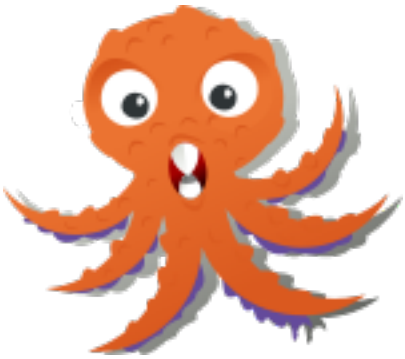

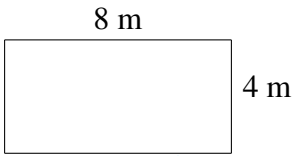

Which monster has the yard with the greatest area? Greatest perimeter?

A = 32 m^2
P = 24 m

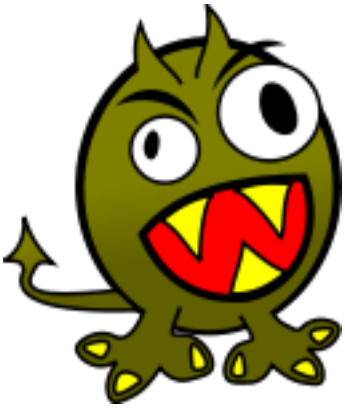

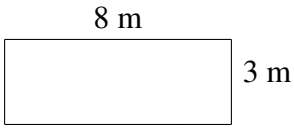

A = 24 m^2
P = 22 m

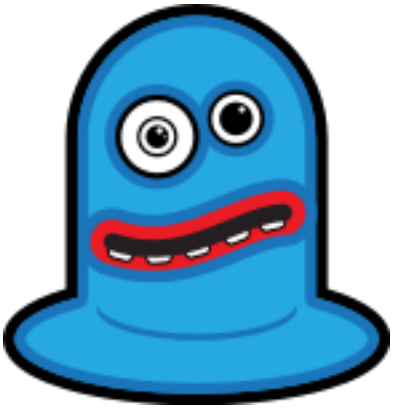

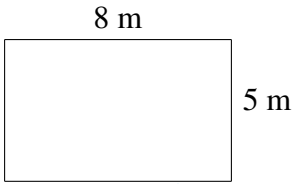

A = 40 m^2
P = 26 m

Monster Yards (J)

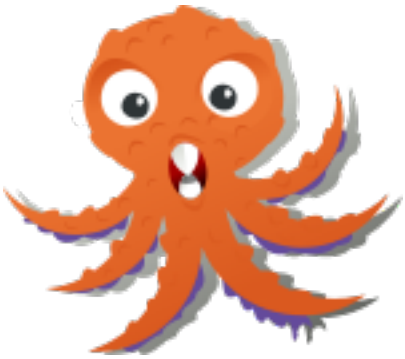

Which monster has the yard with the greatest area? Greatest perimeter?

3 m

1 m

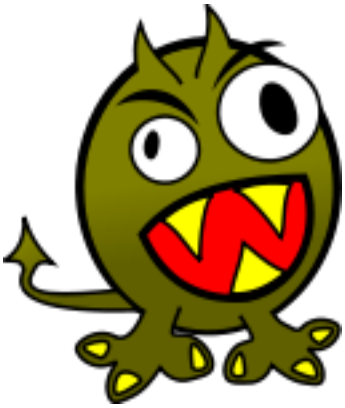

2 m

1 m

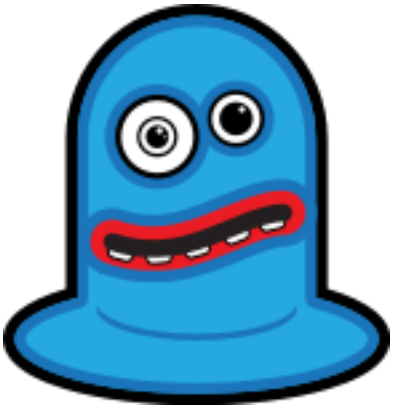

6 m

1 m

Monster Yards (J) Answers

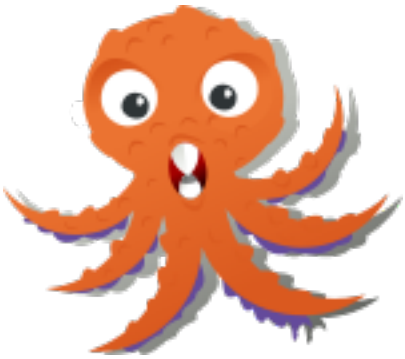

Which monster has the yard with the greatest area? Greatest perimeter?

3 m

1 m

A = 3 m^2

P = 8 m

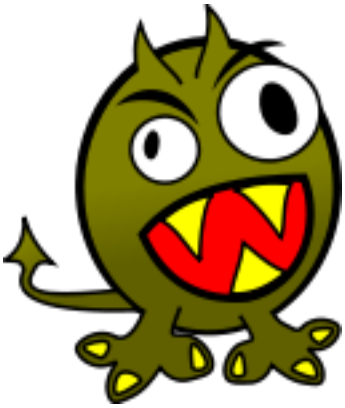

2 m

1 m

A = 2 m^2

P = 6 m

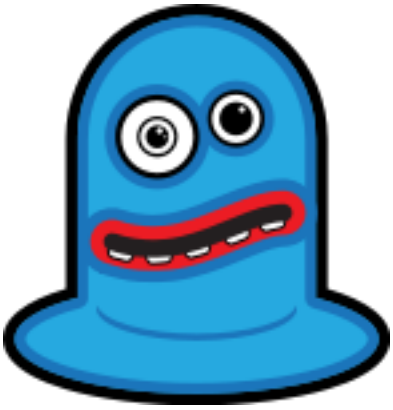

6 m

1 m

A = 6 m^2

P = 14 m