Area of Rectangles (A)

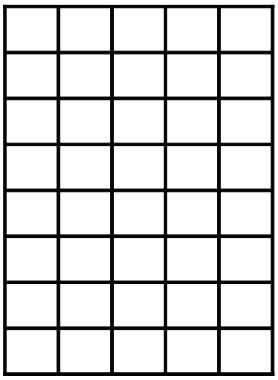

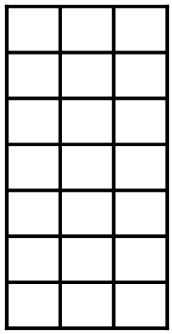

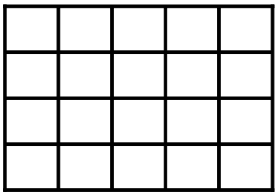

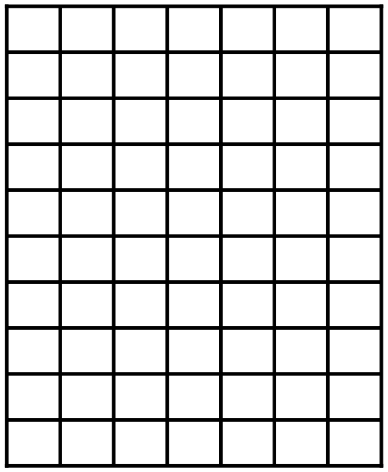

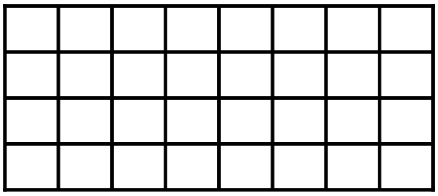

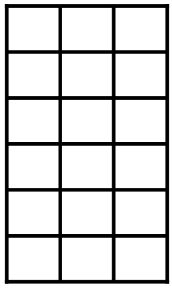

Instructions: Find the area of each rectangle in units².

Area of Rectangles (A) Answers

Instructions: Find the area of each rectangle in units².

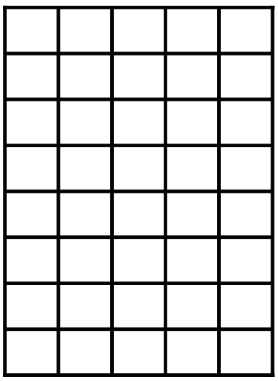

40 units²

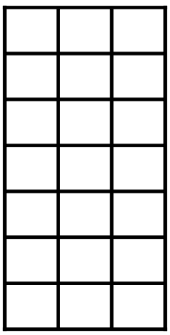

21 units²

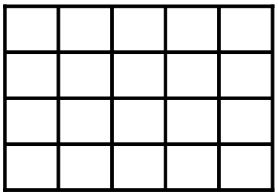

20 units²

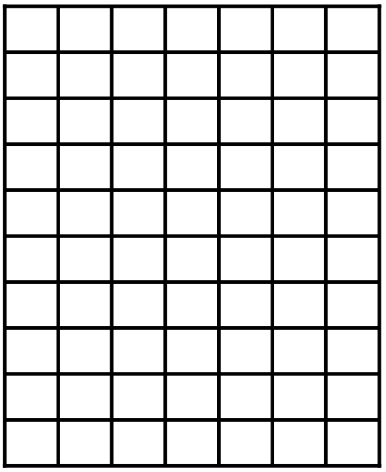

70 units²

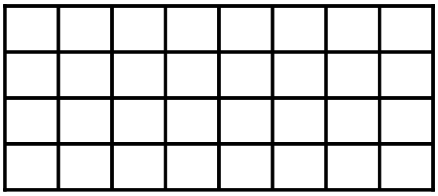

32 units²

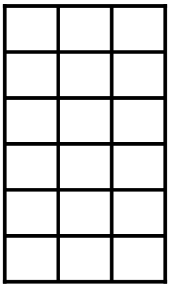

18 units²