Area of Rectangles (C)

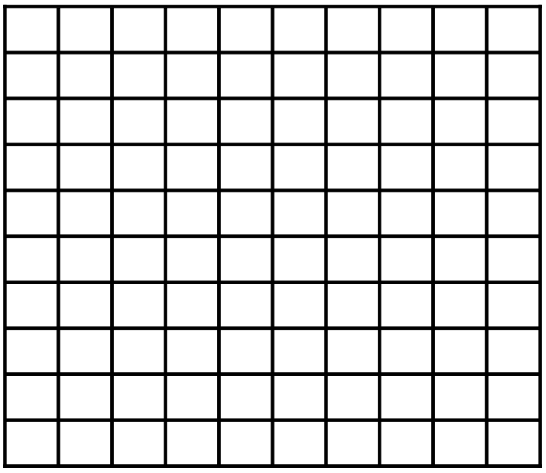

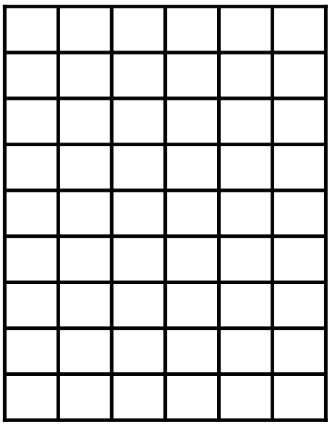

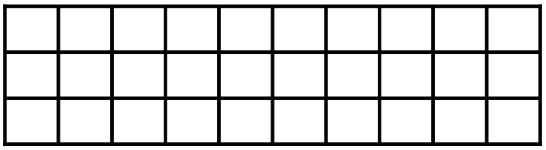

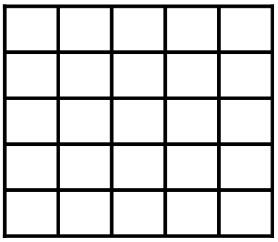

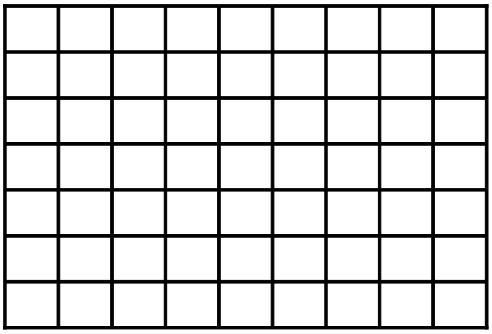

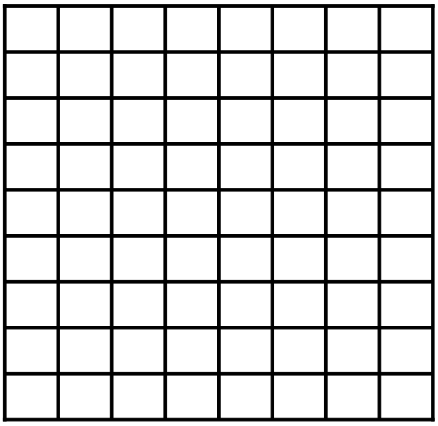

Instructions: Find the area of each rectangle in units².

Area of Rectangles (C) Answers

Instructions: Find the area of each rectangle in units².

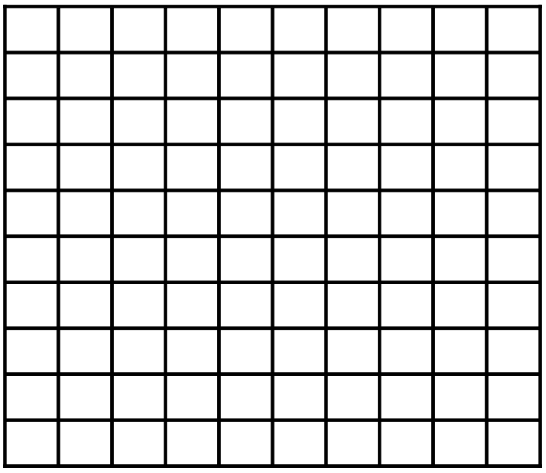

100 units²

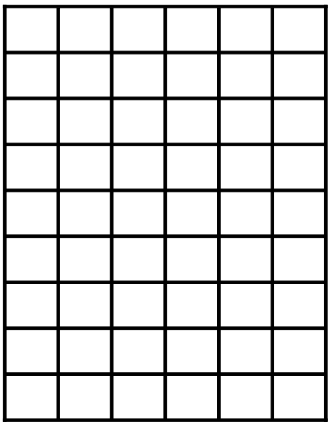

54 units²

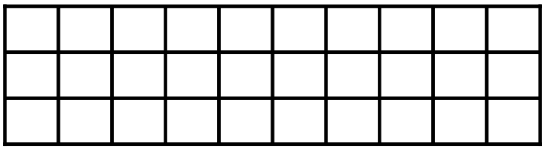

30 units²

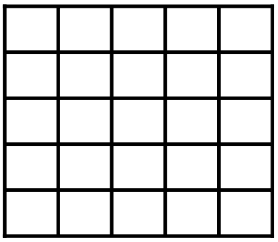

25 units²

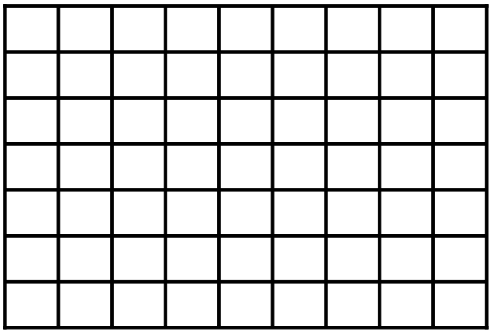

63 units²

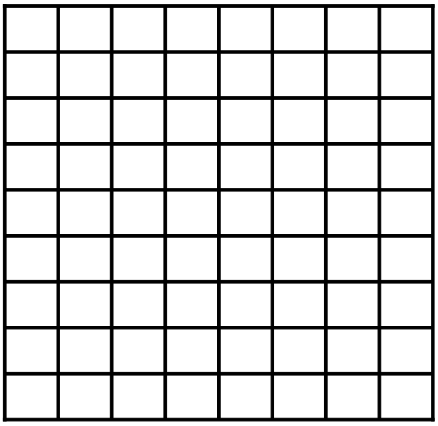

72 units²