Area of Rectangles (E)

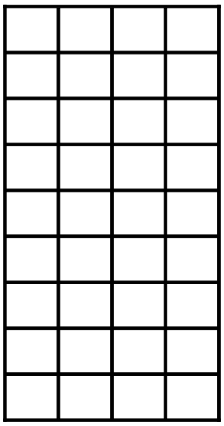

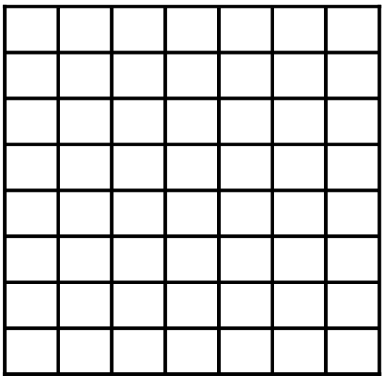

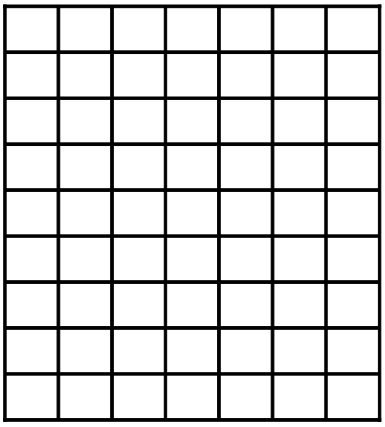

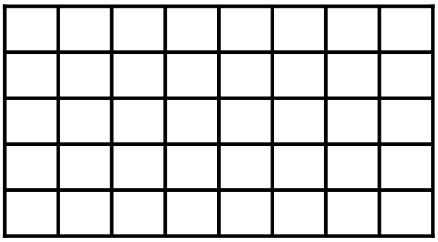

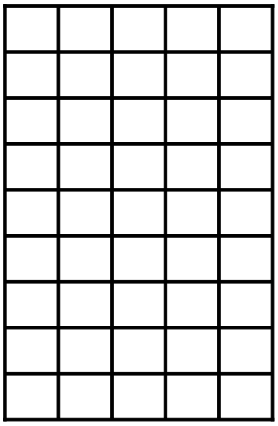

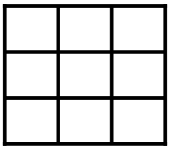

Instructions: Find the area of each rectangle in units².

Area of Rectangles (E) Answers

Instructions: Find the area of each rectangle in units².

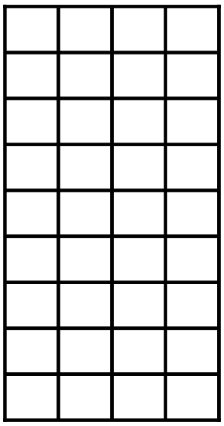

36 units²

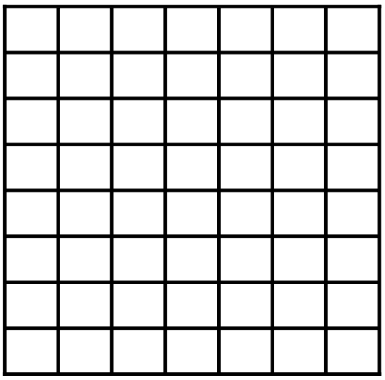

56 units²

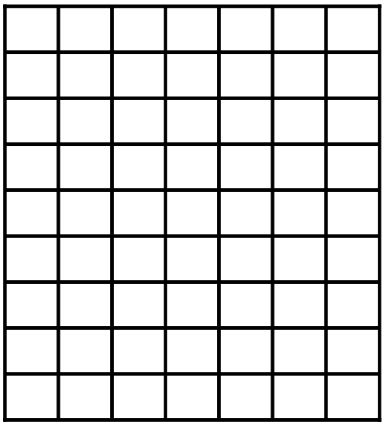

63 units²

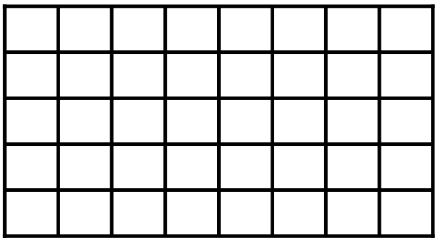

40 units²

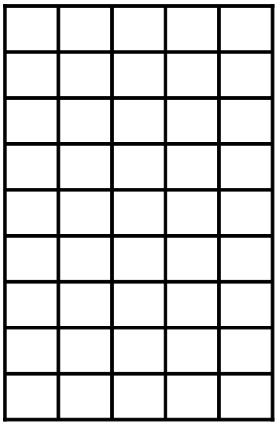

45 units²

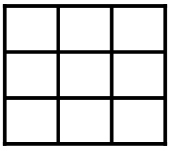

9 units²