Area of Rectangles (G)

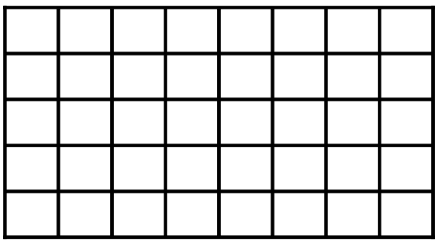

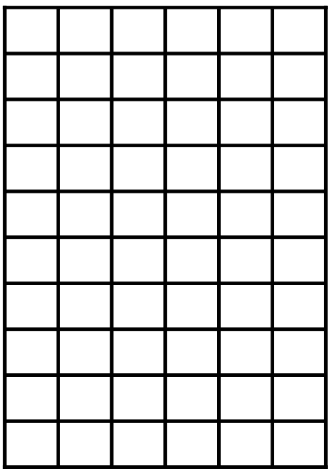

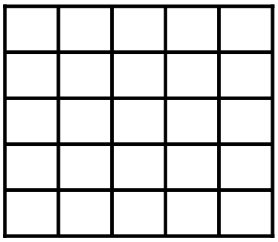

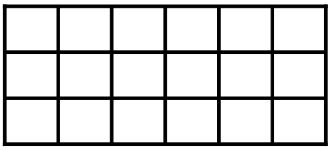

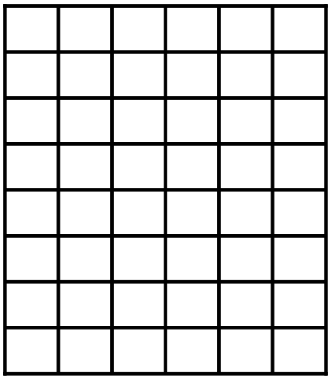

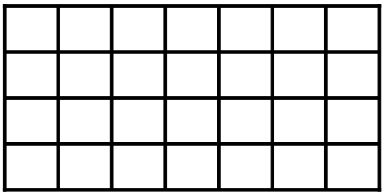

Instructions: Find the area of each rectangle in units².

Area of Rectangles (G) Answers

Instructions: Find the area of each rectangle in units².

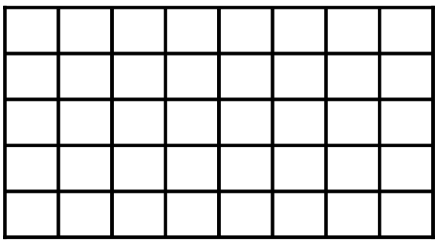

40 units²

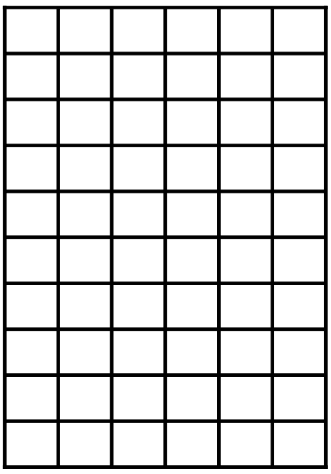

60 units²

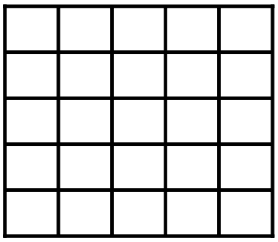

25 units²

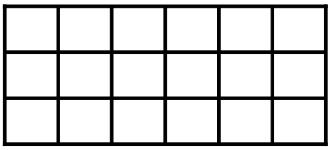

18 units²

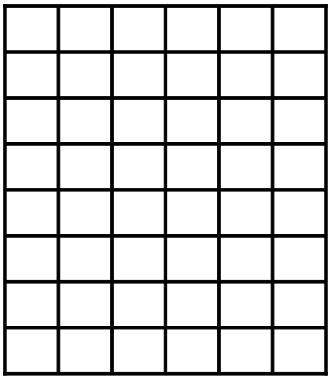

48 units²

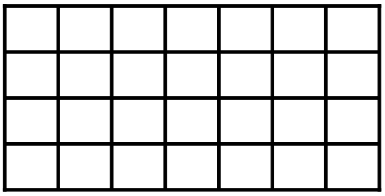

28 units²