Area of Rectangles (I)

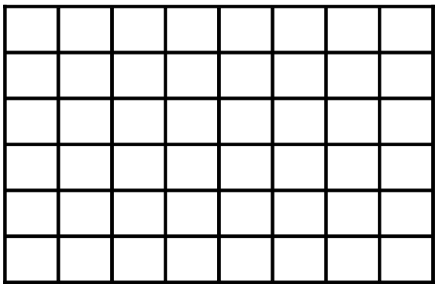

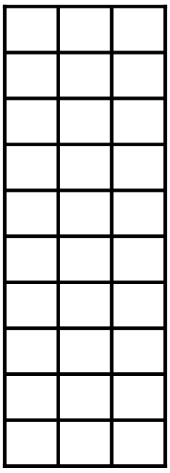

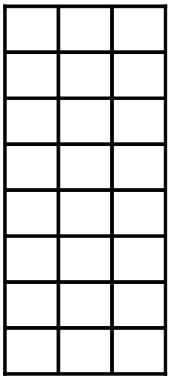

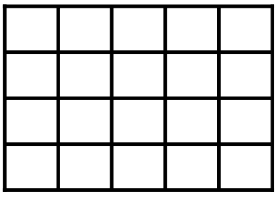

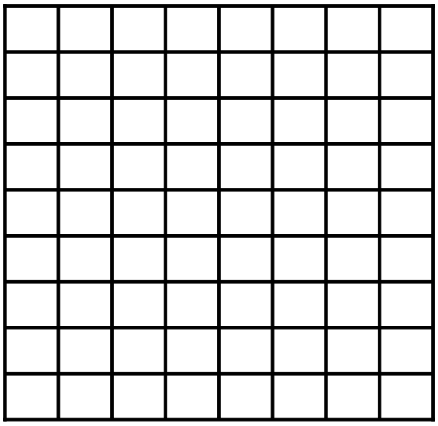

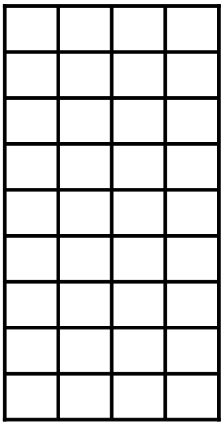

Instructions: Find the area of each rectangle in units².

Area of Rectangles (I) Answers

Instructions: Find the area of each rectangle in units².

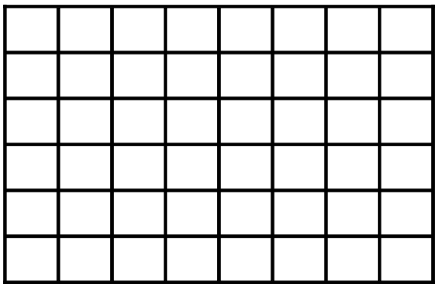

48 units²

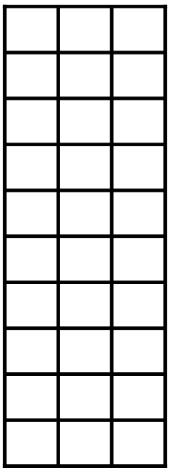

30 units²

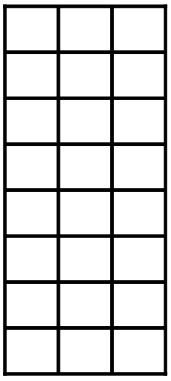

24 units²

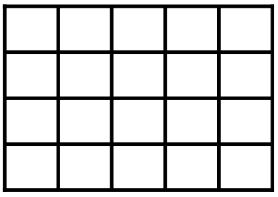

20 units²

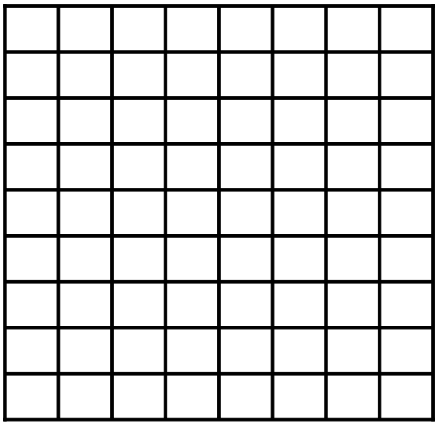

72 units²

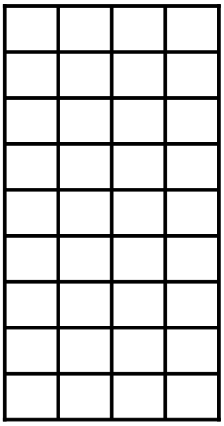

36 units²