Area of Rectangles (J)

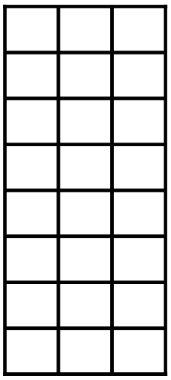

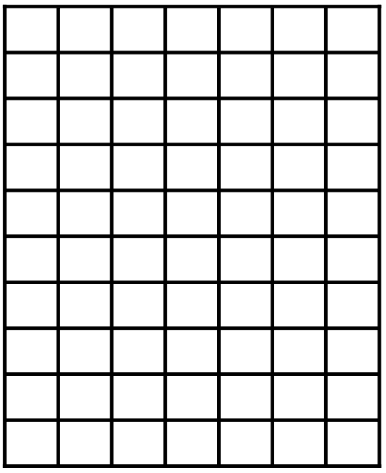

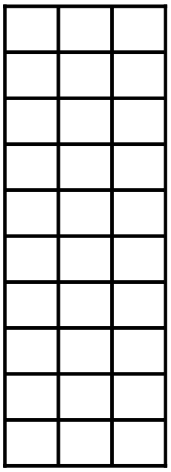

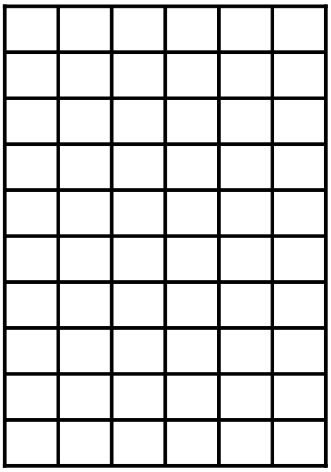

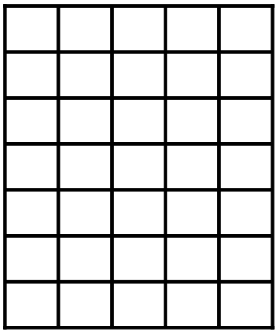

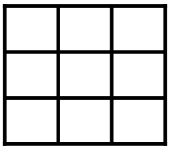

Instructions: Find the area of each rectangle in units².

Area of Rectangles (J) Answers

Instructions: Find the area of each rectangle in units².

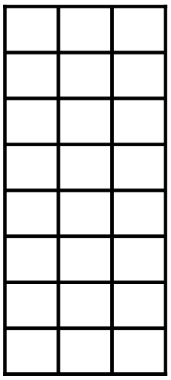

24 units²

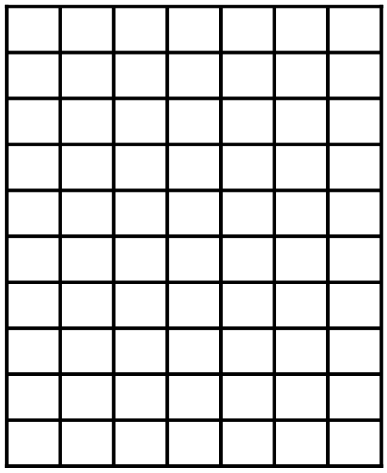

70 units²

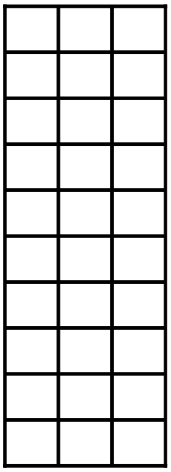

30 units²

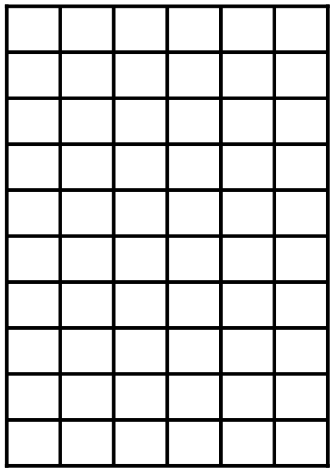

60 units²

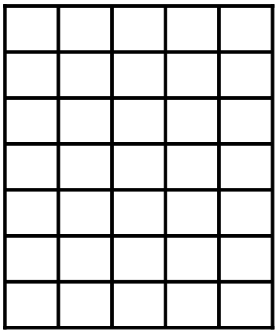

35 units²

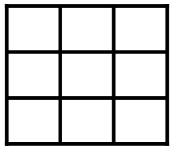

9 units²