Area of Rectangles (A)

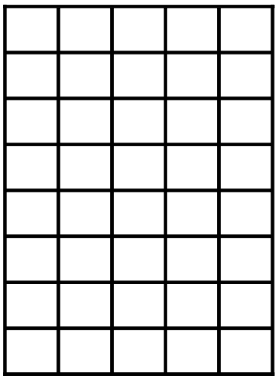

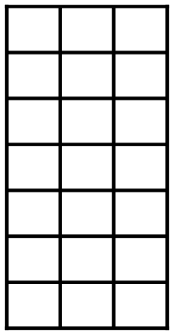

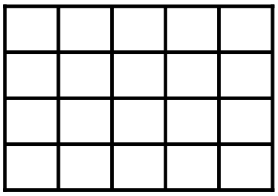

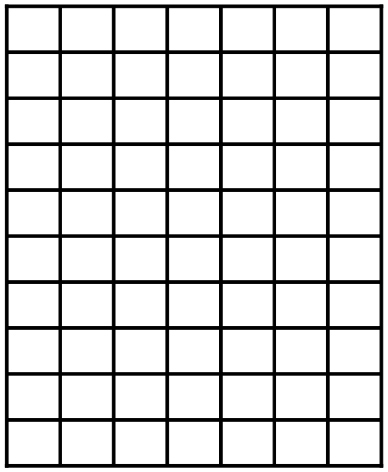

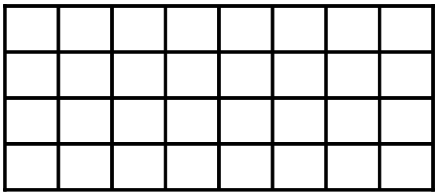

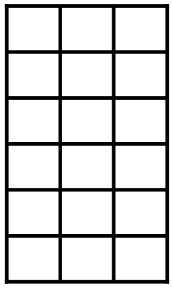

Instructions: Find the area of each rectangle in units².

Area of Rectangles (A) Answers

Instructions: Find the area of each rectangle in units².

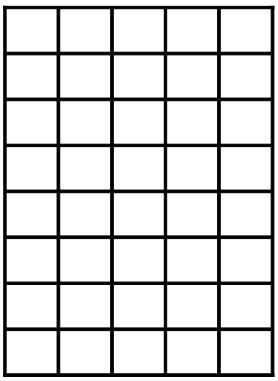

40 units²

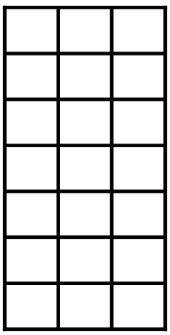

21 units²

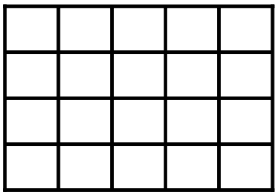

20 units²

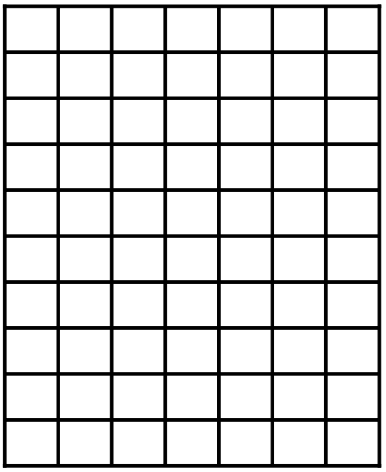

70 units²

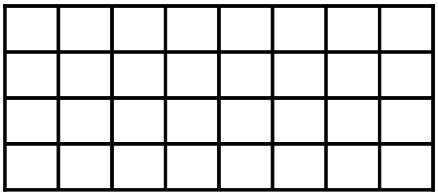

32 units²

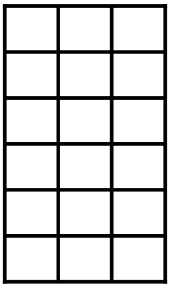

18 units²

Area of Rectangles (B)

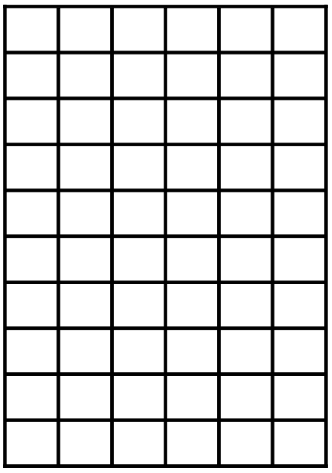

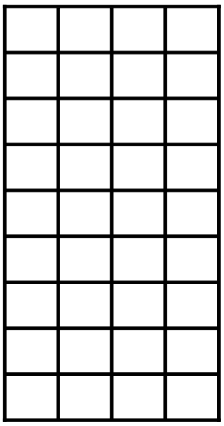

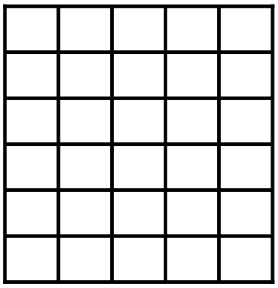

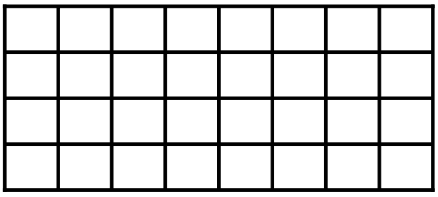

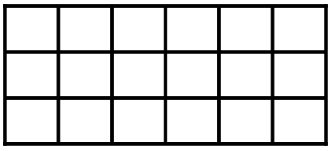

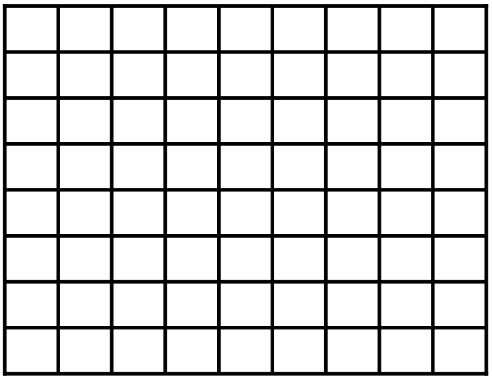

Instructions: Find the area of each rectangle in units².

Area of Rectangles (B) Answers

Instructions: Find the area of each rectangle in units².

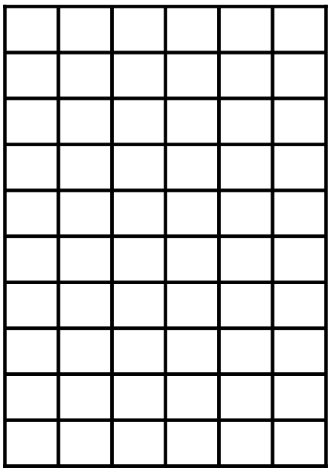

60 units²

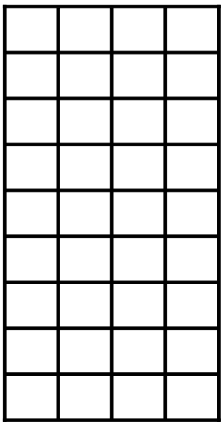

36 units²

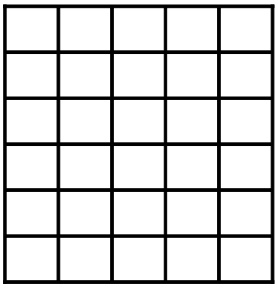

30 units²

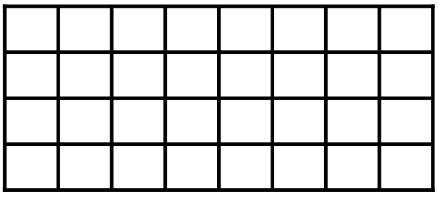

32 units²

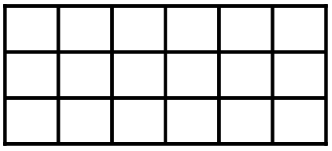

18 units²

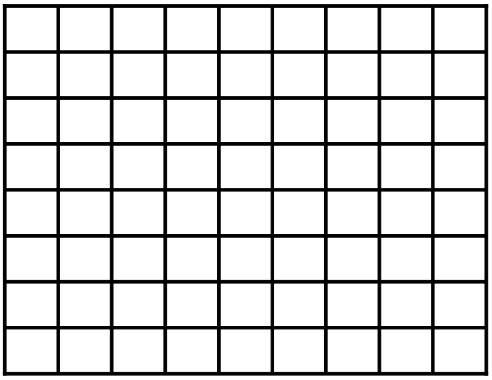

72 units²

Area of Rectangles (C)

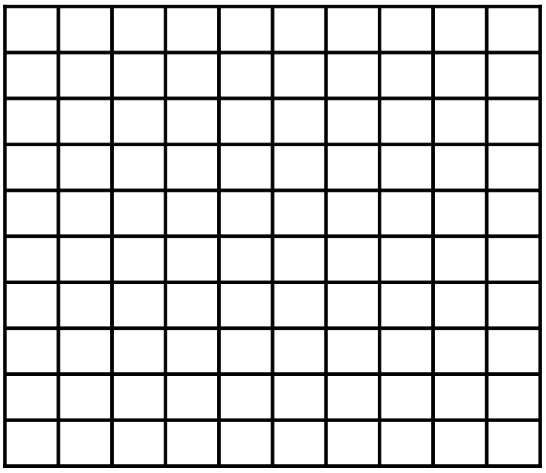

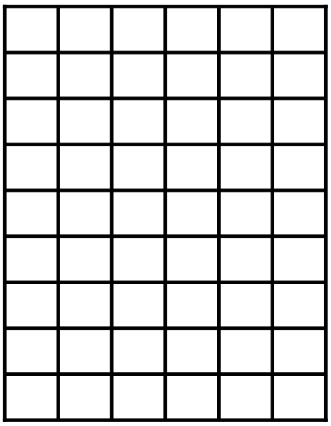

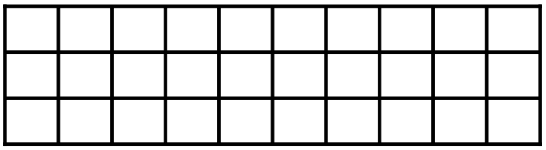

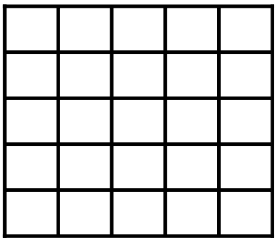

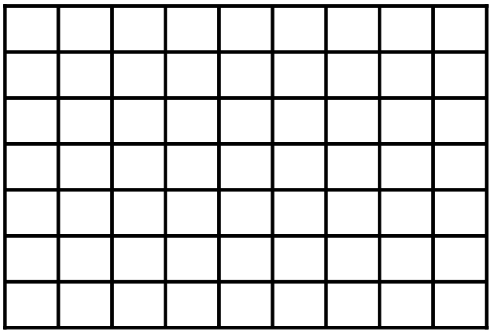

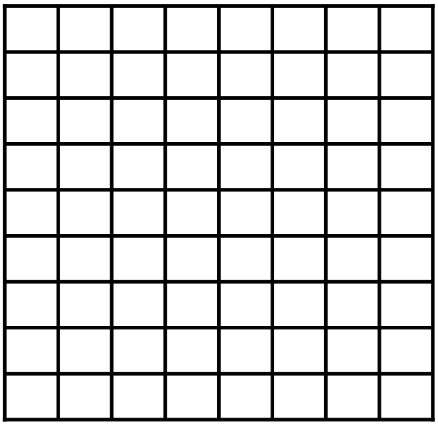

Instructions: Find the area of each rectangle in units².

Area of Rectangles (C) Answers

Instructions: Find the area of each rectangle in units².

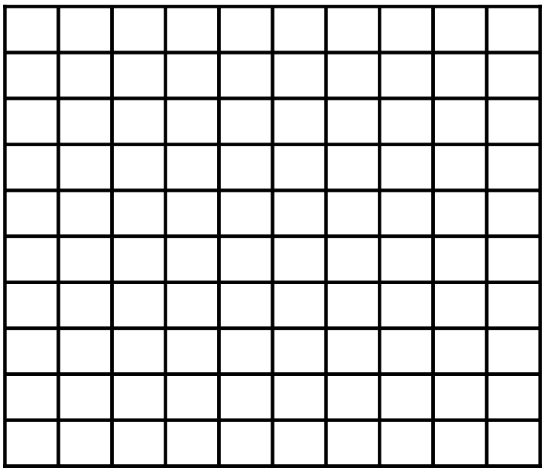

100 units²

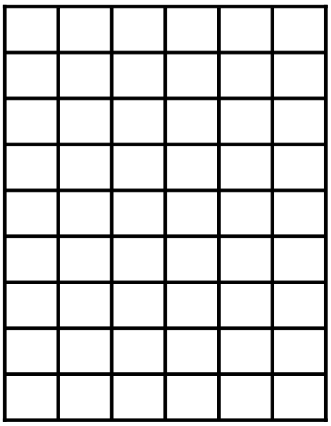

54 units²

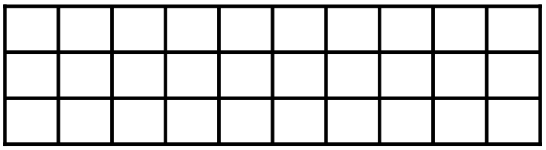

30 units²

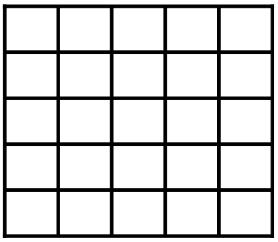

25 units²

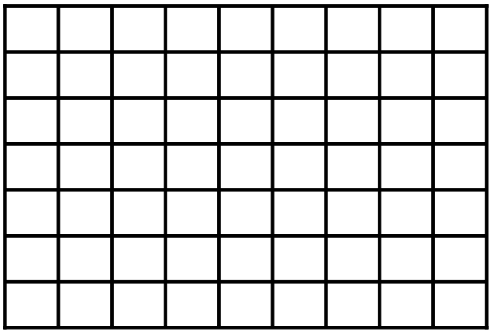

63 units²

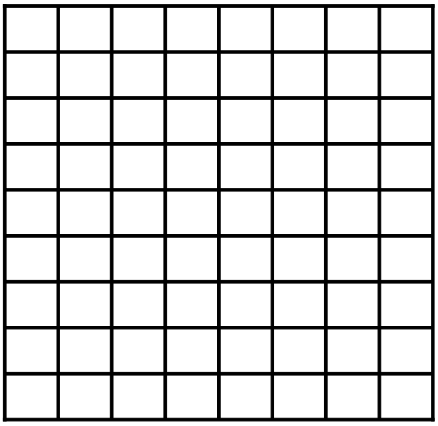

72 units²

Area of Rectangles (D)

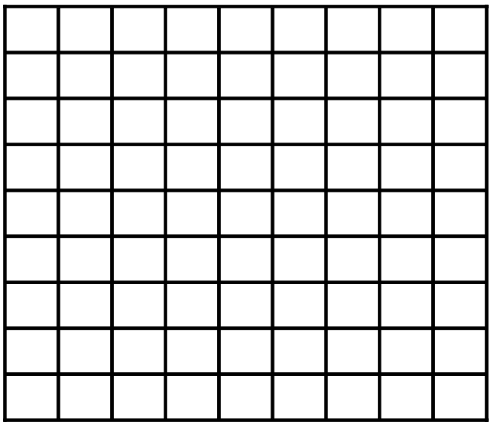

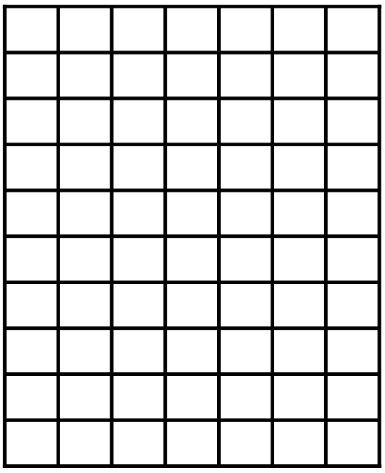

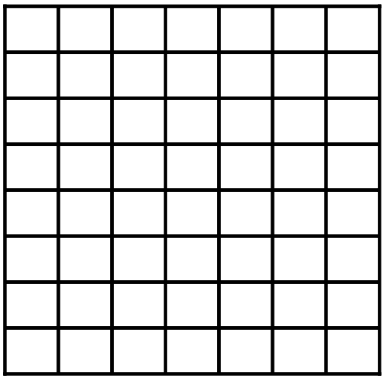

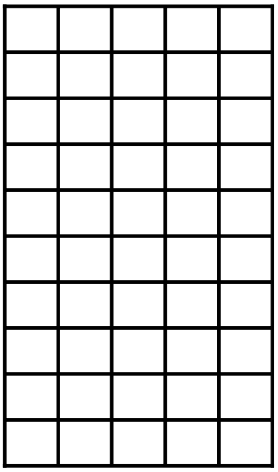

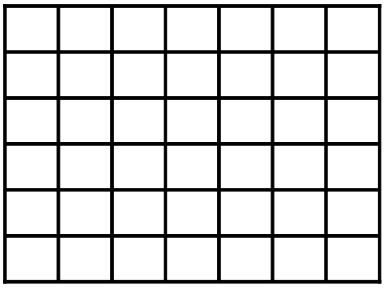

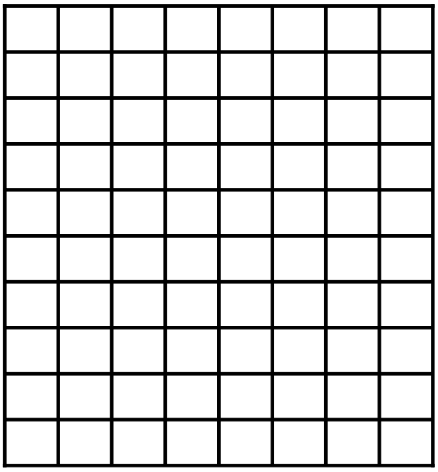

Instructions: Find the area of each rectangle in units².

Area of Rectangles (D) Answers

Instructions: Find the area of each rectangle in units².

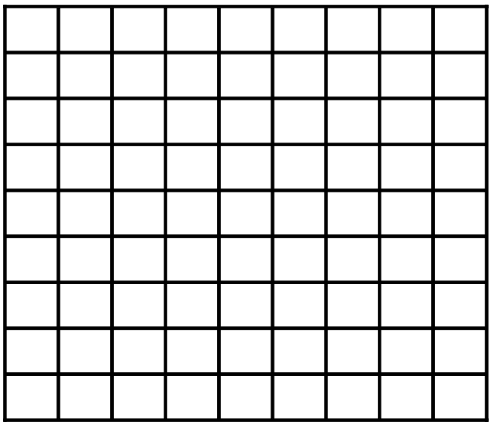

81 units²

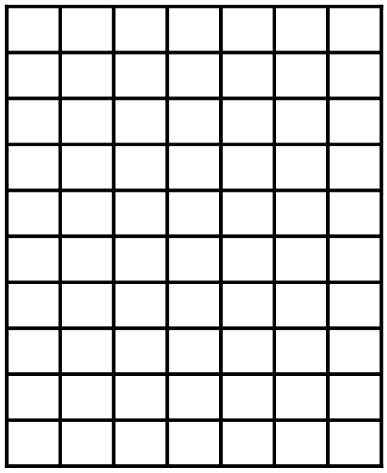

70 units²

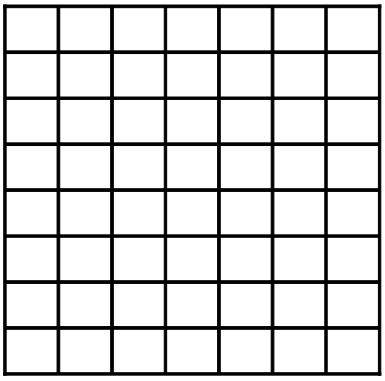

56 units²

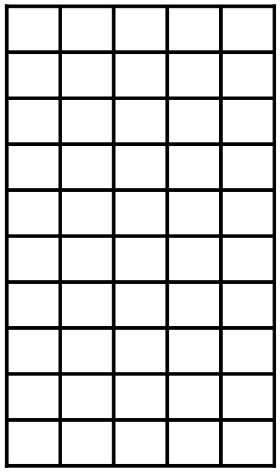

50 units²

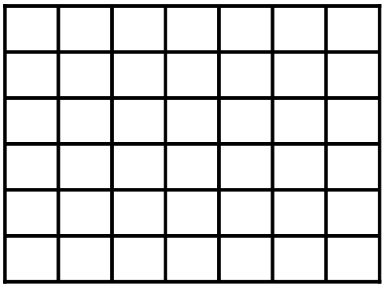

42 units²

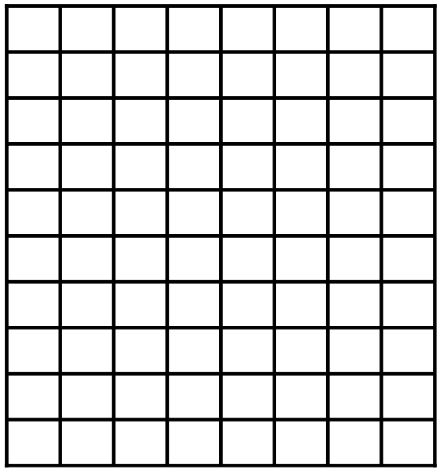

80 units²

Area of Rectangles (E)

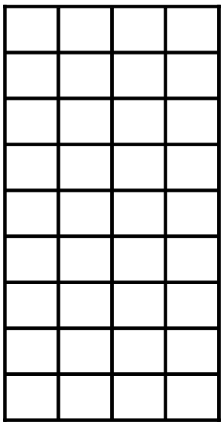

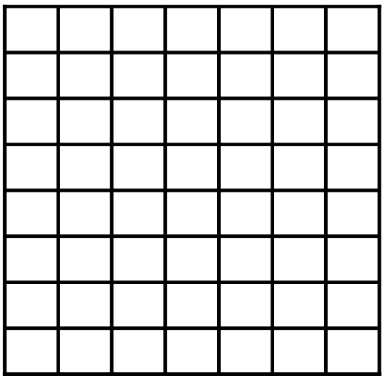

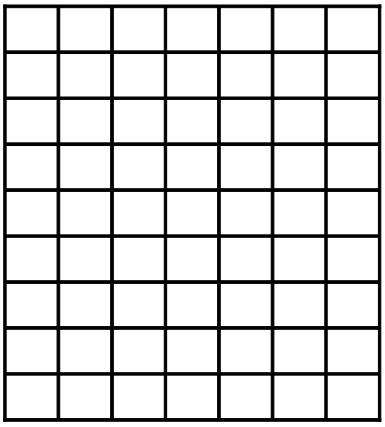

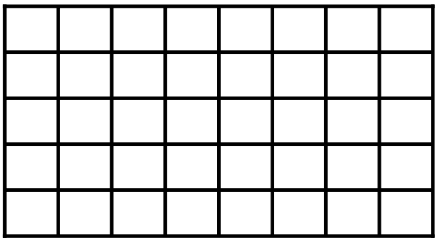

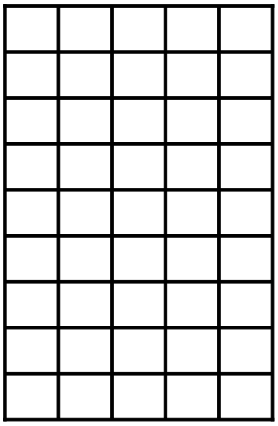

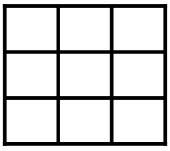

Instructions: Find the area of each rectangle in units².

Area of Rectangles (E) Answers

Instructions: Find the area of each rectangle in units².

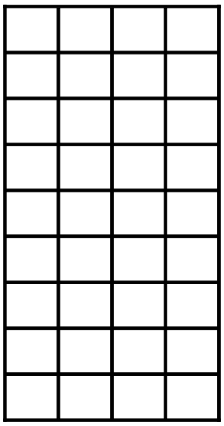

36 units²

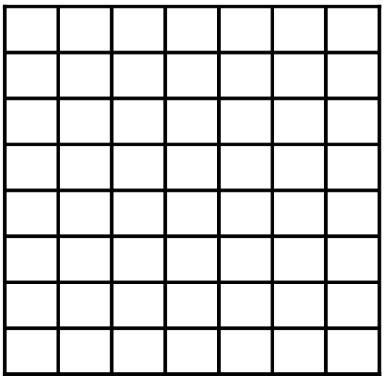

56 units²

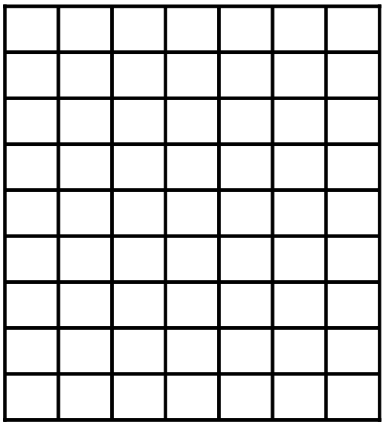

63 units²

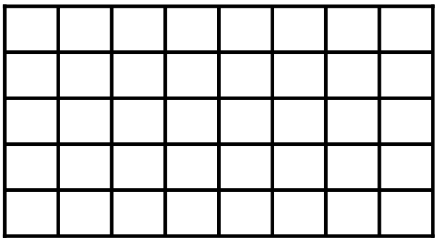

40 units²

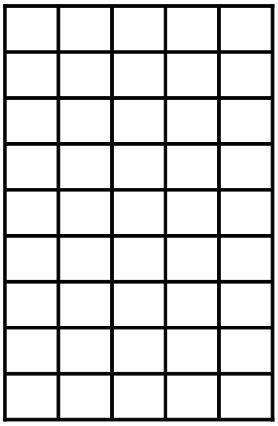

45 units²

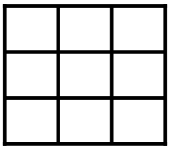

9 units²

Area of Rectangles (F)

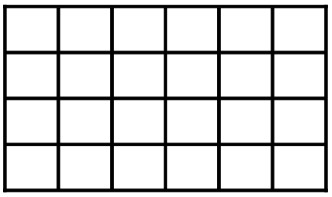

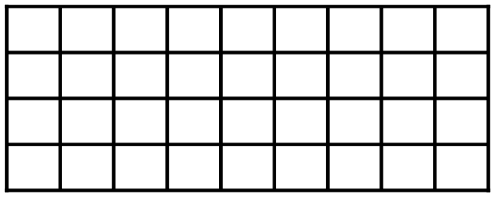

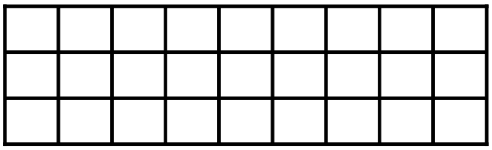

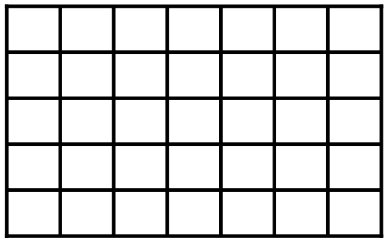

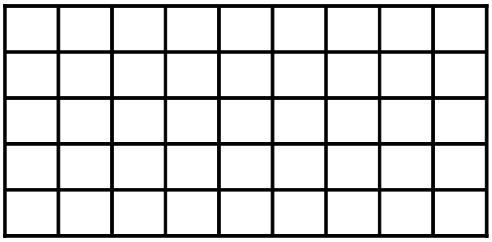

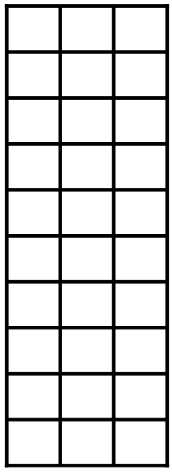

Instructions: Find the area of each rectangle in units².

Area of Rectangles (F) Answers

Instructions: Find the area of each rectangle in units².

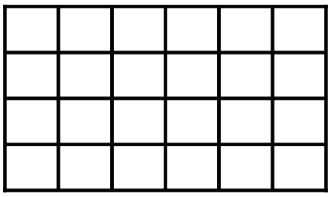

24 units²

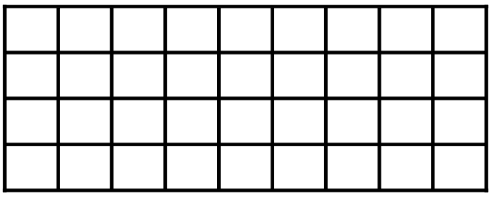

36 units²

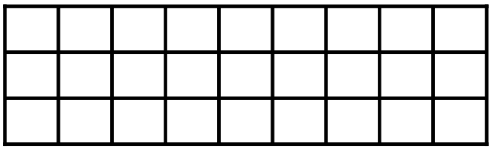

27 units²

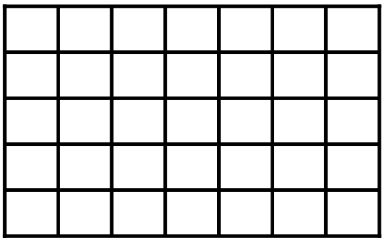

35 units²

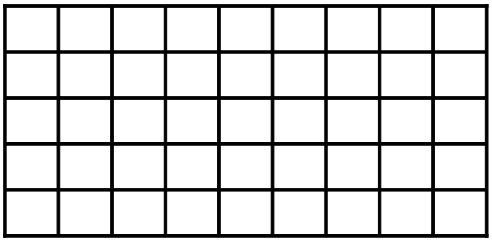

45 units²

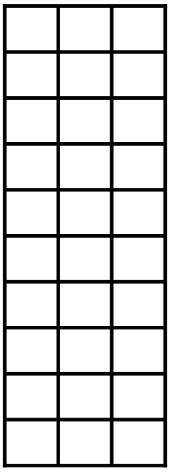

30 units²

Area of Rectangles (G)

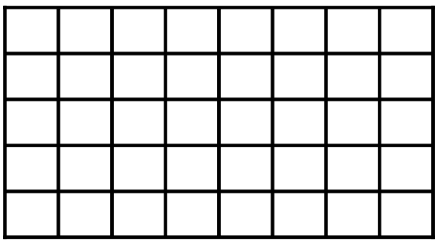

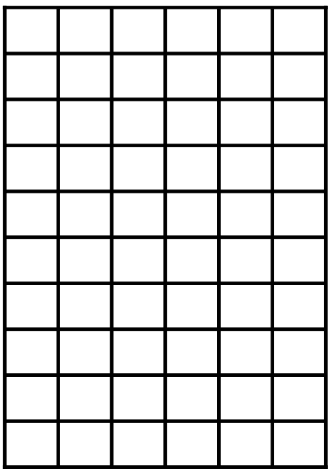

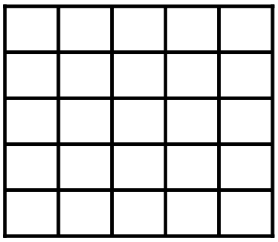

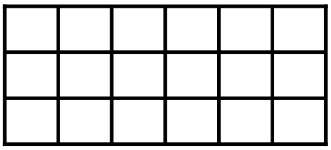

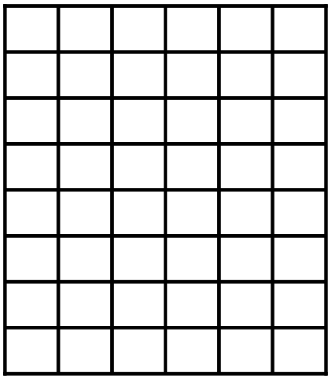

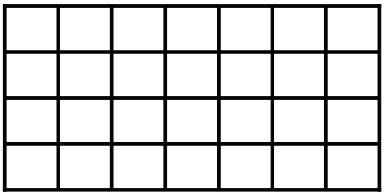

Instructions: Find the area of each rectangle in units².

Area of Rectangles (G) Answers

Instructions: Find the area of each rectangle in units².

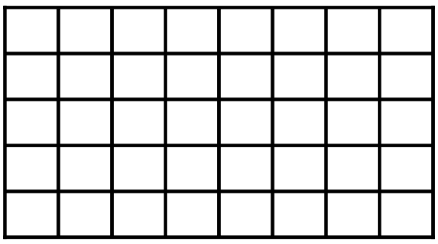

40 units²

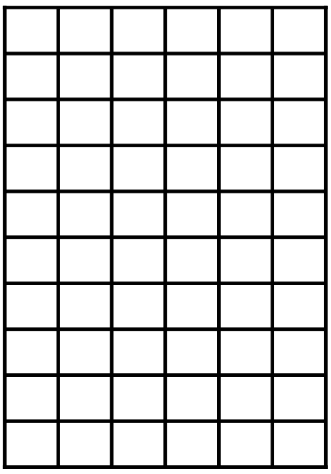

60 units²

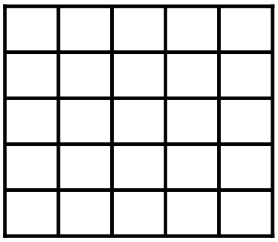

25 units²

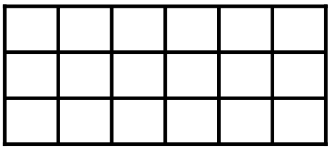

18 units²

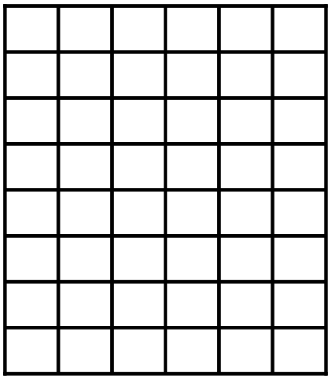

48 units²

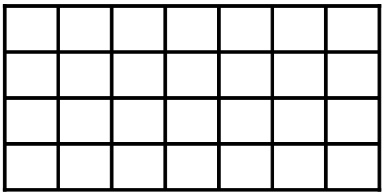

28 units²

Area of Rectangles (H)

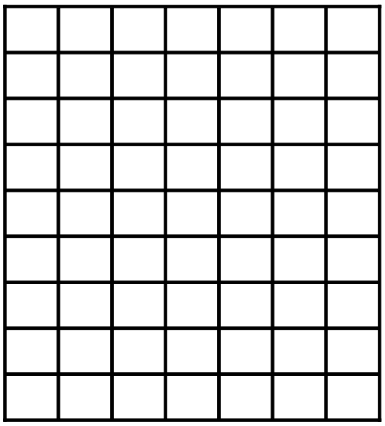

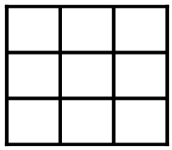

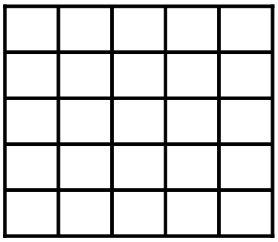

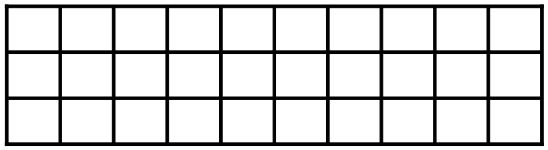

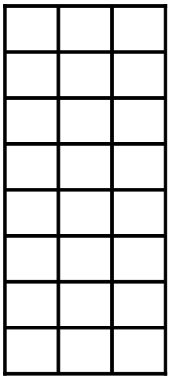

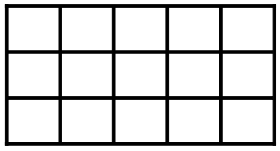

Instructions: Find the area of each rectangle in units².

Area of Rectangles (H) Answers

Instructions: Find the area of each rectangle in units².

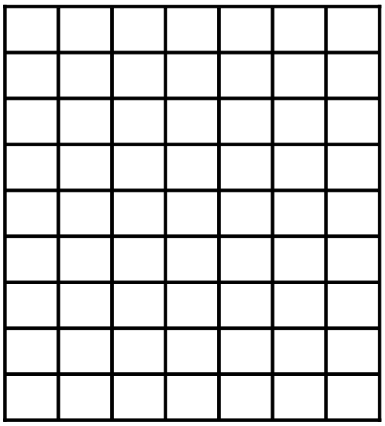

63 units²

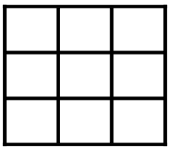

9 units²

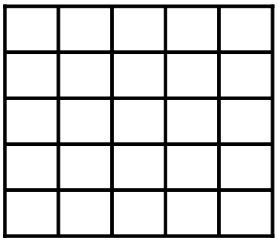

25 units²

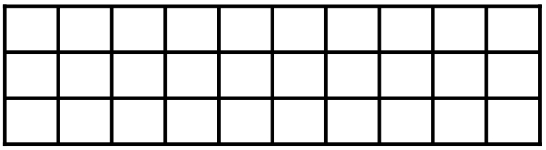

30 units²

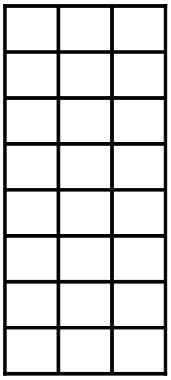

24 units²

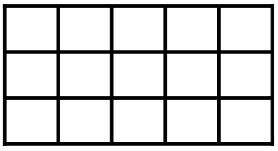

15 units²

Area of Rectangles (I)

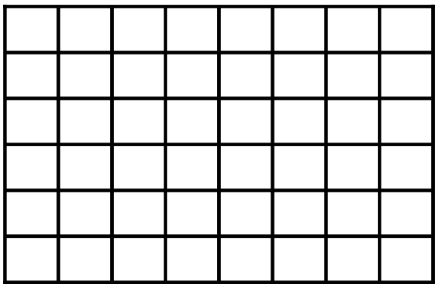

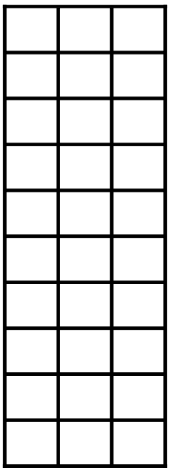

Instructions: Find the area of each rectangle in units².

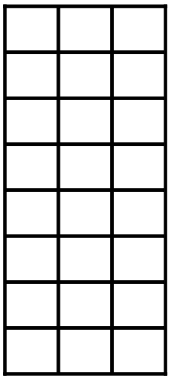

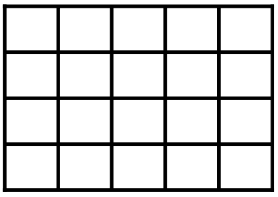

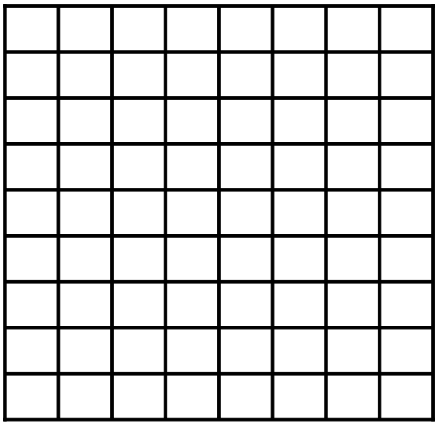

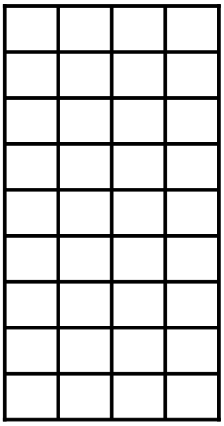

Area of Rectangles (I) Answers

Instructions: Find the area of each rectangle in units².

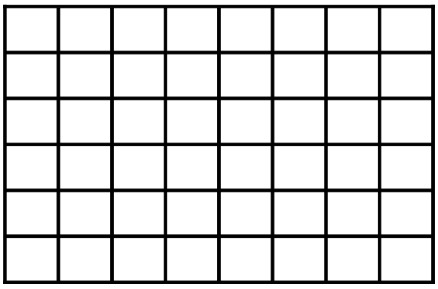

48 units²

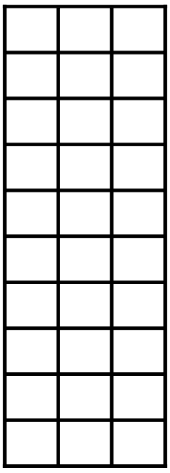

30 units²

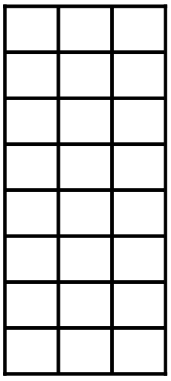

24 units²

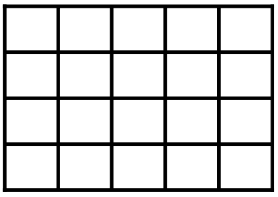

20 units²

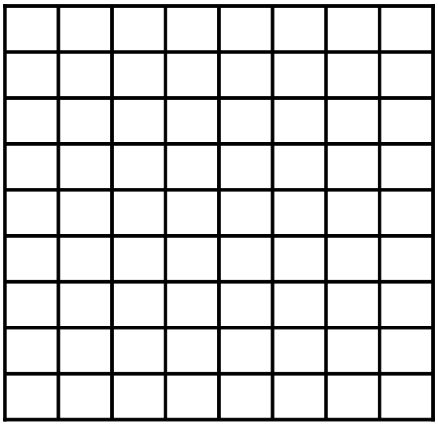

72 units²

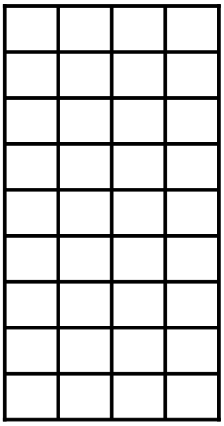

36 units²

Area of Rectangles (J)

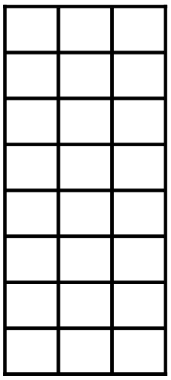

Instructions: Find the area of each rectangle in units².

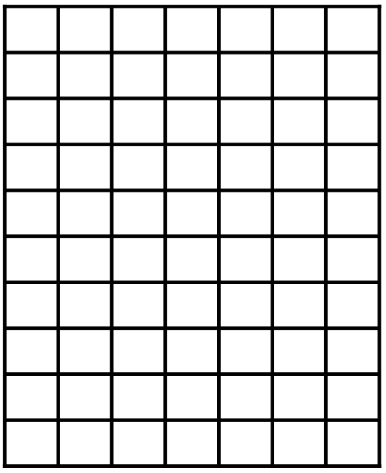

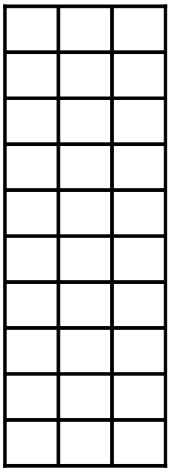

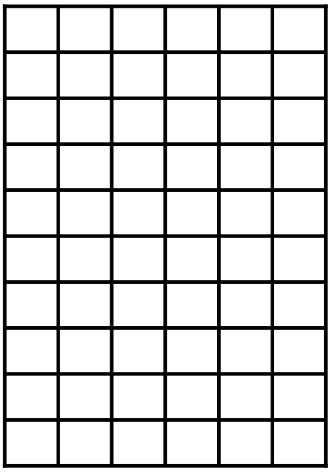

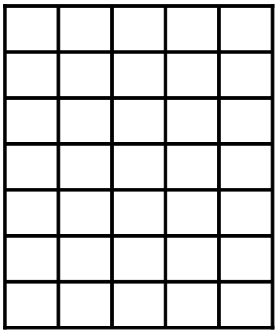

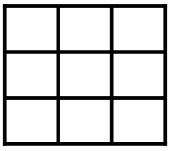

Area of Rectangles (J) Answers

Instructions: Find the area of each rectangle in units².

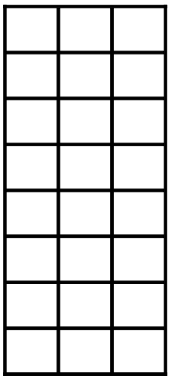

24 units²

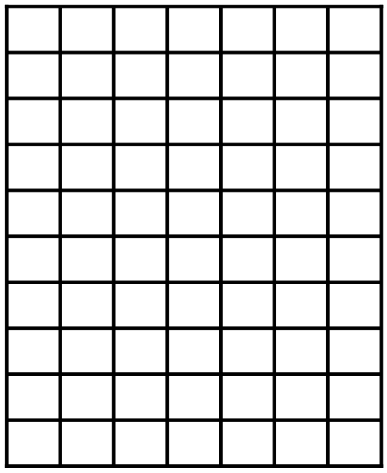

70 units²

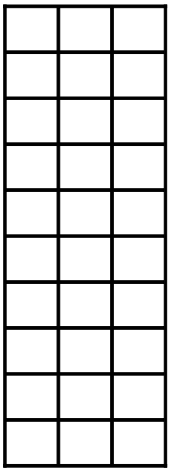

30 units²

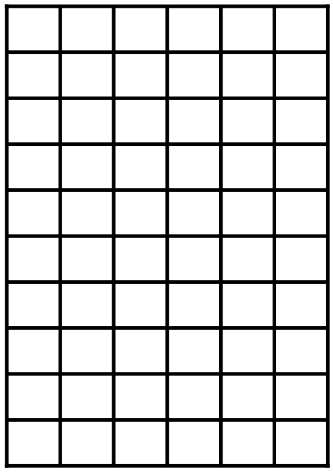

60 units²

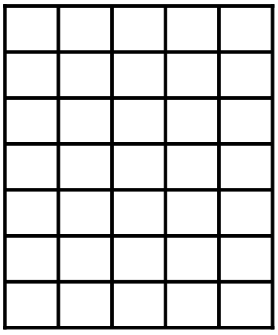

35 units²

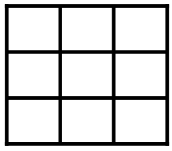

9 units²